JEFFERSON MATH PROJECT REGENTS BY TYPE

The NY Integrated Algebra Regents Exams
Fall 2007-January 2010

www.jmap.org

Dear Sir

I have to acknolege the reciept of your favor of May 14. in which you mention that you have finished the 6. first books of Euclid, plane trigonometry, surveying & algebra and ask whether I think a further pursuit of that branch of science would be useful to you. there are some propositions in the latter books of Euclid, & some of Archimedes, which are useful, & I have no doubt you have been made acquainted with them. trigonometry, so far as this, is most valuable to every man, there is scarcely a day in which he will not resort to it for some of the purposes of common life. the science of calculation also is indispensible as far as the extraction of the square & cube roots; Algebra as far as the quadratic equation & the use of logarithms are often of value in ordinary cases: but all beyond these is but a luxury; a delicious luxury indeed; but not to be indulged in by one who is to have a profession to follow for his subsistence. in this light I view the conic sections, curves of the higher orders, perhaps even spherical trigonometry, Algebraical operations beyond the 2d dimension, and fluxions.

Letter from Thomas Jefferson to William G. Munford, Monticello, June 18, 1799.

Integrated Algebra Multiple Choice Regents Exam Questions

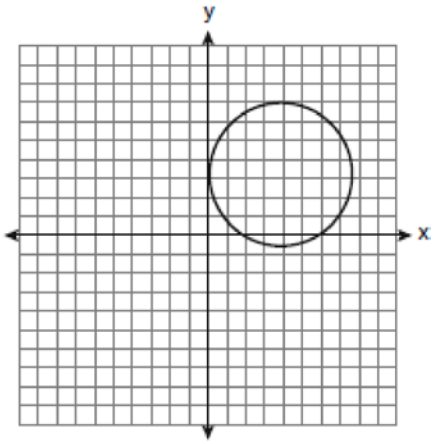

1 Which statement is true about the relation shown on the graph below?

1) It is a function because there exists one x-coordinate for each y-coordinate.
2) It is a function because there exists one y-coordinate for each x-coordinate.
3) It is *not* a function because there are multiple y-values for a given x-value.
4) It is *not* a function because there are multiple x-values for a given y-value.

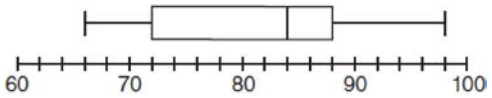

2 The box-and-whisker plot below represents the math test scores of 20 students.

What percentage of the test scores are *less than* 72?
1) 25
2) 50
3) 75
4) 100

3 The expression $\frac{9x^4 - 27x^6}{3x^3}$ is equivalent to
1) $3x(1-3x)$
2) $3x(1-3x^2)$
3) $3x(1-9x^5)$
4) $9x^3(1-x)$

4 If Ann correctly factors an expression that is the difference of two perfect squares, her factors could be
1) $(2x+y)(x-2y)$
2) $(2x+3y)(2x-3y)$
3) $(x-4)(x-4)$
4) $(2y-5)(y-5)$

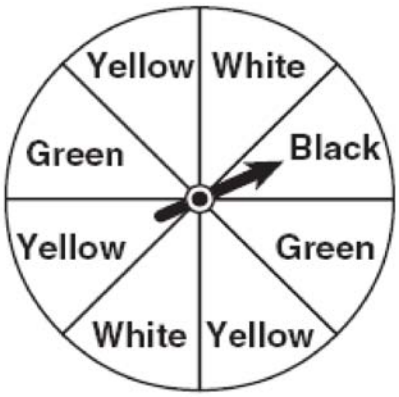

5 A spinner is divided into eight equal regions as shown in the diagram below.

Which event is most likely to occur in one spin?
1) The arrow will land in a green or white area.
2) The arrow will land in a green or black area.
3) The arrow will land in a yellow or black area.
4) The arrow will land in a yellow or green area.

6 Which value of x makes the expression $\frac{x^2-9}{x^2+7x+10}$ undefined?
1) -5
2) 2
3) 3
4) -3

7 In a science fiction novel, the main character found a mysterious rock that decreased in size each day. The table below shows the part of the rock that remained at noon on successive days.

Day	Fractional Part of the Rock Remaining
1	1
2	$\frac{1}{2}$
3	$\frac{1}{4}$
4	$\frac{1}{8}$

Which fractional part of the rock will remain at noon on day 7?
1) $\frac{1}{128}$
2) $\frac{1}{64}$
3) $\frac{1}{14}$
4) $\frac{1}{12}$

8 Given:
$Q = \{0,2,4,6\}$
$W = \{0,1,2,3\}$
$Z = \{1,2,3,4\}$
What is the intersection of sets Q, W, and Z?
1) $\{2\}$
2) $\{0,2\}$
3) $\{1,2,3\}$
4) $\{0,1,2,3,4,6\}$

9 Which value of x is the solution of the equation $\frac{2x}{3}+\frac{x}{6}=5$?
1) 6
2) 10
3) 15
4) 30

10 The local ice cream stand offers three flavors of soft-serve ice cream: vanilla, chocolate, and strawberry; two types of cone: sugar and wafer; and three toppings: sprinkles, nuts, and cookie crumbs. If Dawn does not order vanilla ice cream, how many different choices can she make that have one flavor of ice cream, one type of cone, and one topping?
1) 7
2) 8
3) 12
4) 18

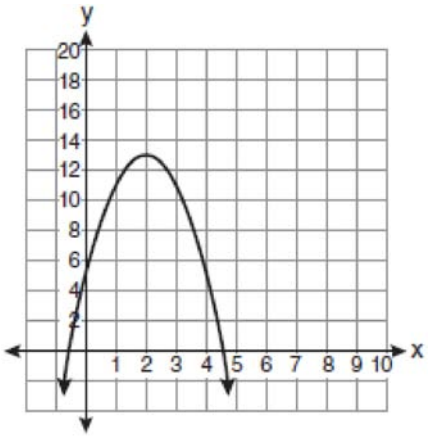

11 What is the equation of the axis of symmetry of the parabola shown in the diagram below?

1) $x = -0.5$
2) $x = 2$
3) $x = 4.5$
4) $x = 13$

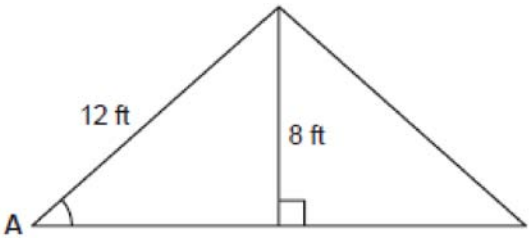

12 The center pole of a tent is 8 feet long, and a side of the tent is 12 feet long as shown in the diagram below.

If a right angle is formed where the center pole meets the ground, what is the measure of angle A to the *nearest degree*?
1) 34
2) 42
3) 48
4) 56

13 A school wants to add a coed soccer program. To determine student interest in the program, a survey will be taken. In order to get an unbiased sample, which group should the school survey?
1) every third student entering the building
2) every member of the varsity football team
3) every member in Ms. Zimmer's drama classes
4) every student having a second-period French class

14 If the formula for the perimeter of a rectangle is $P = 2l + 2w$, then w can be expressed as
1) $w = \frac{2l - P}{2}$
2) $w = \frac{P - 2l}{2}$
3) $w = \frac{P - l}{2}$
4) $w = \frac{P - 2w}{2l}$

15 Which data set describes a situation that could be classified as qualitative?
1) the elevations of the five highest mountains in the world
2) the ages of presidents at the time of their inauguration
3) the opinions of students regarding school lunches
4) the shoe sizes of players on the basketball team

16 Sam and Odel have been selling frozen pizzas for a class fundraiser. Sam has sold half as many pizzas as Odel. Together they have sold a total of 126 pizzas. How many pizzas did Sam sell?
1) 21
2) 42
3) 63
4) 84

17 The length of a rectangular room is 7 less than three times the width, w, of the room. Which expression represents the area of the room?
1) $3w-4$
2) $3w-7$
3) $3w^2-4w$
4) $3w^2-7w$

18 The faces of a cube are numbered from 1 to 6. If the cube is tossed once, what is the probability that a prime number or a number divisible by 2 is obtained?
1) $\frac{6}{6}$
2) $\frac{5}{6}$
3) $\frac{4}{6}$
4) $\frac{1}{6}$

19 Which value of x is in the solution set of $\frac{4}{3}x+5<17$?
1) 8
2) 9
3) 12
4) 16

20 What is the sum of $\frac{3}{2x}$ and $\frac{4}{3x}$ expressed in simplest form?
1) $\frac{12}{6x^2}$
2) $\frac{17}{6x}$
3) $\frac{7}{5x}$
4) $\frac{17}{12x}$

21 The function $y=\frac{x}{x^2-9}$ is undefined when the value of x is
1) 0 or 3
2) 3 or -3
3) 3, only
4) –3, only

22 The solution to the equation $x^2-6x=0$ is
1) 0, only
2) 6, only
3) 0 and 6
4) $\pm\sqrt{6}$

23 Which data set describes a situation that could be classified as qualitative?
1) the ages of the students in Ms. Marshall's Spanish class
2) the test scores of the students in Ms. Fitzgerald's class
3) the favorite ice cream flavor of each of Mr. Hayden's students
4) the heights of the players on the East High School basketball team

24 Which point is on the line $4y - 2x = 0$?
1) $(-2,-1)$
2) $(-2,1)$
3) $(-1,-2)$
4) $(1,2)$

25 Which ordered pair is in the solution set of the following system of linear inequalities?

$$y < 2x + 2$$

$$y \geq -x - 1$$

1) $(0,3)$
2) $(2,0)$
3) $(-1,0)$
4) $(-1,-4)$

26 A survey is being conducted to determine which types of television programs people watch. Which survey and location combination would likely contain the most bias?
1) surveying 10 people who work in a sporting goods store
2) surveying the first 25 people who enter a grocery store
3) randomly surveying 50 people during the day in a mall
4) randomly surveying 75 people during the day in a clothing store

27 What is an equation of the line that passes through the point $(3,-1)$ and has a slope of 2?
1) $y = 2x + 5$
2) $y = 2x - 1$
3) $y = 2x - 4$
4) $y = 2x - 7$

28 What is $\frac{6}{4a} - \frac{2}{3a}$ expressed in simplest form?
1) $\frac{4}{a}$
2) $\frac{5}{6a}$
3) $\frac{8}{7a}$
4) $\frac{10}{12a}$

29 Which equation represents the line that passes through the points $(-3,7)$ and $(3,3)$?
1) $y = \frac{2}{3}x + 1$
2) $y = \frac{2}{3}x + 9$
3) $y = -\frac{2}{3}x + 5$
4) $y = -\frac{2}{3}x + 9$

30 Which ordered pair is in the solution set of the following system of inequalities?

$$y < \frac{1}{2}x + 4$$

$$y \geq -x + 1$$

1) $(-5,3)$
2) $(0,4)$
3) $(3,-5)$
4) $(4,0)$

31 What is the product of 8.4×10^8 and 4.2×10^3 written in scientific notation?
1) 2.0×10^5
2) 12.6×10^{11}
3) 35.28×10^{11}
4) 3.528×10^{12}

32 Students in Ms. Nazzeer's mathematics class tossed a six-sided number cube whose faces are numbered 1 to 6. The results are recorded in the table below.

Result	Frequency
1	3
2	6
3	4
4	6
5	4
6	7

Based on these data, what is the empirical probability of tossing a 4?
1) $\frac{8}{30}$
2) $\frac{6}{30}$
3) $\frac{5}{30}$
4) $\frac{1}{30}$

33 What is the speed, in meters per second, of a paper airplane that flies 24 meters in 6 seconds?
1) 144
2) 30
3) 18
4) 4

34 There is a negative correlation between the number of hours a student watches television and his or her social studies test score. Which scatter plot below displays this correlation?

1) 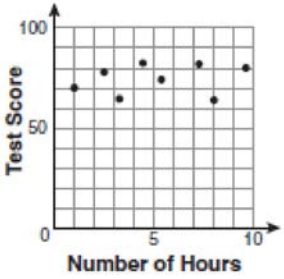

2) 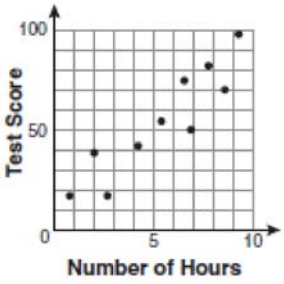

3) 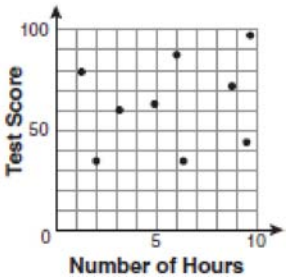

4) 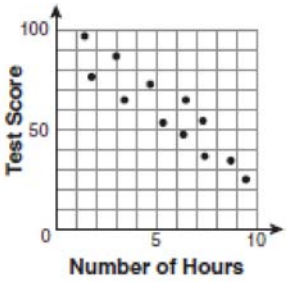

35 If h represents a number, which equation is a correct translation of "Sixty more than 9 times a number is 375"?
1) $9h = 375$
2) $9h + 60 = 375$
3) $9h - 60 = 375$
4) $60h + 9 = 375$

36 Jack bought 3 slices of cheese pizza and 4 slices of mushroom pizza for a total cost of $12.50. Grace bought 3 slices of cheese pizza and 2 slices of mushroom pizza for a total cost of $8.50. What is the cost of one slice of mushroom pizza?
1) $1.50
2) $2.00
3) $3.00
4) $3.50

37 Daniel's Print Shop purchased a new printer for $35,000. Each year it depreciates (loses value) at a rate of 5%. What will its approximate value be at the end of the fourth year?
1) $33,250.00
2) $30,008.13
3) $28,507.72
4) $27,082.33

38 Which value of x is in the solution set of the inequality $-2(x-5) < 4$?
1) 0
2) 2
3) 3
4) 5

39 The data set 5, 6, 7, 8, 9, 9, 9, 10, 12, 14, 17, 17, 18, 19, 19 represents the number of hours spent on the Internet in a week by students in a mathematics class. Which box-and-whisker plot represents the data?

1) 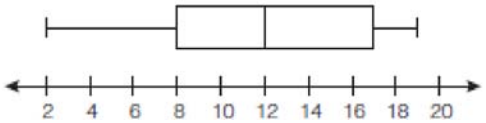

2) 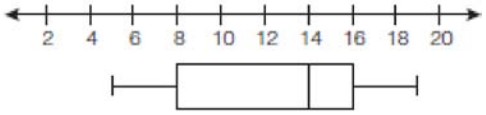

3) 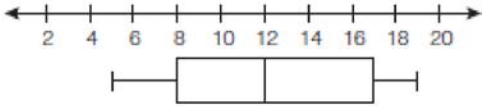

4) 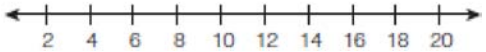

40 What is the value of the y-coordinate of the solution to the system of equations $x - 2y = 1$ and $x + 4y = 7$?
1) 1
2) –1
3) 3
4) 4

41 Which value of x is in the solution set of the inequality $-4x + 2 > 10$?
1) –2
2) 2
3) 3
4) –4

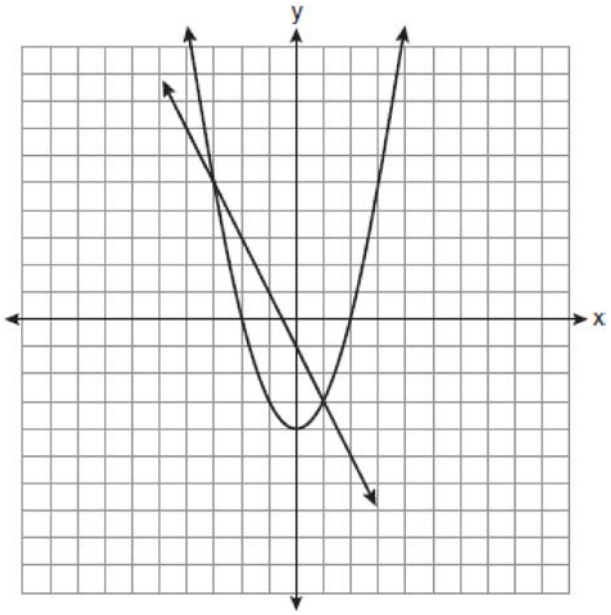

42 Which ordered pair is a solution of the system of equations shown in the graph below?

1) $(-3,1)$
2) $(-3,5)$
3) $(0,-1)$
4) $(0,-4)$

43 The expression $9x^2 - 100$ is equivalent to
1) $(9x-10)(x+10)$
2) $(3x-10)(3x+10)$
3) $(3x-100)(3x-1)$
4) $(9x-100)(x+1)$

44 Which verbal expression represents $2(n-6)$?
1) two times n minus six
2) two times six minus n
3) two times the quantity n less than six
4) two times the quantity six less than n

45 Mrs. Ayer is painting the outside of her son's toy box, including the top and bottom. The toy box measures 3 feet long, 1.5 feet wide, and 2 feet high. What is the total surface area she will paint?
1) $9.0\,\text{ft}^2$
2) $13.5\,\text{ft}^2$
3) $22.5\,\text{ft}^2$
4) $27.0\,\text{ft}^2$

46 Which expression represents $\dfrac{27x^{18}y^5}{9x^6y}$ in simplest form?
1) $3x^{12}y^4$
2) $3x^3y^5$
3) $18x^{12}y^4$
4) $18x^3y^5$

47 Mr. Turner bought x boxes of pencils. Each box holds 25 pencils. He left 3 boxes of pencils at home and took the rest to school. Which expression represents the total number of pencils he took to school?
1) $22x$
2) $25x-3$
3) $25-3x$
4) $25x-75$

48 The ages of three brothers are consecutive even integers. Three times the age of the youngest brother exceeds the oldest brother's age by 48 years. What is the age of the youngest brother?
1) 14
2) 18
3) 22
4) 26

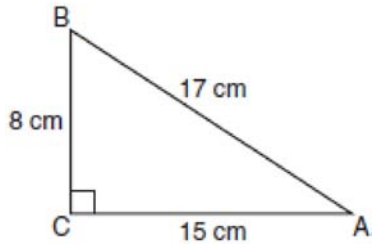

49 Which equation shows a correct trigonometric ratio for angle A in the right triangle below?

1) $\sin A = \frac{15}{17}$
2) $\tan A = \frac{8}{17}$
3) $\cos A = \frac{15}{17}$
4) $\tan A = \frac{5}{8}$

50 Kathy plans to purchase a car that depreciates (loses value) at a rate of 14% per year. The initial cost of the car is $21,000. Which equation represents the value, v, of the car after 3 years?
1) $v = 21{,}000(0.14)^3$
2) $v = 21{,}000(0.86)^3$
3) $v = 21{,}000(1.14)^3$
4) $v = 21{,}000(0.86)(3)$

51 What is $\sqrt{72}$ expressed in simplest radical form?
1) $2\sqrt{18}$
2) $3\sqrt{8}$
3) $6\sqrt{2}$
4) $8\sqrt{3}$

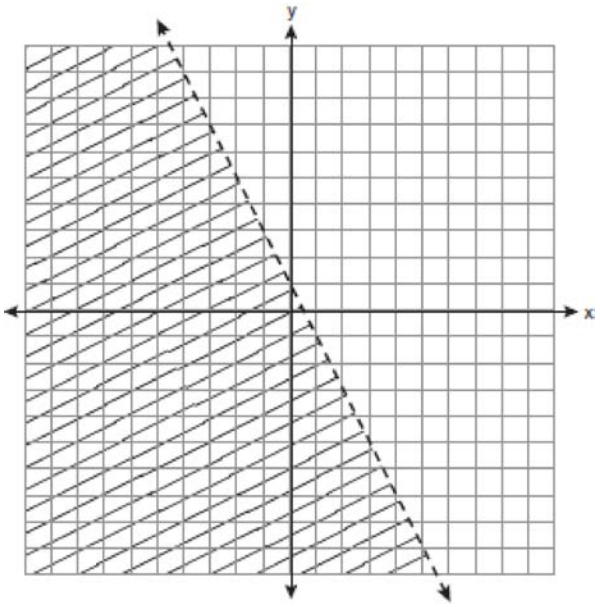

52 Which inequality is represented by the graph below?

1) $y < 2x + 1$
2) $y < -2x + 1$
3) $y < \frac{1}{2}x + 1$
4) $y < -\frac{1}{2}x + 1$

53 Which relation is *not* a function?
1) $\{(1,5),(2,6),(3,6),(4,7)\}$
2) $\{(4,7),(2,1),(-3,6),(3,4)\}$
3) $\{(-1,6),(1,3),(2,5),(1,7)\}$
4) $\{(-1,2),(0,5),(5,0),(2,-1)\}$

54 Pam is playing with red and black marbles. The number of red marbles she has is three more than twice the number of black marbles she has. She has 42 marbles in all. How many red marbles does Pam have?
1) 13
2) 15
3) 29
4) 33

55 Factored completely, the expression $2x^2 + 10x - 12$ is equivalent to
1) $2(x-6)(x+1)$
2) $2(x+6)(x-1)$
3) $2(x+2)(x+3)$
4) $2(x-2)(x-3)$

56 The statement $2+0=2$ is an example of the use of which property of real numbers?
1) associative
2) additive identity
3) additive inverse
4) distributive

57 What is the value of the y-coordinate of the solution to the system of equations $x+2y=9$ and $x-y=3$?
1) 6
2) 2
3) 3
4) 5

58 What is the product of $\frac{4x}{x-1}$ and $\frac{x^2-1}{3x+3}$ expressed in simplest form?
1) $\frac{4x}{3}$
2) $\frac{4x^2}{3}$
3) $\frac{4x^2}{3(x+1)}$
4) $\frac{4(x+1)}{3}$

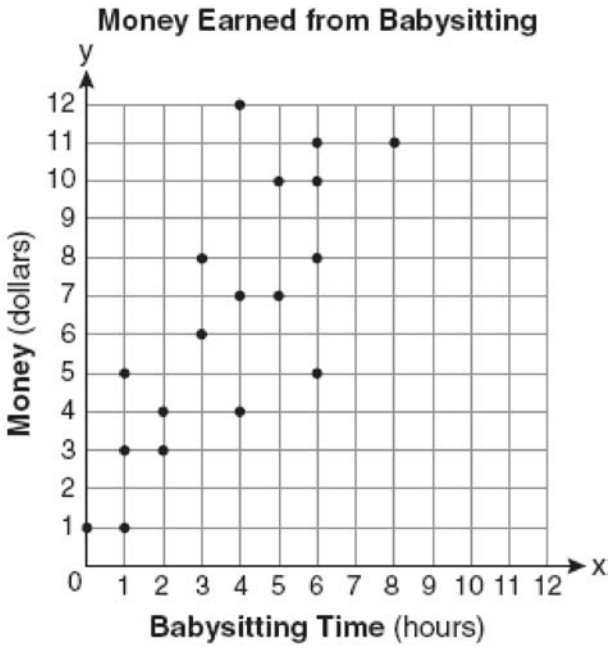

59 Which equation most closely represents the line of best fit for the scatter plot below?

1) $y = x$
2) $y = \frac{2}{3}x + 1$
3) $y = \frac{3}{2}x + 4$
4) $y = \frac{3}{2}x + 1$

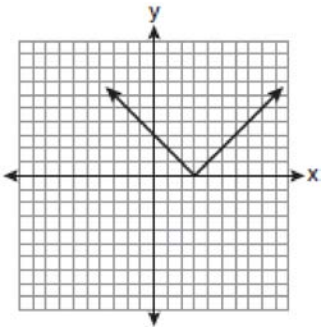

60 The diagram below shows the graph of $y = |x - 3|$.

Which diagram shows the graph of $y = -|x - 3|$?

1) 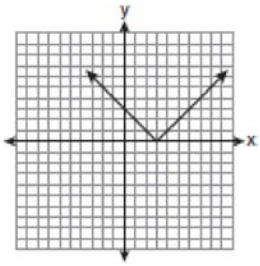

2) 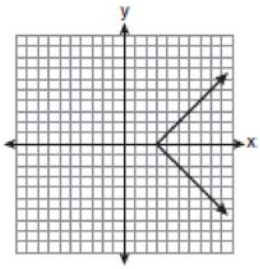

3) 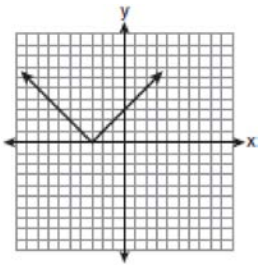

4) 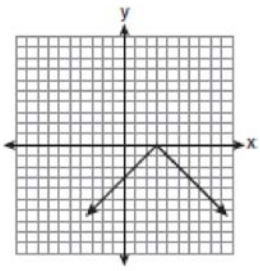

61 What is an equation of the line that passes through the points (3,–3) and (–3,–3)?
1) $y = 3$
2) $x = -3$
3) $y = -3$
4) $x = y$

62 Which expression is equivalent to $3^3 \bullet 3^4$?
1) 9^{12}
2) 9^7
3) 3^{12}
4) 3^7

63 What is $\frac{6}{5x} - \frac{2}{3x}$ in simplest form?
1) $\frac{8}{15x^2}$
2) $\frac{8}{15x}$
3) $\frac{4}{15x}$
4) $\frac{4}{2x}$

64 In a linear equation, the independent variable increases at a constant rate while the dependent variable decreases at a constant rate. The slope of this line is
1) zero
2) negative
3) positive
4) undefined

65 The gas tank in a car holds a total of 16 gallons of gas. The car travels 75 miles on 4 gallons of gas. If the gas tank is full at the beginning of a trip, which graph represents the rate of change in the amount of gas in the tank?

1) 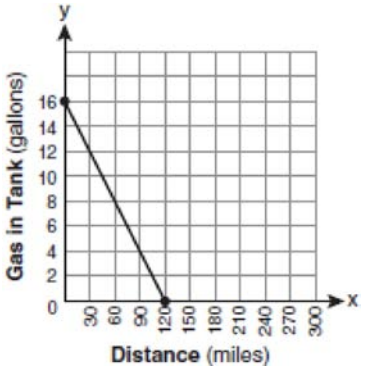

2) 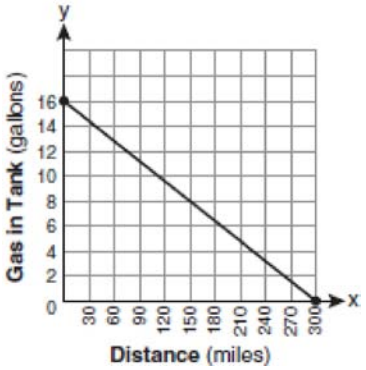

3) 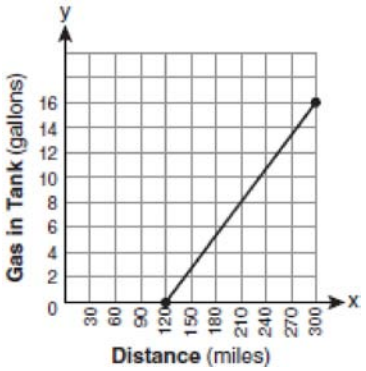

4) 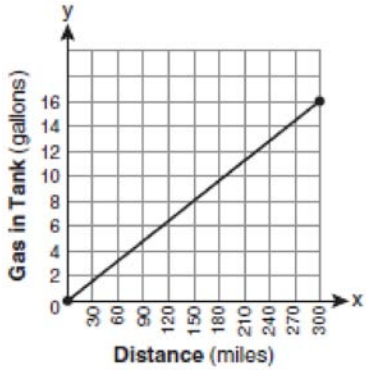

66 Which equation represents a line that is parallel to the line $y = -4x + 5$?
1) $y = -4x + 3$
2) $y = -\frac{1}{4}x + 5$
3) $y = \frac{1}{4}x + 3$
4) $y = 4x + 5$

67 Alex earned scores of 60, 74, 82, 87, 87, and 94 on his first six algebra tests. What is the relationship between the measures of central tendency of these scores?
1) median < mode < mean
2) mean < mode < median
3) mode < median < mean
4) mean < median < mode

68 Which expression represents $\frac{(2x^3)(8x^5)}{4x^6}$ in simplest form?
1) x^2
2) x^9
3) $4x^2$
4) $4x^9$

69 What is the additive inverse of the expression $a - b$?
1) $a + b$
2) $a - b$
3) $-a + b$
4) $-a - b$

70 Which graph represents a function?

1) 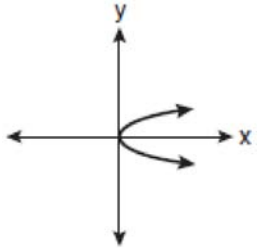

2) 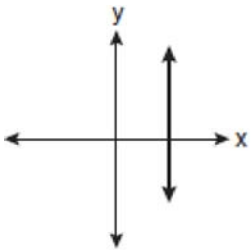

3) 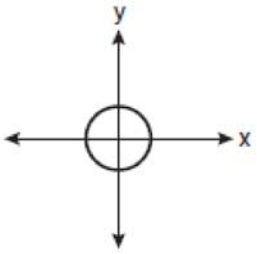

4) 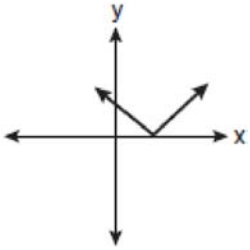

71 When $5\sqrt{20}$ is written in simplest radical form, the result is $k\sqrt{5}$. What is the value of k?
1) 20
2) 10
3) 7
4) 4

72 Roger is having a picnic for 78 guests. He plans to serve each guest at least one hot dog. If each package, p, contains eight hot dogs, which inequality could be used to determine how many packages of hot dogs Roger will need to buy?
1) $p \geq 78$
2) $8p \geq 78$
3) $8+p \geq 78$
4) $78-p \geq 8$

73 An online music club has a one-time registration fee of \$13.95 and charges \$0.49 to buy each song. If Emma has \$50.00 to join the club and buy songs, what is the maximum number of songs she can buy?
1) 73
2) 74
3) 130
4) 131

74 The members of the senior class are planning a dance. They use the equation $r = pn$ to determine the total receipts. What is n expressed in terms of r and p ?
1) $n = r+p$
2) $n = r-p$
3) $n = \frac{p}{r}$
4) $n = \frac{r}{p}$

75 What are the roots of the equation $x^2 - 10x + 21 = 0$?
1) 1 and 21
2) -5 and -5
3) 3 and 7
4) -3 and -7

76 What is the slope of the line containing the points $(3,4)$ and $(-6,10)$?
1) $\frac{1}{2}$
2) 2
3) $-\frac{2}{3}$
4) $-\frac{3}{2}$

77 What is the sum of $\frac{3x^2}{x-2}$ and $\frac{x^2}{x-2}$?
1) $\frac{3x^4}{(x-2)^2}$
2) $\frac{3x^4}{x-2}$
3) $\frac{4x^2}{(x-2)^2}$
4) $\frac{4x^2}{x-2}$

78 Which situation describes a correlation that is *not* a causal relationship?
1) The rooster crows, and the Sun rises.
2) The more miles driven, the more gasoline needed
3) The more powerful the microwave, the faster the food cooks.
4) The faster the pace of a runner, the quicker the runner finishes.

79 A rectangle has an area of 24 square units. The width is 5 units less than the length. What is the length, in units, of the rectangle?
1) 6
2) 8
3) 3
4) 19

80 Throughout history, many people have contributed to the development of mathematics. These mathematicians include Pythagoras, Euclid, Hypatia, Euler, Einstein, Agnesi, Fibonacci, and Pascal. What is the probability that a mathematician's name selected at random from those listed will start with either the letter *E* or the letter *A*?
1) $\frac{2}{8}$
2) $\frac{3}{8}$
3) $\frac{4}{8}$
4) $\frac{6}{8}$

81 Rhonda has \$1.35 in nickels and dimes in her pocket. If she has six more dimes than nickels, which equation can be used to determine x, the number of nickels she has?
1) $0.05(x+6)+0.10x=1.35$
2) $0.05x+0.10(x+6)=1.35$
3) $0.05+0.10(6x)=1.35$
4) $0.15(x+6)=1.35$

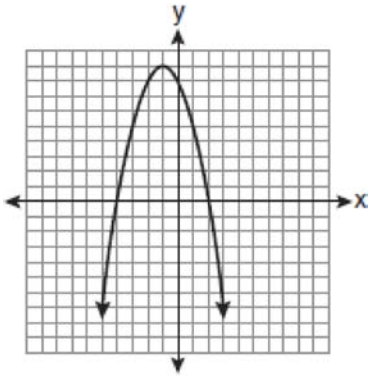

82 The equation $y = -x^2 - 2x + 8$ is graphed on the set of axes below.

Based on this graph, what are the roots of the equation $-x^2 - 2x + 8 = 0$?
1) 8 and 0
2) 2 and –4
3) 9 and –1
4) 4 and –2

83 In triangle MCT, the measure of $\angle T = 90°$, $MC = 85$ cm, $CT = 84$ cm, and $TM = 13$cm. Which ratio represents the sine of $\angle C$?
1) $\frac{13}{85}$
2) $\frac{84}{85}$
3) $\frac{13}{84}$
4) $\frac{84}{13}$

84 What is the slope of the line that passes through the points (2,5) and (7,3)?
1) $-\frac{5}{2}$
2) $-\frac{2}{5}$
3) $\frac{8}{9}$
4) $\frac{9}{8}$

85 Which expression represents $\frac{2x^2 - 12x}{x - 6}$ in simplest form?
1) 0
2) $2x$
3) $4x$
4) $2x + 2$

86 Erica is conducting a survey about the proposed increase in the sports budget in the Hometown School District. Which survey method would likely contain the most bias?
1) Erica asks every third person entering the Hometown Grocery Store.
2) Erica asks every third person leaving the Hometown Shopping Mall this weekend.
3) Erica asks every fifth student entering Hometown High School on Monday morning.
4) Erica asks every fifth person leaving Saturday's Hometown High School football game.

87 Carrie bought new carpet for her living room. She calculated the area of the living room to be 174.2 square feet. The actual area was 149.6 square feet. What is the relative error of the area to the *nearest ten-thousandth*?
1) 0.1412
2) 0.1644
3) 1.8588
4) 2.1644

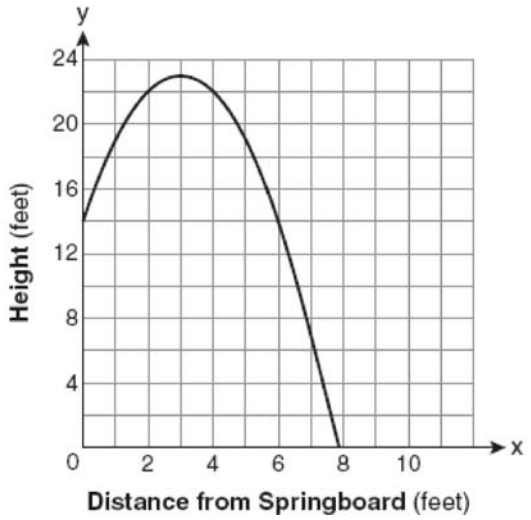

88 A swim team member performs a dive from a 14-foot-high springboard. The parabola below shows the path of her dive.

Which equation represents the axis of symmetry?
1) $x = 3$
2) $y = 3$
3) $x = 23$
4) $y = 23$

89 What is the value of x in the equation $\frac{2}{x} - 3 = \frac{26}{x}$?
1) -8
2) $-\frac{1}{8}$
3) $\frac{1}{8}$
4) 8

90 Which expression represents $\frac{12x^3 - 6x^2 + 2x}{2x}$ in simplest form?
1) $6x^2 - 3x$
2) $10x^2 - 4x$
3) $6x^2 - 3x + 1$
4) $10x^2 - 4x + 1$

91 Which expression represents $(3x^2y^4)(4xy^2)$ in simplest form?
1) $12x^2y^8$
2) $12x^2y^6$
3) $12x^3y^8$
4) $12x^3y^6$

92 Lenny made a cube in technology class. Each edge measured 1.5 cm. What is the volume of the cube in cubic centimeters?
1) 2.25
2) 3.375
3) 9.0
4) 13.5

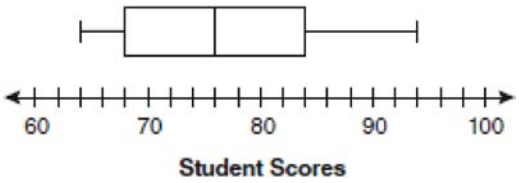

93 The box-and-whisker plot below represents students' scores on a recent English test.

What is the value of the upper quartile?
1) 68
2) 76
3) 84
4) 94

94 Consider the graph of the equation $y = ax^2 + bx + c$, when $a \neq 0$. If a is multiplied by 3, what is true of the graph of the resulting parabola?
1) The vertex is 3 units above the vertex of the original parabola.
2) The new parabola is 3 units to the right of the original parabola.
3) The new parabola is wider than the original parabola.
4) The new parabola is narrower than the original parabola.

95 When $3g^2 - 4g + 2$ is subtracted from $7g^2 + 5g - 1$, the difference is
1) $-4g^2 - 9g + 3$
2) $4g^2 + g + 1$
3) $4g^2 + 9g - 3$
4) $10g^2 + g + 1$

96 The bowling team at Lincoln High School must choose a president, vice president, and secretary. If the team has 10 members, which expression could be used to determine the number of ways the officers could be chosen?
1) ${}_3P_{10}$
2) ${}_7P_3$
3) ${}_{10}P_3$
4) ${}_{10}P_7$

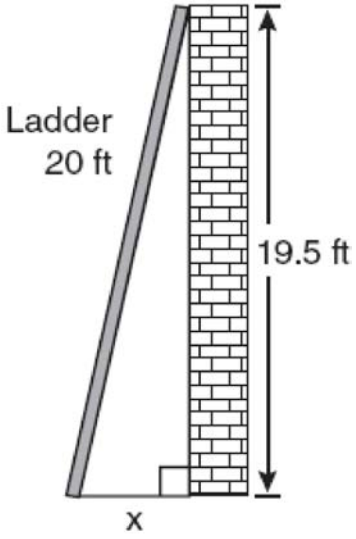

97 Don placed a ladder against the side of his house as shown in the diagram below.

Which equation could be used to find the distance, x, from the foot of the ladder to the base of the house?
1) $x = 20 - 19.5$
2) $x = 20^2 - 19.5^2$
3) $x = \sqrt{20^2 - 19.5^2}$
4) $x = \sqrt{20^2 + 19.5^2}$

98 Which graph represents the solution of $3y - 9 \le 6x$?

1) 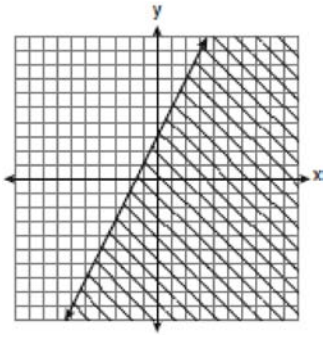

2) 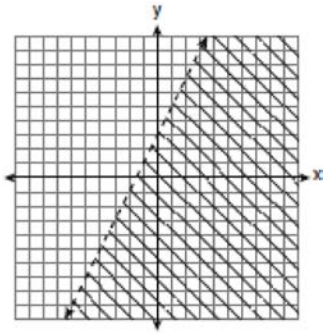

3) 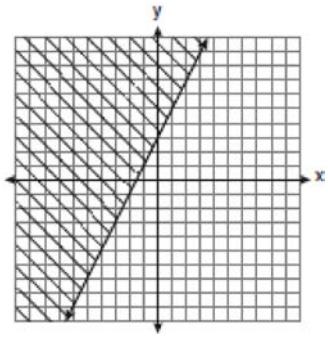

4) 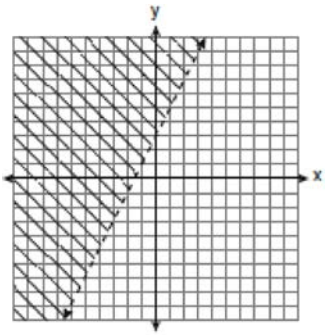

99 What is the value of the expression $|-5x + 12|$ when $x = 5$?
1) -37
2) -13
3) 13
4) 37

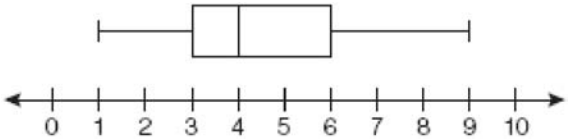

100 A movie theater recorded the number of tickets sold daily for a popular movie during the month of June. The box-and-whisker plot shown below represents the data for the number of tickets sold, in hundreds.

Which conclusion can be made using this plot?
1) The second quartile is 600.
2) The mean of the attendance is 400.
3) The range of the attendance is 300 to 600.
4) Twenty-five percent of the attendance is between 300 and 400.

101 What is the solution of $\frac{k+4}{2} = \frac{k+9}{3}$?
1) 1
2) 5
3) 6
4) 14

102 An electronics store sells DVD players and cordless telephones. The store makes a \$75 profit on the sale of each DVD player (d) and a \$30 profit on the sale of each cordless telephone (c). The store wants to make a profit of at least \$255.00 from its sales of DVD players and cordless phones. Which inequality describes this situation?
1) $75d + 30c < 255$
2) $75d + 30c \leq 255$
3) $75d + 30c > 255$
4) $75d + 30c \geq 255$

103 The groundskeeper is replacing the turf on a football field. His measurements of the field are 130 yards by 60 yards. The actual measurements are 120 yards by 54 yards. Which expression represents the relative error in the measurement?
1) $\dfrac{(130)(60)-(120)(54)}{(120)(54)}$
2) $\dfrac{(120)(54)}{(130)(60)-(120)(54)}$
3) $\dfrac{(130)(60)-(120)(54)}{(130)(60)}$
4) $\dfrac{(130)(60)}{(130)(60)-(120)(54)}$

104 Which situation describes a correlation that is *not* a causal relationship?
1) the length of the edge of a cube and the volume of the cube
2) the distance traveled and the time spent driving
3) the age of a child and the number of siblings the child has
4) the number of classes taught in a school and the number of teachers employed

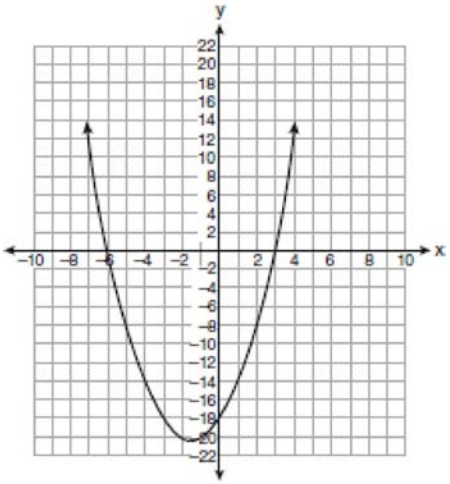

105 The equation $y = x^2 + 3x - 18$ is graphed on the set of axes below.

Based on this graph, what are the roots of the equation $x^2 + 3x - 18 = 0$?
1) -3 and 6
2) 0 and -18
3) 3 and -6
4) 3 and -18

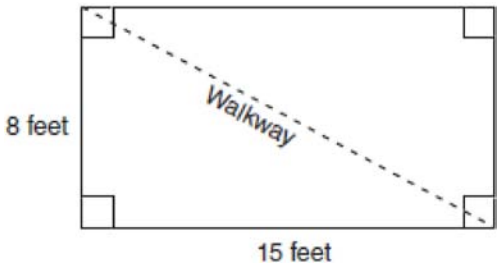

106 Nancy's rectangular garden is represented in the diagram below.

If a diagonal walkway crosses her garden, what is its length, in feet?
1) 17
2) 22
3) $\sqrt{161}$
4) $\sqrt{529}$

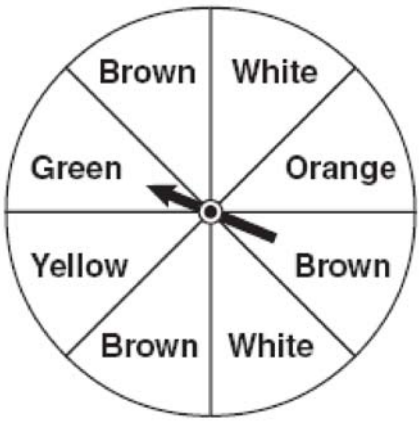

107 Keisha is playing a game using a wheel divided into eight equal sectors, as shown in the diagram below. Each time the spinner lands on orange, she will win a prize.

If Keisha spins this wheel twice, what is the probability she will win a prize on *both* spins?

1) $\frac{1}{64}$
2) $\frac{1}{56}$
3) $\frac{1}{16}$
4) $\frac{1}{4}$

108 Tamara has a cell phone plan that charges \$0.07 per minute plus a monthly fee of \$19.00. She budgets \$29.50 per month for total cell phone expenses without taxes. What is the maximum number of minutes Tamara could use her phone each month in order to stay within her budget?

1) 150
2) 271
3) 421
4) 692

109 Which value of n makes the expression $\frac{5n}{2n-1}$ undefined?

1) 1
2) 0
3) $-\frac{1}{2}$
4) $\frac{1}{2}$

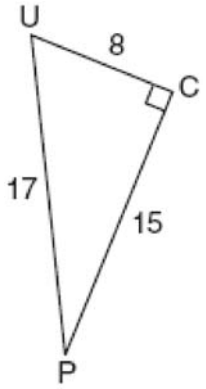

110 The diagram below shows right triangle UPC.

Which ratio represents the sine of $\angle U$?

1) $\frac{15}{8}$
2) $\frac{15}{17}$
3) $\frac{8}{15}$
4) $\frac{8}{17}$

111 What is an equation of the line that passes through the point $(4,-6)$ and has a slope of -3?

1) $y=-3x+6$
2) $y=-3x-6$
3) $y=-3x+10$
4) $y=-3x+14$

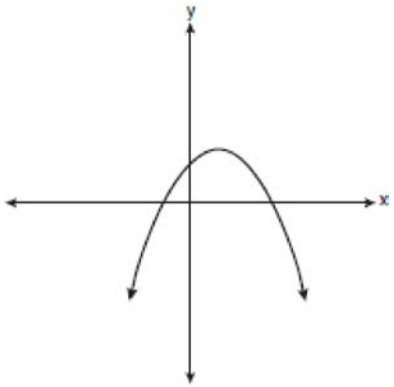

112 Which type of graph is shown in the diagram below?

1) absolute value
2) exponential
3) linear
4) quadratic

113 The length of a rectangular window is 5 feet more than its width, w. The area of the window is 36 square feet. Which equation could be used to find the dimensions of the window?

1) $w^2 + 5w + 36 = 0$
2) $w^2 - 5w - 36 = 0$
3) $w^2 - 5w + 36 = 0$
4) $w^2 + 5w - 36 = 0$

114 Ryan estimates the measurement of the volume of a popcorn container to be 282 cubic inches. The actual volume of the popcorn container is 289 cubic inches. What is the relative error of Ryan's measurement to the *nearest thousandth*?

1) 0.024
2) 0.025
3) 0.096
4) 1.025

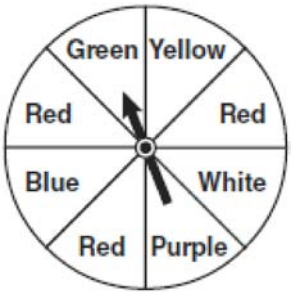

115 The spinner below is divided into eight equal regions and is spun once. What is the probability of *not* getting red?

1) $\frac{3}{5}$
2) $\frac{3}{8}$
3) $\frac{5}{8}$
4) $\frac{7}{8}$

116 What is the slope of the line that passes through the points $(-6, 1)$ and $(4, -4)$?

1) -2
2) 2
3) $-\frac{1}{2}$
4) $\frac{1}{2}$

117 What are the roots of the equation $x^2 - 7x + 6 = 0$?

1) 1 and 7
2) –1 and 7
3) –1 and –6
4) 1 and 6

118 Given:
$A = \{\text{All even integers from 2 to 20, inclusive}\}$
$B = \{10, 12, 14, 16, 18\}$
What is the complement of set B within the universe of set A?
1) $\{4, 6, 8\}$
2) $\{2, 4, 6, 8\}$
3) $\{4, 6, 8, 20\}$
4) $\{2, 4, 6, 8, 20\}$

119 What is half of 2^6?
1) 1^3
2) 1^6
3) 2^3
4) 2^5

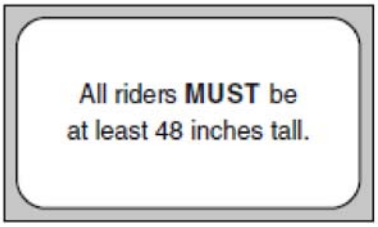

120 The sign shown below is posted in front of a roller coaster ride at the Wadsworth County Fairgrounds.

If h represents the height of a rider in inches, what is a correct translation of the statement on this sign?
1) $h < 48$
2) $h > 48$
3) $h \le 48$
4) $h \ge 48$

121 The set $\{1, 2, 3, 4\}$ is equivalent to
1) $\{x \mid 1 < x < 4, \text{ where } x \text{ is a whole number}\}$
2) $\{x \mid 0 < x < 4, \text{ where } x \text{ is a whole number}\}$
3) $\{x \mid 0 < x \le 4, \text{ where } x \text{ is a whole number}\}$
4) $\{x \mid 1 < x \le 4, \text{ where } x \text{ is a whole number}\}$

122 To calculate the volume of a small wooden cube, Ezra measured an edge of the cube as 2 cm. The actual length of the edge of Ezra's cube is 2.1 cm. What is the relative error in his volume calculation to the *nearest hundredth*?
1) 0.13
2) 0.14
3) 0.15
4) 0.16

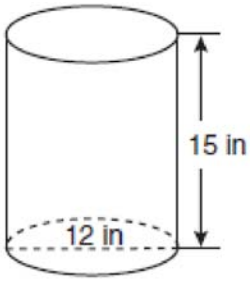

123 A cylindrical container has a diameter of 12 inches and a height of 15 inches, as illustrated in the diagram below.

(Not drawn to scale)

What is the volume of this container to the *nearest tenth* of a cubic inch?
1) 6,785.8
2) 4,241.2
3) 2,160.0
4) 1,696.5

124 Antwaan leaves a cup of hot chocolate on the counter in his kitchen. Which graph is the best representation of the change in temperature of his hot chocolate over time?

1) 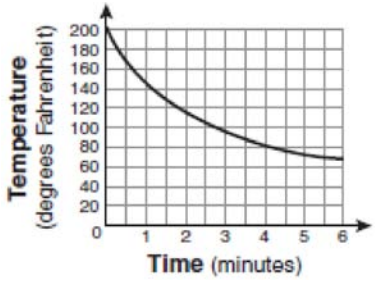

2) 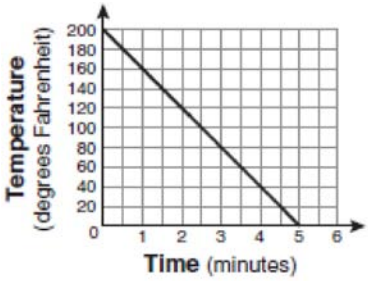

3) 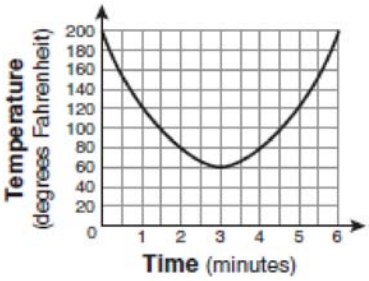

4) 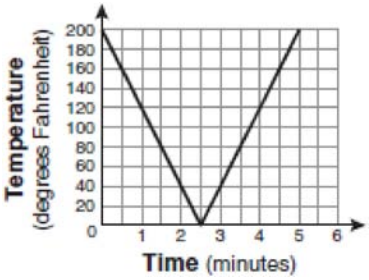

125 The table below shows a cumulative frequency distribution of runners' ages.

Cumulative Frequency Distribution of Runners' Ages

Age Group	Total
20–29	8
20–39	18
20–49	25
20–59	31
20–69	35

According to the table, how many runners are in their forties?
1) 25
2) 10
3) 7
4) 6

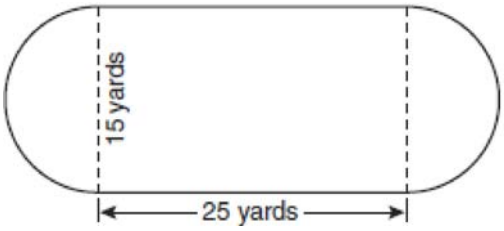

126 A playground in a local community consists of a rectangle and two semicircles, as shown in the diagram below.

Which expression represents the amount of fencing, in yards, that would be needed to completely enclose the playground?
1) $15\pi + 50$
2) $15\pi + 80$
3) $30\pi + 50$
4) $30\pi + 80$

127 Which graph represents a function?

1) 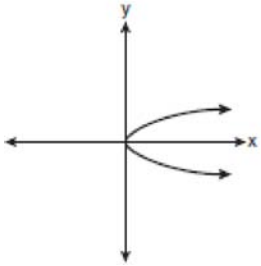

2) 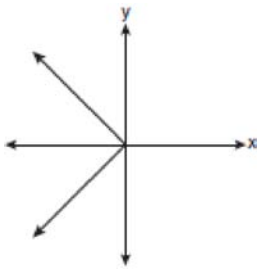

3) 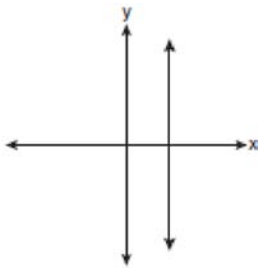

4) 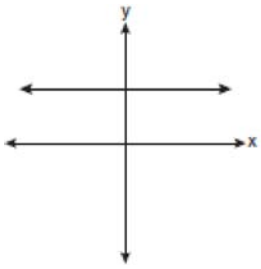

128 Which equation represents a line parallel to the x-axis?
1) $y = -5$
2) $y = -5x$
3) $x = 3$
4) $x = 3y$

129 Which expression is equivalent to $9x^2 - 16$?
1) $(3x+4)(3x-4)$
2) $(3x-4)(3x-4)$
3) $(3x+8)(3x-8)$
4) $(3x-8)(3x-8)$

130 Mrs. Smith wrote "Eight less than three times a number is greater than fifteen" on the board. If x represents the number, which inequality is a correct translation of this statement?
1) $3x - 8 > 15$
2) $3x - 8 < 15$
3) $8 - 3x > 15$
4) $8 - 3x < 15$

131 The length of the hypotenuse of a right triangle is 34 inches and the length of one of its legs is 16 inches. What is the length, in inches, of the other leg of this right triangle?
1) 16
2) 18
3) 25
4) 30

132 Which value of x makes the expression $\frac{x+4}{x-3}$ undefined?
1) –4
2) –3
3) 3
4) 0

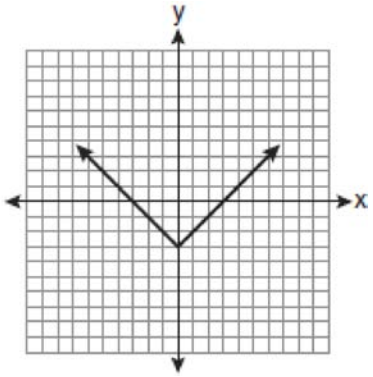

133 Which equation is represented by the graph below?

1) $y = x^2 - 3$
2) $y = (x-3)^2$
3) $y = |x| - 3$
4) $y = |x-3|$

134 What is the product of $\frac{x^2-1}{x+1}$ and $\frac{x+3}{3x-3}$ expressed in simplest form?
1) x
2) $\frac{x}{3}$
3) $x+3$
4) $\frac{x+3}{3}$

135 Which ordered pair is in the solution set of the system of equations $y = -x + 1$ and $y = x^2 + 5x + 6$?
1) $(-5,-1)$
2) $(-5,6)$
3) $(5,-4)$
4) $(5,2)$

136 Which situation should be analyzed using bivariate data?
1) Ms. Saleem keeps a list of the amount of time her daughter spends on her social studies homework.
2) Mr. Benjamin tries to see if his students' shoe sizes are directly related to their heights.
3) Mr. DeStefan records his customers' best video game scores during the summer.
4) Mr. Chan keeps track of his daughter's algebra grades for the quarter.

137 Which interval notation represents the set of all numbers from 2 through 7, inclusive?
1) $(2,7]$
2) $(2,7)$
3) $[2,7)$
4) $[2,7]$

138 If $a + ar = b + r$, the value of a in terms of b and r can be expressed as
1) $\frac{b}{r} + 1$
2) $\frac{1+b}{r}$
3) $\frac{b+r}{1+r}$
4) $\frac{1+b}{r+b}$

139 Factored, the expression $16x^2 - 25y^2$ is equivalent to
1) $(4x-5y)(4x+5y)$
2) $(4x-5y)(4x-5y)$
3) $(8x-5y)(8x+5y)$
4) $(8x-5y)(8x-5y)$

140 What is the solution set of $\frac{x+2}{x-2}=\frac{-3}{x}$?
1) $\{-2,3\}$
2) $\{-3,-2\}$
3) $\{-1,6\}$
4) $\{-6,1\}$

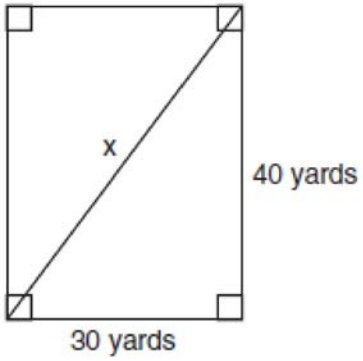

141 Tanya runs diagonally across a rectangular field that has a length of 40 yards and a width of 30 yards, as shown in the diagram below.

What is the length of the diagonal, in yards, that Tanya runs?
1) 50
2) 60
3) 70
4) 80

142 What is the product of $-3x^2y$ and $(5xy^2+xy)$?
1) $-15x^3y^3-3x^3y^2$
2) $-15x^3y^3-3x^3y$
3) $-15x^2y^2-3x^2y$
4) $-15x^3y^3+xy$

143 Consider the set of integers greater than -2 and less than 6. A subset of this set is the positive factors of 5. What is the complement of this subset?
1) $\{0,2,3,4\}$
2) $\{-1,0,2,3,4\}$
3) $\{-2,-1,0,2,3,4,6\}$
4) $\{-2,-1,0,1,2,3,4,5,6\}$

144 What is the product of 12 and 4.2×10^6 expressed in scientific notation?
1) 50.4×10^6
2) 50.4×10^7
3) 5.04×10^6
4) 5.04×10^7

145 Which equation represents a line parallel to the x-axis?
1) $x=5$
2) $y=10$
3) $x=\frac{1}{3}y$
4) $y=5x+17$

146 The set $\{11,12\}$ is equivalent to
1) $\{x\mid 11<x<12,\text{ where } x \text{ is an integer}\}$
2) $\{x\mid 11<x\le 12,\text{ where } x \text{ is an integer}\}$
3) $\{x\mid 10\le x<12,\text{ where } x \text{ is an integer}\}$
4) $\{x\mid 10<x\le 12,\text{ where } x \text{ is an integer}\}$

147 If $3ax + b = c$, then x equals
1) $c - b + 3a$
2) $c + b - 3a$
3) $\frac{c-b}{3a}$
4) $\frac{b-c}{3a}$

148 For which value of x is $\frac{x-3}{x^2-4}$ undefined?
1) –2
2) 0
3) 3
4) 4

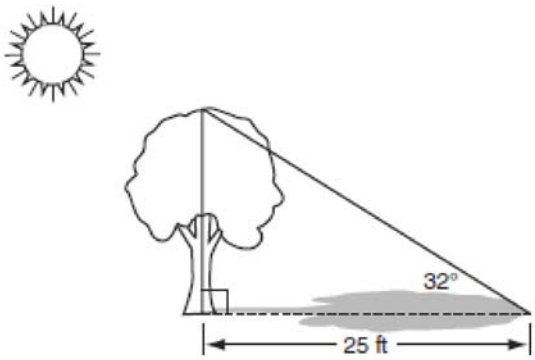

149 A tree casts a 25-foot shadow on a sunny day, as shown in the diagram below.

If the angle of elevation from the tip of the shadow to the top of the tree is 32°, what is the height of the tree to the *nearest tenth of a foot*?
1) 13.2
2) 15.6
3) 21.2
4) 40.0

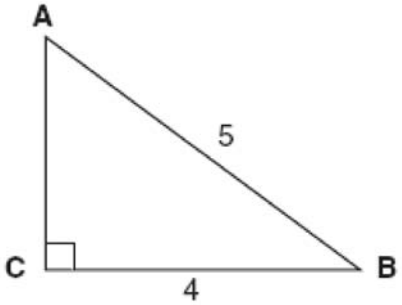

150 Which equation could be used to find the measure of one acute angle in the right triangle shown below?

1) $\sin A = \frac{4}{5}$
2) $\tan A = \frac{5}{4}$
3) $\cos B = \frac{5}{4}$
4) $\tan B = \frac{4}{5}$

151 When $4x^2 + 7x - 5$ is subtracted from $9x^2 - 2x + 3$, the result is
1) $5x^2 + 5x - 2$
2) $5x^2 - 9x + 8$
3) $-5x^2 + 5x - 2$
4) $-5x^2 + 9x - 8$

152 Cassandra bought an antique dresser for $500. If the value of her dresser increases 6% annually, what will be the value of Cassandra's dresser at the end of 3 years to the *nearest dollar*?
1) $415
2) $590
3) $596
4) $770

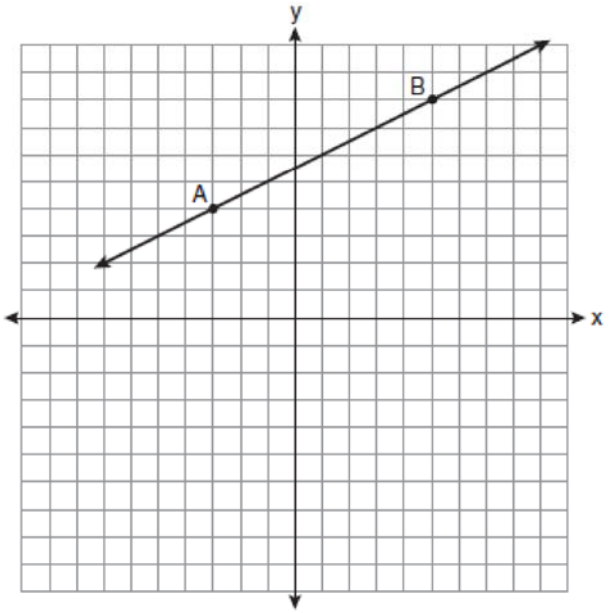

153 In the diagram below, what is the slope of the line passing through points *A* and *B*?

1) -2
2) 2
3) $-\frac{1}{2}$
4) $\frac{1}{2}$

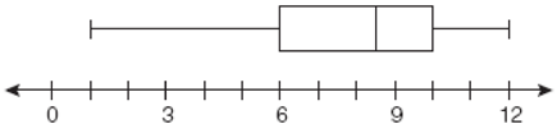

154 What is the value of the third quartile shown on the box-and-whisker plot below?

1) 6
2) 8.5
3) 10
4) 12

155 Which scatter plot shows the relationship between *x* and *y* if *x* represents a student score on a test and *y* represents the number of incorrect answers a student received on the same test?

1)
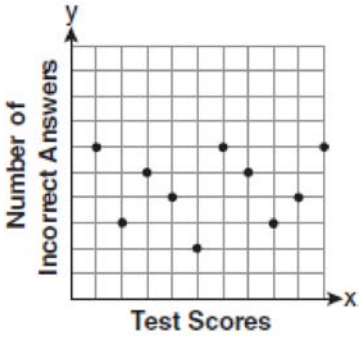

2)
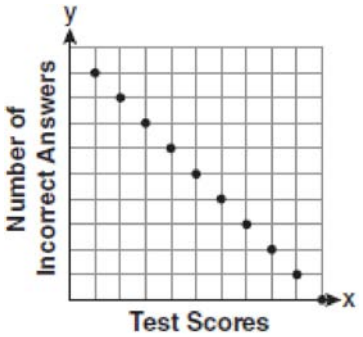

3)
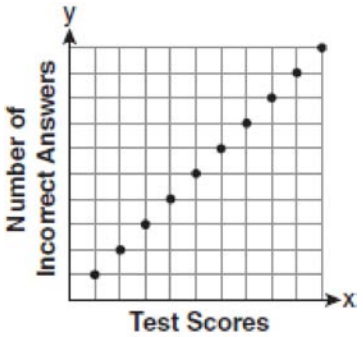

4)
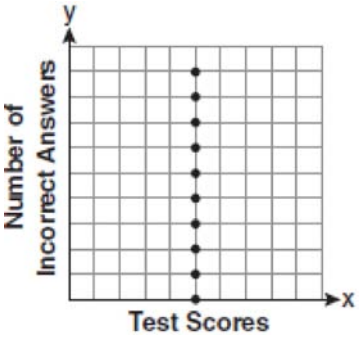

156 Given:
Set $A = \{(-2,-1),(-1,0),(1,8)\}$
Set $B = \{(-3,-4),(-2,-1),(-1,2),(1,8)\}$.
What is the intersection of sets A and B?
1) $\{(1,8)\}$
2) $\{(-2,-1)\}$
3) $\{(-2,-1),(1,8)\}$
4) $\{(-3,-4),(-2,-1),(-1,2),(-1,0),(1,8)\}$

157 Which relationship can best be described as causal?
1) height and intelligence
2) shoe size and running speed
3) number of correct answers on a test and test score
4) number of students in a class and number of students with brown hair

158 The New York Volleyball Association invited 64 teams to compete in a tournament. After each round, half of the teams were eliminated. Which equation represents the number of teams, t, that remained in the tournament after r rounds?
1) $t = 64(r)^{0.5}$
2) $t = 64(-0.5)^r$
3) $t = 64(1.5)^r$
4) $t = 64(0.5)^r$

159 What are the vertex and axis of symmetry of the parabola $y = x^2 - 16x + 63$?
1) vertex: $(8,-1)$; axis of symmetry: $x = 8$
2) vertex: $(8,1)$; axis of symmetry: $x = 8$
3) vertex: $(-8,-1)$; axis of symmetry: $x = -8$
4) vertex: $(-8,1)$; axis of symmetry: $x = -8$

160 At Genesee High School, the sophomore class has 60 more students than the freshman class. The junior class has 50 fewer students than twice the students in the freshman class. The senior class is three times as large as the freshman class. If there are a total of 1,424 students at Genesee High School, how many students are in the freshman class?
1) 202
2) 205
3) 235
4) 236

161 Which value of x is in the solution set of the inequality $-2x + 5 > 17$?
1) -8
2) -6
3) -4
4) 12

162 Which statement is true about the data set 3, 4, 5, 6, 7, 7, 10?
1) mean = mode
2) mean > mode
3) mean = median
4) mean < median

163 Which relation represents a function?
1) $\{(0,3),(2,4),(0,6)\}$
2) $\{(-7,5),(-7,1),(-10,3),(-4,3)\}$
3) $\{(2,0),(6,2),(6,-2)\}$
4) $\{(-6,5),(-3,2),(1,2),(6,5)\}$

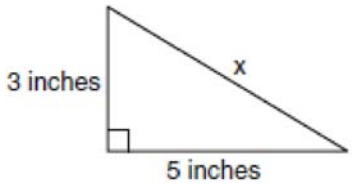

164 What is the value of x, in inches, in the right triangle below?

1) $\sqrt{15}$
2) 8
3) $\sqrt{34}$
4) 4

165 Which expression represents $\frac{25x-125}{x^2-25}$ in simplest form?

1) $\frac{5}{x}$
2) $\frac{-5}{x}$
3) $\frac{25}{x-5}$
4) $\frac{25}{x+5}$

166 Which equation represents a line that is parallel to the line $y = 3 - 2x$?

1) $4x + 2y = 5$
2) $2x + 4y = 1$
3) $y = 3 - 4x$
4) $y = 4x - 2$

167 The expression $6\sqrt{50} + 6\sqrt{2}$ written in simplest radical form is

1) $6\sqrt{52}$
2) $12\sqrt{52}$
3) $17\sqrt{2}$
4) $36\sqrt{2}$

168 An example of an algebraic expression is

1) $\frac{2x+3}{7} = \frac{13}{x}$
2) $(2x+1)(x-7)$
3) $4x - 1 = 4$
4) $x = 2$

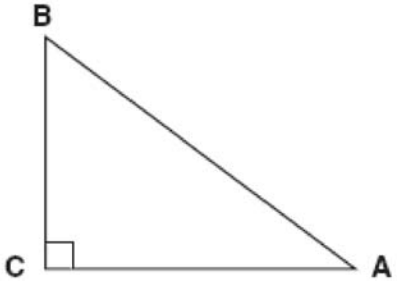

169 In the diagram of $\triangle ABC$ shown below, $BC = 10$ and $AB = 16$.

To the *nearest tenth of a degree*, what is the measure of the largest acute angle in the triangle?

1) 32.0
2) 38.7
3) 51.3
4) 90.0

170 Julia went to the movies and bought one jumbo popcorn and two chocolate chip cookies for $5.00. Marvin went to the same movie and bought one jumbo popcorn and four chocolate chip cookies for $6.00. How much does one chocolate chip cookie cost?
1) $0.50
2) $0.75
3) $1.00
4) $2.00

171 What is $\frac{\sqrt{32}}{4}$ expressed in simplest radical form?
1) $\sqrt{2}$
2) $4\sqrt{2}$
3) $\sqrt{8}$
4) $\frac{\sqrt{8}}{2}$

172 The equations $5x+2y=48$ and $3x+2y=32$ represent the money collected from school concert ticket sales during two class periods. If x represents the cost for each adult ticket and y represents the cost for each student ticket, what is the cost for each adult ticket?
1) $20
2) $10
3) $8
4) $4

173 Which expression is equivalent to $(3x^2)^3$?
1) $9x^5$
2) $9x^6$
3) $27x^5$
4) $27x^6$

174 For 10 days, Romero kept a record of the number of hours he spent listening to music. The information is shown in the table below.

Day	1	2	3	4	5	6	7	8	9	10
Hours	9	3	2	6	8	6	10	4	5	2

Which scatter plot shows Romero's data graphically?

1) 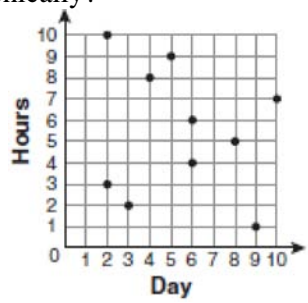

2) 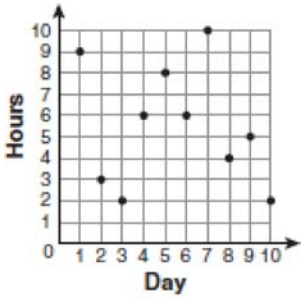

3) 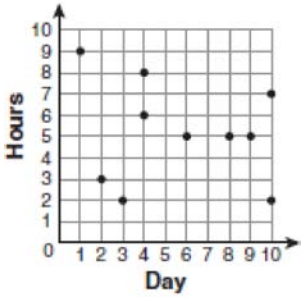

4) 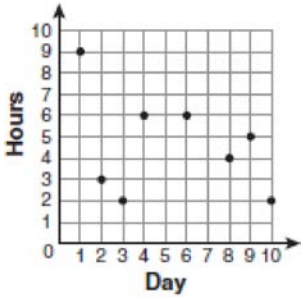

175 The expression $x^2 - 16$ is equivalent to
1) $(x+2)(x-8)$
2) $(x-2)(x+8)$
3) $(x+4)(x-4)$
4) $(x+8)(x-8)$

176 Which data table represents univariate data?

1)

Side Length of a Square	Area of Square
2	4
3	9
4	16
5	25

2)

Hours Worked	Pay
20	$160
25	$200
30	$240
35	$280

3)

Age Group	Frequency
20–29	9
30–39	7
40–49	10
50–59	4

4)

People	Number of Fingers
2	20
3	30
4	40
5	50

177 Which property is illustrated by the equation $ax + ay = a(x+y)$?
1) associative
2) commutative
3) distributive
4) identity

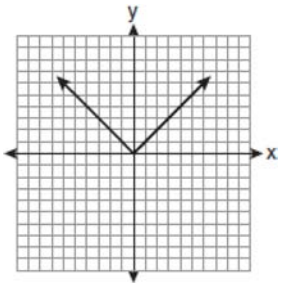

178 The graph of the equation $y = |x|$ is shown in the diagram below.

Which diagram could represent a graph of the equation $y = a|x|$ when $-1 < a < 0$?

1) 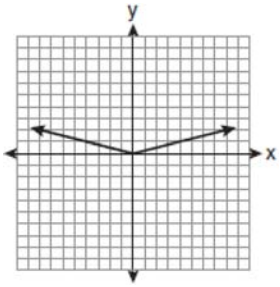

2) 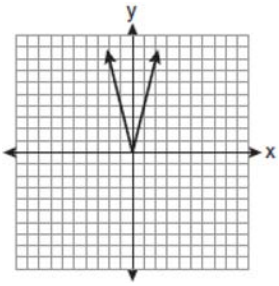

3) 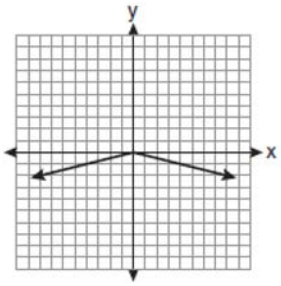

4) 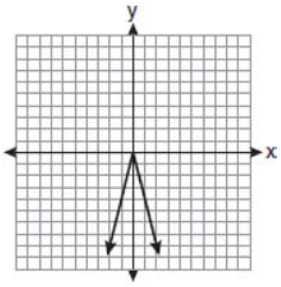

179 If the speed of sound is 344 meters per second, what is the approximate speed of sound, in meters per hour?

60 seconds = 1 minute
60 minutes = 1 hour

1) 20,640
2) 41,280
3) 123,840
4) 1,238,400

180 What is $\sqrt{32}$ expressed in simplest radical form?
1) $16\sqrt{2}$
2) $4\sqrt{2}$
3) $4\sqrt{8}$
4) $2\sqrt{8}$

181 John is going to line up his four golf trophies on a shelf in his bedroom. How many different possible arrangements can he make?
1) 24
2) 16
3) 10
4) 4

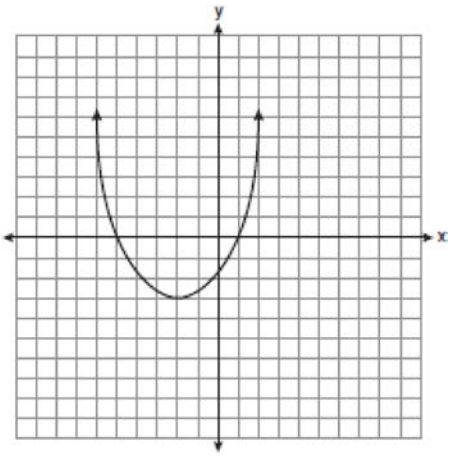

182 What are the vertex and the axis of symmetry of the parabola shown in the diagram below?

1) The vertex is (–2,–3), and the axis of symmetry is $x = -2$.
2) The vertex is (–2,–3), and the axis of symmetry is $y = -2$.
3) The vertex is (–3,–2), and the axis of symmetry is $y = -2$.
4) The vertex is (–3,–2), and the axis of symmetry is $x = -2$.

183 What is the slope of the line that passes through the points (–5,4) and (15,–4)?

1) $-\frac{2}{5}$
2) 0
3) $-\frac{5}{2}$
4) undefined

184 Marie currently has a collection of 58 stamps. If she buys s stamps each week for w weeks, which expression represents the total number of stamps she will have?

1) $58sw$
2) $58 + sw$
3) $58s + w$
4) $58 + s + w$

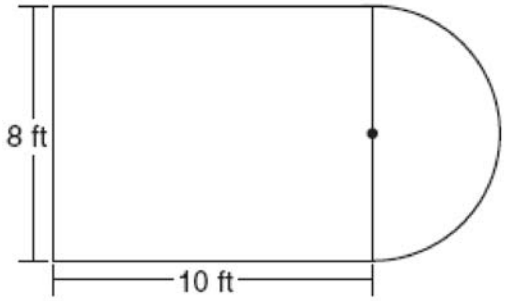

185 Luis is going to paint a basketball court on his driveway, as shown in the diagram below. This basketball court consists of a rectangle and a semicircle.

Which expression represents the area of this basketball court, in square feet?

1) 80
2) $80 + 8\pi$
3) $80 + 16\pi$
4) $80 + 64\pi$

186 Which graph represents a linear function?

1) 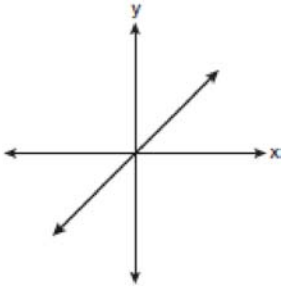

2) 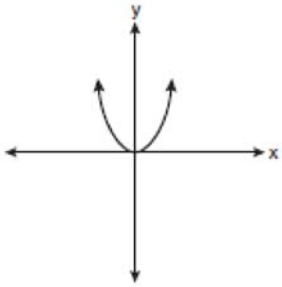

3) 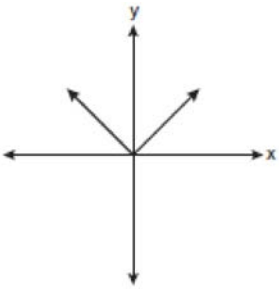

4) 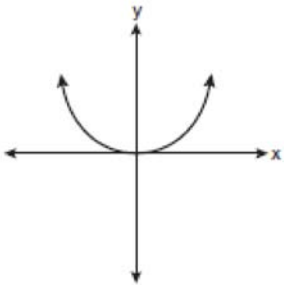

187 What is the quotient of 8.05×10^6 and 3.5×10^2?
1) 2.3×10^3
2) 2.3×10^4
3) 2.3×10^8
4) 2.3×10^{12}

188 Debbie solved the linear equation $3(x+4)-2=16$ as follows:

[Line 1] $3(x+4)-2=16$

[Line 2] $3(x+4)=18$

[Line 3] $3x+4=18$

[Line 4] $3x=14$

[Line 5] $x=4\frac{2}{3}$

She made an error between lines
1) 1 and 2
2) 2 and 3
3) 3 and 4
4) 4 and 5

189 A bag contains eight green marbles, five white marbles, and two red marbles. What is the probability of drawing a red marble from the bag?
1) $\frac{1}{15}$
2) $\frac{2}{15}$
3) $\frac{2}{13}$
4) $\frac{13}{15}$

190 The faces of a cube are numbered from 1 to 6. If the cube is rolled once, which outcome is *least* likely to occur?
1) rolling an odd number
2) rolling an even number
3) rolling a number less than 6
4) rolling a number greater than 4

191 How many square inches of wrapping paper are needed to entirely cover a box that is 2 inches by 3 inches by 4 inches?
1) 18
2) 24
3) 26
4) 52

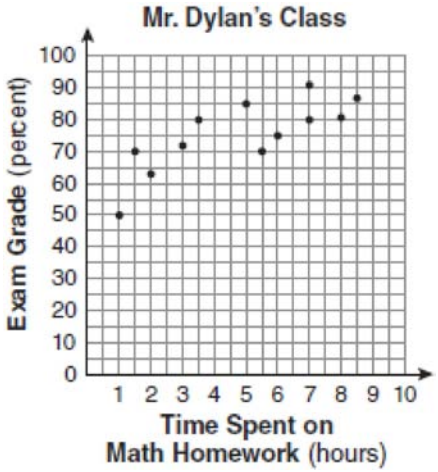

192 The number of hours spent on math homework each week and the final exam grades for twelve students in Mr. Dylan's algebra class are plotted below.

Based on a line of best fit, which exam grade is the best prediction for a student who spends about 4 hours on math homework each week?
1) 62
2) 72
3) 82
4) 92

193 Which value of x is the solution of $\frac{2x}{5}+\frac{1}{3}=\frac{7x-2}{15}$?
1) $\frac{3}{5}$
2) $\frac{31}{26}$
3) 3
4) 7

194 Solve for x: $\frac{3}{5}(x+2)=x-4$
1) 8
2) 13
3) 15
4) 23

195 Which value of x is a solution of $\frac{5}{x}=\frac{x+13}{6}$?
1) -2
2) -3
3) -10
4) -15

196 Which value of p is the solution of $5p-1=2p+20$?
1) $\frac{19}{7}$
2) $\frac{19}{3}$
3) 3
4) 7

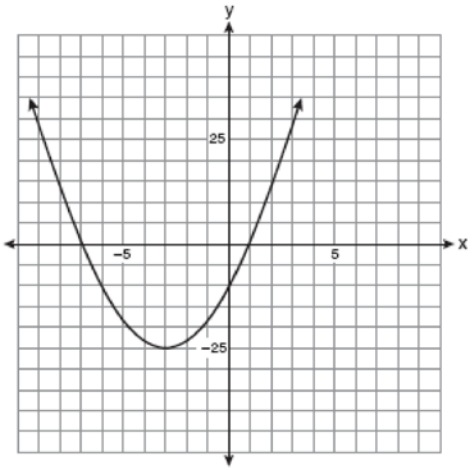

197 Which equation represents the axis of symmetry of the graph of the parabola below?

1) $y = -3$
2) $x = -3$
3) $y = -25$
4) $x = -25$

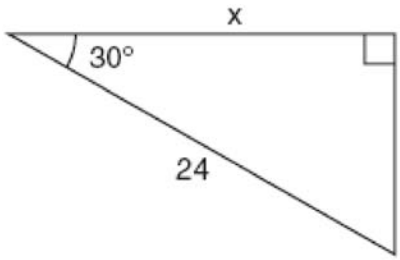

198 In the right triangle shown in the diagram below, what is the value of x to the *nearest whole number*?

1) 12
2) 14
3) 21
4) 28

199 On a certain day in Toronto, Canada, the temperature was 15° Celsius (C). Using the formula $F = \frac{9}{5}C + 32$, Peter converts this temperature to degrees Fahrenheit (F). Which temperature represents 15°C in degrees Fahrenheit?
1) –9
2) 35
3) 59
4) 85

200 Students in a ninth grade class measured their heights, h, in centimeters. The height of the shortest student was 155 cm, and the height of the tallest student was 190 cm. Which inequality represents the range of heights?
1) $155 < h < 190$
2) $155 \le h \le 190$
3) $h \ge 155$ or $h \le 190$
4) $h > 155$ or $h < 190$

201 It takes Tammy 45 minutes to ride her bike 5 miles. At this rate, how long will it take her to ride 8 miles?
1) 0.89 hour
2) 1.125 hours
3) 48 minutes
4) 72 minutes

202 Which ordered pair is a solution of the system of equations $y = x^2 - x - 20$ and $y = 3x - 15$?
1) $(-5,-30)$
2) $(-1,-18)$
3) $(0,5)$
4) $(5,-1)$

203 Which expression represents $\frac{x^2-2x-15}{x^2+3x}$ in simplest form?
1) -5
2) $\frac{x-5}{x}$
3) $\frac{-2x-5}{x}$
4) $\frac{-2x-15}{3x}$

204 Which ordered pair is a solution to the system of equations $y=x$ and $y=x^2-2$?
1) $(-2,-2)$
2) $(-1,1)$
3) $(0,0)$
4) $(2,2)$

205 The value of the expression $-|a-b|$ when $a=7$ and $b=-3$ is
1) -10
2) 10
3) -4
4) 4

206 The sum of two numbers is 47, and their difference is 15. What is the larger number?
1) 16
2) 31
3) 32
4) 36

207 What is an equation for the line that passes through the coordinates (2,0) and (0,3)?
1) $y=-\frac{3}{2}x+3$
2) $y=-\frac{3}{2}x-3$
3) $y=-\frac{2}{3}x+2$
4) $y=-\frac{2}{3}x-2$

208 Which equation represents a line parallel to the graph of $2x-4y=16$?
1) $y=\frac{1}{2}x-5$
2) $y=-\frac{1}{2}x+4$
3) $y=-2x+6$
4) $y=2x+8$

209 Nicole's aerobics class exercises to fast-paced music. If the rate of the music is 120 beats per minute, how many beats would there be in a class that is 0.75 hour long?
1) 90
2) 160
3) 5,400
4) 7,200

210 What is the sum of $\frac{d}{2}$ and $\frac{2d}{3}$ expressed in simplest form?
1) $\frac{3d}{5}$
2) $\frac{3d}{6}$
3) $\frac{7d}{5}$
4) $\frac{7d}{6}$

Integrated Algebra 2 Point Regents Exam Questions

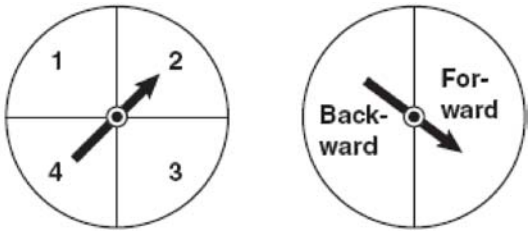

211 Brianna is using the two spinners shown below to play her new board game. She spins the arrow on each spinner once. Brianna uses the first spinner to determine how many spaces to move. She uses the second spinner to determine whether her move from the first spinner will be forward or backward.

Find the probability that Brianna will move *fewer than* four spaces and *backward*.

212 Clayton has three fair coins. Find the probability that he gets two tails and one head when he flips the three coins.

213 Determine how many three-letter arrangements are possible with the letters *A*, *N*, *G*, *L*, and *E* if no letter may be repeated.

214 Twelve players make up a high school basketball team. The team jerseys are numbered 1 through 12. The players wearing the jerseys numbered 3, 6, 7, 8, and 11 are the only players who start a game. Using set notation, list the complement of this subset.

215 Factor completely: $4x^3 - 36x$

216 Simplify: $\dfrac{27k^5m^8}{(4k^3)(9m^2)}$

217 The table below represents the number of hours a student worked and the amount of money the student earned.

Number of Hours (h)	Dollars Earned (d)
8	$50.00
15	$93.75
19	$118.75
30	$187.50

Write an equation that represents the number of dollars, d, earned in terms of the number of hours, h, worked. Using this equation, determine the number of dollars the student would earn for working 40 hours.

218 Some books are laid on a desk. Two are English, three are mathematics, one is French, and four are social studies. Theresa selects an English book and Isabelle then selects a social studies book. Both girls take their selections to the library to read. If Truman then selects a book at random, what is the probability that he selects an English book?

219 Jon is buying tickets for himself for two concerts. For the jazz concert, 4 tickets are available in the front row, and 32 tickets are available in the other rows. For the orchestra concert, 3 tickets are available in the front row, and 23 tickets are available in the other rows. Jon is randomly assigned one ticket for each concert. Determine the concert for which he is more likely to get a front-row ticket. Justify your answer.

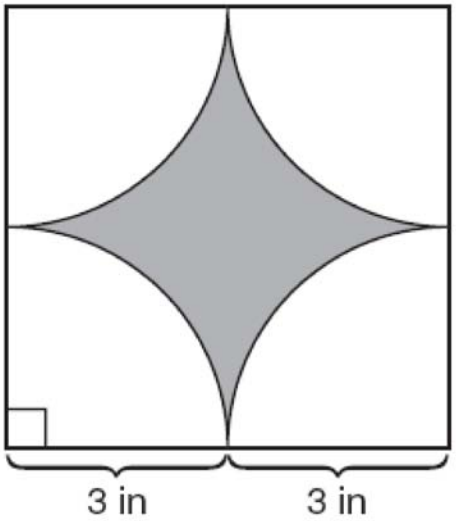

220 A designer created the logo shown below. The logo consists of a square and four quarter-circles of equal size.

Express, in terms of π, the exact area, in square inches, of the shaded region.

221 In a game of ice hockey, the hockey puck took 0.8 second to travel 89 feet to the goal line. Determine the average speed of the puck in feet per second.

222 Tom drove 290 miles from his college to home and used 23.2 gallons of gasoline. His sister, Ann, drove 225 miles from her college to home and used 15 gallons of gasoline. Whose vehicle had better gas mileage? Justify your answer.

223 Chad complained to his friend that he had five equations to solve for homework. Are all of the homework problems equations? Justify your answer.

Math Homework

1. $3x^2 \cdot 2x^4$
2. $5 - 2x = 3x$
3. $3(2x + 7)$
4. $7x^2 + 2x - 3x^2 - 9$
5. $\frac{2}{3} = \frac{x+2}{6}$

Name *Chad*

224 Angela wants to purchase carpeting for her living room. The dimensions of her living room are 12 feet by 12 feet. If carpeting is sold by the square yard, determine how many square yards of carpeting she must purchase.

3 feet = 1 yard
9 square feet = 1 square yard

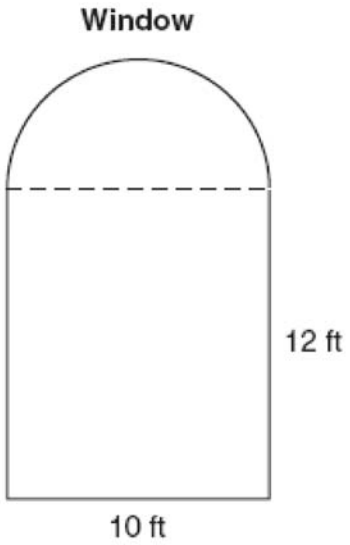

225 A window is made up of a single piece of glass in the shape of a semicircle and a rectangle, as shown in the diagram below. Tess is decorating for a party and wants to put a string of lights all the way around the outside edge of the window.

To the *nearest foot*, what is the length of the string of lights that Tess will need to decorate the window?

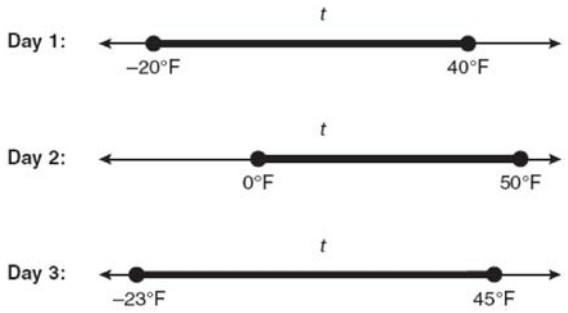

226 Maureen tracks the range of outdoor temperatures over three days. She records the following information.

Express the intersection of the three sets as an inequality in terms of temperature, t.

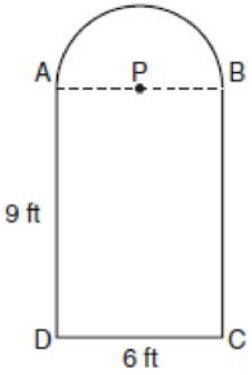

227 Serena's garden is a rectangle joined with a semicircle, as shown in the diagram below. Line segment AB is the diameter of semicircle P. Serena wants to put a fence around her garden.

Calculate the length of fence Serena needs to the *nearest tenth of a foot*.

228 In right triangle ABC, $AB = 20$, $AC = 12$, $BC = 16$, and $m\angle C = 90$. Find, to the *nearest degree*, the measure of $\angle A$.

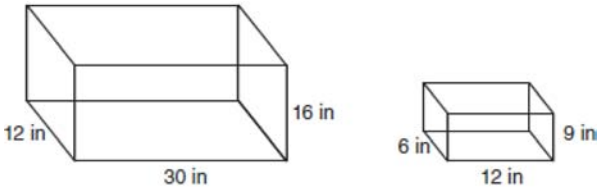

229 The diagram below represents Joe's two fish tanks.

Joe's larger tank is completely filled with water. He takes water from it to completely fill the small tank. Determine how many cubic inches of water will remain in the larger tank.

230 Solve for g: $3 + 2g = 5g - 9$

231 Express $5\sqrt{72}$ in simplest radical form.

Integrated Algebra 3 Point Regents Exam Questions

232 The chart below compares two runners.

Runner	Distance, in miles	Time, in hours
Greg	11	2
Dave	16	3

Based on the information in this chart, state which runner has the faster rate. Justify your answer.

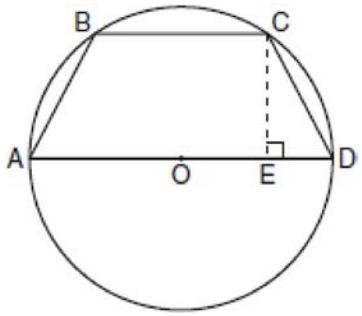

233 In the diagram below, the circumference of circle O is 16π inches. The length of $\overline{BC}$ is three-quarters of the length of diameter $\overline{AD}$ and $CE = 4$ inches. Calculate the area, in square inches, of trapezoid $ABCD$.

234 Write an equation that represents the line that passes through the points (5,4) and (–5,0).

235 Perform the indicated operation and simplify:

$$\frac{3x+6}{4x+12} \div \frac{x^2-4}{x+3}$$

236 Find the roots of the equation $x^2 - x = 6$ algebraically.

237 A bank is advertising that new customers can open a savings account with a $3\frac{3}{4}\%$ interest rate compounded annually. Robert invests $5,000 in an account at this rate. If he makes no additional deposits or withdrawals on his account, find the amount of money he will have, to the *nearest cent*, after three years.

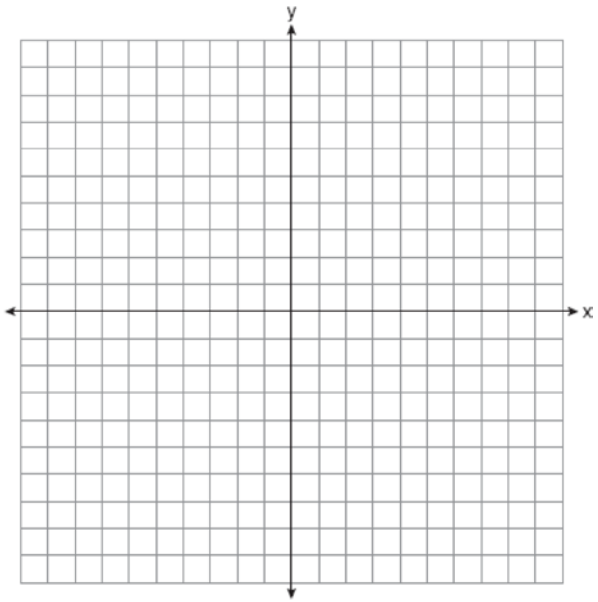

238 On the set of axes below, draw the graph of $y = 2^x$ over the interval $-1 \le x \le 3$. Will this graph ever intersect the x-axis? Justify your answer.

239 Using his ruler, Howell measured the sides of a rectangular prism to be 5 cm by 8 cm by 4 cm. The actual measurements are 5.3 cm by 8.2 cm by 4.1 cm. Find Howell's relative error in calculating the volume of the prism, to the *nearest thousandth.*

240 The Hudson Record Store is having a going-out-of-business sale. CDs normally sell for \$18.00. During the first week of the sale, all CDs will sell for \$15.00. Written as a fraction, what is the rate of discount? What is this rate expressed as a percent? Round your answer to the *nearest hundredth of a percent*. During the second week of the sale, the same CDs will be on sale for 25% off the *original* price. What is the price of a CD during the second week of the sale?

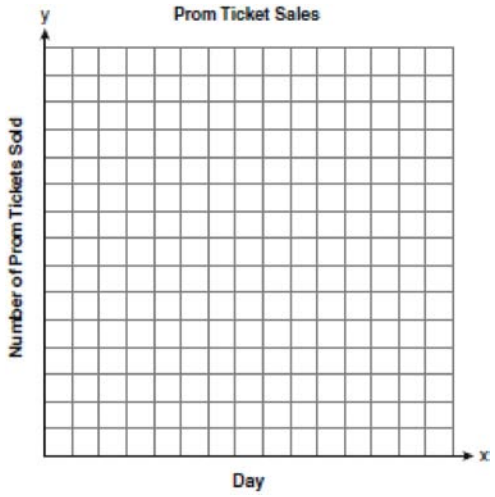

241 The table below shows the number of prom tickets sold over a ten-day period.

Prom Ticket Sales

Day (x)	1	2	5	7	10
Number of Prom Tickets Sold (y)	30	35	55	60	70

Plot these data points on the coordinate grid below. Use a consistent and appropriate scale. Draw a reasonable line of best fit and write its equation.

242 Express the product of $3\sqrt{20}(2\sqrt{5}-7)$ in simplest radical form.

243 Find algebraically the equation of the axis of symmetry and the coordinates of the vertex of the parabola whose equation is $y=-2x^2-8x+3$.

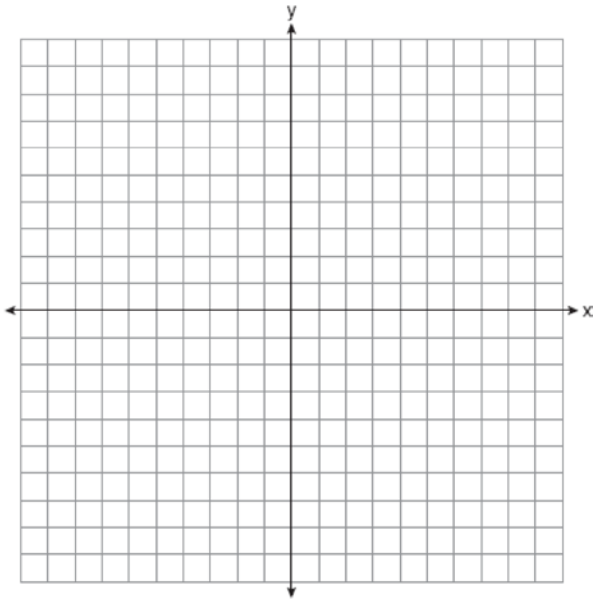

244 Graph the equation $y=x^2-2x-3$ on the accompanying set of axes. Using the graph, determine the roots of the equation $x^2-2x-3=0$.

245 A prom ticket at Smith High School is \$120. Tom is going to save money for the ticket by walking his neighbor's dog for \$15 per week. If Tom already has saved \$22, what is the minimum number of weeks Tom must walk the dog to earn enough to pay for the prom ticket?

246 Sarah measures her rectangular bedroom window for a new shade. Her measurements are 36 inches by 42 inches. The actual measurements of the window are 36.5 inches and 42.5 inches. Using the measurements that Sarah took, determine the number of square inches in the area of the window. Determine the number of square inches in the actual area of the window. Determine the relative error in calculating the area. Express your answer as a decimal to the *nearest thousandth*.

247 Peter begins his kindergarten year able to spell 10 words. He is going to learn to spell 2 new words every day. Write an inequality that can be used to determine how many days, *d*, it takes Peter to be able to spell *at least* 75 words. Use this inequality to determine the minimum number of whole days it will take for him to be able to spell *at least* 75 words.

248 Mr. Laub has three children: two girls (Sue and Karen) and one boy (David). After each meal, one child is chosen at random to wash dishes. If the same child can be chosen for both lunch and dinner, construct a tree diagram or list a sample space of all the possible outcomes of who will wash dishes after lunch and dinner on Saturday. Determine the probability that one boy and one girl will wash dishes after lunch and dinner on Saturday.

249 A soup can is in the shape of a cylinder. The can has a volume of $342\,\text{cm}^3$ and a diameter of 6 cm. Express the height of the can in terms of π. Determine the maximum number of soup cans that can be stacked on their base between two shelves if the distance between the shelves is exactly 36 cm. Explain your answer.

250 Ms. Mosher recorded the math test scores of six students in the table below.

Student	Student Score
Andrew	72
John	80
George	85
Amber	93
Betty	78
Roberto	80

Determine the mean of the student scores, to the *nearest tenth*. Determine the median of the student scores. Describe the effect on the mean and the median if Ms. Mosher adds 5 bonus points to each of the six students' scores.

251 At the end of week one, a stock had increased in value from \$5.75 a share to \$7.50 a share. Find the percent of increase at the end of week one to the *nearest tenth of a percent*. At the end of week two, the same stock had decreased in value from \$7.50 to \$5.75. Is the percent of decrease at the end of week two the same as the percent of increase at the end of week one? Justify your answer.

252 Hannah took a trip to visit her cousin. She drove 120 miles to reach her cousin's house and the same distance back home. It took her 1.2 hours to get halfway to her cousin's house. What was her average speed, in miles per hour, for the first 1.2 hours of the trip? Hannah's average speed for the remainder of the trip to her cousin's house was 40 miles per hour. How long, in hours, did it take her to drive the remaining distance? Traveling home along the same route, Hannah drove at an average rate of 55 miles per hour. After 2 hours her car broke down. How many miles was she from home?

Integrated Algebra 4 Point Regents Exam Questions

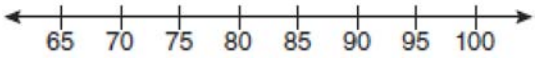

253 The test scores from Mrs. Gray's math class are shown below.

72, 73, 66, 71, 82, 85, 95, 85, 86, 89, 91, 92

Construct a box-and-whisker plot to display these data.

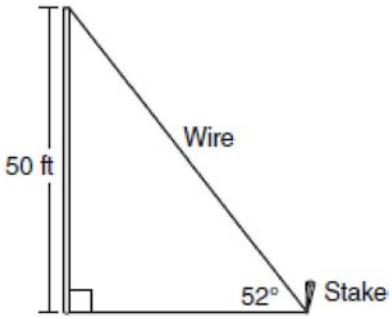

254 A stake is to be driven into the ground away from the base of a 50-foot pole, as shown in the diagram below. A wire from the stake on the ground to the top of the pole is to be installed at an angle of elevation of 52°.

How far away from the base of the pole should the stake be driven in, to the *nearest foot*? What will be the length of the wire from the stake to the top of the pole, to the *nearest foot*?

255 Find three consecutive positive even integers such that the product of the second and third integers is twenty more than ten times the first integer. [Only an algebraic solution can receive full credit.]

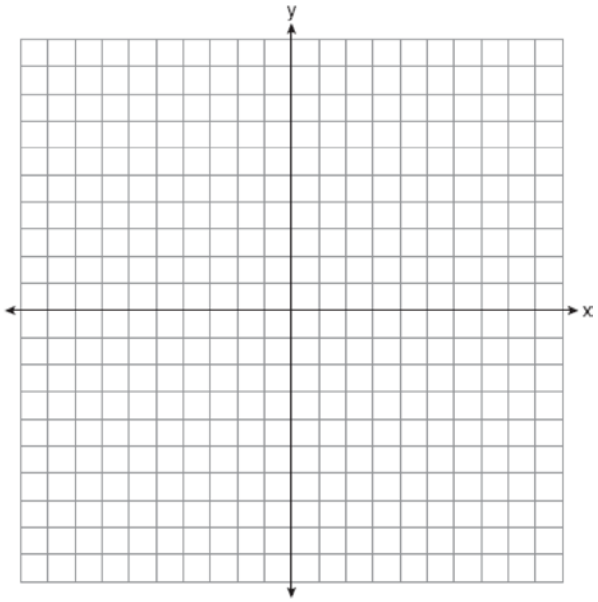

256 On the set of axes below, solve the following system of equations graphically and state the coordinates of all points in the solution set.

$$y = x^2 + 4x - 5$$

$$y = x - 1$$

257 Sophie measured a piece of paper to be 21.7 cm by 28.5 cm. The piece of paper is actually 21.6 cm by 28.4 cm. Determine the number of square centimeters in the area of the piece of paper using Sophie's measurements. Determine the number of square centimeters in the actual area of the piece of paper. Determine the relative error in calculating the area. Express your answer as a decimal to the *nearest thousandth*. Sophie does not think there is a significant amount of error. Do you agree or disagree? Justify your answer.

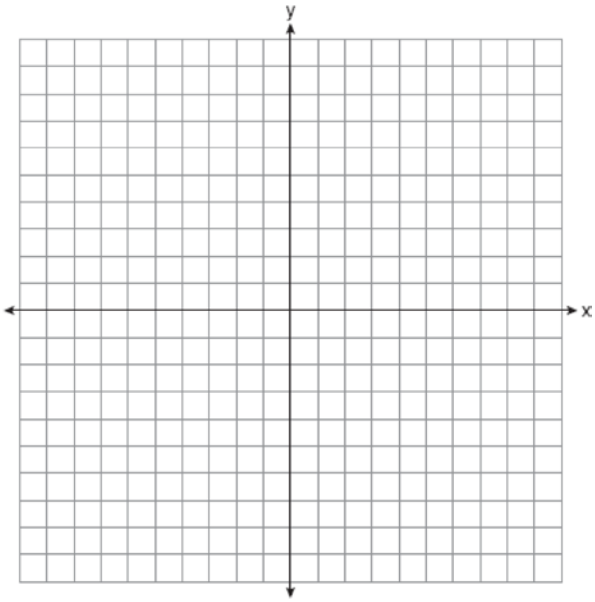

258 On the set of axes below, graph the following system of inequalities and state the coordinates of a point in the solution set.

$$2x - y \geq 6$$

$$x > 2$$

259 A contractor needs 54 square feet of brick to construct a rectangular walkway. The length of the walkway is 15 feet more than the width. Write an equation that could be used to determine the dimensions of the walkway. Solve this equation to find the length and width, in feet, of the walkway.

260 Express in simplest form: $\frac{2x^2 - 8x - 42}{6x^2} \div \frac{x^2 - 9}{x^2 - 3x}$

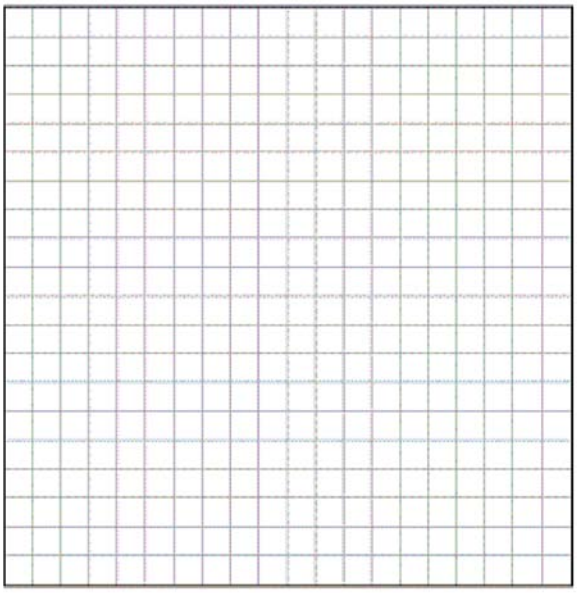

261 The Fahrenheit temperature readings on 30 April mornings in Stormville, New York, are shown below.

41°, 58°, 61°, 54°, 49°, 46°, 52°, 58°, 67°, 43°, 47°, 60°, 52°, 58°, 48°,
44°, 59°, 66°, 62°, 55°, 44°, 49°, 62°, 61°, 59°, 54°, 57°, 58°, 63°, 60°

Using the data, complete the frequency table below.

Interval	Tally	Frequency
40–44		
45–49		
50–54		
55–59		
60–64		
65–69		

On the grid below, construct and label a frequency histogram based on the table.

262 Solve for x: $\frac{x+1}{x} = \frac{-7}{x-12}$

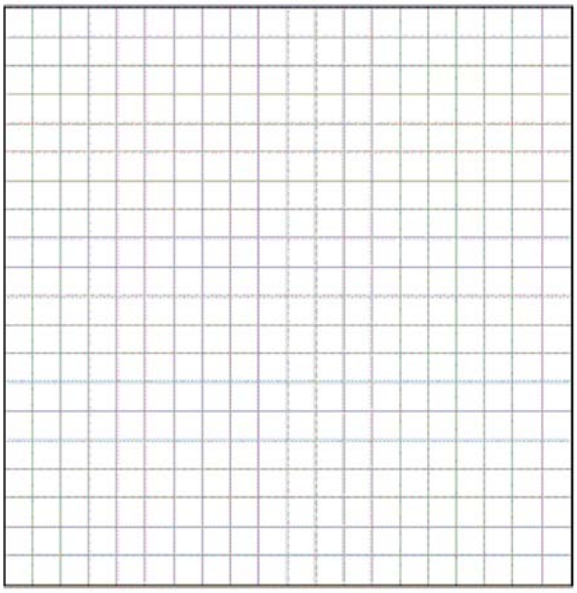

263 Twenty students were surveyed about the number of days they played outside in one week. The results of this survey are shown below.

{6,5,4,5,0,7,1,5,4,4,3,2,2,3,2,4,3,4,0,7}

Complete the frequency table below for these data.

Interval	Tally	Frequency
0–1		
2–3		
4–5		
6–7		

Complete the cumulative frequency table below using these data.

Number of Days Outside

Interval	Cumulative Frequency
0–1	
0–3	
0–5	
0–7	

On the grid below, create a cumulative frequency histogram based on the table you made.

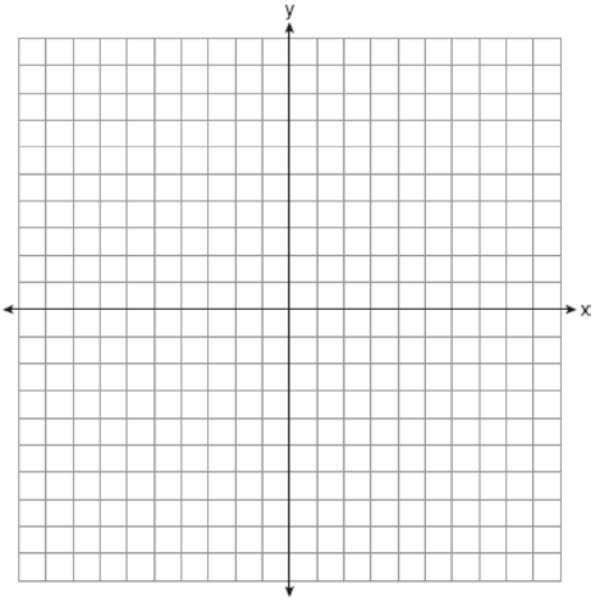

264 On the set of axes below, solve the following system of equations graphically for all values of x and y.

$$y = x^2 - 6x + 1$$

$$y + 2x = 6$$

265 The cost of 3 markers and 2 pencils is \$1.80. The cost of 4 markers and 6 pencils is \$2.90. What is the cost of *each* item? Include appropriate units in your answer.

266 Solve the following system of equations algebraically:

$$3x + 2y = 4$$

$$4x + 3y = 7$$

[Only an algebraic solution can receive full credit.]

267 The prices of seven race cars sold last week are listed in the table below.

Price per Race Car	Number of Race Cars
\$126,000	1
\$140,000	2
\$180,000	1
\$400,000	2
\$819,000	1

What is the mean value of these race cars, in dollars? What is the median value of these race cars, in dollars? State which of these measures of central tendency best represents the value of the seven race cars. Justify your answer.

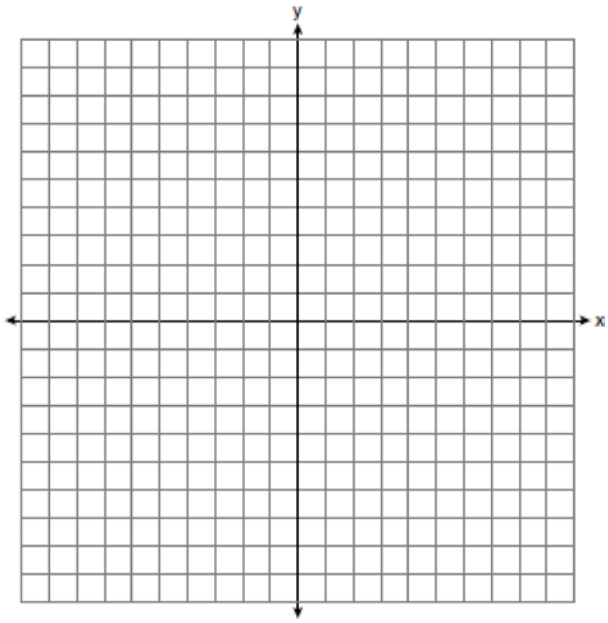

268 Graph the solution set for the inequality $4x - 3y > 9$ on the set of axes below. Determine if the point $(1, -3)$ is in the solution set. Justify your answer.

269 A restaurant sells kids' meals consisting of one main course, one side dish, and one drink, as shown in the table below.

Kids' Meal Choices

Main Course	Side Dish	Drink
hamburger	French fries	milk
chicken nuggets	applesauce	juice
turkey sandwich		soda

Draw a tree diagram or list the sample space showing all possible kids' meals. How many different kids' meals can a person order? Jose does not drink juice. Determine the number of different kids' meals that do *not* include juice. Jose's sister will eat *only* chicken nuggets for her main course. Determine the number of different kids' meals that include chicken nuggets.

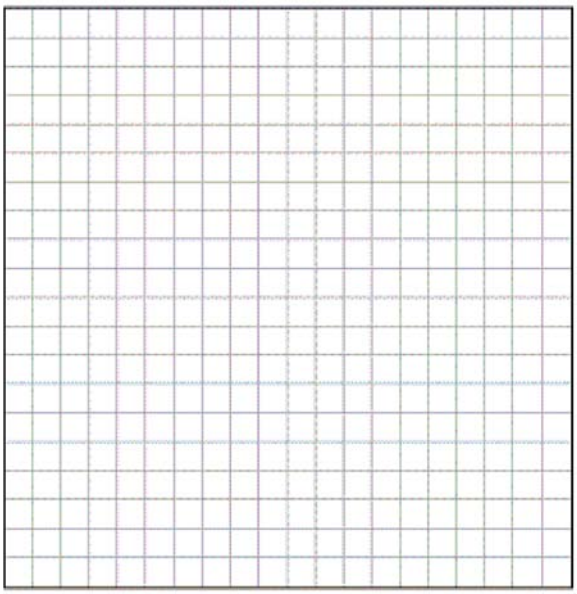

270 On the grid below, solve the system of equations graphically for x and y.

$$4x - 2y = 10$$

$$y = -2x - 1$$

271 The values of 11 houses on Washington St. are shown in the table below.

Value per House	Number of Houses
$100,000	1
$175,000	5
$200,000	4
$700,000	1

Find the mean value of these houses in dollars.
Find the median value of these houses in dollars.
State which measure of central tendency, the mean or the median, *best* represents the values of these 11 houses. Justify your answer.

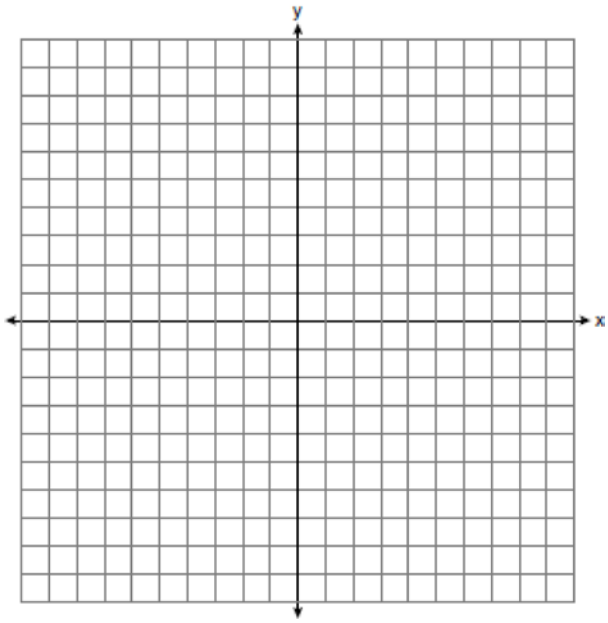

272 Solve the following systems of equations graphically, on the set of axes below, and state the coordinates of the point(s) in the solution set.

$$y = x^2 - 6x + 5$$

$$2x + y = 5$$

273 A password consists of three digits, 0 through 9, followed by three letters from an alphabet having 26 letters. If repetition of digits is allowed, but repetition of letters is not allowed, determine the number of different passwords that can be made. If repetition is not allowed for digits or letters, determine how many fewer different passwords can be made.