JMAP
REGENTS BY DATE

The NY Geometry Regents Exam Questions
from Fall, 2008 to August, 2015 Sorted by Date

www.jmap.org

fall08ge

1 Isosceles trapezoid $ABCD$ has diagonals $\overline{AC}$ and $\overline{BD}$. If $AC = 5x + 13$ and $BD = 11x - 5$, what is the value of x?
1) 28
2) $10\frac{3}{4}$
3) 3
4) $\frac{1}{2}$

2 What is the negation of the statement "The Sun is shining"?
1) It is cloudy.
2) It is daytime.
3) It is not raining.
4) The Sun is not shining.

3 Triangle ABC has vertices $A(1,3)$, $B(0,1)$, and $C(4,0)$. Under a translation, A', the image point of A, is located at $(4,4)$. Under this same translation, point C' is located at
1) $(7,1)$
2) $(5,3)$
3) $(3,2)$
4) $(1,-1)$

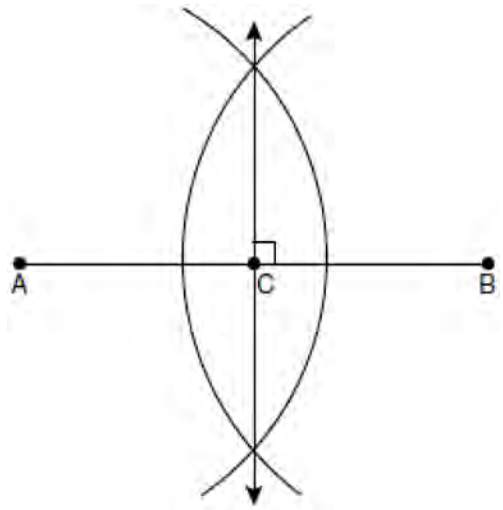

4 The diagram below shows the construction of the perpendicular bisector of $\overline{AB}$.

Which statement is *not* true?
1) $AC = CB$
2) $CB = \frac{1}{2}AB$
3) $AC = 2AB$
4) $AC + CB = AB$

5 Which graph could be used to find the solution to the following system of equations?

$$y = -x + 2$$

$$y = x^2$$

1) 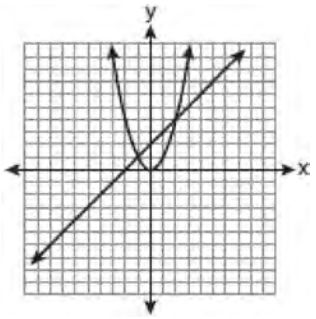

2) 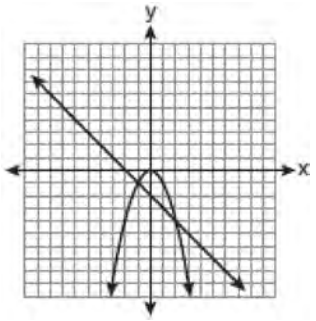

3) 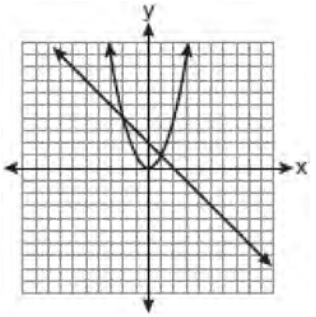

4) 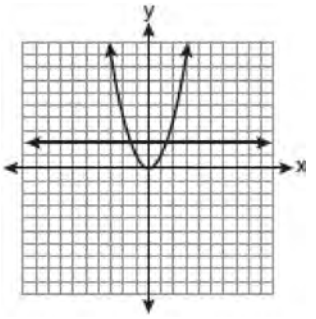

6 Line k is drawn so that it is perpendicular to two distinct planes, P and R. What must be true about planes P and R?

1) Planes P and R are skew.
2) Planes P and R are parallel.
3) Planes P and R are perpendicular.
4) Plane P intersects plane R but is not perpendicular to plane R.

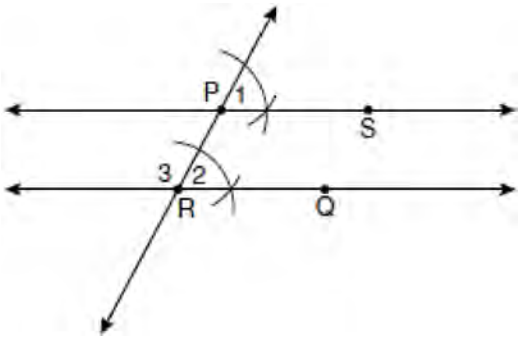

7 The diagram below illustrates the construction of $\overleftrightarrow{PS}$ parallel to $\overleftrightarrow{RQ}$ through point P.

Which statement justifies this construction?

1) $m\angle 1 = m\angle 2$
2) $m\angle 1 = m\angle 3$
3) $\overline{PR} \cong \overline{RQ}$
4) $\overline{PS} \cong \overline{RQ}$

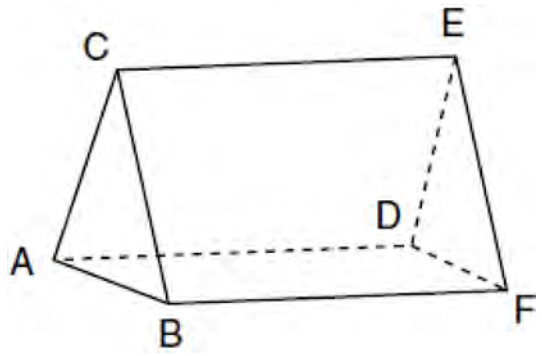

8 The figure in the diagram below is a triangular prism.

Which statement must be true?
1) $\overline{DE} \cong \overline{AB}$
2) $\overline{AD} \cong \overline{BC}$
3) $\overline{AD} \parallel \overline{CE}$
4) $\overline{DE} \parallel \overline{BC}$

9 The vertices of ΔABC are $A(-1,-2)$, $B(-1,2)$ and $C(6,0)$. Which conclusion can be made about the angles of ΔABC?
1) $m\angle A = m\angle B$
2) $m\angle A = m\angle C$
3) $m\angle ACB = 90$
4) $m\angle ABC = 60$

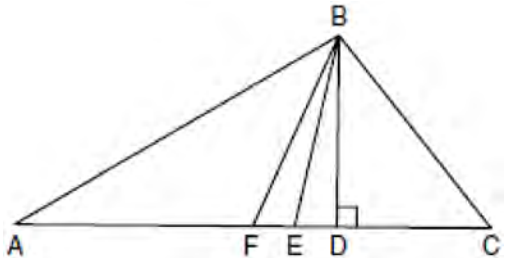

10 Given ΔABC with base $\overline{AFEDC}$, median $\overline{BF}$, altitude $\overline{BD}$, and $\overline{BE}$ bisects $\angle ABC$, which conclusion is valid?

1) $\angle FAB \cong \angle ABF$
2) $\angle ABF \cong \angle CBD$
3) $\overline{CE} \cong \overline{EA}$
4) $\overline{CF} \cong \overline{FA}$

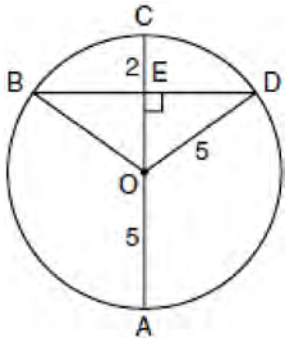

11 In the diagram below, circle O has a radius of 5, and $CE = 2$. Diameter $\overline{AC}$ is perpendicular to chord $\overline{BD}$ at E.

What is the length of $\overline{BD}$?
1) 12
2) 10
3) 8
4) 4

12 What is the equation of a line that passes through the point $(-3,-11)$ and is parallel to the line whose equation is $2x - y = 4$?
1) $y = 2x + 5$
2) $y = 2x - 5$
3) $y = \frac{1}{2}x + \frac{25}{2}$
4) $y = -\frac{1}{2}x - \frac{25}{2}$

13 Line segment AB has endpoints $A(2,-3)$ and $B(-4,6)$. What are the coordinates of the midpoint of $\overline{AB}$?
1) $(-2,3)$
2) $\left(-1, 1\frac{1}{2}\right)$
3) $(-1,3)$
4) $\left(3, 4\frac{1}{2}\right)$

14 What are the center and radius of a circle whose equation is $(x-A)^2 + (y-B)^2 = C$?
1) center = (A,B); radius = C
2) center = $(-A,-B)$; radius = C
3) center = (A,B); radius = $\sqrt{C}$
4) center = $(-A,-B)$; radius = $\sqrt{C}$

15 A rectangular prism has a volume of $3x^2 + 18x + 24$. Its base has a length of $x + 2$ and a width of 3. Which expression represents the height of the prism?
1) $x + 4$
2) $x + 2$
3) 3
4) $x^2 + 6x + 8$

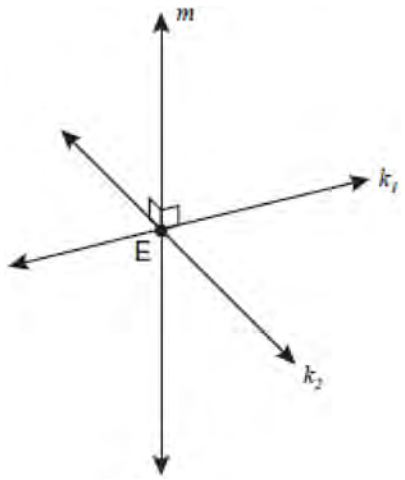

16 Lines k_1 and k_2 intersect at point E. Line m is perpendicular to lines k_1 and k_2 at point E.

Which statement is always true?
1) Lines k_1 and k_2 are perpendicular.
2) Line m is parallel to the plane determined by lines k_1 and k_2.
3) Line m is perpendicular to the plane determined by lines k_1 and k_2.
4) Line m is coplanar with lines k_1 and k_2.

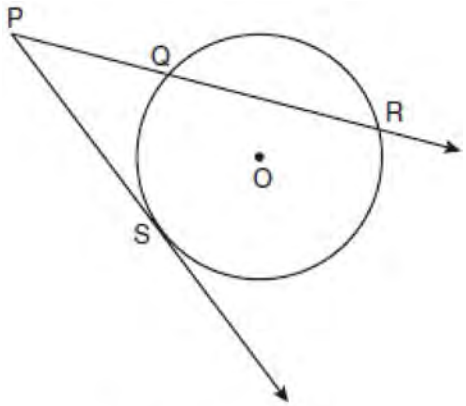

17 In the diagram below, $\overline{PS}$ is a tangent to circle O at point S, $\overline{PQR}$ is a secant, $PS = x$, $PQ = 3$, and $PR = x + 18$.

(Not drawn to scale)

What is the length of $\overline{PS}$?
1) 6
2) 9
3) 3
4) 27

18 A polygon is transformed according to the rule: $(x, y) \rightarrow (x + 2, y)$. Every point of the polygon moves two units in which direction?
1) up
2) down
3) left
4) right

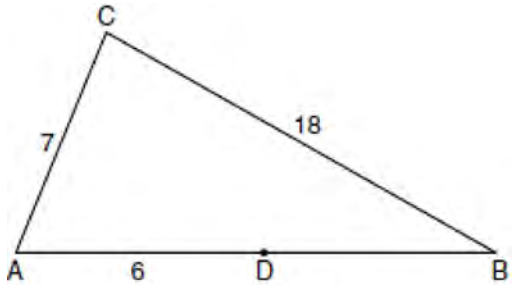

19 In the diagram below of ΔABC, D is a point on $\overline{AB}$, $AC = 7$, $AD = 6$, and $BC = 18$.

(Not drawn to scale)

The length of $\overline{DB}$ could be
1) 5
2) 12
3) 19
4) 25

20 The diameter of a circle has endpoints at $(-2, 3)$ and $(6, 3)$. What is an equation of the circle?
1) $(x - 2)^2 + (y - 3)^2 = 16$
2) $(x - 2)^2 + (y - 3)^2 = 4$
3) $(x + 2)^2 + (y + 3)^2 = 16$
4) $(x + 2)^2 + (y + 3)^2 = 4$

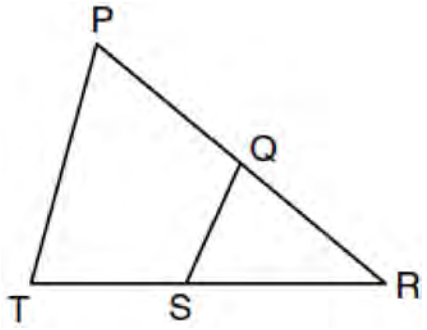

21 In the diagram below of ΔPRT, Q is a point on $\overline{PR}$, S is a point on $\overline{TR}$, $\overline{QS}$ is drawn, and $\angle RPT \cong \angle RSQ$.

Which reason justifies the conclusion that $\Delta PRT \sim \Delta SRQ$?
1) AA
2) ASA
3) SAS
4) SSS

22 The lines $3y + 1 = 6x + 4$ and $2y + 1 = x - 9$ are
1) parallel
2) perpendicular
3) the same line
4) neither parallel nor perpendicular

23 The endpoints of $\overline{AB}$ are $A(3,2)$ and $B(7,1)$. If $\overline{A''B''}$ is the result of the transformation of $\overline{AB}$ under $D_2 \circ T_{-4,3}$ what are the coordinates of A'' and B''?
1) $A''(-2,10)$ and $B''(6,8)$
2) $A''(-1,5)$ and $B''(3,4)$
3) $A''(2,7)$ and $B''(10,5)$
4) $A''(14,-2)$ and $B''(22,-4)$

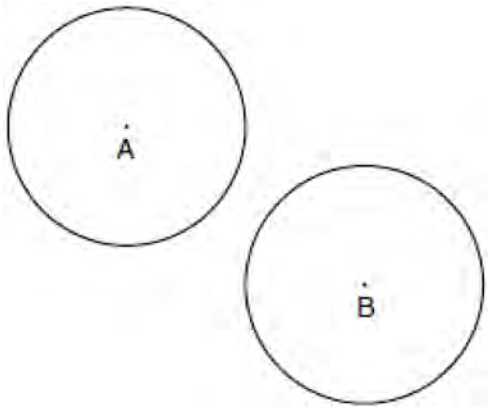

24 In the diagram below, circle A and circle B are shown.

What is the total number of lines of tangency that are common to circle A and circle B?
1) 1
2) 2
3) 3
4) 4

25 In which triangle do the three altitudes intersect outside the triangle?
1) a right triangle
2) an acute triangle
3) an obtuse triangle
4) an equilateral triangle

26 Two triangles are similar, and the ratio of each pair of corresponding sides is $2:1$. Which statement regarding the two triangles is *not* true?
1) Their areas have a ratio of $4:1$.
2) Their altitudes have a ratio of $2:1$.
3) Their perimeters have a ratio of $2:1$.
4) Their corresponding angles have a ratio of $2:1$.

27 What is the measure of an interior angle of a regular octagon?
1) 45°
2) 60°
3) 120°
4) 135°

28 What is the slope of a line perpendicular to the line whose equation is $5x + 3y = 8$?

1) $\frac{5}{3}$
2) $\frac{3}{5}$
3) $-\frac{3}{5}$
4) $-\frac{5}{3}$

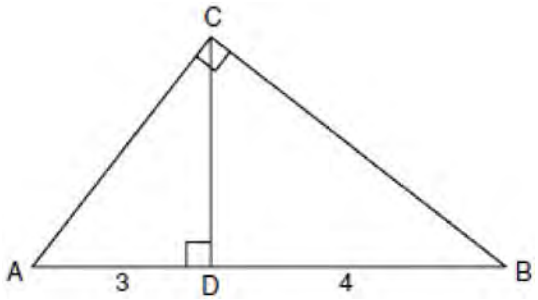

29 In the diagram below of right triangle ACB, altitude $\overline{CD}$ intersects $\overline{AB}$ at D. If $AD = 3$ and $DB = 4$, find the length of $\overline{CD}$ in simplest radical form.

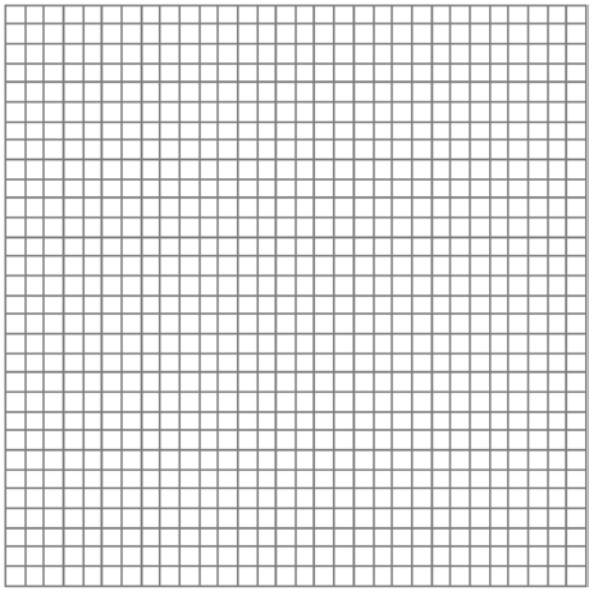

30 The vertices of ΔABC are $A(3, 2)$, $B(6, 1)$, and $C(4, 6)$. Identify and graph a transformation of ΔABC such that its image, $\Delta A'B'C'$, results in $\overline{AB} \parallel \overline{A'B'}$.

31 The endpoints of $\overline{PQ}$ are $P(-3, 1)$ and $Q(4, 25)$. Find the length of $\overline{PQ}$.

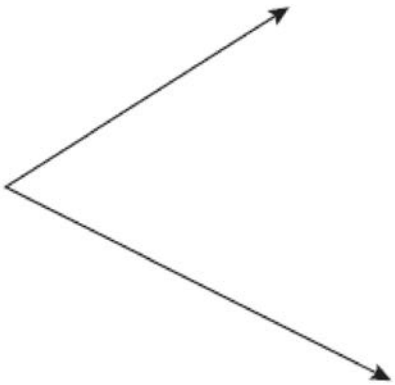

32 Using a compass and straightedge, construct the bisector of the angle shown below. [*Leave all construction marks*.]

33 The volume of a cylinder is 12,566.4 cm^3. The height of the cylinder is 8 cm. Find the radius of the cylinder to the *nearest tenth of a centimeter*.

34 Write a statement that is logically equivalent to the statement "If two sides of a triangle are congruent, the angles opposite those sides are congruent." Identify the new statement as the converse, inverse, or contrapositive of the original statement.

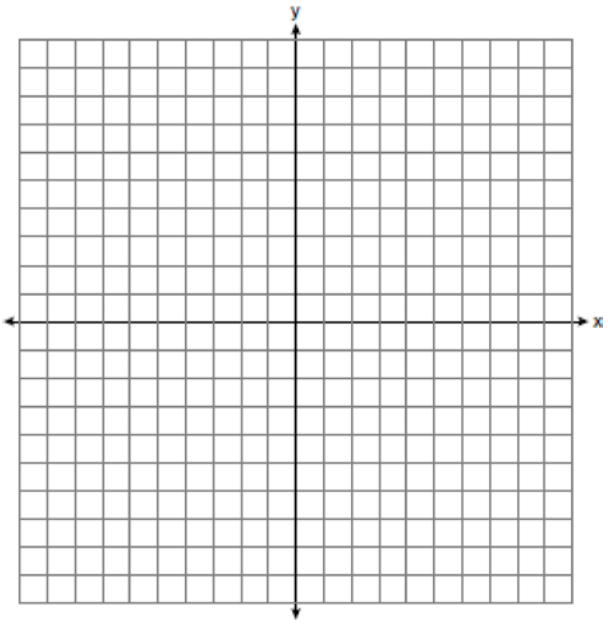

35 On the set of axes below, graph and label ΔDEF with vertices at $D(-4,-4)$, $E(-2,2)$, and $F(8,-2)$. If G is the midpoint of $\overline{EF}$ and H is the midpoint of $\overline{DF}$, state the coordinates of G and H and label each point on your graph. Explain why $\overline{GH} \parallel \overline{DE}$.

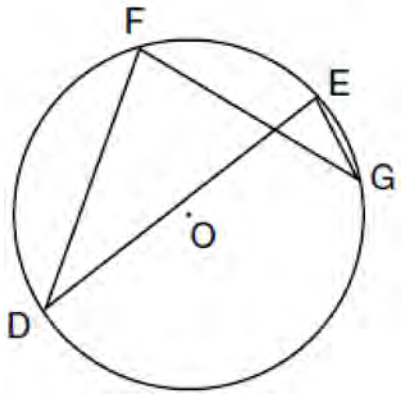

36 In the diagram below of circle O, chords $\overline{DF}$, $\overline{DE}$, $\overline{FG}$, and $\overline{EG}$ are drawn such that $m\overset{\frown}{DF} : m\overset{\frown}{FE} : m\overset{\frown}{EG} : m\overset{\frown}{GD} = 5:2:1:7$. Identify one pair of inscribed angles that are congruent to each other and give their measure.

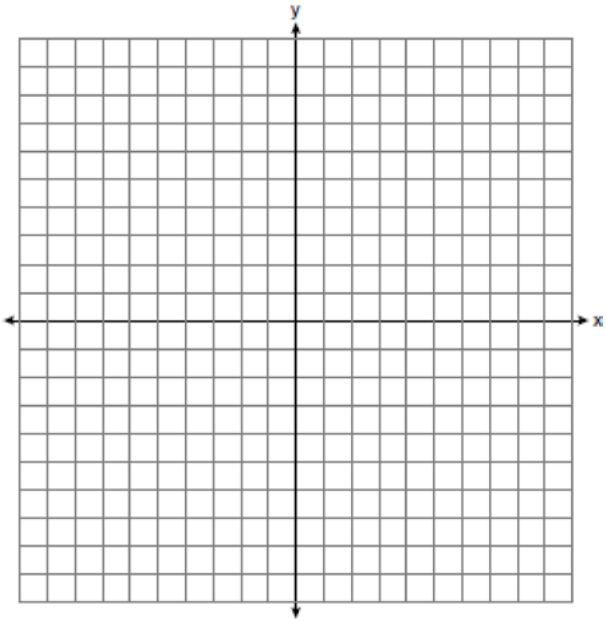

37 A city is planning to build a new park. The park must be equidistant from school A at $(3,3)$ and school B at $(3,-5)$. The park also must be exactly 5 miles from the center of town, which is located at the origin on the coordinate graph. Each unit on the graph represents 1 mile. On the set of axes below, sketch the compound loci and label with an **X** all possible locations for the new park.

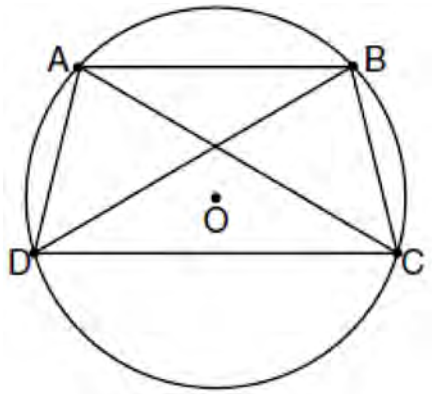

38 In the diagram below, quadrilateral $ABCD$ is inscribed in circle O, $\overline{AB} \parallel \overline{DC}$, and diagonals $\overline{AC}$ and $\overline{BD}$ are drawn. Prove that $\Delta ACD \cong \Delta BDC$.

0609ge

1 Juliann plans on drawing $\triangle ABC$, where the measure of $\angle A$ can range from 50° to 60° and the measure of $\angle B$ can range from 90° to 100°. Given these conditions, what is the correct range of measures possible for $\angle C$?
1) 20° to 40°
2) 30° to 50°
3) 80° to 90°
4) 120° to 130°

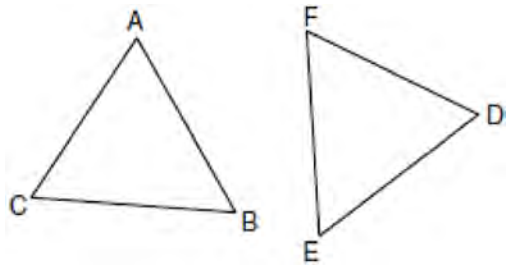

2 In the diagram of $\triangle ABC$ and $\triangle DEF$ below, $\overline{AB} \cong \overline{DE}$, $\angle A \cong \angle D$, and $\angle B \cong \angle E$.

Which method can be used to prove $\triangle ABC \cong \triangle DEF$?
1) SSS
2) SAS
3) ASA
4) HL

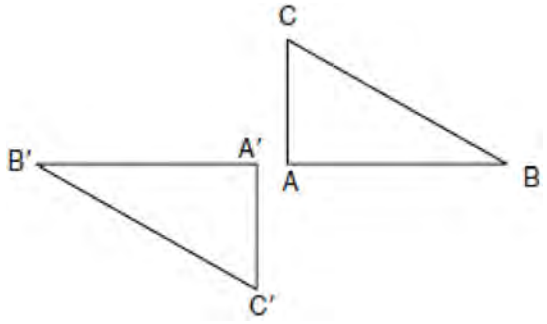

3 In the diagram below, under which transformation will $\triangle A'B'C'$ be the image of $\triangle ABC$?

1) rotation
2) dilation
3) translation
4) glide reflection

4 The lateral faces of a regular pyramid are composed of
1) squares
2) rectangles
3) congruent right triangles
4) congruent isosceles triangles

5 Point A is located at $(4,-7)$. The point is reflected in the x-axis. Its image is located at
1) $(-4,7)$
2) $(-4,-7)$
3) $(4,7)$
4) $(7,-4)$

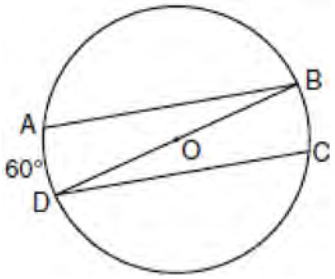

6 In the diagram of circle O below, chords $\overline{AB}$ and $\overline{CD}$ are parallel, and $\overline{BD}$ is a diameter of the circle.

If $m\widehat{AD} = 60$, what is $m\angle CDB$?
1) 20
2) 30
3) 60
4) 120

7 What is an equation of the line that passes through the point $(-2,5)$ and is perpendicular to the line whose equation is $y = \frac{1}{2}x + 5$?
1) $y = 2x + 1$
2) $y = -2x + 1$
3) $y = 2x + 9$
4) $y = -2x - 9$

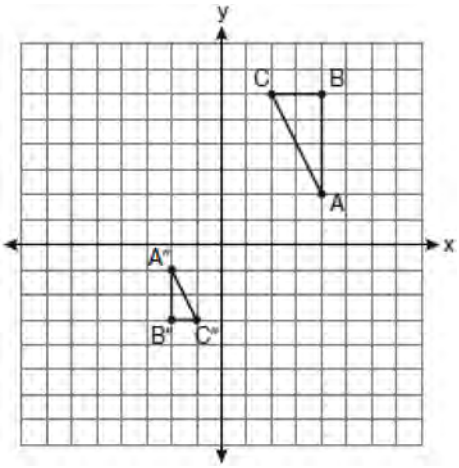

8 After a composition of transformations, the coordinates $A(4,2)$, $B(4,6)$, and $C(2,6)$ become $A''(-2,-1)$, $B''(-2,-3)$, and $C''(-1,-3)$, as shown on the set of axes below.

Which composition of transformations was used?
1) $R_{180°} \circ D_2$
2) $R_{90°} \circ D_2$
3) $D_{\frac{1}{2}} \circ R_{180°}$
4) $D_{\frac{1}{2}} \circ R_{90°}$

9 In an equilateral triangle, what is the difference between the sum of the exterior angles and the sum of the interior angles?
1) 180°
2) 120°
3) 90°
4) 60°

10 What is an equation of a circle with its center at $(-3,5)$ and a radius of 4?
1) $(x-3)^2 + (y+5)^2 = 16$
2) $(x+3)^2 + (y-5)^2 = 16$
3) $(x-3)^2 + (y+5)^2 = 4$
4) $(x+3)^2 + (y-5)^2 = 4$

11 In $\triangle ABC$, $m\angle A = 95$, $m\angle B = 50$, and $m\angle C = 35$. Which expression correctly relates the lengths of the sides of this triangle?
1) $AB < BC < CA$
2) $AB < AC < BC$
3) $AC < BC < AB$
4) $BC < AC < AB$

12 In a coordinate plane, how many points are both 5 units from the origin and 2 units from the x-axis?
1) 1
2) 2
3) 3
4) 4

13 What is the contrapositive of the statement, "If I am tall, then I will bump my head"?
1) If I bump my head, then I am tall.
2) If I do not bump my head, then I am tall.
3) If I am tall, then I will not bump my head.
4) If I do not bump my head, then I am not tall.

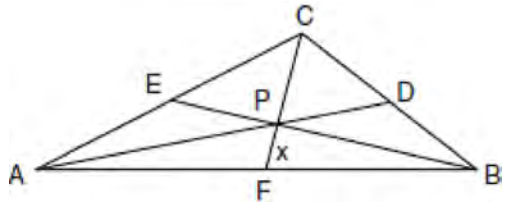

14 In the diagram of $\triangle ABC$ below, Jose found centroid P by constructing the three medians. He measured $\overline{CF}$ and found it to be 6 inches.

If $PF = x$, which equation can be used to find x?
1) $x + x = 6$
2) $2x + x = 6$
3) $3x + 2x = 6$
4) $x + \frac{2}{3}x = 6$

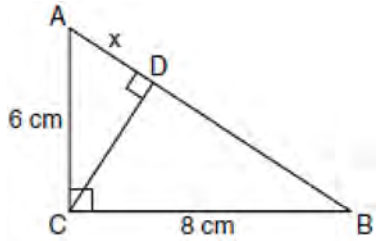

15 In the diagram below, the length of the legs $\overline{AC}$ and $\overline{BC}$ of right triangle ABC are 6 cm and 8 cm, respectively. Altitude $\overline{CD}$ is drawn to the hypotenuse of $\triangle ABC$.

What is the length of $\overline{AD}$ to the *nearest tenth of a centimeter*?
1) 3.6
2) 6.0
3) 6.4
4) 4.0

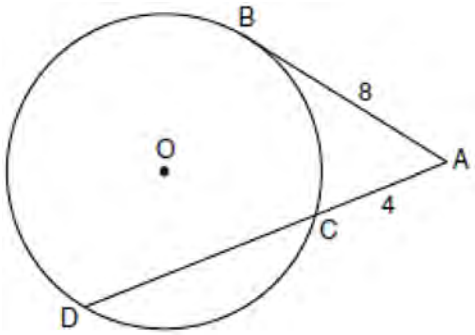

16 In the diagram below, tangent $\overline{AB}$ and secant $\overline{ACD}$ are drawn to circle O from an external point A, $AB = 8$, and $AC = 4$.

What is the length of $\overline{CD}$?
1) 16
2) 13
3) 12
4) 10

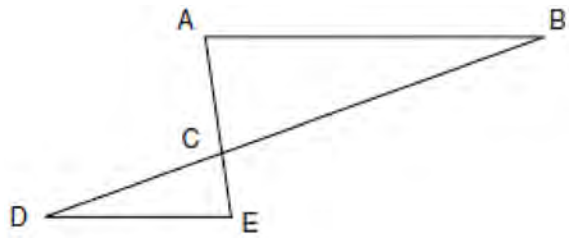

17 In the diagram of $\triangle ABC$ and $\triangle EDC$ below, $\overline{AE}$ and $\overline{BD}$ intersect at C, and $\angle CAB \cong \angle CED$.

Which method can be used to show that $\triangle ABC$ must be similar to $\triangle EDC$?
1) SAS
2) AA
3) SSS
4) HL

18 Point P is on line m. What is the total number of planes that are perpendicular to line m and pass through point P?
1) 1
2) 2
3) 0
4) infinite

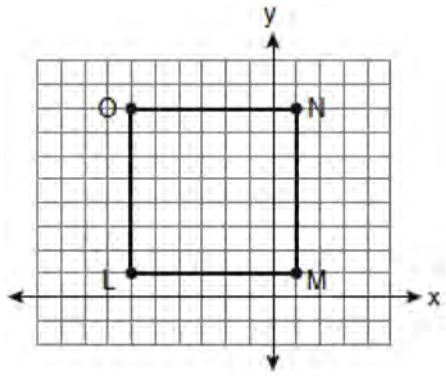

19 Square $LMNO$ is shown in the diagram below.

What are the coordinates of the midpoint of diagonal $\overline{LN}$?
1) $\left(4\frac{1}{2}, -2\frac{1}{2}\right)$
2) $\left(-3\frac{1}{2}, 3\frac{1}{2}\right)$
3) $\left(-2\frac{1}{2}, 3\frac{1}{2}\right)$
4) $\left(-2\frac{1}{2}, 4\frac{1}{2}\right)$

20 Which graph represents a circle with the equation $(x-5)^2+(y+1)^2=9$?

1) 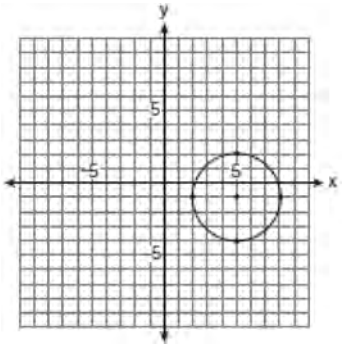

2) 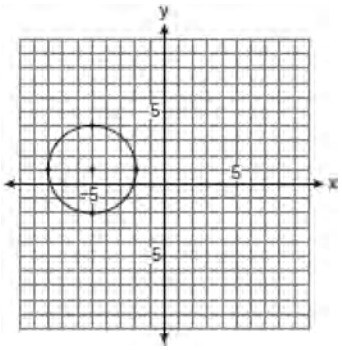

3) 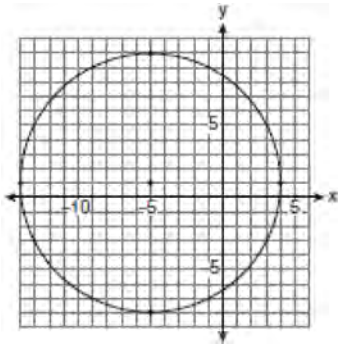

4) 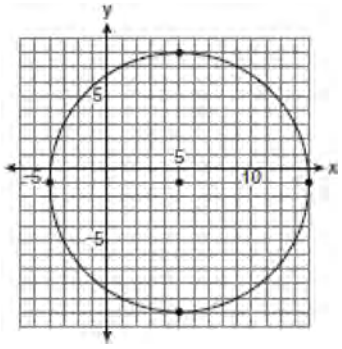

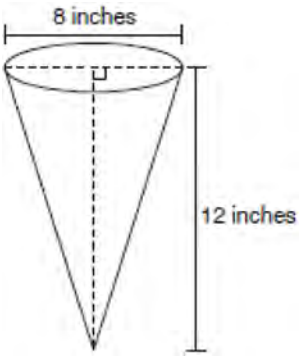

21 In the diagram below, a right circular cone has a diameter of 8 inches and a height of 12 inches.

What is the volume of the cone to the *nearest cubic inch*?

1) 201
2) 481
3) 603
4) 804

22 A circle is represented by the equation $x^2+(y+3)^2=13$. What are the coordinates of the center of the circle and the length of the radius?

1) $(0,3)$ and 13
2) $(0,3)$ and $\sqrt{13}$
3) $(0,-3)$ and 13
4) $(0,-3)$ and $\sqrt{13}$

23 Given the system of equations: $y=x^2-4x$

$x=4$

The number of points of intersection is

1) 1
2) 2
3) 3
4) 0

24 Side $\overline{PQ}$ of $\triangle PQR$ is extended through Q to point T. Which statement is *not* always true?
1) $m\angle RQT > m\angle R$
2) $m\angle RQT > m\angle P$
3) $m\angle RQT = m\angle P + m\angle R$
4) $m\angle RQT > m\angle PQR$

25 Which illustration shows the correct construction of an angle bisector?

1) 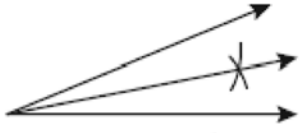

2) 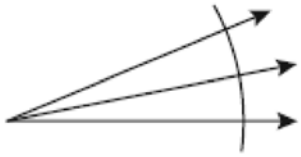

3) 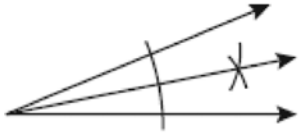

4) 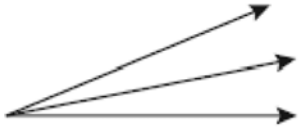

26 Which equation represents a line perpendicular to the line whose equation is $2x + 3y = 12$?
1) $6y = -4x + 12$
2) $2y = 3x + 6$
3) $2y = -3x + 6$
4) $3y = -2x + 12$

27 In $\triangle ABC$, point D is on $\overline{AB}$, and point E is on $\overline{BC}$ such that $\overline{DE} \parallel \overline{AC}$. If $DB = 2$, $DA = 7$, and $DE = 3$, what is the length of $\overline{AC}$?
1) 8
2) 9
3) 10.5
4) 13.5

28 In three-dimensional space, two planes are parallel and a third plane intersects both of the parallel planes. The intersection of the planes is a
1) plane
2) point
3) pair of parallel lines
4) pair of intersecting lines

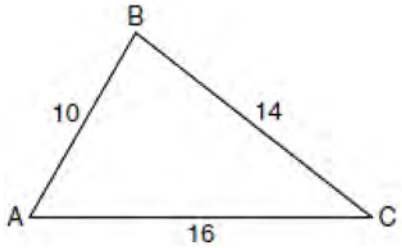

29 In the diagram of $\triangle ABC$ below, $AB = 10$, $BC = 14$, and $AC = 16$. Find the perimeter of the triangle formed by connecting the midpoints of the sides of $\triangle ABC$.

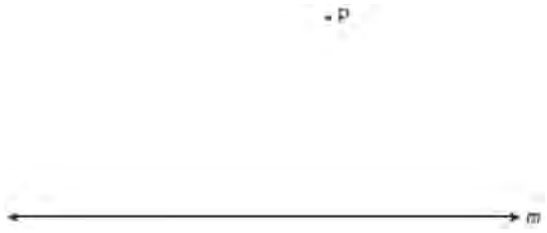

30 Using a compass and straightedge, construct a line that passes through point P and is perpendicular to line m. [Leave all construction marks.]

31 Find an equation of the line passing through the point (5,4) and parallel to the line whose equation is $2x + y = 3$.

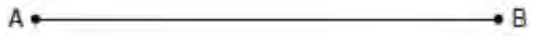

32 The length of $\overline{AB}$ is 3 inches. On the diagram below, sketch the points that are equidistant from A and B and sketch the points that are 2 inches from A. Label with an **X** all points that satisfy both conditions.

33 Given: Two is an even integer or three is an even integer.
Determine the truth value of this disjunction.
Justify your answer.

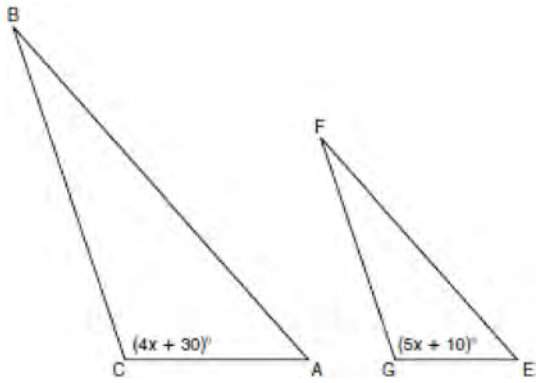

34 In the diagram below, $\triangle ABC \sim \triangle EFG$, $m\angle C = 4x + 30$, and $m\angle G = 5x + 10$. Determine the value of x.

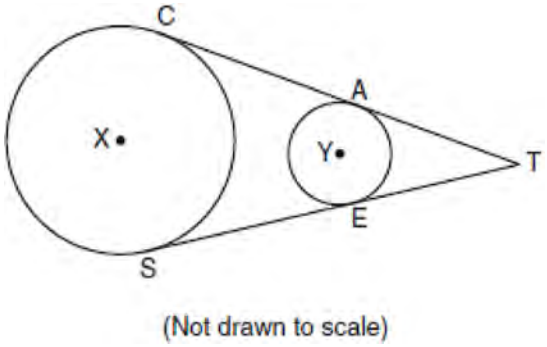

35 In the diagram below, circles X and Y have two tangents drawn to them from external point T. The points of tangency are C, A, S, and E. The ratio of TA to AC is $1:3$. If $TS = 24$, find the length of $\overline{SE}$.

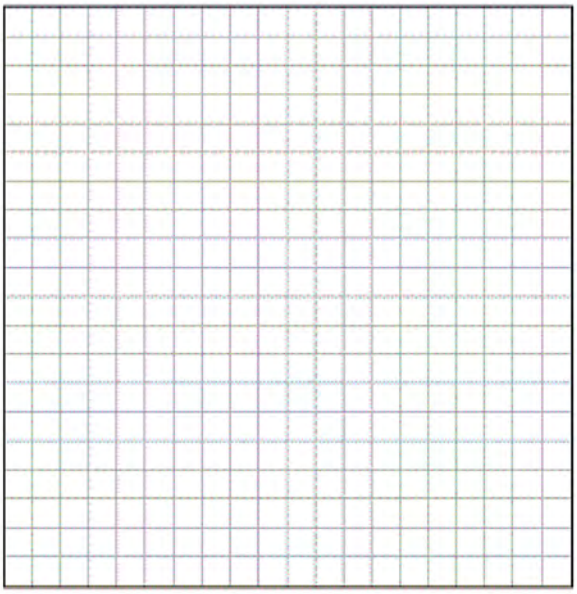

36 Triangle ABC has coordinates $A(-6,2)$, $B(-3,6)$, and $C(5,0)$. Find the perimeter of the triangle. Express your answer in simplest radical form. [The use of the grid below is optional.]

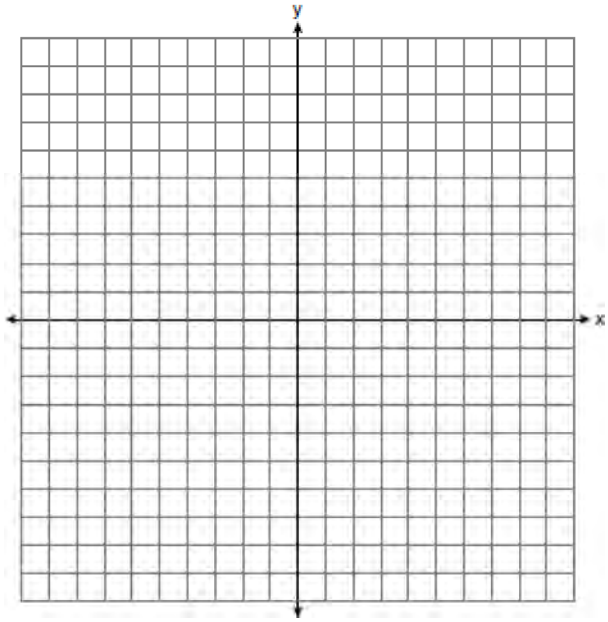

37 The coordinates of the vertices of parallelogram $ABCD$ are $A(-2,2)$, $B(3,5)$, $C(4,2)$, and $D(-1,-1)$. State the coordinates of the vertices of parallelogram $A''B''C''D''$ that result from the transformation $r_{y-\text{axis}} \circ T_{2,-3}$. [The use of the set of axes below is optional.]

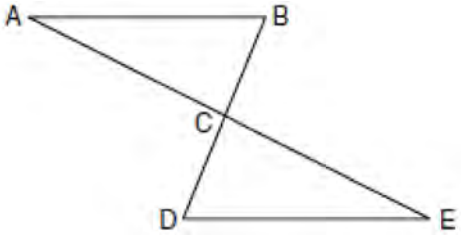

38 Given: $\triangle ABC$ and $\triangle EDC$, C is the midpoint of $\overline{BD}$ and $\overline{AE}$
Prove: $\overline{AB} \parallel \overline{DE}$

0809ge

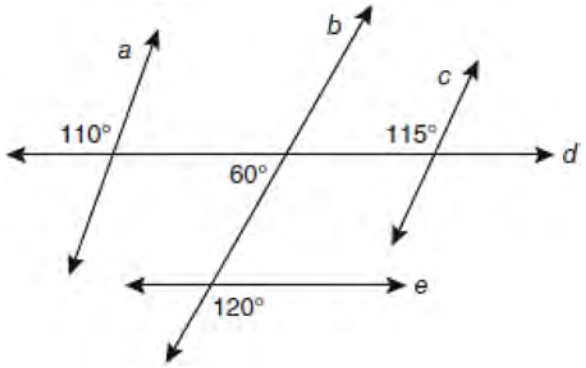

1 Based on the diagram below, which statement is true?

1) $a \parallel b$
2) $a \parallel c$
3) $b \parallel c$
4) $d \parallel e$

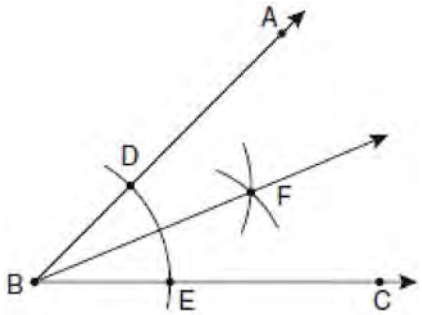

2 The diagram below shows the construction of the bisector of $\angle ABC$.

Which statement is *not* true?

1) $m\angle EBF = \frac{1}{2} m\angle ABC$
2) $m\angle DBF = \frac{1}{2} m\angle ABC$
3) $m\angle EBF = m\angle ABC$
4) $m\angle DBF = m\angle EBF$

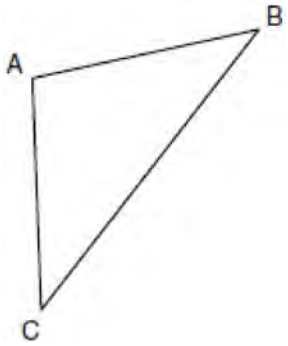

3 In the diagram of ΔABC below, $\overline{AB} \cong \overline{AC}$. The measure of $\angle B$ is 40°.

What is the measure of $\angle A$?

1) 40°
2) 50°
3) 70°
4) 100°

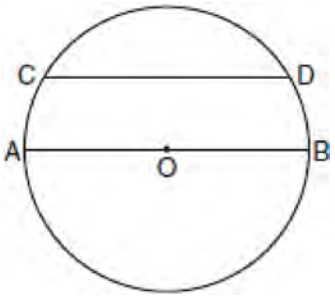

4 In the diagram of circle O below, chord $\overline{CD}$ is parallel to diameter $\overline{AOB}$ and $m\widehat{AC} = 30$.

What is $m\widehat{CD}$?

1) 150
2) 120
3) 100
4) 60

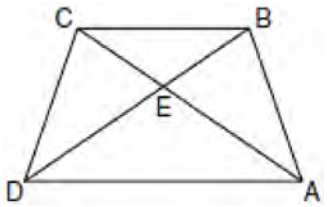

5 In the diagram of trapezoid $ABCD$ below, diagonals $\overline{AC}$ and $\overline{BD}$ intersect at E and $\Delta ABC \cong \Delta DCB$.

Which statement is true based on the given information?
1) $\overline{AC} \cong \overline{BC}$
2) $\overline{CD} \cong \overline{AD}$
3) $\angle CDE \cong \angle BAD$
4) $\angle CDB \cong \angle BAC$

6 Which transformation produces a figure similar but not congruent to the original figure?
1) $T_{1,3}$
2) $D_{\frac{1}{2}}$
3) $R_{90°}$
4) $r_{y=x}$

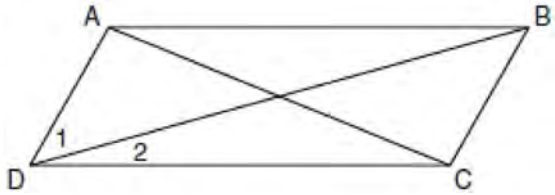

7 In the diagram below of parallelogram $ABCD$ with diagonals $\overline{AC}$ and $\overline{BD}$, m$\angle 1 = 45$ and m$\angle DCB = 120$.

What is the measure of $\angle 2$?
1) 15°
2) 30°
3) 45°
4) 60°

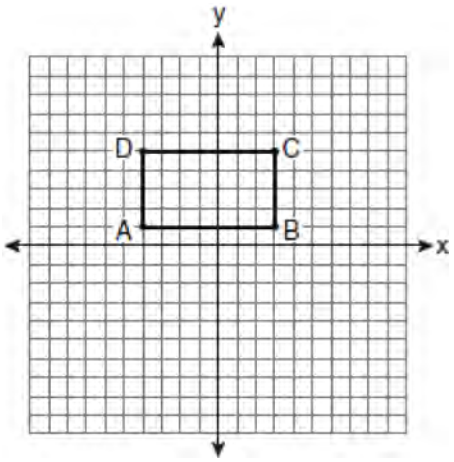

8 On the set of axes below, Geoff drew rectangle $ABCD$. He will transform the rectangle by using the translation $(x, y) \rightarrow (x + 2, y + 1)$ and then will reflect the translated rectangle over the x-axis.

What will be the area of the rectangle after these transformations?
1) exactly 28 square units
2) less than 28 square units
3) greater than 28 square units
4) It cannot be determined from the information given.

9 What is the equation of a line that is parallel to the line whose equation is $y = x + 2$?
1) $x + y = 5$
2) $2x + y = -2$
3) $y - x = -1$
4) $y - 2x = 3$

10 The endpoints of $\overline{CD}$ are $C(-2,-4)$ and $D(6,2)$. What are the coordinates of the midpoint of $\overline{CD}$?
1) $(2,3)$
2) $(2,-1)$
3) $(4,-2)$
4) $(4,3)$

11 What are the center and the radius of the circle whose equation is $(x-3)^2 + (y+3)^2 = 36$
1) center = $(3,-3)$; radius = 6
2) center = $(-3,3)$; radius = 6
3) center = $(3,-3)$; radius = 36
4) center = $(-3,3)$; radius = 36

12 Given the equations: $y = x^2 - 6x + 10$

$$y + x = 4$$

What is the solution to the given system of equations?
1) $(2,3)$
2) $(3,2)$
3) $(2,2)$ and $(1,3)$
4) $(2,2)$ and $(3,1)$

13 The diagonal $\overline{AC}$ is drawn in parallelogram $ABCD$. Which method can *not* be used to prove that $\Delta ABC \cong \Delta CDA$?
1) SSS
2) SAS
3) SSA
4) ASA

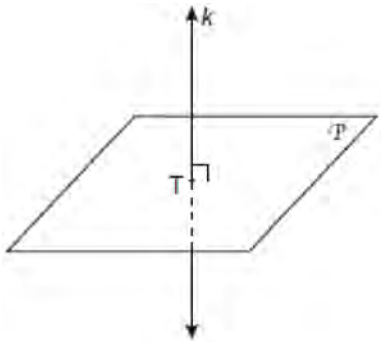

14 In the diagram below, line k is perpendicular to plane $\mathcal{P}$ at point T.

Which statement is true?
1) Any point in plane $\mathcal{P}$ also will be on line k.
2) Only one line in plane $\mathcal{P}$ will intersect line k.
3) All planes that intersect plane $\mathcal{P}$ will pass through T.
4) Any plane containing line k is perpendicular to plane $\mathcal{P}$.

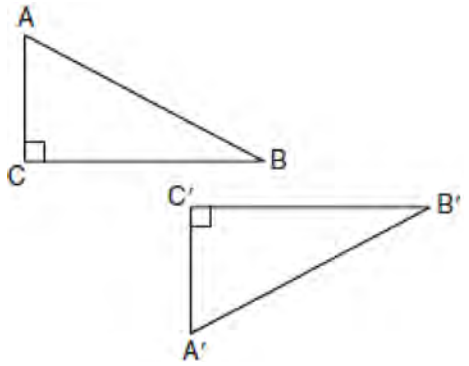

15 In the diagram below, which transformation was used to map ΔABC to $\Delta A'B'C'$?

1) dilation
2) rotation
3) reflection
4) glide reflection

16 Which set of numbers represents the lengths of the sides of a triangle?
1) $\{5, 18, 13\}$
2) $\{6, 17, 22\}$
3) $\{16, 24, 7\}$
4) $\{26, 8, 15\}$

17 What is the slope of a line perpendicular to the line whose equation is $y = -\frac{2}{3}x - 5$?
1) $-\frac{3}{2}$
2) $-\frac{2}{3}$
3) $\frac{2}{3}$
4) $\frac{3}{2}$

18 A quadrilateral whose diagonals bisect each other and are perpendicular is a
1) rhombus
2) rectangle
3) trapezoid
4) parallelogram

19 If the endpoints of $\overline{AB}$ are $A(-4, 5)$ and $B(2, -5)$, what is the length of $\overline{AB}$?
1) $2\sqrt{34}$
2) 2
3) $\sqrt{61}$
4) 8

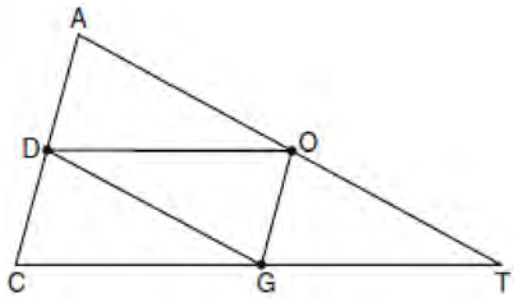

20 In the diagram below of ΔACT, D is the midpoint of $\overline{AC}$, O is the midpoint of $\overline{AT}$, and G is the midpoint of $\overline{CT}$.

If $AC = 10$, $AT = 18$, and $CT = 22$, what is the perimeter of parallelogram $CDOG$?
1) 21
2) 25
3) 32
4) 40

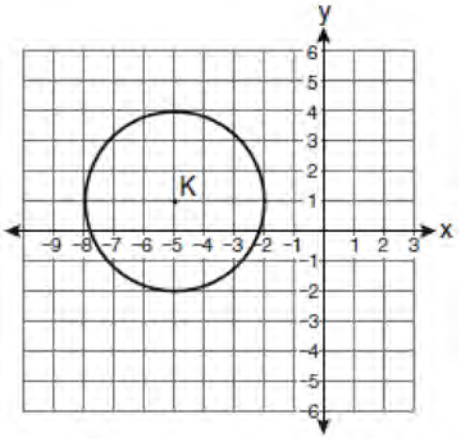

21 Which equation represents circle K shown in the graph below?

1) $(x+5)^2+(y-1)^2=3$
2) $(x+5)^2+(y-1)^2=9$
3) $(x-5)^2+(y+1)^2=3$
4) $(x-5)^2+(y+1)^2=9$

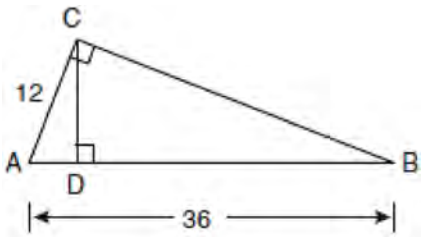

22 In the diagram below of right triangle ACB, altitude $\overline{CD}$ is drawn to hypotenuse $\overline{AB}$.

If $AB = 36$ and $AC = 12$, what is the length of $\overline{AD}$?
1) 32
2) 6
3) 3
4) 4

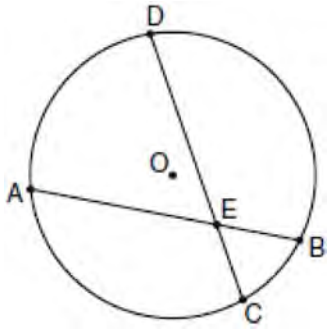

23 In the diagram of circle O below, chord $\overline{AB}$ intersects chord $\overline{CD}$ at E, $DE = 2x+8$, $EC = 3$, $AE = 4x-3$, and $EB = 4$.

What is the value of x?
1) 1
2) 3.6
3) 5
4) 10.25

24 What is the negation of the statement "Squares are parallelograms"?
1) Parallelograms are squares.
2) Parallelograms are not squares.
3) It is not the case that squares are parallelograms.
4) It is not the case that parallelograms are squares.

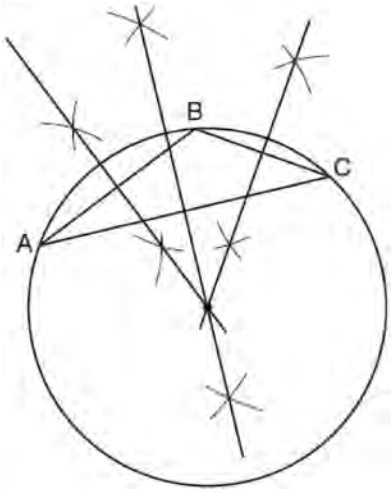

25 The diagram below shows the construction of the center of the circle circumscribed about ΔABC.

This construction represents how to find the intersection of
1) the angle bisectors of ΔABC
2) the medians to the sides of ΔABC
3) the altitudes to the sides of ΔABC
4) the perpendicular bisectors of the sides of ΔABC

26 A right circular cylinder has a volume of 1,000 cubic inches and a height of 8 inches. What is the radius of the cylinder to the *nearest tenth of an inch*?
1) 6.3
2) 11.2
3) 19.8
4) 39.8

27 If two different lines are perpendicular to the same plane, they are
1) collinear
2) coplanar
3) congruent
4) consecutive

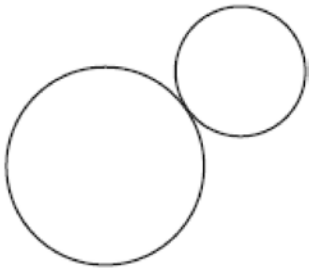

28 How many common tangent lines can be drawn to the two externally tangent circles shown below?

1) 1
2) 2
3) 3
4) 4

29 In the diagram below of isosceles trapezoid $DEFG$, $\overline{DE} \parallel \overline{GF}$, $DE = 4x - 2$, $EF = 3x + 2$, $FG = 5x - 3$, and $GD = 2x + 5$. Find the value of x.

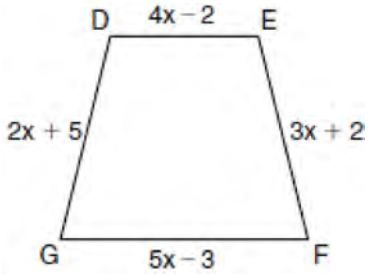

30 A regular pyramid with a square base is shown in the diagram below.

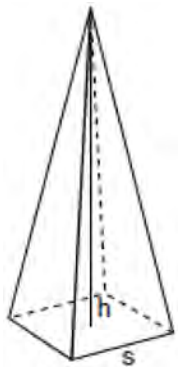

A side, s, of the base of the pyramid is 12 meters, and the height, h, is 42 meters. What is the volume of the pyramid in cubic meters?

31 Write an equation of the line that passes through the point $(6, -5)$ and is parallel to the line whose equation is $2x - 3y = 11$.

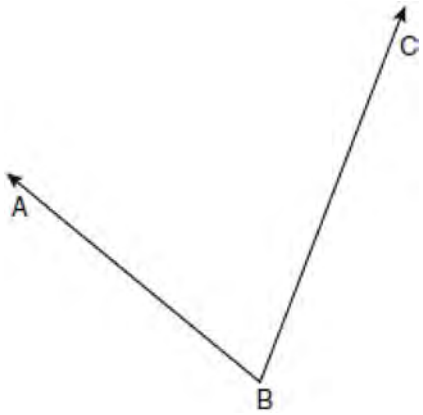

32 Using a compass and straightedge, construct the angle bisector of $\angle ABC$ shown below. [Leave all construction marks.]

33 The degree measures of the angles of ΔABC are represented by x, $3x$, and $5x - 54$. Find the value of x.

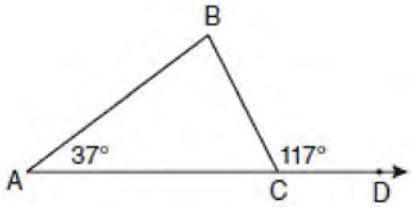

34 In the diagram below of ΔABC with side $\overline{AC}$ extended through D, $m\angle A = 37$ and $m\angle BCD = 117$. Which side of ΔABC is the longest side? Justify your answer.

(Not drawn to scale)

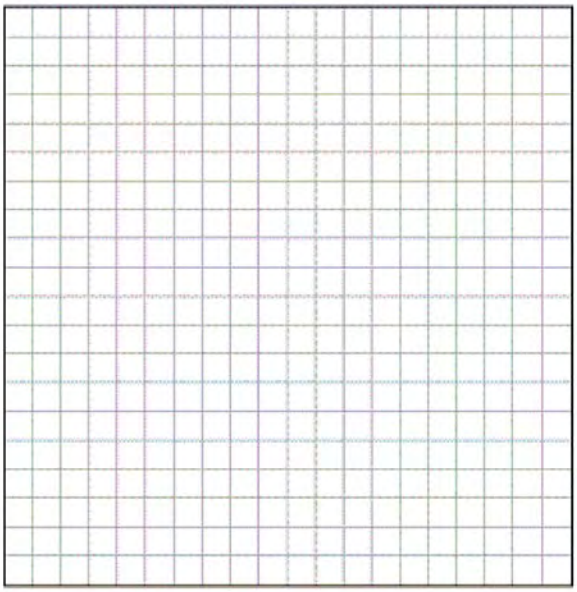

35 Write an equation of the perpendicular bisector of the line segment whose endpoints are $(-1, 1)$ and $(7, -5)$. [The use of the grid below is optional]

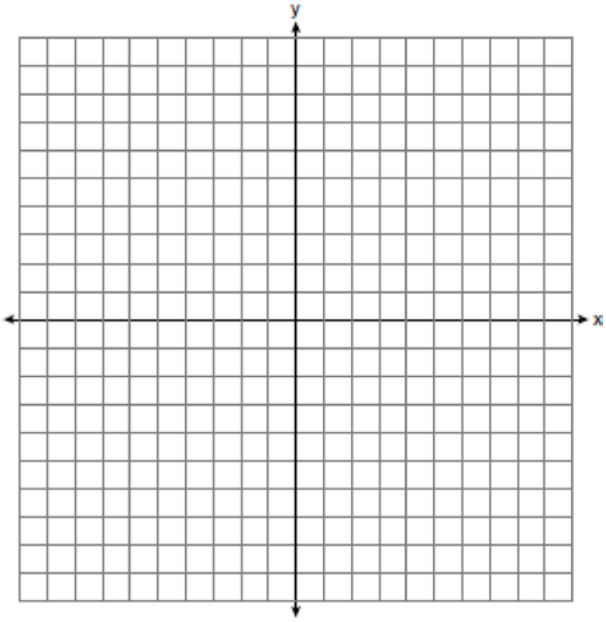

36 On the set of axes below, sketch the points that are 5 units from the origin and sketch the points that are 2 units from the line $y = 3$. Label with an **X** all points that satisfy both conditions.

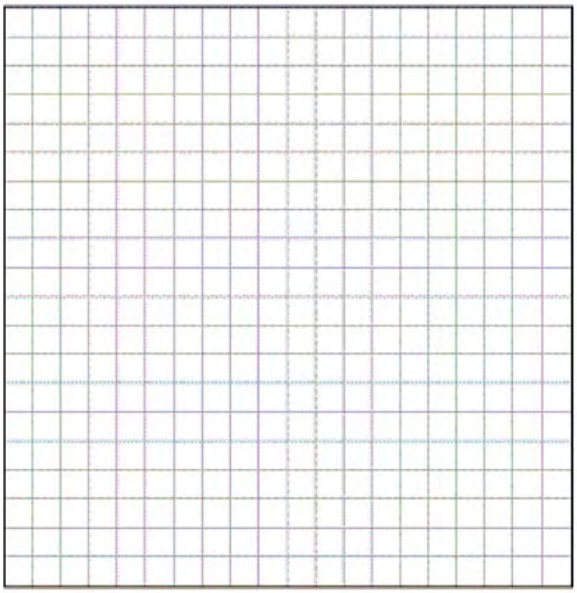

37 Triangle DEG has the coordinates $D(1, 1)$, $E(5, 1)$, and $G(5, 4)$. Triangle DEG is rotated 90° about the origin to form $\Delta D'E'G'$. On the grid below, graph and label ΔDEG and $\Delta D'E'G'$. State the coordinates of the vertices D', E', and G'. Justify that this transformation preserves distance.

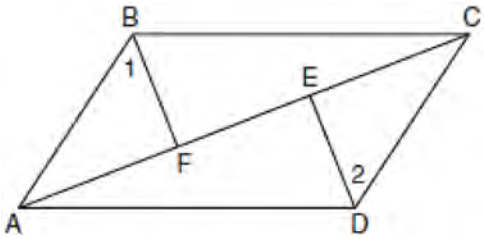

38 Given: Quadrilateral $ABCD$, diagonal $\overline{AFEC}$, $\overline{AE} \cong \overline{FC}$, $\overline{BF} \perp \overline{AC}$, $\overline{DE} \perp \overline{AC}$, $\angle 1 \cong \angle 2$
Prove: $ABCD$ is a parallelogram.

0110ge

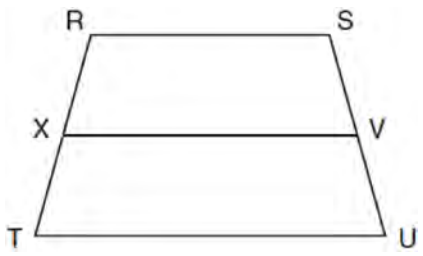

1 In the diagram below of trapezoid $RSUT$, $\overline{RS} \parallel \overline{TU}$, X is the midpoint of $\overline{RT}$, and V is the midpoint of $\overline{SU}$.

If $RS = 30$ and $XV = 44$, what is the length of $\overline{TU}$?
1) 37
2) 58
3) 74
4) 118

2 In ΔABC, $m\angle A = x$, $m\angle B = 2x + 2$, and $m\angle C = 3x + 4$. What is the value of x?
1) 29
2) 31
3) 59
4) 61

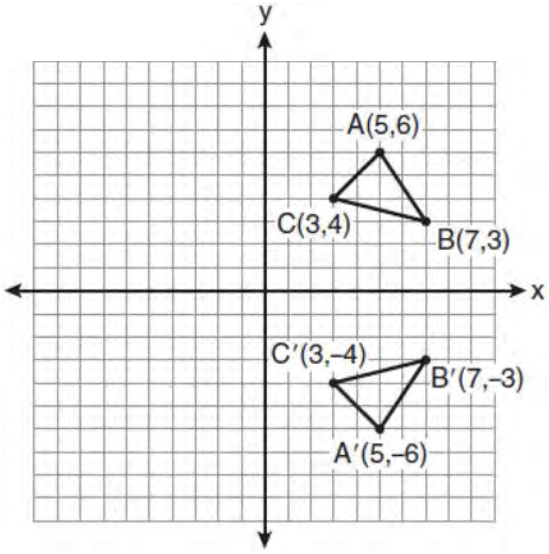

3 Which expression best describes the transformation shown in the diagram below?

1) same orientation; reflection
2) opposite orientation; reflection
3) same orientation; translation
4) opposite orientation; translation

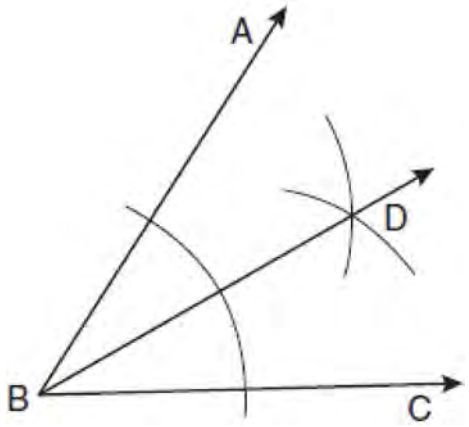

4 Based on the construction below, which statement must be true?

1) $m\angle ABD = \frac{1}{2} m\angle CBD$
2) $m\angle ABD = m\angle CBD$
3) $m\angle ABD = m\angle ABC$
4) $m\angle CBD = \frac{1}{2} m\angle ABD$

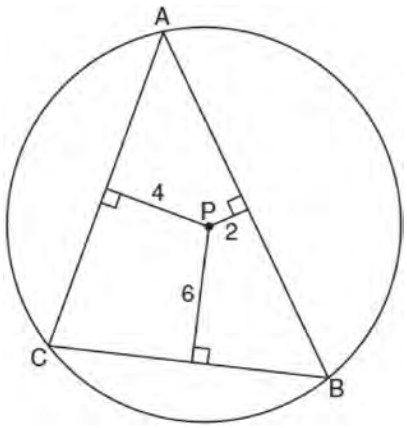

5 In the diagram below, ΔABC is inscribed in circle P. The distances from the center of circle P to each side of the triangle are shown.

Which statement about the sides of the triangle is true?
1) $AB > AC > BC$
2) $AB < AC$ and $AC > BC$
3) $AC > AB > BC$
4) $AC = AB$ and $AB > BC$

6 Which transformation is *not* always an isometry?
1) rotation
2) dilation
3) reflection
4) translation

7 In ΔABC, $\overline{AB} \cong \overline{BC}$. An altitude is drawn from B to $\overline{AC}$ and intersects $\overline{AC}$ at D. Which conclusion is *not* always true?
1) $\angle ABD \cong \angle CBD$
2) $\angle BDA \cong \angle BDC$
3) $\overline{AD} \cong \overline{BD}$
4) $\overline{AD} \cong \overline{DC}$

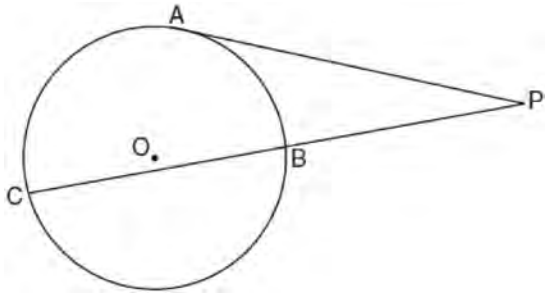

8 In the diagram below, tangent $\overline{PA}$ and secant $\overline{PBC}$ are drawn to circle O from external point P.

If $PB = 4$ and $BC = 5$, what is the length of $\overline{PA}$?
1) 20
2) 9
3) 8
4) 6

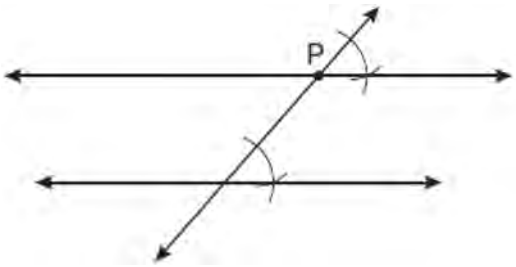

9 Which geometric principle is used to justify the construction below?

1) A line perpendicular to one of two parallel lines is perpendicular to the other.
2) Two lines are perpendicular if they intersect to form congruent adjacent angles.
3) When two lines are intersected by a transversal and alternate interior angles are congruent, the lines are parallel.
4) When two lines are intersected by a transversal and the corresponding angles are congruent, the lines are parallel.

10 Which equation represents the circle whose center is $(-2, 3)$ and whose radius is 5?
1) $(x-2)^2 + (y+3)^2 = 5$
2) $(x+2)^2 + (y-3)^2 = 5$
3) $(x+2)^2 + (y-3)^2 = 25$
4) $(x-2)^2 + (y+3)^2 = 25$

11 Towns A and B are 16 miles apart. How many points are 10 miles from town A and 12 miles from town B?
1) 1
2) 2
3) 3
4) 0

12 Lines j and k intersect at point P. Line m is drawn so that it is perpendicular to lines j and k at point P. Which statement is correct?
1) Lines j and k are in perpendicular planes.
2) Line m is in the same plane as lines j and k.
3) Line m is parallel to the plane containing lines j and k.
4) Line m is perpendicular to the plane containing lines j and k.

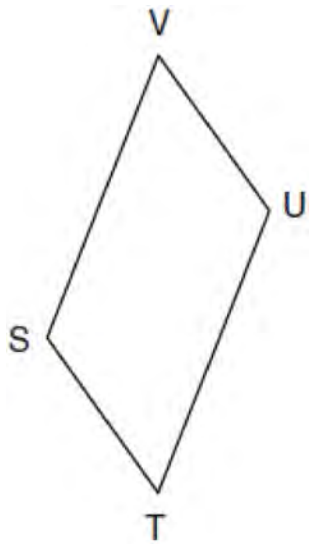

13 In the diagram below of parallelogram $STUV$, $SV = x + 3$, $VU = 2x - 1$, and $TU = 4x - 3$.

What is the length of $\overline{SV}$?
1) 5
2) 2
3) 7
4) 4

14 Which equation represents a line parallel to the line whose equation is $2y - 5x = 10$?
1) $5y - 2x = 25$
2) $5y + 2x = 10$
3) $4y - 10x = 12$
4) $2y + 10x = 8$

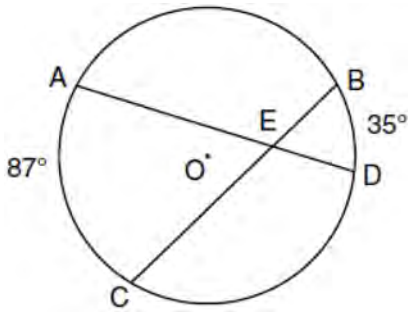

15 In the diagram below of circle O, chords $\overline{AD}$ and $\overline{BC}$ intersect at E, m$\widehat{AC}$ = 87, and m$\widehat{BD}$ = 35.

What is the degree measure of $\angle CEA$?
1) 87
2) 61
3) 43.5
4) 26

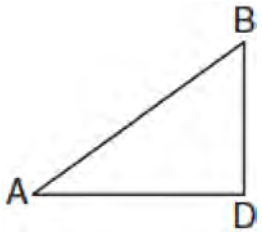

16 In the diagram below of ΔADB, m$\angle BDA$ = 90, $AD = 5\sqrt{2}$, and $AB = 2\sqrt{15}$.

What is the length of $\overline{BD}$?
1) $\sqrt{10}$
2) $\sqrt{20}$
3) $\sqrt{50}$
4) $\sqrt{110}$

17 What is the distance between the points $(-3, 2)$ and $(1, 0)$?
1) $2\sqrt{2}$
2) $2\sqrt{3}$
3) $5\sqrt{2}$
4) $2\sqrt{5}$

18 What is an equation of the line that contains the point $(3, -1)$ and is perpendicular to the line whose equation is $y = -3x + 2$?
1) $y = -3x + 8$
2) $y = -3x$
3) $y = \frac{1}{3}x$
4) $y = \frac{1}{3}x - 2$

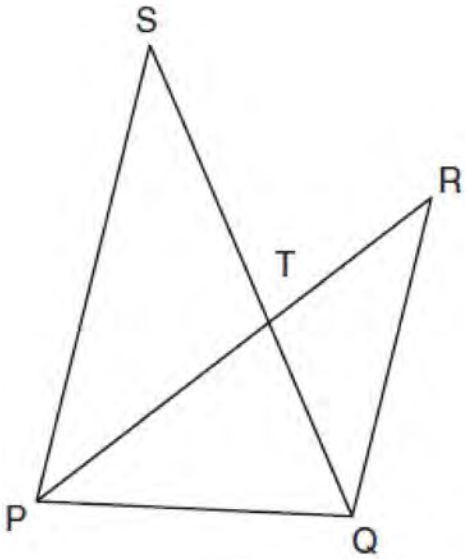

19 In the diagram below, $\overline{SQ}$ and $\overline{PR}$ intersect at T, $\overline{PQ}$ is drawn, and $\overline{PS} \parallel \overline{QR}$.

What technique can be used to prove that $\Delta PST \sim \Delta RQT$?
1) SAS
2) SSS
3) ASA
4) AA

20 The equation of a circle is $(x-2)^2 + (y+4)^2 = 4$. Which diagram is the graph of the circle?

1) 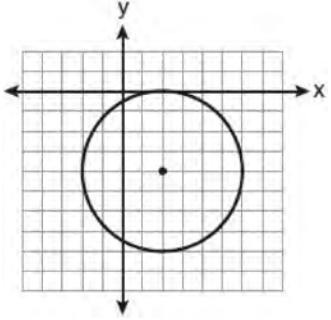

2) 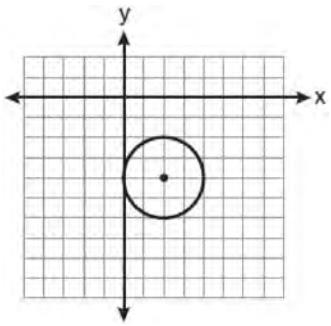

3) 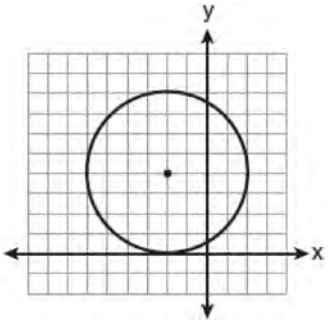

4) 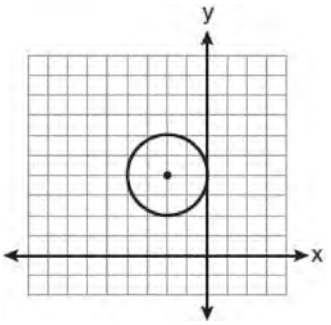

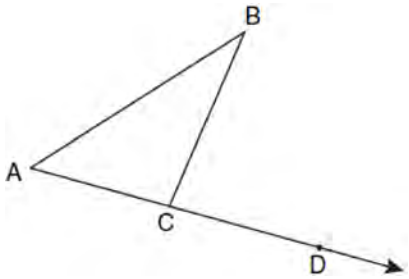

21 In the diagram below, ΔABC is shown with $\overline{AC}$ extended through point D.

If $m\angle BCD = 6x + 2$, $m\angle BAC = 3x + 15$, and $m\angle ABC = 2x - 1$, what is the value of x?

1) 12
2) $14\frac{10}{11}$
3) 16
4) $18\frac{1}{9}$

22 Given $\Delta ABC \sim \Delta DEF$ such that $\frac{AB}{DE} = \frac{3}{2}$. Which statement is *not* true?

1) $\frac{BC}{EF} = \frac{3}{2}$
2) $\frac{m\angle A}{m\angle D} = \frac{3}{2}$
3) $\frac{\text{area of } \Delta ABC}{\text{area of } \Delta DEF} = \frac{9}{4}$
4) $\frac{\text{perimeter of } \Delta ABC}{\text{perimeter of } \Delta DEF} = \frac{3}{2}$

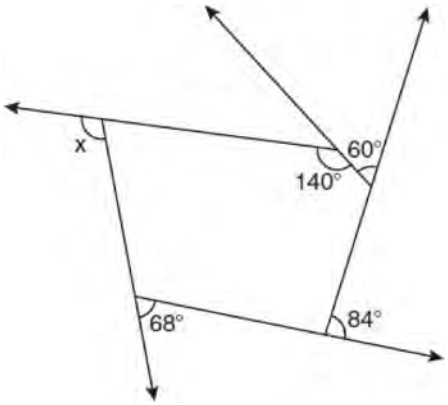

23 The pentagon in the diagram below is formed by five rays.

What is the degree measure of angle x?
1) 72
2) 96
3) 108
4) 112

24 Through a given point, P, on a plane, how many lines can be drawn that are perpendicular to that plane?
1) 1
2) 2
3) more than 2
4) none

25 What is the slope of a line that is perpendicular to the line whose equation is $3x + 4y = 12$?
1) $\frac{3}{4}$
2) $-\frac{3}{4}$
3) $\frac{4}{3}$
4) $-\frac{4}{3}$

26 What is the image of point $A(4, 2)$ after the composition of transformations defined by $R_{90°} \circ r_{y=x}$?
1) $(-4, 2)$
2) $(4, -2)$
3) $(-4, -2)$
4) $(2, -4)$

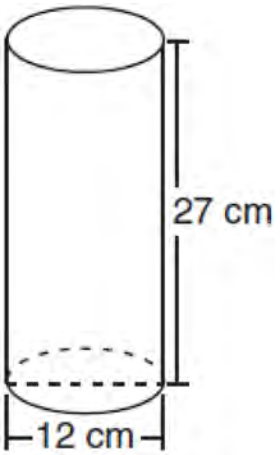

27 Which expression represents the volume, in cubic centimeters, of the cylinder represented in the diagram below?

1) 162π
2) 324π
3) 972π
4) $3,888\pi$

28 What is the inverse of the statement "If two triangles are not similar, their corresponding angles are not congruent"?
1) If two triangles are similar, their corresponding angles are not congruent.
2) If corresponding angles of two triangles are not congruent, the triangles are not similar.
3) If two triangles are similar, their corresponding angles are congruent.
4) If corresponding angles of two triangles are congruent, the triangles are similar.

29 In ΔRST, $m\angle RST = 46$ and $\overline{RS} \cong \overline{ST}$. Find $m\angle STR$.

30 Tim has a rectangular prism with a length of 10 centimeters, a width of 2 centimeters, and an unknown height. He needs to build another rectangular prism with a length of 5 centimeters and the same height as the original prism. The volume of the two prisms will be the same. Find the width, in centimeters, of the new prism.

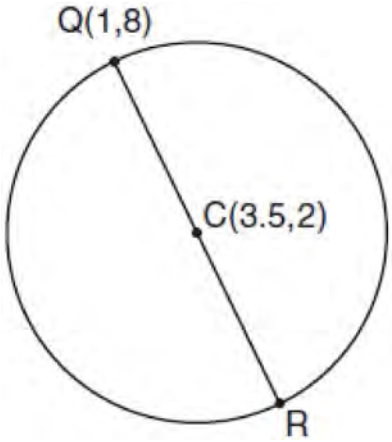

31 In the diagram below of circle C, $\overline{QR}$ is a diameter, and $Q(1, 8)$ and $C(3.5, 2)$ are points on a coordinate plane. Find and state the coordinates of point R.

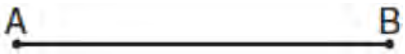

32 Using a compass and straightedge, and $\overline{AB}$ below, construct an equilateral triangle with all sides congruent to $\overline{AB}$. [Leave all construction marks.]

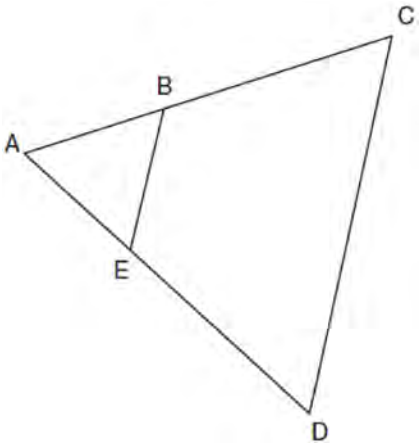

33 In the diagram below of ΔACD, E is a point on $\overline{AD}$ and B is a point on $\overline{AC}$, such that $\overline{EB} \parallel \overline{DC}$. If $AE = 3$, $ED = 6$, and $DC = 15$, find the length of $\overline{EB}$.

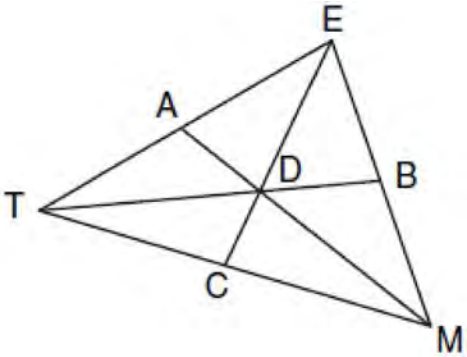

34 In the diagram below of ΔTEM, medians $\overline{TB}$, $\overline{EC}$, and $\overline{MA}$ intersect at D, and $TB = 9$. Find the length of $\overline{TD}$.

35 In ΔKLM, $m\angle K = 36$ and $KM = 5$. The transformation D_2 is performed on ΔKLM to form $\Delta K'L'M'$. Find $m\angle K'$. Justify your answer. Find the length of $\overline{K'M'}$. Justify your answer.

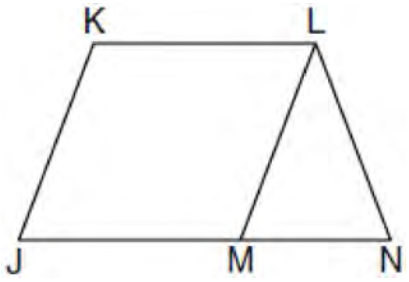

36 Given: $JKLM$ is a parallelogram.
$\overline{JM} \cong \overline{LN}$
$\angle LMN \cong \angle LNM$
Prove: $JKLM$ is a rhombus.

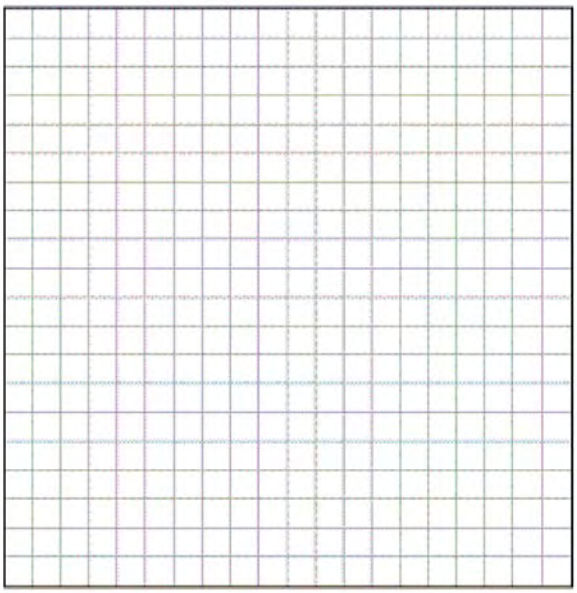

37 On the grid below, graph the points that are equidistant from both the x and y axes and the points that are 5 units from the origin. Label with an **X** all points that satisfy both conditions.

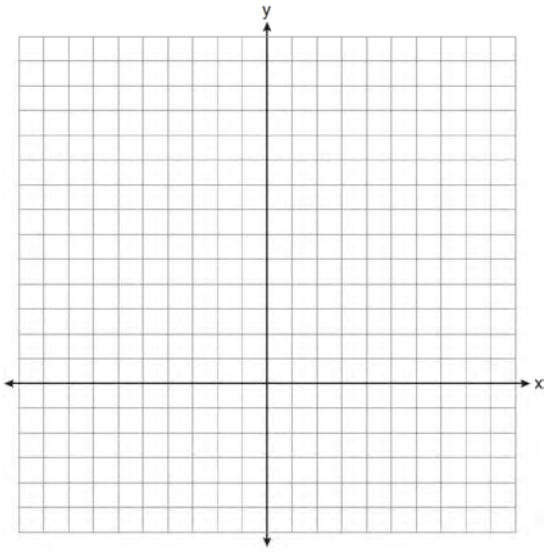

38 On the set of axes below, solve the following system of equations graphically for all values of x and y.

$$y = (x - 2)^2 + 4$$

$$4x + 2y = 14$$

0610ge

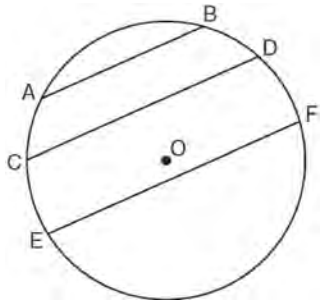

1 In the diagram below of circle O, chord $\overline{AB} \parallel$ chord $\overline{CD}$, and chord $\overline{CD} \parallel$ chord $\overline{EF}$.

Which statement must be true?
1) $\overset{\frown}{CE} \cong \overset{\frown}{DF}$
2) $\overset{\frown}{AC} \cong \overset{\frown}{DF}$
3) $\overset{\frown}{AC} \cong \overset{\frown}{CE}$
4) $\overset{\frown}{EF} \cong \overset{\frown}{CD}$

2 What is the negation of the statement "I am not going to eat ice cream"?
1) I like ice cream.
2) I am going to eat ice cream.
3) If I eat ice cream, then I like ice cream.
4) If I don't like ice cream, then I don't eat ice cream.

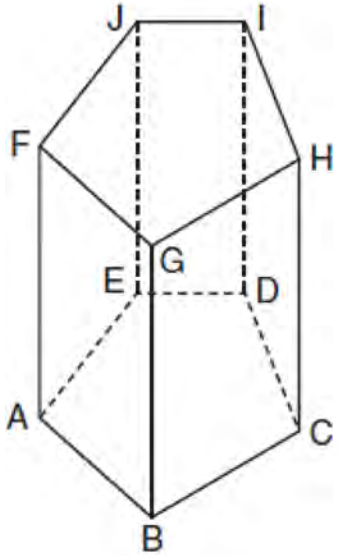

3 The diagram below shows a right pentagonal prism.

Which statement is always true?
1) $\overline{BC} \parallel \overline{ED}$
2) $\overline{FG} \parallel \overline{CD}$
3) $\overline{FJ} \parallel \overline{IH}$
4) $\overline{GB} \parallel \overline{HC}$

4 In isosceles triangle ABC, $AB = BC$. Which statement will always be true?
1) $m\angle B = m\angle A$
2) $m\angle A > m\angle B$
3) $m\angle A = m\angle C$
4) $m\angle C < m\angle B$

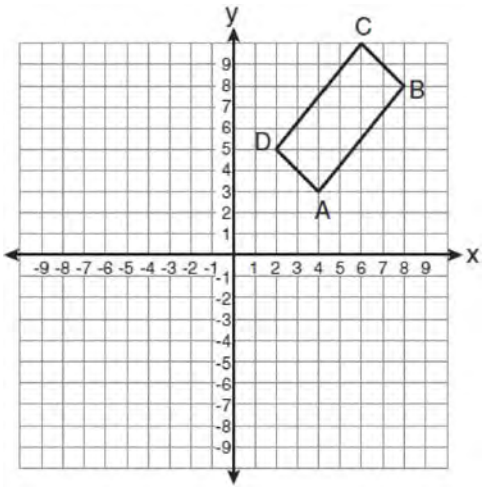

5 The rectangle *ABCD* shown in the diagram below will be reflected across the *x*-axis.

What will *not* be preserved?
1) slope of $\overline{AB}$
2) parallelism of $\overline{AB}$ and $\overline{CD}$
3) length of $\overline{AB}$
4) measure of $\angle A$

6 A right circular cylinder has an altitude of 11 feet and a radius of 5 feet. What is the lateral area, in square feet, of the cylinder, to the *nearest tenth*?
1) 172.7
2) 172.8
3) 345.4
4) 345.6

7 A transversal intersects two lines. Which condition would always make the two lines parallel?
1) Vertical angles are congruent.
2) Alternate interior angles are congruent.
3) Corresponding angles are supplementary.
4) Same-side interior angles are complementary.

8 If the diagonals of a quadrilateral do *not* bisect each other, then the quadrilateral could be a
1) rectangle
2) rhombus
3) square
4) trapezoid

9 What is the converse of the statement "If Bob does his homework, then George gets candy"?
1) If George gets candy, then Bob does his homework.
2) Bob does his homework if and only if George gets candy.
3) If George does not get candy, then Bob does not do his homework.
4) If Bob does not do his homework, then George does not get candy.

10 In ΔPQR, $PQ = 8$, $QR = 12$, and $RP = 13$. Which statement about the angles of ΔPQR must be true?
1) $m\angle Q > m\angle P > m\angle R$
2) $m\angle Q > m\angle R > m\angle P$
3) $m\angle R > m\angle P > m\angle Q$
4) $m\angle P > m\angle R > m\angle Q$

11 Given: $y = \frac{1}{4}x - 3$

$y = x^2 + 8x + 12$

In which quadrant will the graphs of the given equations intersect?
1) I
2) II
3) III
4) IV

12 Which diagram shows the construction of an equilateral triangle?

1) 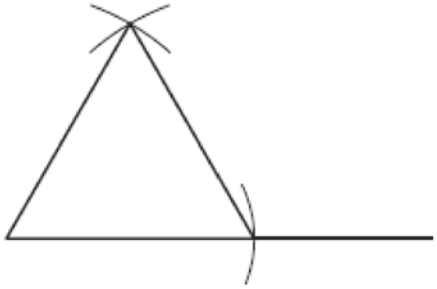

2) 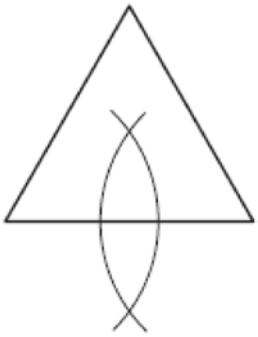

3) 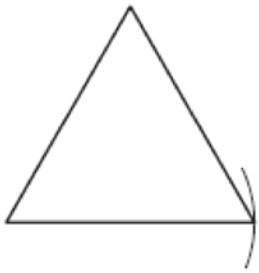

4) 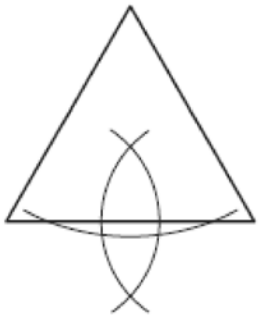

13 Line segment *AB* is tangent to circle *O* at *A*. Which type of triangle is always formed when points *A*, *B*, and *O* are connected?
1) right
2) obtuse
3) scalene
4) isosceles

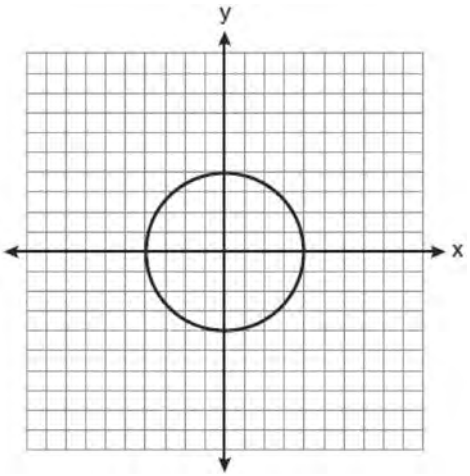

14 What is an equation for the circle shown in the graph below?

1) $x^2 + y^2 = 2$
2) $x^2 + y^2 = 4$
3) $x^2 + y^2 = 8$
4) $x^2 + y^2 = 16$

15 Which transformation can map the letter S onto itself?
1) glide reflection
2) translation
3) line reflection
4) rotation

16 In isosceles trapezoid $ABCD$, $\overline{AB} \cong \overline{CD}$. If $BC = 20$, $AD = 36$, and $AB = 17$, what is the length of the altitude of the trapezoid?
1) 10
2) 12
3) 15
4) 16

17 In plane $\mathcal{P}$, lines m and n intersect at point A. If line k is perpendicular to line m and line n at point A, then line k is
1) contained in plane $\mathcal{P}$
2) parallel to plane $\mathcal{P}$
3) perpendicular to plane $\mathcal{P}$
4) skew to plane $\mathcal{P}$

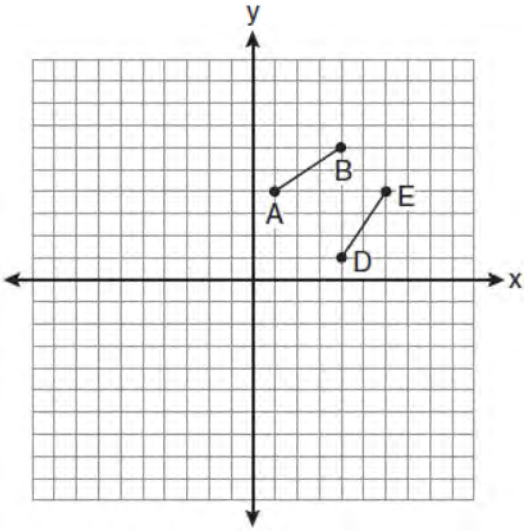

18 The diagram below shows $\overline{AB}$ and $\overline{DE}$.

Which transformation will move $\overline{AB}$ onto $\overline{DE}$ such that point D is the image of point A and point E is the image of point B?
1) $T_{3,-3}$
2) $D_{\frac{1}{2}}$
3) $R_{90°}$
4) $r_{y=x}$

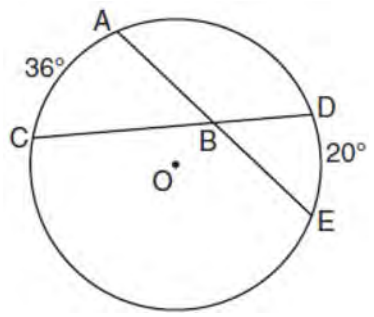

19 In the diagram below of circle O, chords $\overline{AE}$ and $\overline{DC}$ intersect at point B, such that $m\widehat{AC} = 36$ and $m\widehat{DE} = 20$.

What is $m\angle ABC$?
1) 56
2) 36
3) 28
4) 8

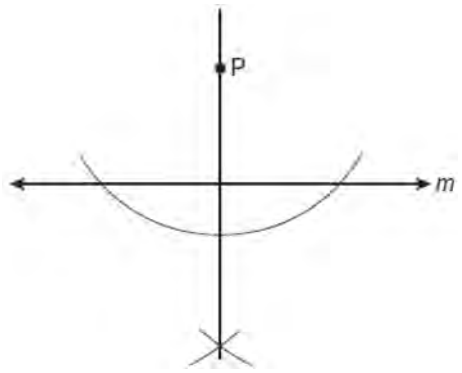

20 The diagram below shows the construction of a line through point P perpendicular to line m.

Which statement is demonstrated by this construction?
1) If a line is parallel to a line that is perpendicular to a third line, then the line is also perpendicular to the third line.
2) The set of points equidistant from the endpoints of a line segment is the perpendicular bisector of the segment.
3) Two lines are perpendicular if they are equidistant from a given point.
4) Two lines are perpendicular if they intersect to form a vertical line.

21 What is the length, to the *nearest tenth,* of the line segment joining the points $(-4, 2)$ and $(146, 52)$?
1) 141.4
2) 150.5
3) 151.9
4) 158.1

22 What is the slope of a line perpendicular to the line whose equation is $y = 3x + 4$?
1) $\frac{1}{3}$
2) $-\frac{1}{3}$
3) 3
4) -3

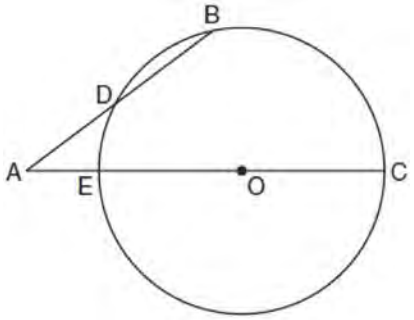

23 In the diagram below of circle O, secant $\overline{AB}$ intersects circle O at D, secant $\overline{AOC}$ intersects circle O at E, $AE = 4$, $AB = 12$, and $DB = 6$.

(Not drawn to scale)

What is the length of $\overline{OC}$?
1) 4.5
2) 7
3) 9
4) 14

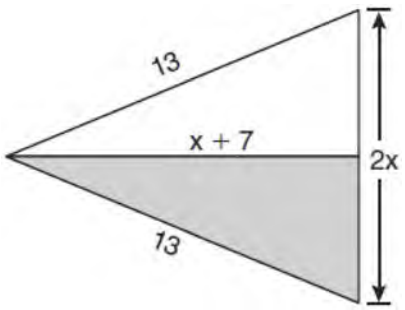

24 The diagram below shows a pennant in the shape of an isosceles triangle. The equal sides each measure 13, the altitude is $x + 7$, and the base is $2x$.

What is the length of the base?
1) 5
2) 10
3) 12
4) 24

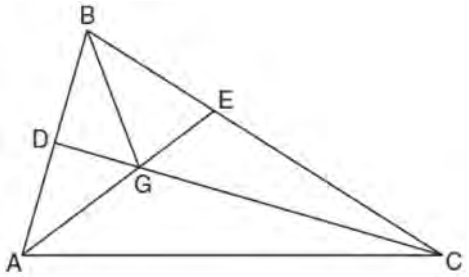

25 In the diagram below of ΔABC, $\overline{CD}$ is the bisector of $\angle BCA$, $\overline{AE}$ is the bisector of $\angle CAB$, and $\overline{BG}$ is drawn.

Which statement must be true?
1) $DG = EG$
2) $AG = BG$
3) $\angle AEB \cong \angle AEC$
4) $\angle DBG \cong \angle EBG$

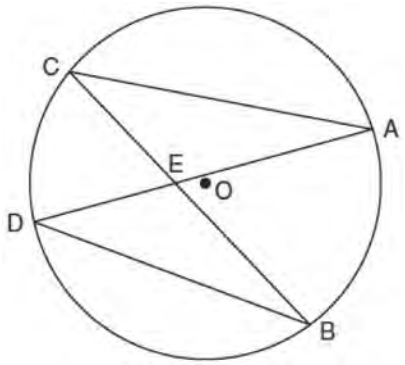

26 In the diagram below of circle O, chords $\overline{AD}$ and $\overline{BC}$ intersect at E.

Which relationship must be true?
1) $\Delta CAE \cong \Delta DBE$
2) $\Delta AEC \sim \Delta BED$
3) $\angle ACB \cong \angle CBD$
4) $\overset{\frown}{CA} \cong \overset{\frown}{DB}$

27 Two lines are represented by the equations $-\frac{1}{2}y = 6x + 10$ and $y = mx$. For which value of m will the lines be parallel?
1) -12
2) -3
3) 3
4) 12

28 The coordinates of the vertices of parallelogram $ABCD$ are $A(-3,2)$, $B(-2,-1)$, $C(4,1)$, and $D(3,4)$. The slopes of which line segments could be calculated to show that $ABCD$ is a rectangle?
1) $\overline{AB}$ and $\overline{DC}$
2) $\overline{AB}$ and $\overline{BC}$
3) $\overline{AD}$ and $\overline{BC}$
4) $\overline{AC}$ and $\overline{BD}$

29 Tim is going to paint a wooden sphere that has a diameter of 12 inches. Find the surface area of the sphere, to the *nearest square inch*.

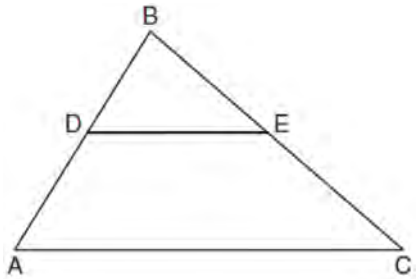

30 In the diagram below of ΔABC, $\overline{DE}$ is a midsegment of ΔABC, $DE = 7$, $AB = 10$, and $BC = 13$. Find the perimeter of ΔABC.

31 In right ΔDEF, $m\angle D = 90$ and $m\angle F$ is 12 degrees less than twice $m\angle E$. Find $m\angle E$.

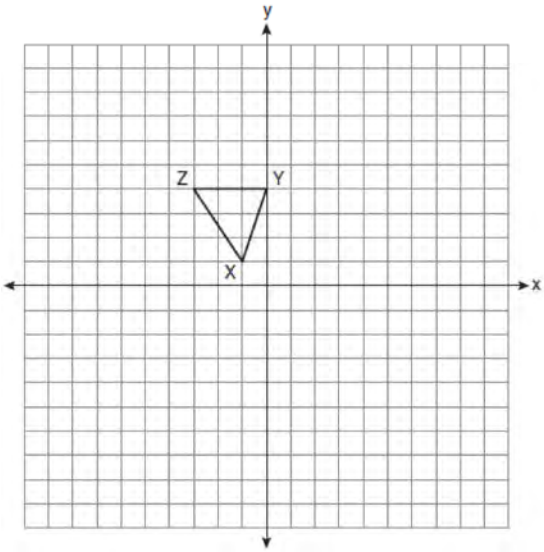

32 Triangle XYZ, shown in the diagram below, is reflected over the line $x = 2$. State the coordinates of $\Delta X'Y'Z'$, the image of ΔXYZ.

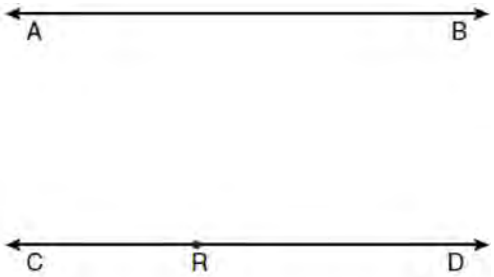

33 Two lines, $\overleftrightarrow{AB}$ and $\overleftrightarrow{CRD}$, are parallel and 10 inches apart. Sketch the locus of all points that are equidistant from $\overleftrightarrow{AB}$ and $\overleftrightarrow{CRD}$ and 7 inches from point R. Label with an **X** each point that satisfies both conditions.

34 The base of a pyramid is a rectangle with a width of 6 cm and a length of 8 cm. Find, in centimeters, the height of the pyramid if the volume is 288 cm^3.

35 Given: Quadrilateral $ABCD$ with $\overline{AB} \cong \overline{CD}$, $\overline{AD} \cong \overline{BC}$, and diagonal $\overline{BD}$ is drawn
Prove: $\angle BDC \cong \angle ABD$

36 Find an equation of the line passing through the point $(6, 5)$ and perpendicular to the line whose equation is $2y + 3x = 6$.

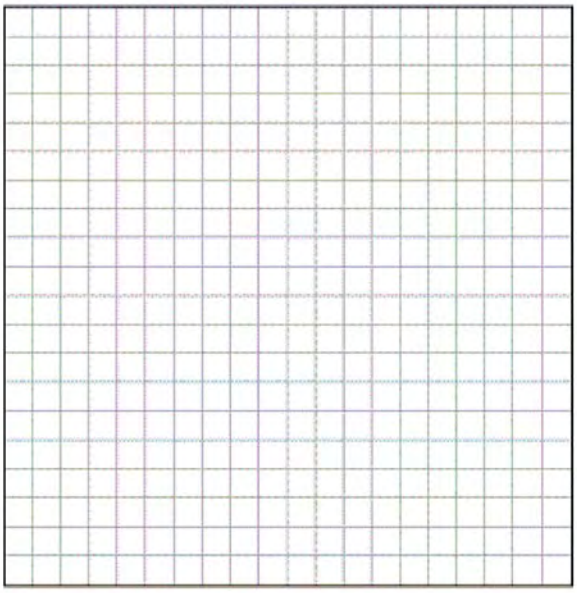

37 Write an equation of the circle whose diameter $\overline{AB}$ has endpoints $A(-4, 2)$ and $B(4, -4)$. [The use of the grid below is optional.]

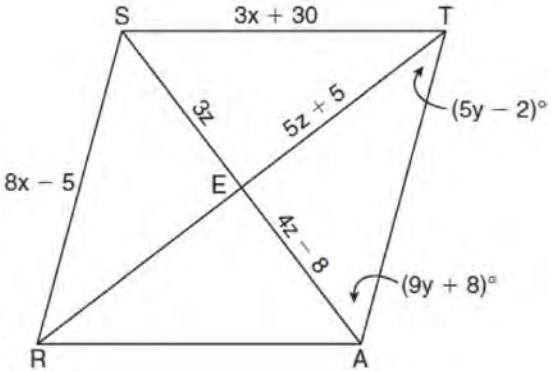

38 In the diagram below, quadrilateral $STAR$ is a rhombus with diagonals $\overline{SA}$ and $\overline{TR}$ intersecting at E. $ST = 3x + 30$, $SR = 8x - 5$, $SE = 3z$, $TE = 5z + 5$, $AE = 4z - 8$, $m\angle RTA = 5y - 2$, and $m\angle TAS = 9y + 8$. Find SR, RT, and $m\angle TAS$.

0810ge

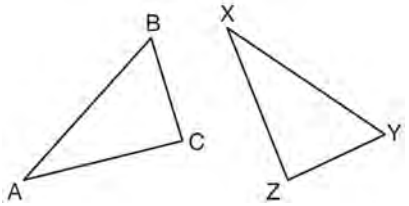

1 In the diagram below, $\Delta ABC \cong \Delta XYZ$.

Which two statements identify corresponding congruent parts for these triangles?

1) $\overline{AB} \cong \overline{XY}$ and $\angle C \cong \angle Y$
2) $\overline{AB} \cong \overline{YZ}$ and $\angle C \cong \angle X$
3) $\overline{BC} \cong \overline{XY}$ and $\angle A \cong \angle Y$
4) $\overline{BC} \cong \overline{YZ}$ and $\angle A \cong \angle X$

2 A support beam between the floor and ceiling of a house forms a 90º angle with the floor. The builder wants to make sure that the floor and ceiling are parallel. Which angle should the support beam form with the ceiling?

1) 45º
2) 60º
3) 90º
4) 180º

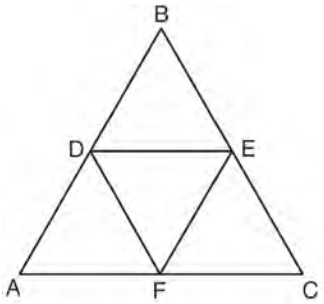

3 In the diagram below, the vertices of ΔDEF are the midpoints of the sides of equilateral triangle ABC, and the perimeter of ΔABC is 36 cm.

What is the length, in centimeters, of $\overline{EF}$?

1) 6
2) 12
3) 18
4) 4

4 What is the solution of the following system of equations?

$$y = (x+3)^2 - 4$$
$$y = 2x + 5$$

1) $(0, -4)$
2) $(-4, 0)$
3) $(-4, -3)$ and $(0, 5)$
4) $(-3, -4)$ and $(5, 0)$

5 One step in a construction uses the endpoints of $\overline{AB}$ to create arcs with the same radii. The arcs intersect above and below the segment. What is the relationship of $\overline{AB}$ and the line connecting the points of intersection of these arcs?

1) collinear
2) congruent
3) parallel
4) perpendicular

6 If $\Delta ABC \sim \Delta ZXY$, $m\angle A = 50$, and $m\angle C = 30$, what is $m\angle X$?
1) 30
2) 50
3) 80
4) 100

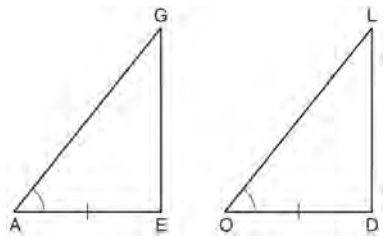

7 In the diagram below of ΔAGE and ΔOLD, $\angle GAE \cong \angle LOD$, and $\overline{AE} \cong \overline{OD}$.

To prove that ΔAGE and ΔOLD are congruent by SAS, what other information is needed?
1) $\overline{GE} \cong \overline{LD}$
2) $\overline{AG} \cong \overline{OL}$
3) $\angle AGE \cong \angle OLD$
4) $\angle AEG \cong \angle ODL$

8 Point A is not contained in plane $\mathcal{B}$. How many lines can be drawn through point A that will be perpendicular to plane $\mathcal{B}$?
1) one
2) two
3) zero
4) infinite

9 The equation of a circle is $x^2 + (y-7)^2 = 16$. What are the center and radius of the circle?
1) center = $(0, 7)$; radius = 4
2) center = $(0, 7)$; radius = 16
3) center = $(0, -7)$; radius = 4
4) center = $(0, -7)$; radius = 16

10 What is an equation of the line that passes through the point $(7, 3)$ and is parallel to the line $4x + 2y = 10$?
1) $y = \frac{1}{2}x - \frac{1}{2}$
2) $y = -\frac{1}{2}x + \frac{13}{2}$
3) $y = 2x - 11$
4) $y = -2x + 17$

11 In ΔABC, $AB = 7$, $BC = 8$, and $AC = 9$. Which list has the angles of ΔABC in order from smallest to largest?
1) $\angle A, \angle B, \angle C$
2) $\angle B, \angle A, \angle C$
3) $\angle C, \angle B, \angle A$
4) $\angle C, \angle A, \angle B$

12 Tangents $\overline{PA}$ and $\overline{PB}$ are drawn to circle O from an external point, P, and radii $\overline{OA}$ and $\overline{OB}$ are drawn. If $m\angle APB = 40$, what is the measure of $\angle AOB$?
1) 140º
2) 100º
3) 70º
4) 50º

13 What is the length of the line segment with endpoints $(-6, 4)$ and $(2, -5)$?
1) $\sqrt{13}$
2) $\sqrt{17}$
3) $\sqrt{72}$
4) $\sqrt{145}$

14 The lines represented by the equations $y + \frac{1}{2}x = 4$ and $3x + 6y = 12$ are
1) the same line
2) parallel
3) perpendicular
4) neither parallel nor perpendicular

15 A transformation of a polygon that always preserves both length and orientation is
1) dilation
2) translation
3) line reflection
4) glide reflection

16 In which polygon does the sum of the measures of the interior angles equal the sum of the measures of the exterior angles?
1) triangle
2) hexagon
3) octagon
4) quadrilateral

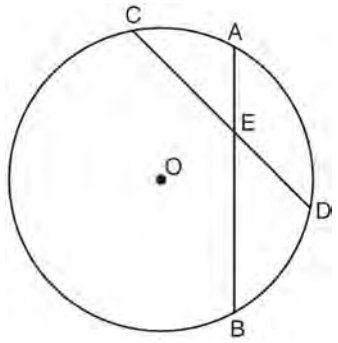

17 In the diagram below of circle O, chords $\overline{AB}$ and $\overline{CD}$ intersect at E.

If $CE = 10$, $ED = 6$, and $AE = 4$, what is the length of $\overline{EB}$?
1) 15
2) 12
3) 6.7
4) 2.4

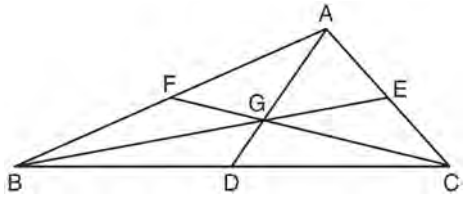

18 In the diagram below of ΔABC, medians $\overline{AD}$, $\overline{BE}$, and $\overline{CF}$ intersect at G.

If $CF = 24$, what is the length of $\overline{FG}$?
1) 8
2) 10
3) 12
4) 16

19 If a line segment has endpoints $A(3x+5, 3y)$ and $B(x-1, -y)$, what are the coordinates of the midpoint of $\overline{AB}$?
1) $(x+3, 2y)$
2) $(2x+2, y)$
3) $(2x+3, y)$
4) $(4x+4, 2y)$

20 If the surface area of a sphere is represented by 144π, what is the volume in terms of π?
1) 36π
2) 48π
3) 216π
4) 288π

21 Which transformation of the line $x = 3$ results in an image that is perpendicular to the given line?
1) $r_{x\text{-axis}}$
2) $r_{y\text{-axis}}$
3) $r_{y=x}$
4) $r_{x=1}$

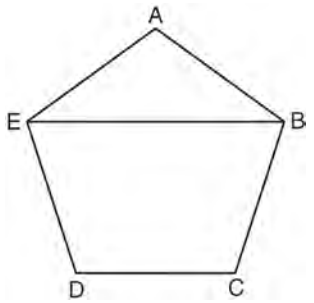

22 In the diagram below of regular pentagon *ABCDE*, $\overline{EB}$ is drawn.

What is the measure of $\angle AEB$?
1) 36°
2) 54°
3) 72°
4) 108°

23 ΔABC is similar to ΔDEF. The ratio of the length of $\overline{AB}$ to the length of $\overline{DE}$ is $3:1$. Which ratio is also equal to $3:1$?
1) $\frac{m\angle A}{m\angle D}$
2) $\frac{m\angle B}{m\angle F}$
3) $\frac{\text{area of } \Delta ABC}{\text{area of } \Delta DEF}$
4) $\frac{\text{perimeter of } \Delta ABC}{\text{perimeter of } \Delta DEF}$

24 What is the slope of a line perpendicular to the line whose equation is $2y = -6x + 8$?
1) -3
2) $\frac{1}{6}$
3) $\frac{1}{3}$
4) -6

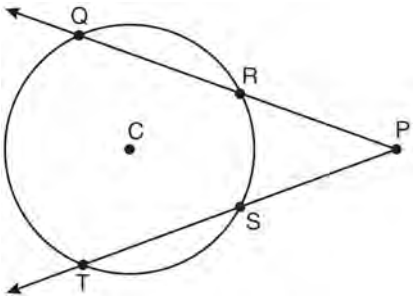

25 In the diagram below of circle *C*, $m\widehat{QT} = 140$, and $m\angle P = 40$.

What is $m\widehat{RS}$?
1) 50
2) 60
3) 90
4) 110

26 Which statement is logically equivalent to "If it is warm, then I go swimming"
1) If I go swimming, then it is warm.
2) If it is warm, then I do not go swimming.
3) If I do not go swimming, then it is not warm.
4) If it is not warm, then I do not go swimming.

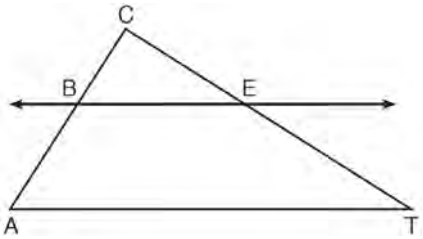

27 In the diagram below of ΔACT, $\overleftrightarrow{BE} \parallel \overline{AT}$.

If $CB = 3$, $CA = 10$, and $CE = 6$, what is the length of $\overline{ET}$?
1) 5
2) 14
3) 20
4) 26

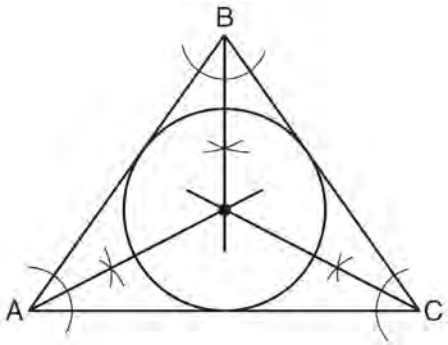

28 Which geometric principle is used in the construction shown below?

1) The intersection of the angle bisectors of a triangle is the center of the inscribed circle.
2) The intersection of the angle bisectors of a triangle is the center of the circumscribed circle.
3) The intersection of the perpendicular bisectors of the sides of a triangle is the center of the inscribed circle.
4) The intersection of the perpendicular bisectors of the sides of a triangle is the center of the circumscribed circle.

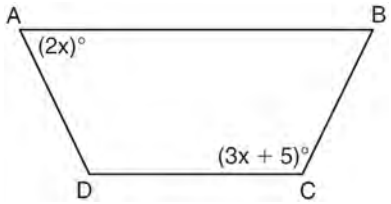

29 The diagram below shows isosceles trapezoid $ABCD$ with $\overline{AB} \parallel \overline{DC}$ and $\overline{AD} \cong \overline{BC}$. If $m\angle BAD = 2x$ and $m\angle BCD = 3x + 5$, find $m\angle BAD$.

30 A right circular cone has a base with a radius of 15 cm, a vertical height of 20 cm, and a slant height of 25 cm. Find, in terms of' π, the number of square centimeters in the lateral area of the cone.

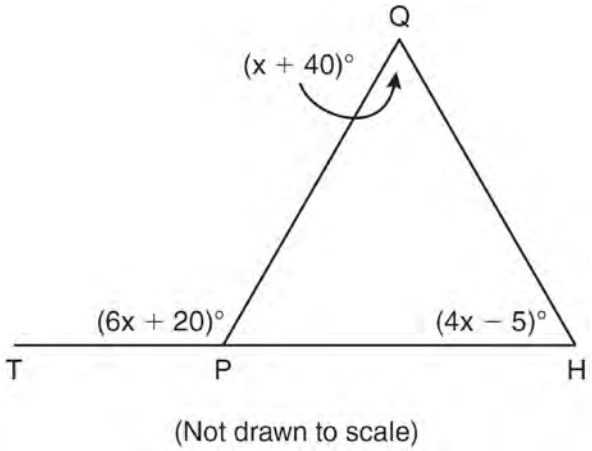

31 In the diagram below of ΔHQP, side $\overline{HP}$ is extended through P to T, $m\angle QPT = 6x + 20$, $m\angle HQP = x + 40$, and $m\angle PHQ = 4x - 5$. Find $m\angle QPT$.

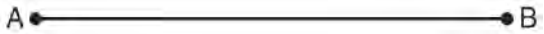

32 On the line segment below, use a compass and straightedge to construct equilateral triangle ABC. [Leave all construction marks.]

33 In the diagram below, car A is parked 7 miles from car B. Sketch the points that are 4 miles from car A and sketch the points that are 4 miles from car B. Label with an **X** all points that satisfy both conditions.

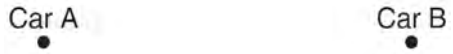

34 Write an equation for circle O shown on the graph below.

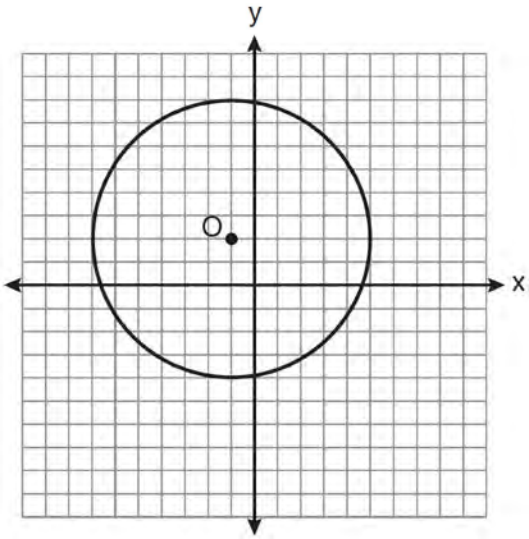

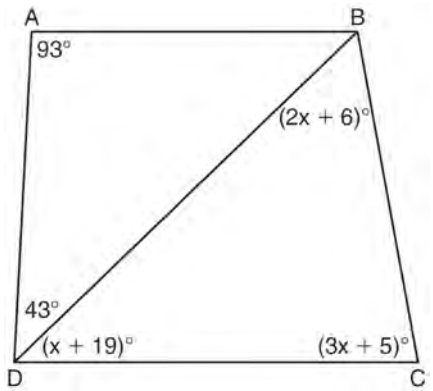

35 In the diagram below of quadrilateral $ABCD$ with diagonal $\overline{BD}$, $m\angle A = 93$, $m\angle ADB = 43$, $m\angle C = 3x + 5$, $m\angle BDC = x + 19$, and $m\angle DBC = 2x + 6$. Determine if $\overline{AB}$ is parallel to $\overline{DC}$. Explain your reasoning.

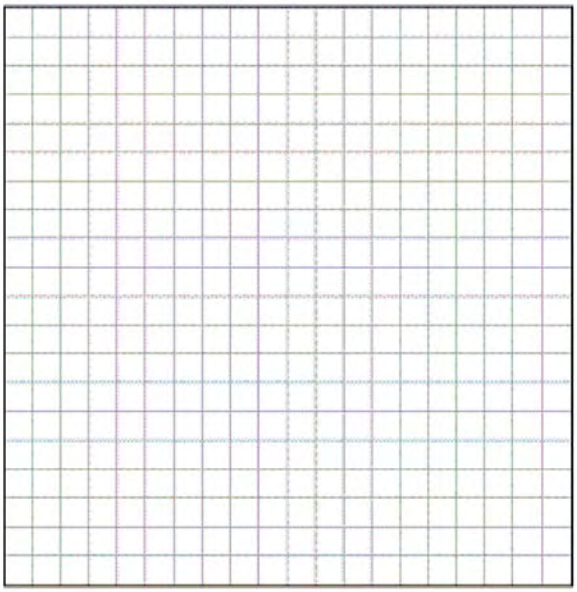

36 The coordinates of the vertices of ΔABC $A(1,3)$, $B(-2,2)$ and $C(0,-2)$. On the grid below, graph and label $\Delta A''B''C''$, the result of the composite transformation $D_2 \circ T_{3,-2}$. State the coordinates of A'', B'', and C''.

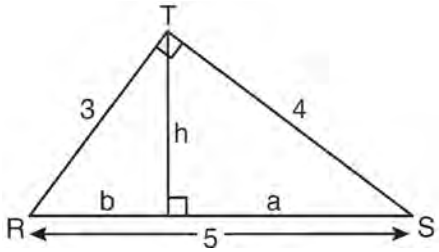

37 In the diagram below, ΔRST is a 3 – 4 – 5 right triangle. The altitude, h, to the hypotenuse has been drawn. Determine the length of h.

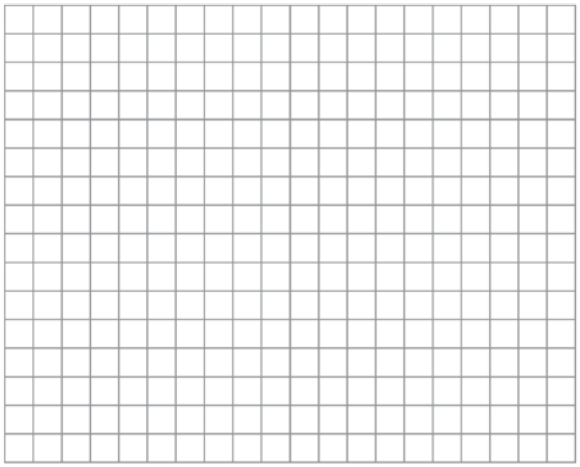

38 Given: Quadrilateral $ABCD$ has vertices $A(-5,6)$, $B(6,6)$, $C(8,-3)$, and $D(-3,-3)$.
Prove: Quadrilateral $ABCD$ is a parallelogram but is neither a rhombus nor a rectangle. [The use of the grid below is optional.]

0111ge

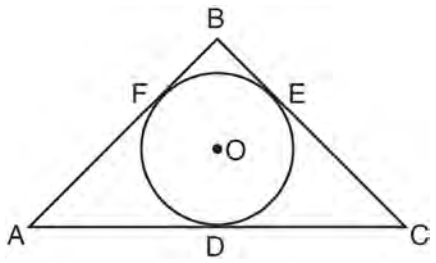

1 In the diagram below, $\overline{AB}$, $\overline{BC}$, and $\overline{AC}$ are tangents to circle O at points F, E, and D, respectively, $AF = 6$, $CD = 5$, and $BE = 4$.

What is the perimeter of ΔABC?
1) 15
2) 25
3) 30
4) 60

2 Quadrilateral $MNOP$ is a trapezoid with $\overline{MN} \parallel \overline{OP}$. If $M'N'O'P'$ is the image of $MNOP$ after a reflection over the x-axis, which two sides of quadrilateral $M'N'O'P'$ are parallel?
1) $\overline{M'N'}$ and $\overline{O'P'}$
2) $\overline{M'N'}$ and $\overline{N'O'}$
3) $\overline{P'M'}$ and $\overline{O'P'}$
4) $\overline{P'M'}$ and $\overline{N'O'}$

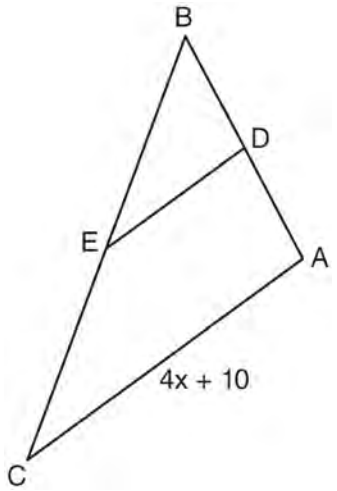

3 In the diagram below of ΔABC, D is the midpoint of $\overline{AB}$, and E is the midpoint of $\overline{BC}$.

If $AC = 4x + 10$, which expression represents DE?
1) $x + 2.5$
2) $2x + 5$
3) $2x + 10$
4) $8x + 20$

4 Which statement is true about every parallelogram?
1) All four sides are congruent.
2) The interior angles are all congruent.
3) Two pairs of opposite sides are congruent.
4) The diagonals are perpendicular to each other.

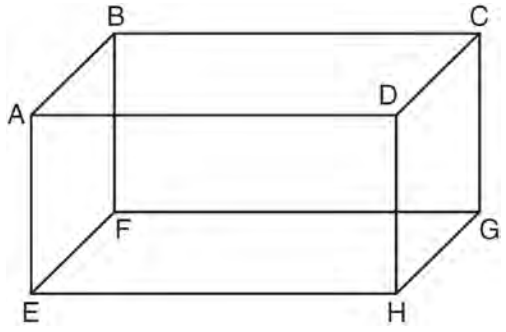

5 The diagram below shows a rectangular prism.

Which pair of edges are segments of lines that are coplanar?
1) $\overline{AB}$ and $\overline{DH}$
2) $\overline{AE}$ and $\overline{DC}$
3) $\overline{BC}$ and $\overline{EH}$
4) $\overline{CG}$ and $\overline{EF}$

6 A line segment has endpoints $A(7,-1)$ and $B(-3,3)$. What are the coordinates of the midpoint of $\overline{AB}$?
1) $(1,2)$
2) $(2,1)$
3) $(-5,2)$
4) $(5,-2)$

7 What is the image of the point $(-5,2)$ under the translation $T_{3,-4}$?
1) $(-9,5)$
2) $(-8,6)$
3) $(-2,-2)$
4) $(-15,-8)$

8 When writing a geometric proof, which angle relationship could be used alone to justify that two angles are congruent?
1) supplementary angles
2) linear pair of angles
3) adjacent angles
4) vertical angles

9 Plane $\mathcal{R}$ is perpendicular to line k and plane $\mathcal{D}$ is perpendicular to line k. Which statement is correct?
1) Plane $\mathcal{R}$ is perpendicular to plane $\mathcal{D}$.
2) Plane $\mathcal{R}$ is parallel to plane $\mathcal{D}$.
3) Plane $\mathcal{R}$ intersects plane $\mathcal{D}$.
4) Plane $\mathcal{R}$ bisects plane $\mathcal{D}$.

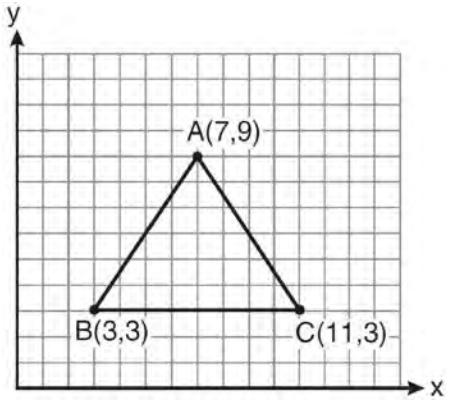

10 The vertices of the triangle in the diagram below are $A(7,9)$, $B(3,3)$, and $C(11,3)$.

What are the coordinates of the centroid of ΔABC?
1) $(5,6)$
2) $(7,3)$
3) $(7,5)$
4) $(9,6)$

11 Which set of numbers does *not* represent the sides of a right triangle?
1) $\{6,8,10\}$
2) $\{8,15,17\}$
3) $\{8,24,25\}$
4) $\{15,36,39\}$

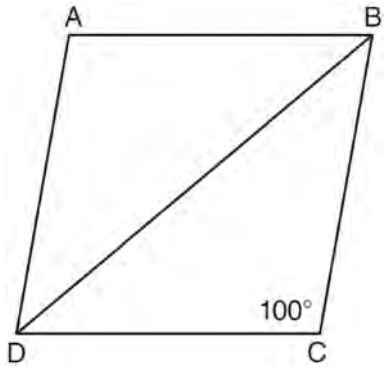

12 In the diagram below of rhombus $ABCD$, $m\angle C = 100$.

What is $m\angle DBC$?
1) 40
2) 45
3) 50
4) 80

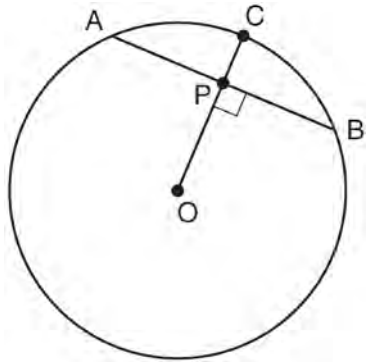

13 In the diagram below of circle O, radius $\overline{OC}$ is 5 cm. Chord $\overline{AB}$ is 8 cm and is perpendicular to $\overline{OC}$ at point P.

What is the length of $\overline{OP}$, in centimeters?
1) 8
2) 2
3) 3
4) 4

14 What is an equation of the line that passes through the point $(-2, 3)$ and is parallel to the line whose equation is $y = \frac{3}{2}x - 4$?
1) $y = \frac{-2}{3}x$
2) $y = \frac{-2}{3}x + \frac{5}{3}$
3) $y = \frac{3}{2}x$
4) $y = \frac{3}{2}x + 6$

15 In scalene triangle ABC, $m\angle B = 45$ and $m\angle C = 55$. What is the order of the sides in length, from longest to shortest?
1) $\overline{AB}, \overline{BC}, \overline{AC}$
2) $\overline{BC}, \overline{AC}, \overline{AB}$
3) $\overline{AC}, \overline{BC}, \overline{AB}$
4) $\overline{BC}, \overline{AB}, \overline{AC}$

16 What is an equation of a circle with center $(7, -3)$ and radius 4?
1) $(x-7)^2 + (y+3)^2 = 4$
2) $(x+7)^2 + (y-3)^2 = 4$
3) $(x-7)^2 + (y+3)^2 = 16$
4) $(x+7)^2 + (y-3)^2 = 16$

17 What is the volume, in cubic centimeters, of a cylinder that has a height of 15 cm and a diameter of 12 cm?
1) 180π
2) 540π
3) 675π
4) $2,160\pi$

18 Which compound statement is true?
1) A triangle has three sides and a quadrilateral has five sides.
2) A triangle has three sides if and only if a quadrilateral has five sides.
3) If a triangle has three sides, then a quadrilateral has five sides.
4) A triangle has three sides or a quadrilateral has five sides.

19 The two lines represented by the equations below are graphed on a coordinate plane.

$$x + 6y = 12$$

$$3(x - 2) = -y - 4$$

Which statement best describes the two lines?
1) The lines are parallel.
2) The lines are the same line.
3) The lines are perpendicular.
4) The lines intersect at an angle other than 90°.

20 Which diagram shows the construction of the perpendicular bisector of $\overline{AB}$?

1)
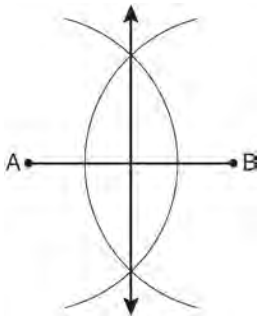

2)
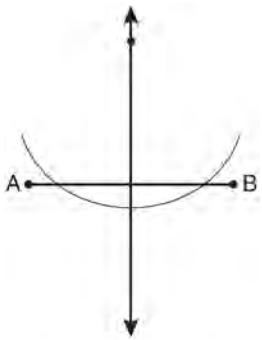

3)
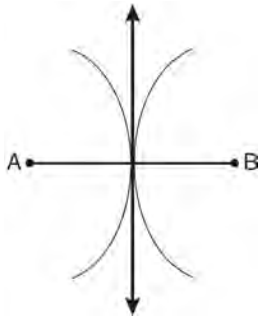

4)
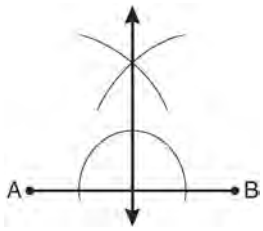

21 In circle O, a diameter has endpoints $(-5, 4)$ and $(3, -6)$. What is the length of the diameter?
1) $\sqrt{2}$
2) $2\sqrt{2}$
3) $\sqrt{10}$
4) $2\sqrt{41}$

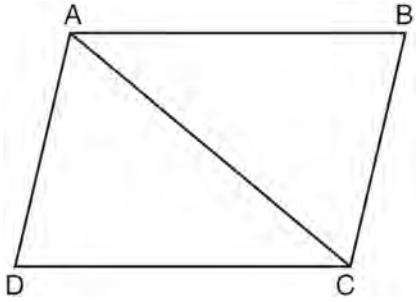

22 In the diagram of quadrilateral $ABCD$, $\overline{AB} \parallel \overline{CD}$, $\angle ABC \cong \angle CDA$, and diagonal $\overline{AC}$ is drawn.

Which method can be used to prove ΔABC is congruent to ΔCDA?
1) AAS
2) SSA
3) SAS
4) SSS

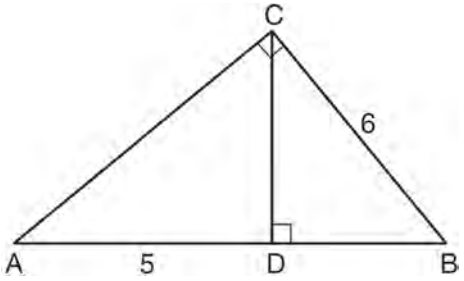

23 In the diagram below of right triangle ABC, $\overline{CD}$ is the altitude to hypotenuse $\overline{AB}$, $CB = 6$, and $AD = 5$.

What is the length of $\overline{BD}$?
1) 5
2) 9
3) 3
4) 4

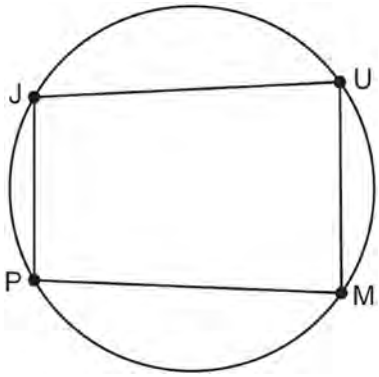

24 In the diagram below, quadrilateral $JUMP$ is inscribed in a circle..

Opposite angles J and M must be
1) right
2) complementary
3) congruent
4) supplementary

25 Which graph represents a circle with the equation $(x-3)^2+(y+1)^2=4$?

1) 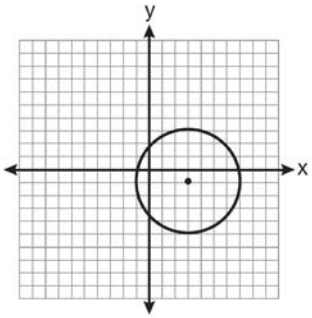

2) 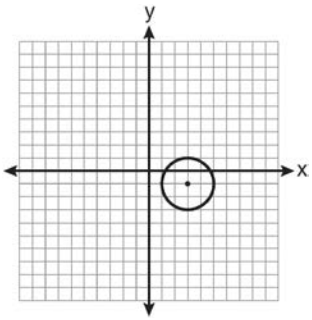

3) 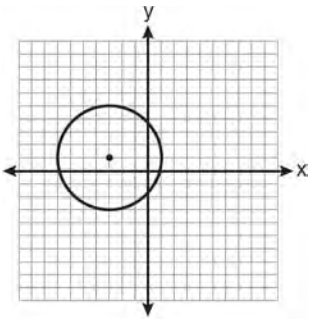

4) 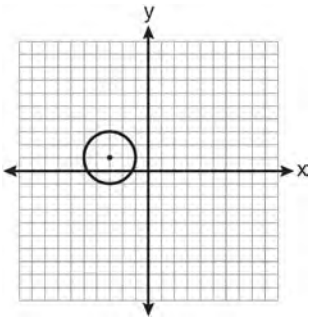

26 The point $(3,-2)$ is rotated 90º about the origin and then dilated by a scale factor of 4. What are the coordinates of the resulting image?
1) $(-12,8)$
2) (12,-8)
3) $(8,12)$
4) $(-8,-12)$

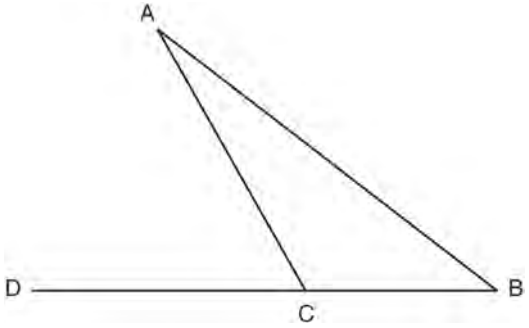

27 In the diagram below of ΔABC, side $\overline{BC}$ is extended to point D, $m\angle A = x$, $m\angle B = 2x+15$, and $m\angle ACD = 5x+5$.

What is $m\angle B$?
1) 5
2) 20
3) 25
4) 55

28 Point P lies on line m. Point P is also included in distinct planes $\mathcal{Q}$, $\mathcal{R}$, $\mathcal{S}$, and $\mathcal{T}$. At most, how many of these planes could be perpendicular to line m?
1) 1
2) 2
3) 3
4) 4

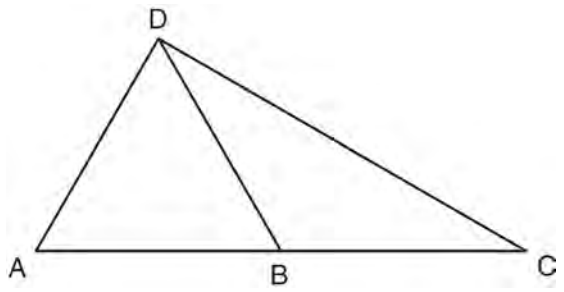

29 In the diagram below of ΔACD, B is a point on $\overline{AC}$ such that ΔADB is an equilateral triangle, and ΔDBC is an isosceles triangle with $\overline{DB} \cong \overline{BC}$. Find $m\angle C$.

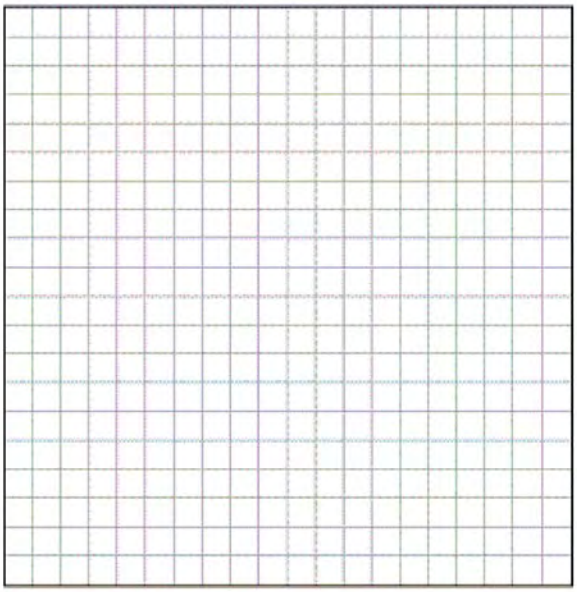

30 Triangle ABC has vertices $A(-2, 2)$, $B(-1, -3)$, and $C(4, 0)$. Find the coordinates of the vertices of $\Delta A'B'C'$, the image of ΔABC after the transformation $r_{x\text{-axis}}$. [The use of the grid is optional.]

31 Find, in degrees, the measures of both an interior angle and an exterior angle of a regular pentagon.

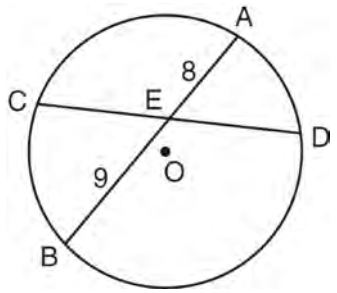

32 In the diagram below of circle O, chord $\overline{AB}$ bisects chord $\overline{CD}$ at E. If $AE = 8$ and $BE = 9$, find the length of $\overline{CE}$ in simplest radical form.

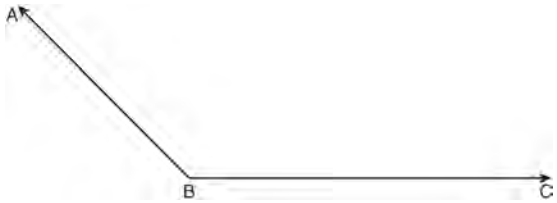

33 On the diagram below, use a compass and straightedge to construct the bisector of $\angle ABC$. [Leave all construction marks.]

34 Find the slope of a line perpendicular to the line whose equation is $2y - 6x = 4$.

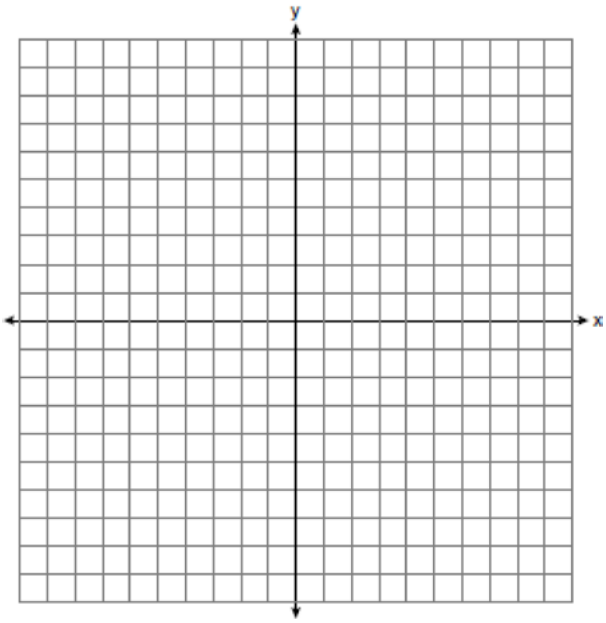

35 On the set of axes below, graph the locus of points that are four units from the point $(2, 1)$. On the same set of axes, graph the locus of points that are two units from the line $x = 4$. State the coordinates of all points that satisfy both conditions.

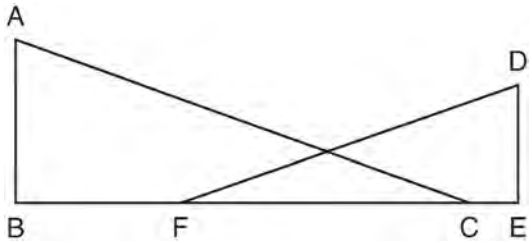

36 In the diagram below, $\overline{BFCE}$, $\overline{AB} \perp \overline{BE}$, $\overline{DE} \perp \overline{BE}$, and $\angle BFD \cong \angle ECA$. Prove that $\Delta ABC \sim \Delta DEF$.

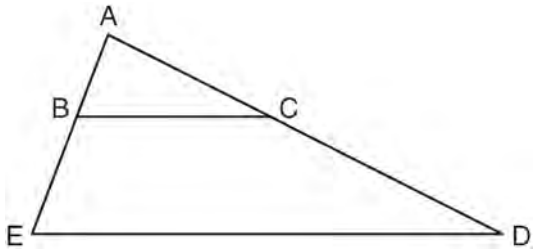

37 In the diagram below of ΔADE, B is a point on $\overline{AE}$ and C is a point on $\overline{AD}$ such that $\overline{BC} \parallel \overline{ED}$, $AC = x - 3$, $BE = 20$, $AB = 16$, and $AD = 2x + 2$. Find the length of $\overline{AC}$.

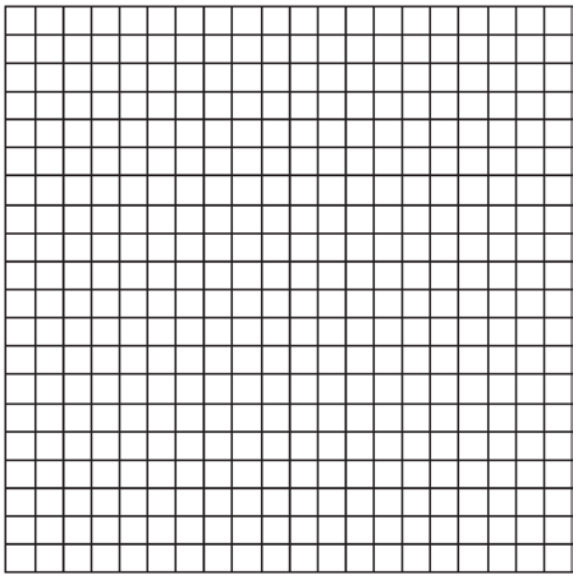

38 Quadrilateral $MATH$ has coordinates $M(1, 1)$, $A(-2, 5)$, $T(3, 5)$, and $H(6, 1)$. Prove that quadrilateral $MATH$ is a rhombus and prove that it is *not* a square. [The use of the grid is optional.]

0611ge

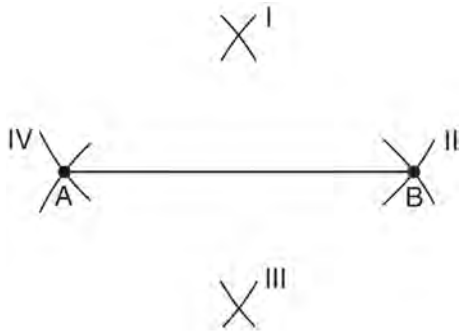

1 Line segment AB is shown in the diagram below.

Which two sets of construction marks, labeled I, II, III, and IV, are part of the construction of the perpendicular bisector of line segment AB?
1) I and II
2) I and III
3) II and III
4) II and IV

2 If $\Delta JKL \cong \Delta MNO$, which statement is always true?
1) $\angle KLJ \cong \angle NMO$
2) $\angle KJL \cong \angle MON$
3) $\overline{JL} \cong \overline{MO}$
4) $\overline{JK} \cong \overline{ON}$

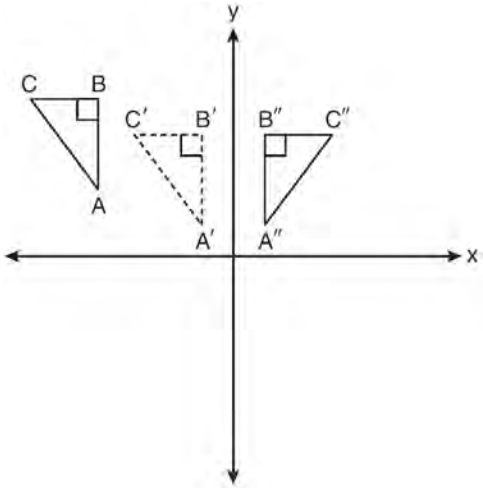

3 In the diagram below, $\Delta A'B'C'$ is a transformation of ΔABC, and $\Delta A''B''C''$ is a transformation of $\Delta A'B'C'$.

The composite transformation of ΔABC to $\Delta A''B''C''$ is an example of a
1) reflection followed by a rotation
2) reflection followed by a translation
3) translation followed by a rotation
4) translation followed by a reflection

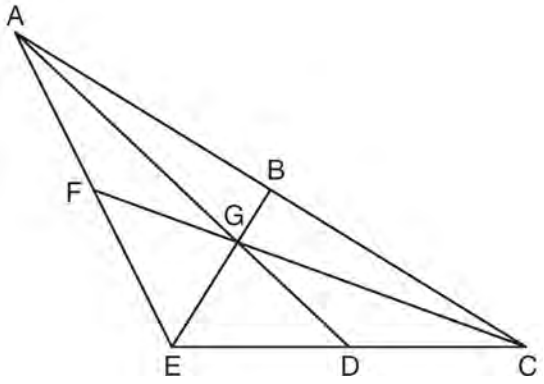

4 In the diagram below of ΔACE, medians $\overline{AD}$, $\overline{EB}$, and $\overline{CF}$ intersect at G. The length of $\overline{FG}$ is 12 cm.

What is the length, in centimeters, of $\overline{GC}$?
1) 24
2) 12
3) 6
4) 4

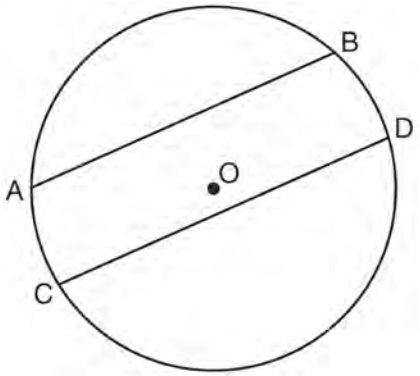

5 In the diagram below of circle O, chord $\overline{AB}$ is parallel to chord $\overline{CD}$.

Which statement must be true?
1) $\overset{\frown}{AC} \cong \overset{\frown}{BD}$
2) $\overset{\frown}{AB} \cong \overset{\frown}{CD}$
3) $\overline{AB} \cong \overline{CD}$
4) $\overset{\frown}{ABD} \cong \overset{\frown}{CDB}$

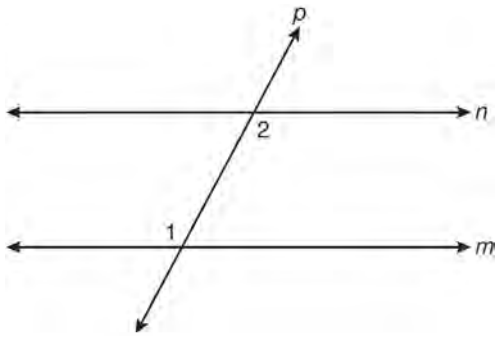

6 In the diagram below, line p intersects line m and line n.

If m$\angle 1 = 7x$ and m$\angle 2 = 5x + 30$, lines m and n are parallel when x equals
1) 12.5
2) 15
3) 87.5
4) 105

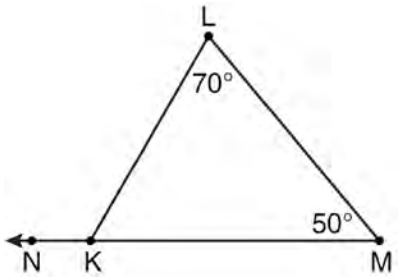

7 In the diagram of ΔKLM below, m$\angle L = 70$, m$\angle M = 50$, and $\overline{MK}$ is extended through N.

What is the measure of $\angle LKN$?
1) 60º
2) 120º
3) 180º
4) 300º

8 If two distinct planes, $\mathcal{A}$ and $\mathcal{B}$, are perpendicular to line c, then which statement is true?
1) Planes $\mathcal{A}$ and $\mathcal{B}$ are parallel to each other.
2) Planes $\mathcal{A}$ and $\mathcal{B}$ are perpendicular to each other.
3) The intersection of planes $\mathcal{A}$ and $\mathcal{B}$ is a line parallel to line c.
4) The intersection of planes $\mathcal{A}$ and $\mathcal{B}$ is a line perpendicular to line c.

9 What is the length of the line segment whose endpoints are $A(-1,9)$ and $B(7,4)$?
1) $\sqrt{61}$
2) $\sqrt{89}$
3) $\sqrt{205}$
4) $\sqrt{233}$

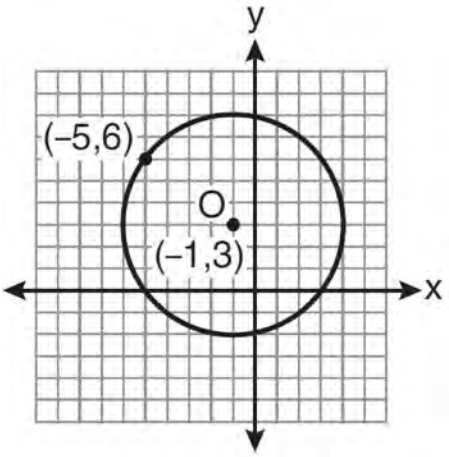

10 What is an equation of circle O shown in the graph below?

1) $(x+1)^2+(y-3)^2=25$
2) $(x-1)^2+(y+3)^2=25$
3) $(x-5)^2+(y+6)^2=25$
4) $(x+5)^2+(y-6)^2=25$

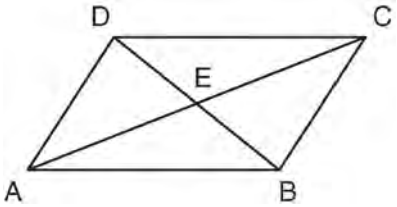

11 In the diagram below, parallelogram $ABCD$ has diagonals $\overline{AC}$ and $\overline{BD}$ that intersect at point E.

Which expression is *not* always true?
1) $\angle DAE \cong \angle BCE$
2) $\angle DEC \cong \angle BEA$
3) $\overline{AC} \cong \overline{DB}$
4) $\overline{DE} \cong \overline{EB}$

12 The volume, in cubic centimeters, of a sphere whose diameter is 6 centimeters is
1) 12π
2) 36π
3) 48π
4) 288π

13 The equation of line k is $y=\frac{1}{3}x-2$. The equation of line m is $-2x+6y=18$. Lines k and m are
1) parallel
2) perpendicular
3) the same line
4) neither parallel nor perpendicular

14 What are the center and the radius of the circle whose equation is $(x-5)^2+(y+3)^2=16$?
1) $(-5,3)$ and 16
2) $(5,-3)$ and 16
3) $(-5,3)$ and 4
4) $(5,-3)$ and 4

15 Triangle ABC has vertices $A(0,0)$, $B(3,2)$, and $C(0,4)$. The triangle may be classified as
1) equilateral
2) isosceles
3) right
4) scalene

16 In rhombus $ABCD$, the diagonals $\overline{AC}$ and $\overline{BD}$ intersect at E. If $AE = 5$ and $BE = 12$, what is the length of $\overline{AB}$?
1) 7
2) 10
3) 13
4) 17

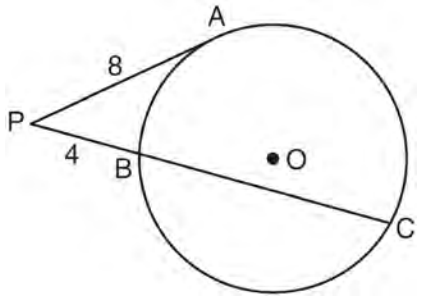

17 In the diagram below of circle O, $\overline{PA}$ is tangent to circle O at A, and $\overline{PBC}$ is a secant with points B and C on the circle.

If $PA = 8$ and $PB = 4$, what is the length of $\overline{BC}$?
1) 20
2) 16
3) 15
4) 12

18 Lines m and n intersect at point A. Line k is perpendicular to both lines m and n at point A. Which statement *must* be true?
1) Lines m, n, and k are in the same plane.
2) Lines m and n are in two different planes.
3) Lines m and n are perpendicular to each other.
4) Line k is perpendicular to the plane containing lines m and n.

19 In ΔDEF, $m\angle D = 3x + 5$, $m\angle E = 4x - 15$, and $m\angle F = 2x + 10$. Which statement is true?
1) $DF = FE$
2) $DE = FE$
3) $m\angle E = m\angle F$
4) $m\angle D = m\angle F$

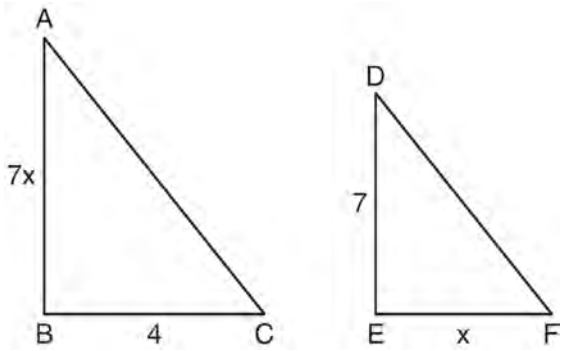

20 As shown in the diagram below, $\Delta ABC \sim \Delta DEF$, $AB = 7x$, $BC = 4$, $DE = 7$, and $EF = x$.

What is the length of $\overline{AB}$?
1) 28
2) 2
3) 14
4) 4

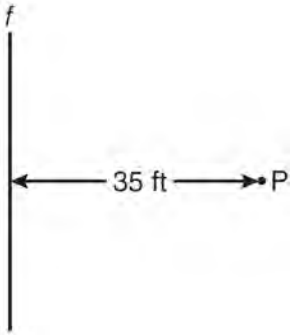

21 A man wants to place a new bird bath in his yard so that it is 30 feet from a fence, f, and also 10 feet from a light pole, P. As shown in the diagram below, the light pole is 35 feet away from the fence.

How many locations are possible for the bird bath?
1) 1
2) 2
3) 3
4) 0

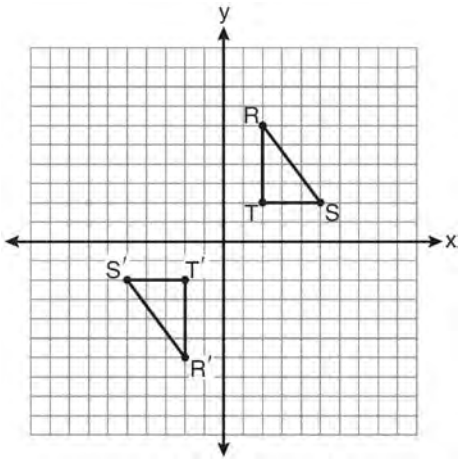

22 As shown on the graph below, $\Delta R'S'T'$ is the image of ΔRST under a single transformation.

Which transformation does this graph represent?
1) glide reflection
2) line reflection
3) rotation
4) translation

23 Which line is parallel to the line whose equation is $4x + 3y = 7$ and also passes through the point $(-5, 2)$?
1) $4x + 3y = -26$
2) $4x + 3y = -14$
3) $3x + 4y = -7$
4) $3x + 4y = 14$

24 If the vertex angles of two isosceles triangles are congruent, then the triangles must be
1) acute
2) congruent
3) right
4) similar

25 Which quadrilateral has diagonals that always bisect its angles and also bisect each other?
1) rhombus
2) rectangle
3) parallelogram
4) isosceles trapezoid

26 When ΔABC is dilated by a scale factor of 2, its image is $\Delta A'B'C'$. Which statement is true?
1) $\overline{AC} \cong \overline{A'C'}$
2) $\angle A \cong \angle A'$
3) perimeter of ΔABC = perimeter of $\Delta A'B'C'$
4) 2(area of ΔABC) = area of $\Delta A'B'C'$

27 What is the slope of a line that is perpendicular to the line whose equation is $3x + 5y = 4$?
1) $-\frac{3}{5}$
2) $\frac{3}{5}$
3) $-\frac{5}{3}$
4) $\frac{5}{3}$

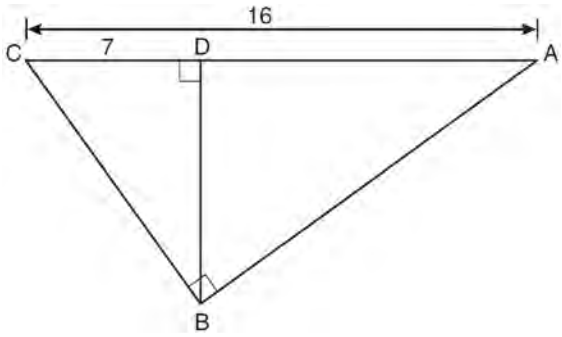

28 In the diagram below of right triangle ABC, altitude $\overline{BD}$ is drawn to hypotenuse $\overline{AC}$, $AC = 16$, and $CD = 7$.

What is the length of $\overline{BD}$?
1) $3\sqrt{7}$
2) $4\sqrt{7}$
3) $7\sqrt{3}$
4) 12

29 Given the true statement, "The medians of a triangle are concurrent," write the negation of the statement and give the truth value for the negation.

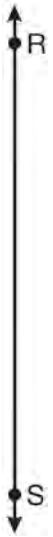

30 Using a compass and straightedge, on the diagram below of $\overleftrightarrow{RS}$, construct an equilateral triangle with $\overline{RS}$ as one side. [Leave all construction marks.]

31 The Parkside Packing Company needs a rectangular shipping box. The box must have a length of 11 inches and a width of 8 inches. Find, to the *nearest tenth of an inch*, the minimum height of the box such that the volume is *at least* 800 cubic inches.

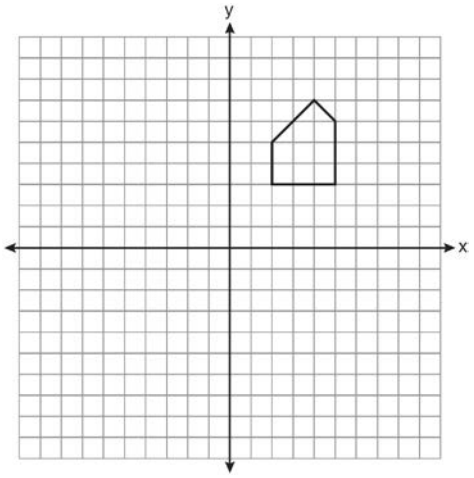

32 A pentagon is drawn on the set of axes below. If the pentagon is reflected over the y-axis, determine if this transformation is an isometry. Justify your answer. [The use of the set of axes is optional.]

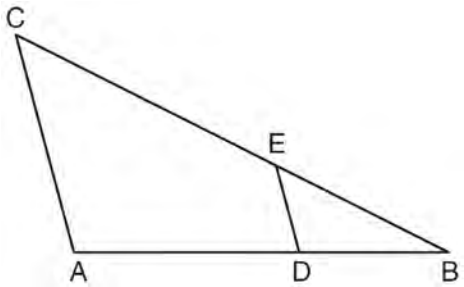

33 In the diagram below of $\triangle ABC$, D is a point on $\overline{AB}$, E is a point on $\overline{BC}$, $\overline{AC} \parallel \overline{DE}$, $CE = 25$ inches, $AD = 18$ inches, and $DB = 12$ inches. Find, to the *nearest tenth of an inch*, the length of $\overline{EB}$.

34 In circle O, diameter $\overline{RS}$ has endpoints $R(3a, 2b - 1)$ and $S(a - 6, 4b + 5)$. Find the coordinates of point O, in terms of a and b. Express your answer in simplest form.

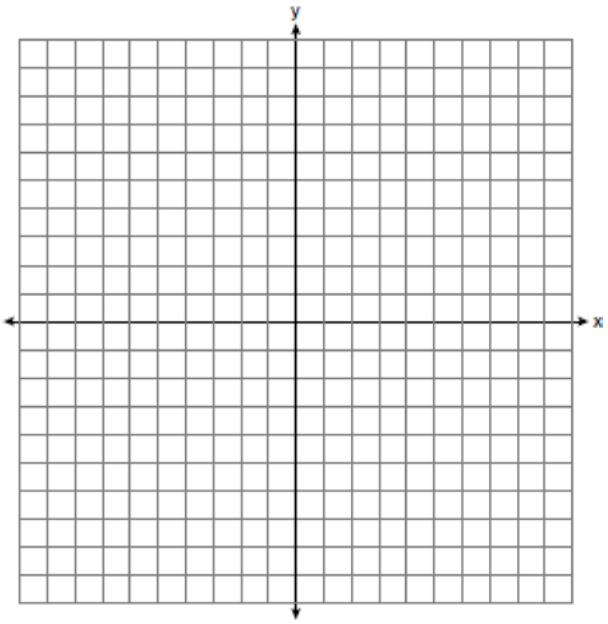

35 On the set of coordinate axes below, graph the locus of points that are equidistant from the lines $y = 6$ and $y = 2$ and also graph the locus of points that are 3 units from the y-axis. State the coordinates of *all* points that satisfy *both* conditions.

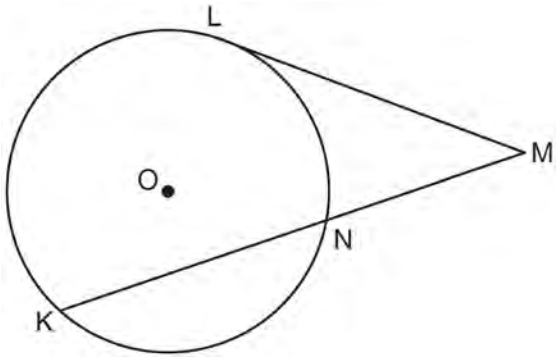

36 In the diagram below, tangent $\overline{ML}$ and secant $\overline{MNK}$ are drawn to circle O. The ratio $m\widehat{LN} : m\widehat{NK} : m\widehat{KL}$ is $3:4:5$. Find $m\angle LMK$.

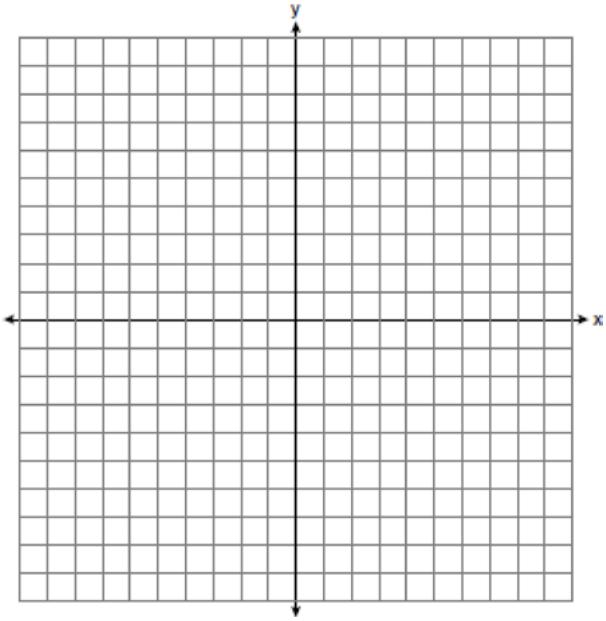

37 Solve the following system of equations graphically.

$$2x^2 - 4x = y + 1$$

$$x + y = 1$$

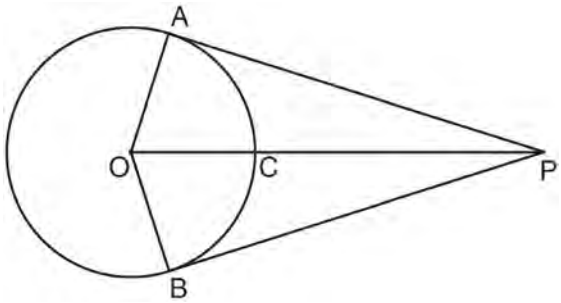

38 In the diagram below, $\overline{PA}$ and $\overline{PB}$ are tangent to circle O, $\overline{OA}$ and $\overline{OB}$ are radii, and $\overline{OP}$ intersects the circle at C. Prove: $\angle AOP \cong \angle BOP$

0811ge

1 The statement "x is a multiple of 3, and x is an even integer" is true when x is equal to
1) 9
2) 8
3) 3
4) 6

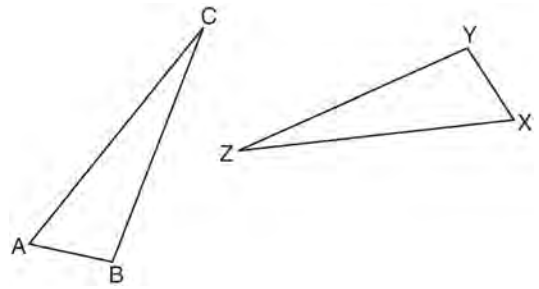

2 In the diagram below, $\Delta ABC \cong \Delta XYZ$.

Which statement must be true?
1) $\angle C \cong \angle Y$
2) $\angle A \cong \angle X$
3) $\overline{AC} \cong \overline{YZ}$
4) $\overline{CB} \cong \overline{XZ}$

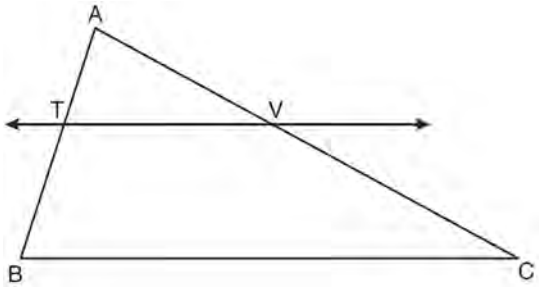

3 In the diagram below of ΔABC, $\overleftrightarrow{TV} \parallel \overline{BC}$, $AT = 5$, $TB = 7$, and $AV = 10$.

What is the length of $\overline{VC}$?
1) $3\frac{1}{2}$
2) $7\frac{1}{7}$
3) 14
4) 24

4 Pentagon $PQRST$ has $\overline{PQ}$ parallel to $\overline{TS}$. After a translation of $T_{2,-5}$, which line segment is parallel to $\overline{P'Q'}$?
1) $\overline{R'Q'}$
2) $\overline{R'S'}$
3) $\overline{T'S'}$
4) $\overline{T'P'}$

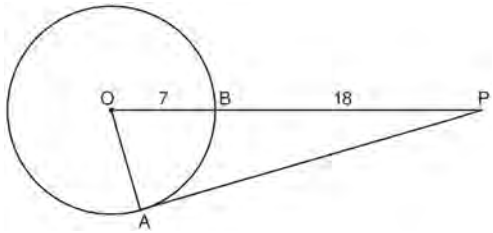

5 In the diagram below of ΔPAO, $\overline{AP}$ is tangent to circle O at point A, $OB = 7$, and $BP = 18$.

What is the length of $\overline{AP}$?
1) 10
2) 12
3) 17
4) 24

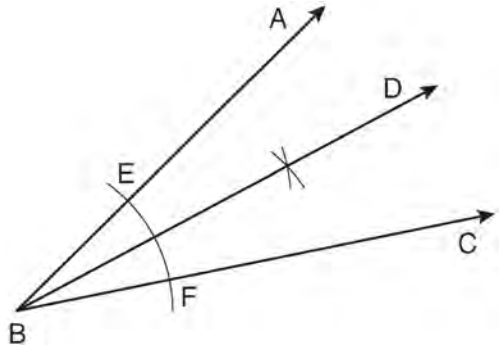

6 A straightedge and compass were used to create the construction below. Arc EF was drawn from point B, and arcs with equal radii were drawn from E and F.

Which statement is *false*?
1) $m\angle ABD = m\angle DBC$
2) $\frac{1}{2}(m\angle ABC) = m\angle ABD$
3) $2(m\angle DBC) = m\angle ABC$
4) $2(m\angle ABC) = m\angle CBD$

7 What is the length of the line segment whose endpoints are $(1,-4)$ and $(9,2)$?
1) 5
2) $2\sqrt{17}$
3) 10
4) $2\sqrt{26}$

8 What is the image of the point $(2,-3)$ after the transformation $r_{y-\text{axis}}$?
1) $(2,3)$
2) $(-2,-3)$
3) $(-2,3)$
4) $(-3,2)$

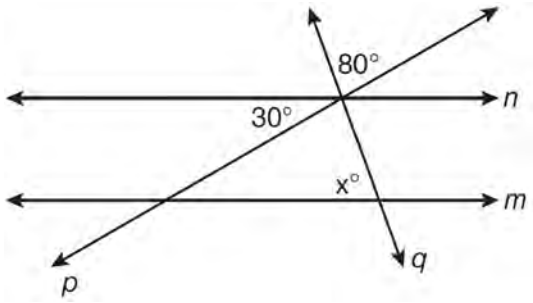

9 In the diagram below, lines n and m are cut by transversals p and q.

What value of x would make lines n and m parallel?
1) 110
2) 80
3) 70
4) 50

10 What is an equation of the circle with a radius of 5 and center at $(1,-4)$?
1) $(x+1)^2 + (y-4)^2 = 5$
2) $(x-1)^2 + (y+4)^2 = 5$
3) $(x+1)^2 + (y-4)^2 = 25$
4) $(x-1)^2 + (y+4)^2 = 25$

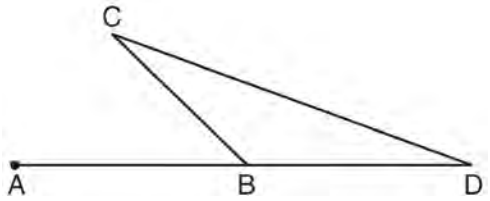

11 In the diagram below of ΔBCD, side $\overline{DB}$ is extended to point A.

Which statement must be true?
1) $m\angle C > m\angle D$
2) $m\angle ABC < m\angle D$
3) $m\angle ABC > m\angle C$
4) $m\angle ABC > m\angle C + m\angle D$

12 Which equation represents the line parallel to the line whose equation is $4x + 2y = 14$ and passing through the point $(2, 2)$?
1) $y = -2x$
2) $y = -2x + 6$
3) $y = \frac{1}{2}x$
4) $y = \frac{1}{2}x + 1$

13 The coordinates of point A are $(-3a, 4b)$. If point A' is the image of point A reflected over the line $y = x$, the coordinates of A' are
1) $(4b, -3a)$
2) $(3a, 4b)$
3) $(-3a, -4b)$
4) $(-4b, -3a)$

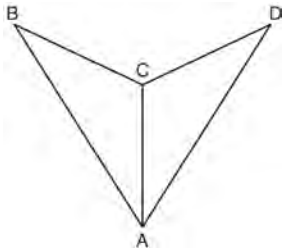

14 As shown in the diagram below, $\overline{AC}$ bisects $\angle BAD$ and $\angle B \cong \angle D$.

Which method could be used to prove $\Delta ABC \cong \Delta ADC$?
1) SSS
2) AAA
3) SAS
4) AAS

15 Segment AB is the diameter of circle M. The coordinates of A are $(-4, 3)$. The coordinates of M are $(1, 5)$. What are the coordinates of B?
1) $(6, 7)$
2) $(5, 8)$
3) $(-3, 8)$
4) $(-5, 2)$

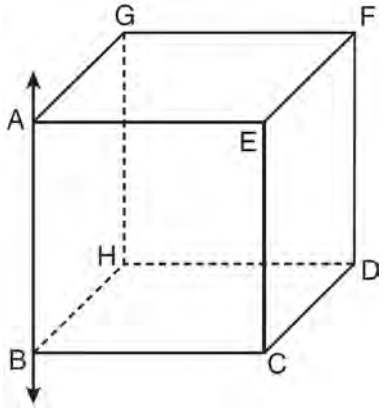

16 In the diagram below, $\overleftrightarrow{AB}$ is perpendicular to plane $AEFG$.

Which plane must be perpendicular to plane $AEFG$?
1) $ABCE$
2) $BCDH$
3) $CDFE$
4) $HDFG$

17 How many points are both 4 units from the origin and also 2 units from the line $y = 4$?
1) 1
2) 2
3) 3
4) 4

18 When solved graphically, what is the solution to the following system of equations?

$$y = x^2 - 4x + 6$$
$$y = x + 2$$

1) $(1, 4)$
2) $(4, 6)$
3) $(1, 3)$ and $(4, 6)$
4) $(3, 1)$ and $(6, 4)$

19 Triangle PQR has angles in the ratio of $2:3:5$. Which type of triangle is ΔPQR?
1) acute
2) isosceles
3) obtuse
4) right

20 Plane $\mathcal{A}$ is parallel to plane $\mathcal{B}$. Plane $\mathcal{C}$ intersects plane $\mathcal{A}$ in line m and intersects plane $\mathcal{B}$ in line n. Lines m and n are
1) intersecting
2) parallel
3) perpendicular
4) skew

21 The diagonals of a quadrilateral are congruent but do not bisect each other. This quadrilateral is
1) an isosceles trapezoid
2) a parallelogram
3) a rectangle
4) a rhombus

22 What is the slope of a line that is perpendicular to the line represented by the equation $x + 2y = 3$?
1) -2
2) 2
3) $-\frac{1}{2}$
4) $\frac{1}{2}$

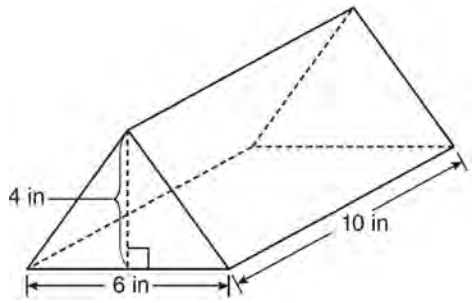

23 A packing carton in the shape of a triangular prism is shown in the diagram below.

What is the volume, in cubic inches, of this carton?
1) 20
2) 60
3) 120
4) 240

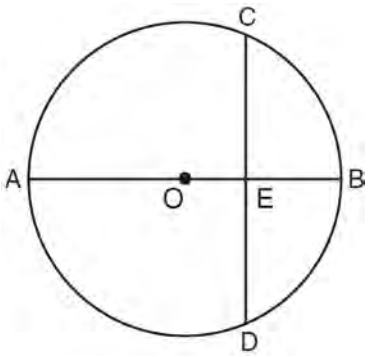

24 In the diagram below of circle O, diameter $\overline{AOB}$ is perpendicular to chord $\overline{CD}$ at point E, $OA = 6$, and $OE = 2$.

What is the length of $\overline{CE}$?
1) $4\sqrt{3}$
2) $2\sqrt{3}$
3) $8\sqrt{2}$
4) $4\sqrt{2}$

25 What is the measure of each interior angle of a regular hexagon?
1) 60°
2) 120°
3) 135°
4) 270°

26 Which equation represents the perpendicular bisector of $\overline{AB}$ whose endpoints are $A(8, 2)$ and $B(0, 6)$?
1) $y = 2x - 4$
2) $y = -\frac{1}{2}x + 2$
3) $y = -\frac{1}{2}x + 6$
4) $y = 2x - 12$

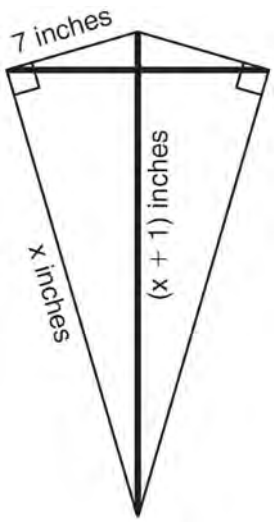

27 As shown in the diagram below, a kite needs a vertical and a horizontal support bar attached at opposite corners. The upper edges of the kite are 7 inches, the side edges are x inches, and the vertical support bar is $(x + 1)$ inches.

What is the measure, in inches, of the vertical support bar?
1) 23
2) 24
3) 25
4) 26

28 Given three distinct quadrilaterals, a square, a rectangle, and a rhombus, which quadrilaterals must have perpendicular diagonals?
1) the rhombus, only
2) the rectangle and the square
3) the rhombus and the square
4) the rectangle, the rhombus, and the square

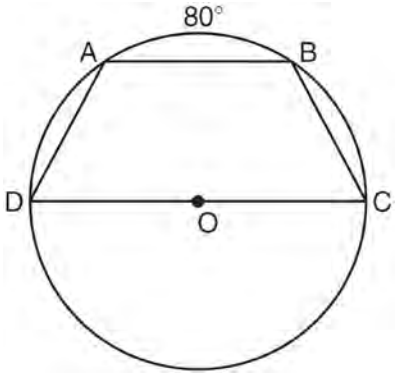

29 In the diagram below, trapezoid $ABCD$, with bases $\overline{AB}$ and $\overline{DC}$, is inscribed in circle O, with diameter $\overline{DC}$. If m$\widehat{AB}$=80, find m$\widehat{BC}$.

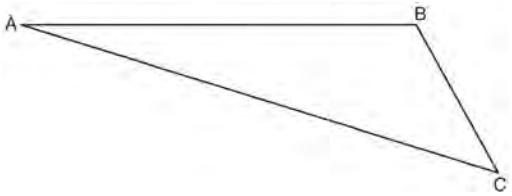

30 On the diagram of ΔABC shown below, use a compass and straightedge to construct the perpendicular bisector of $\overline{AC}$. [Leave all construction marks.]

31 A sphere has a diameter of 18 meters. Find the volume of the sphere, in cubic meters, in terms of π.

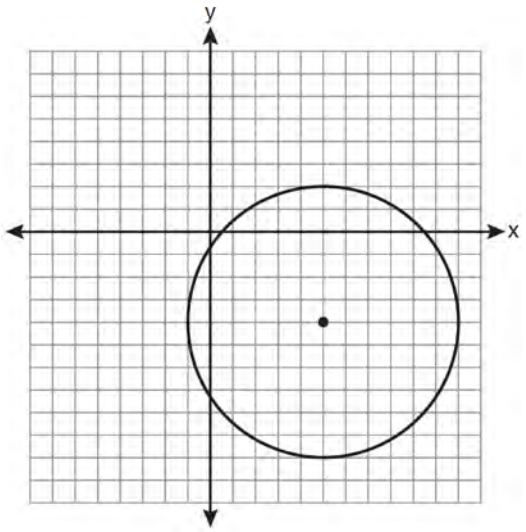

32 Write an equation of the circle graphed in the diagram below.

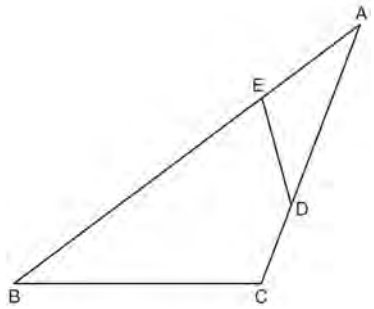

33 The diagram below shows ΔABC, with $\overline{AEB}$, $\overline{ADC}$, and $\angle ACB \cong \angle AED$. Prove that ΔABC is similar to ΔADE.

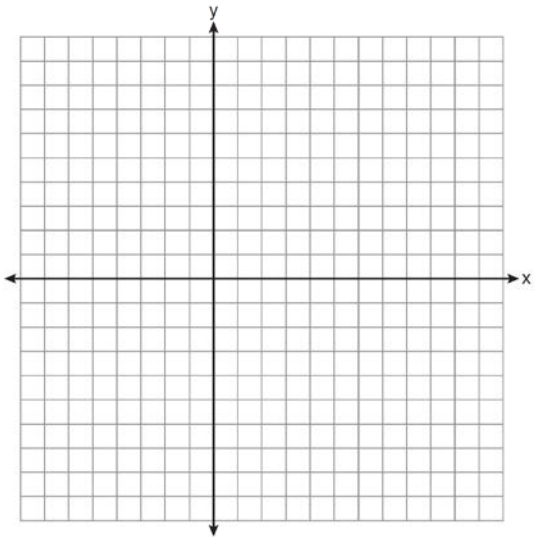

34 Triangle ABC has vertices $A(3,3)$, $B(7,9)$, and $C(11,3)$. Determine the point of intersection of the medians, and state its coordinates. [The use of the set of axes below is optional.]

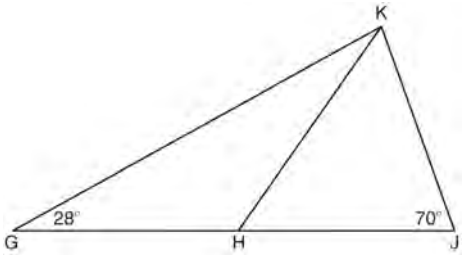

35 In the diagram below of ΔGJK, H is a point on $\overline{GJ}$, $\overline{HJ} \cong \overline{JK}$, $m\angle G = 28$, and $m\angle GJK = 70$. Determine whether ΔGHK is an isosceles triangle and justify your answer.

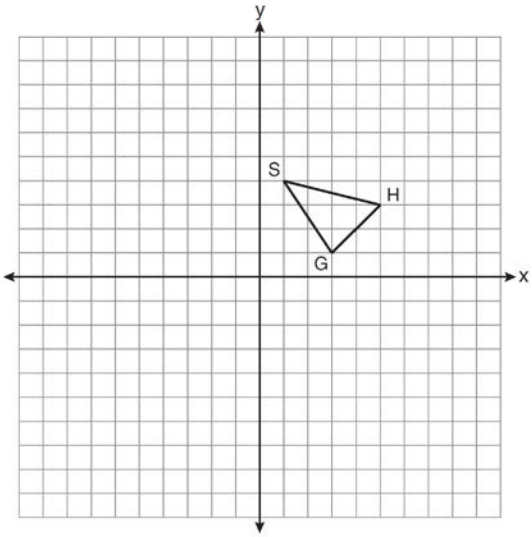

36 As shown on the set of axes below, ΔGHS has vertices $G(3,1)$, $H(5,3)$, and $S(1,4)$. Graph and state the coordinates of $\Delta G''H''S''$, the image of ΔGHS after the transformation $T_{-3,1} \circ D_2$.

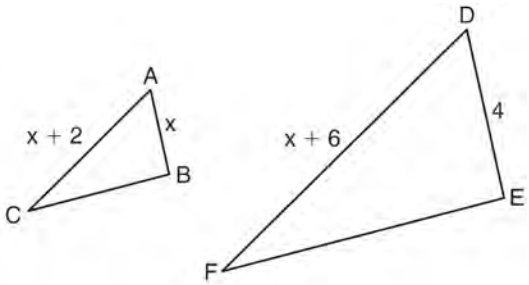

37 In the diagram below, $\Delta ABC \sim \Delta DEF$, $DE = 4$, $AB = x$, $AC = x + 2$, and $DF = x + 6$. Determine the length of $\overline{AB}$. [Only an algebraic solution can receive full credit.]

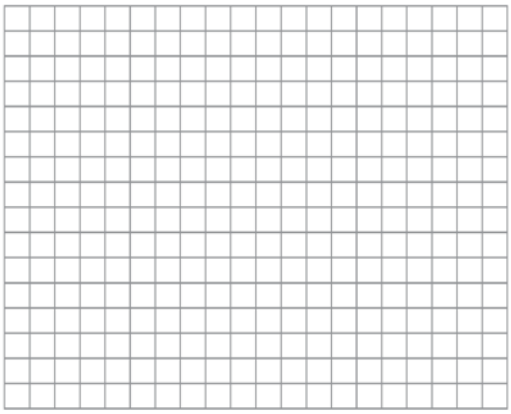

38 Given: ΔABC with vertices $A(-6,-2)$, $B(2,8)$, and $C(6,-2)$. $\overline{AB}$ has midpoint D, $\overline{BC}$ has midpoint E, and $\overline{AC}$ has midpoint F.
Prove: $ADEF$ is a parallelogram
$ADEF$ is *not* a rhombus
[The use of the grid is optional.]

0112ge

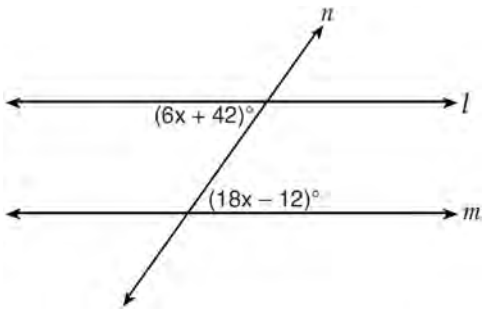

1 Line n intersects lines l and m, forming the angles shown in the diagram below.

Which value of x would prove $l \parallel m$?
1) 2.5
2) 4.5
3) 6.25
4) 8.75

2 In a given triangle, the point of intersection of the three medians is the same as the point of intersection of the three altitudes. Which classification of the triangle is correct?
1) scalene triangle
2) isosceles triangle
3) equilateral triangle
4) right isosceles triangle

3 A circle has the equation $(x-2)^2 + (y+3)^2 = 36$. What are the coordinates of its center and the length of its radius?
1) $(-2, 3)$ and 6
2) $(2, -3)$ and 6
3) $(-2, 3)$ and 36
4) $(2, -3)$ and 36

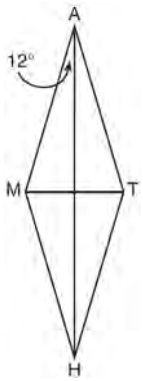

4 In the diagram below, $MATH$ is a rhombus with diagonals $\overline{AH}$ and $\overline{MT}$.

If $m\angle HAM = 12$, what is $m\angle AMT$?
1) 12
2) 78
3) 84
4) 156

5 A line segment has endpoints $(4, 7)$ and $(1, 11)$. What is the length of the segment?
1) 5
2) 7
3) 16
4) 25

6 In ΔFGH, $m\angle F = 42$ and an exterior angle at vertex H has a measure of 104. What is $m\angle G$?
1) 34
2) 62
3) 76
4) 146

7 Which diagram represents a correct construction of equilateral ΔABC, given side $\overline{AB}$?

1) 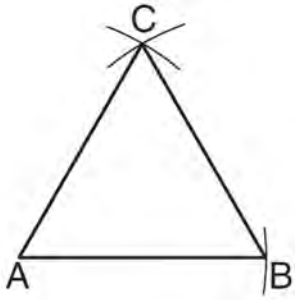

2) 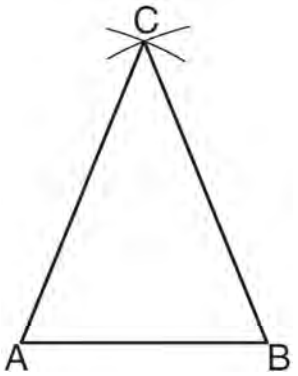

3) 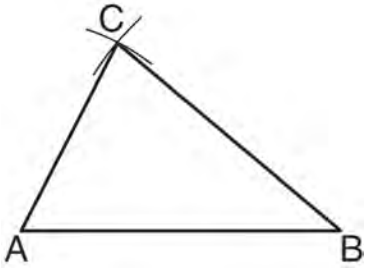

4) 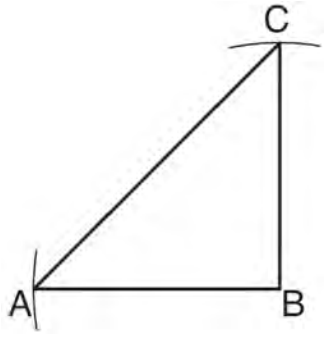

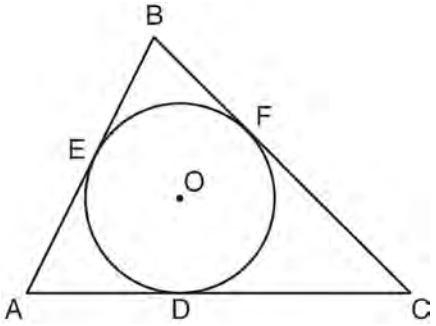

8 In the diagram below, ΔABC is circumscribed about circle O and the sides of ΔABC are tangent to the circle at points D, E, and F.

If $AB = 20$, $AE = 12$, and $CF = 15$, what is the length of $\overline{AC}$?
1) 8
2) 15
3) 23
4) 27

9 In ΔABC and ΔDEF, $\frac{AC}{DF} = \frac{CB}{FE}$. Which additional information would prove $\Delta ABC \sim \Delta DEF$?
1) $AC = DF$
2) $CB = FE$
3) $\angle ACB \cong \angle DFE$
4) $\angle BAC \cong \angle EDF$

10 The angles of triangle ABC are in the ratio of $8:3:4$. What is the measure of the *smallest* angle?
1) 12º
2) 24º
3) 36º
4) 72º

11 When a quadrilateral is reflected over the line $y = x$, which geometric relationship is *not* preserved?
1) congruence
2) orientation
3) parallelism
4) perpendicularity

12 Which equation represents circle O with center $(2, -8)$ and radius 9?

1) $(x+2)^2 + (y-8)^2 = 9$
2) $(x-2)^2 + (y+8)^2 = 9$
3) $(x+2)^2 + (y-8)^2 = 81$
4) $(x-2)^2 + (y+8)^2 = 81$

13 Which statement is the negation of "Two is a prime number" and what is the truth value of the negation?

1) Two is not a prime number; false
2) Two is not a prime number; true
3) A prime number is two; false
4) A prime number is two; true

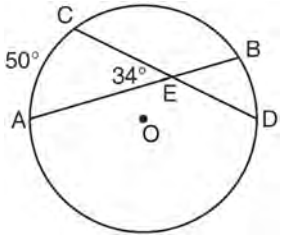

14 In the diagram below of circle O, chords $\overline{AB}$ and $\overline{CD}$ intersect at E.

If m$\angle AEC$ = 34 and m$\overset{\frown}{AC}$ = 50, what is m$\overset{\frown}{DB}$?

1) 16
2) 18
3) 68
4) 118

15 The volume of a rectangular prism is 144 cubic inches. The height of the prism is 8 inches. Which measurements, in inches, could be the dimensions of the base?

1) 3.3 by 5.5
2) 2.5 by 7.2
3) 12 by 8
4) 9 by 9

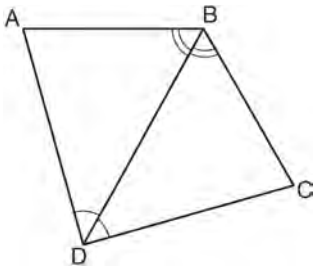

16 The diagram below shows a pair of congruent triangles, with $\angle ADB \cong \angle CDB$ and $\angle ABD \cong \angle CBD$.

Which statement must be true?

1) $\angle ADB \cong \angle CBD$
2) $\angle ABC \cong \angle ADC$
3) $\overline{AB} \cong \overline{CD}$
4) $\overline{AD} \cong \overline{CD}$

17 What is an equation of the line that is perpendicular to the line whose equation is $y = \frac{3}{5}x - 2$ and that passes through the point $(3, -6)$?

1) $y = \frac{5}{3}x - 11$
2) $y = -\frac{5}{3}x + 11$
3) $y = -\frac{5}{3}x - 1$
4) $y = \frac{5}{3}x + 1$

18 Point A lies in plane $\mathcal{B}$. How many lines can be drawn perpendicular to plane $\mathcal{B}$ through point A?

1) one
2) two
3) zero
4) infinite

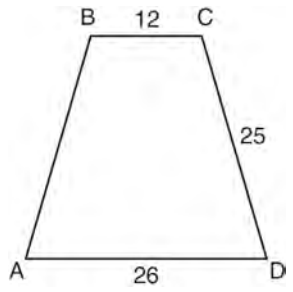

19 In the diagram below of isosceles trapezoid $ABCD$, $AB = CD = 25$, $AD = 26$, and $BC = 12$.

What is the length of an altitude of the trapezoid?
1) 7
2) 14
3) 19
4) 24

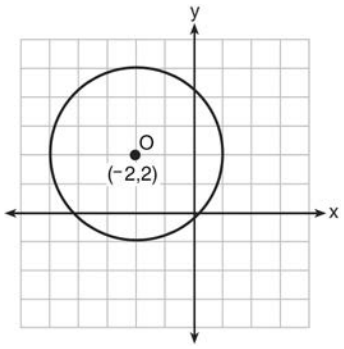

20 What is an equation of circle O shown in the graph below?

1) $(x+2)^2 + (y-2)^2 = 9$
2) $(x+2)^2 + (y-2)^2 = 3$
3) $(x-2)^2 + (y+2)^2 = 9$
4) $(x-2)^2 + (y+2)^2 = 3$

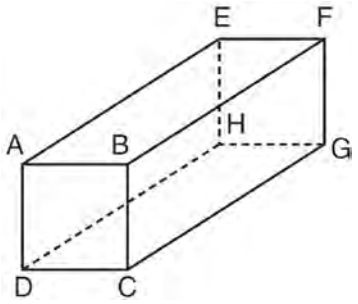

21 The diagram below represents a rectangular solid.

Which statement must be true?
1) $\overline{EH}$ and $\overline{BC}$ are coplanar
2) $\overline{FG}$ and $\overline{AB}$ are coplanar
3) $\overline{EH}$ and $\overline{AD}$ are skew
4) $\overline{FG}$ and $\overline{CG}$ are skew

22 In ΔRST, $m\angle R = 58$ and $m\angle S = 73$. Which inequality is true?
1) $RT < TS < RS$
2) $RS < RT < TS$
3) $RT < RS < TS$
4) $RS < TS < RT$

23 The number of degrees in the sum of the interior angles of a pentagon is
1) 72
2) 360
3) 540
4) 720

24 What is the equation of a line passing through $(2, -1)$ and parallel to the line represented by the equation $y = 2x + 1$?
1) $y = -\frac{1}{2}x$
2) $y = -\frac{1}{2}x + 1$
3) $y = 2x - 5$
4) $y = 2x - 1$

25 The coordinates of the endpoints of $\overline{AB}$ are $A(0,0)$ and $B(0,6)$. The equation of the perpendicular bisector of $\overline{AB}$ is
1) $x = 0$
2) $x = 3$
3) $y = 0$
4) $y = 3$

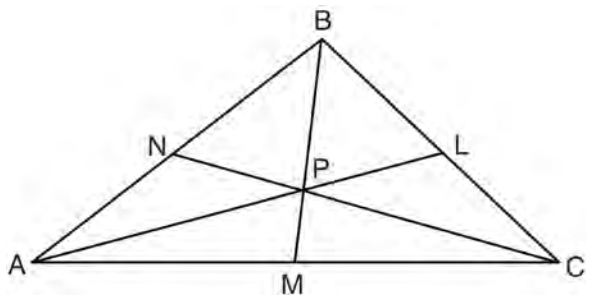

26 In the diagram below, point P is the centroid of ΔABC.

If $PM = 2x + 5$ and $BP = 7x + 4$, what is the length of $\overline{PM}$?
1) 9
2) 2
3) 18
4) 27

27 In ΔPQR, $\angle PRQ$ is a right angle and $\overline{RT}$ is drawn perpendicular to hypotenuse $\overline{PQ}$. If $PT = x$, $RT = 6$, and $TQ = 4x$, what is the length of $\overline{PQ}$?
1) 9
2) 12
3) 3
4) 15

28 In ΔABC, $AB = 5$ feet and $BC = 3$ feet. Which inequality represents all possible values for the length of $\overline{AC}$, in feet?
1) $2 \le AC \le 8$
2) $2 < AC < 8$
3) $3 \le AC \le 7$
4) $3 < AC < 7$

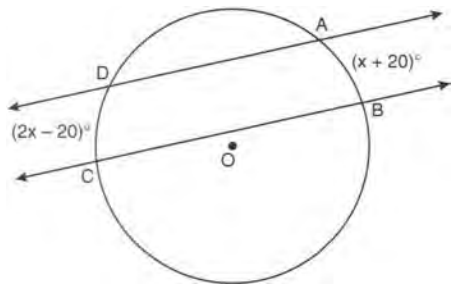

29 In the diagram below, two parallel lines intersect circle O at points A, B, C, and D, with $m\widehat{AB} = x + 20$ and $m\widehat{DC} = 2x - 20$. Find $m\widehat{AB}$.

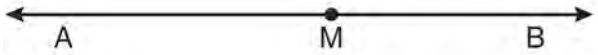

30 In the diagram below, point M is located on $\overleftrightarrow{AB}$. Sketch the locus of points that are 1 unit from $\overleftrightarrow{AB}$ and the locus of points 2 units from point M. Label with an **X** all points that satisfy both conditions.

31 Determine whether the two lines represented by the equations $y = 2x + 3$ and $2y + x = 6$ are parallel, perpendicular, or neither. Justify your response.

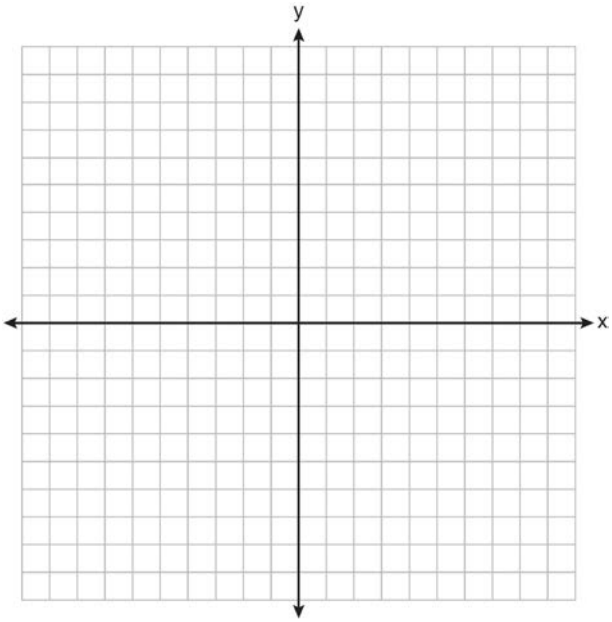

32 The coordinates of the vertices of ΔRST are $R(-2,3)$, $S(4,4)$, and $T(2,-2)$. Triangle $R'S'T'$ is the image of ΔRST after a rotation of 90° about the origin. State the coordinates of the vertices of $\Delta R'S'T'$. [The use of the set of axes below is optional.]

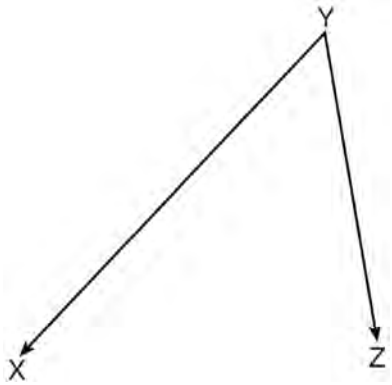

33 On the diagram below, use a compass and straightedge to construct the bisector of $\angle XYZ$. [Leave all construction marks.]

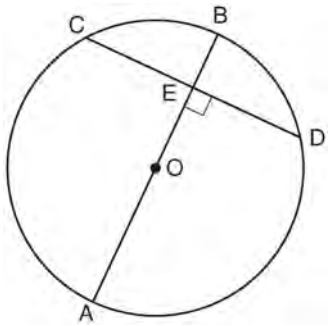

34 In the diagram below of circle O, diameter $\overline{AB}$ is perpendicular to chord $\overline{CD}$ at E. If $AO = 10$ and $BE = 4$, find the length of $\overline{CE}$.

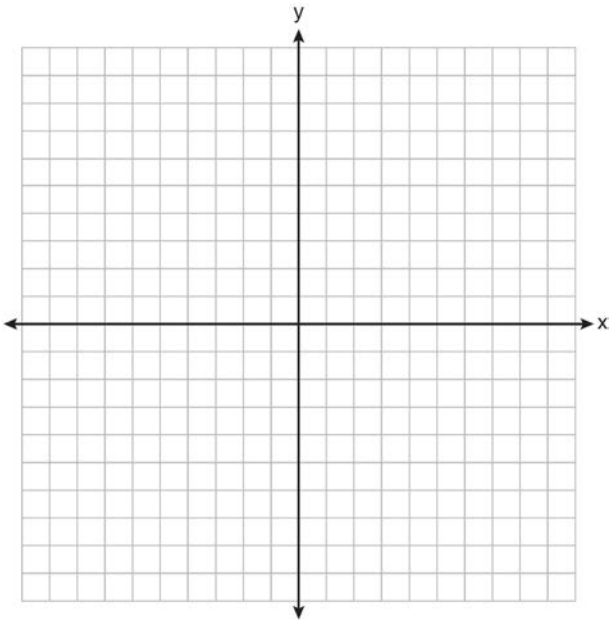

35 Triangle ABC has coordinates $A(2,-2)$, $B(2,1)$, and $C(4,-2)$. Triangle $A'B'C'$ is the image of ΔABC under $T_{5,-2}$. On the set of axes below, graph and label ΔABC and its image, $\Delta A'B'C'$. Determine the relationship between the area of ΔABC and the area of $\Delta A'B'C'$. Justify your response.

36 A paint can is in the shape of a right circular cylinder. The volume of the paint can is 600π cubic inches and its altitude is 12 inches. Find the radius, in inches, of the base of the paint can. Express the answer in simplest radical form. Find, to the *nearest tenth of a square inch*, the lateral area of the paint can.

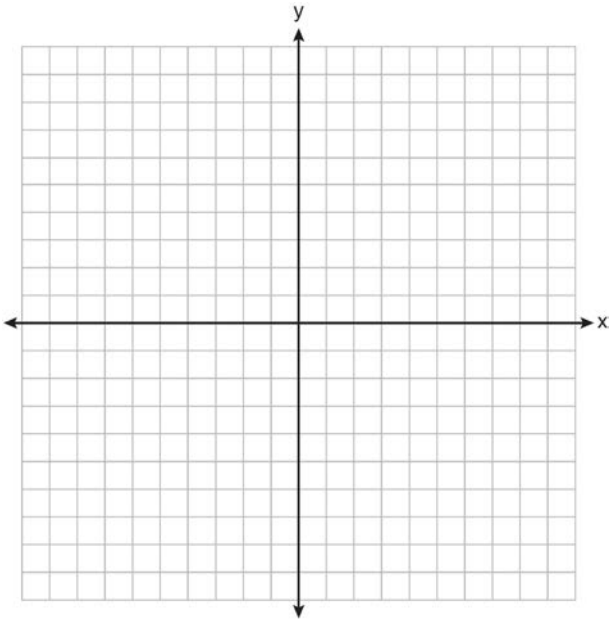

37 Triangle HKL has vertices $H(-7,2)$, $K(3,-4)$, and $L(5,4)$. The midpoint of $\overline{HL}$ is M and the midpoint of $\overline{LK}$ is N. Determine and state the coordinates of points M and N. Justify the statement: $\overline{MN}$ is parallel to $\overline{HK}$. [The use of the set of axes below is optional.]

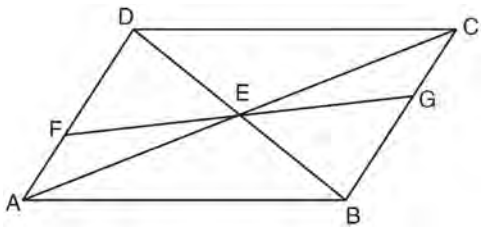

38 In the diagram below of quadrilateral $ABCD$, $\overline{AD} \cong \overline{BC}$ and $\angle DAE \cong \angle BCE$. Line segments AC, DB, and FG intersect at E.
Prove: $\Delta AEF \cong \Delta CEG$

0612ge

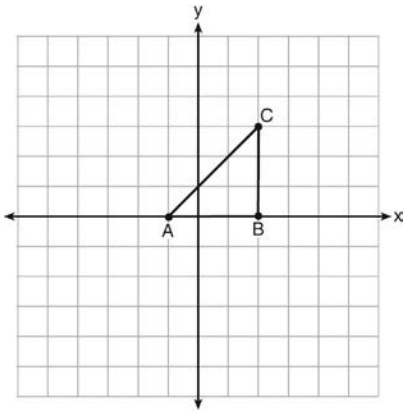

1 Triangle ABC is graphed on the set of axes below.

Which transformation produces an image that is similar to, but *not* congruent to, ΔABC?
1) $T_{2,3}$
2) D_2
3) $r_{y=x}$
4) R_{90}

2 A student wrote the sentence "4 is an odd integer." What is the negation of this sentence and the truth value of the negation?
1) 3 is an odd integer; true
2) 4 is not an odd integer; true
3) 4 is not an even integer; false
4) 4 is an even integer; false

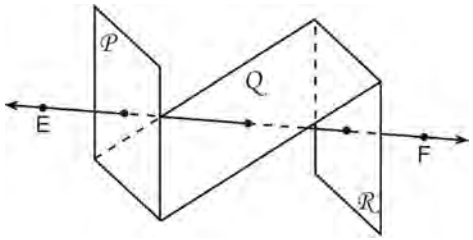

3 As shown in the diagram below, $\overleftrightarrow{EF}$ intersects planes $\mathcal{P}$, Q, and $\mathcal{R}$.

If $\overleftrightarrow{EF}$ is perpendicular to planes $\mathcal{P}$ and $\mathcal{R}$, which statement must be true?
1) Plane $\mathcal{P}$ is perpendicular to plane Q.
2) Plane $\mathcal{R}$ is perpendicular to plane $\mathcal{P}$.
3) Plane $\mathcal{P}$ is parallel to plane Q.
4) Plane $\mathcal{R}$ is parallel to plane $\mathcal{P}$.

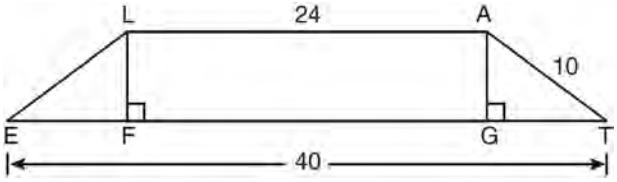

4 In the diagram below, $LATE$ is an isosceles trapezoid with $\overline{LE} \cong \overline{AT}$, $LA = 24$, $ET = 40$, and $AT = 10$. Altitudes $\overline{LF}$ and $\overline{AG}$ are drawn.

What is the length of $\overline{LF}$?
1) 6
2) 8
3) 3
4) 4

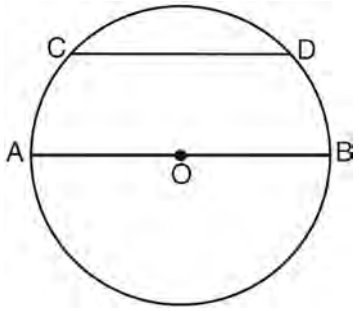

5 In the diagram below of circle O, diameter $\overline{AB}$ is parallel to chord $\overline{CD}$.

If $m\overset{\frown}{CD} = 70$, what is $m\overset{\frown}{AC}$?
1) 110
2) 70
3) 55
4) 35

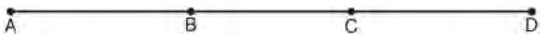

6 In the diagram below of $\overline{ABCD}$, $\overline{AC} \cong \overline{BD}$.

Using this information, it could be proven that
1) $BC = AB$
2) $AB = CD$
3) $AD - BC = CD$
4) $AB + CD = AD$

7 The diameter of a sphere is 15 inches. What is the volume of the sphere, to the *nearest tenth of a cubic inch*?
1) 706.9
2) 1767.1
3) 2827.4
4) 14,137.2

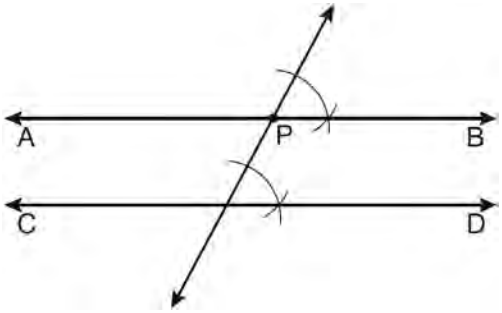

8 The diagram below shows the construction of $\overleftrightarrow{AB}$ through point P parallel to $\overleftrightarrow{CD}$.

Which theorem justifies this method of construction?
1) If two lines in a plane are perpendicular to a transversal at different points, then the lines are parallel.
2) If two lines in a plane are cut by a transversal to form congruent corresponding angles, then the lines are parallel.
3) If two lines in a plane are cut by a transversal to form congruent alternate interior angles, then the lines are parallel.
4) If two lines in a plane are cut by a transversal to form congruent alternate exterior angles, then the lines are parallel.

9 Parallelogram $ABCD$ has coordinates $A(1,5)$, $B(6,3)$, $C(3,-1)$, and $D(-2,1)$. What are the coordinates of E, the intersection of diagonals $\overline{AC}$ and $\overline{BD}$?
1) $(2,2)$
2) $(4.5,1)$
3) $(3.5,2)$
4) $(-1,3)$

10 What is the equation of a circle whose center is 4 units above the origin in the coordinate plane and whose radius is 6?
1) $x^2 + (y-6)^2 = 16$
2) $(x-6)^2 + y^2 = 16$
3) $x^2 + (y-4)^2 = 36$
4) $(x-4)^2 + y^2 = 36$

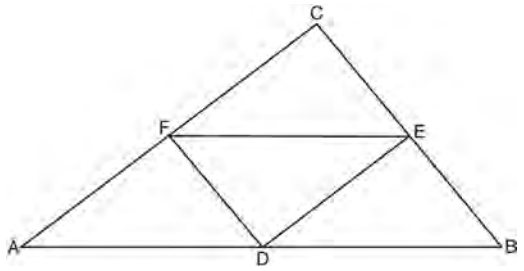

11 In the diagram of ΔABC shown below, D is the midpoint of $\overline{AB}$, E is the midpoint of $\overline{BC}$, and F is the midpoint of $\overline{AC}$.

If $AB = 20$, $BC = 12$, and $AC = 16$, what is the perimeter of trapezoid $ABEF$?
1) 24
2) 36
3) 40
4) 44

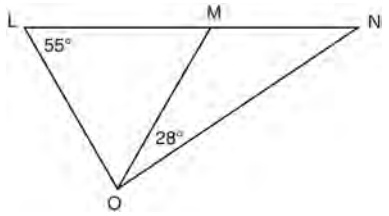

12 In the diagram below, ΔLMO is isosceles with $LO = MO$.

If m$\angle L = 55$ and m$\angle NOM = 28$, what is m$\angle N$?
1) 27
2) 28
3) 42
4) 70

13 If $\overleftrightarrow{AB}$ is contained in plane $\mathcal{P}$, and $\overleftrightarrow{AB}$ is perpendicular to plane $\mathcal{R}$, which statement is true?
1) $\overleftrightarrow{AB}$ is parallel to plane $\mathcal{R}$.
2) Plane $\mathcal{P}$ is parallel to plane $\mathcal{R}$.
3) $\overleftrightarrow{AB}$ is perpendicular to plane $\mathcal{P}$.
4) Plane $\mathcal{P}$ is perpendicular to plane $\mathcal{R}$.

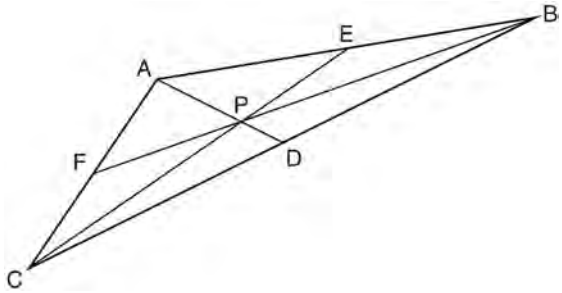

14 In the diagram below of ΔABC, $\overline{AE} \cong \overline{BE}$, $\overline{AF} \cong \overline{CF}$, and $\overline{CD} \cong \overline{BD}$.

Point P must be the
1) centroid
2) circumcenter
3) incenter
4) orthocenter

15 What is the equation of the line that passes through the point $(-9, 6)$ and is perpendicular to the line $y = 3x - 5$?
1) $y = 3x + 21$
2) $y = -\frac{1}{3}x - 3$
3) $y = 3x + 33$
4) $y = -\frac{1}{3}x + 3$

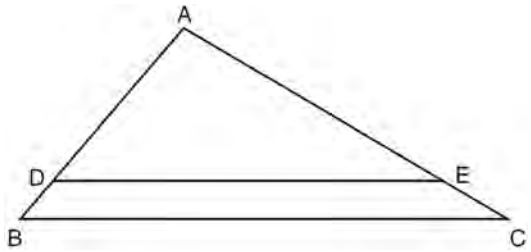

16 In the diagram of ΔABC shown below, $\overline{DE} \parallel \overline{BC}$.

If $AB = 10$, $AD = 8$, and $AE = 12$, what is the length of $\overline{EC}$?
1) 6
2) 2
3) 3
4) 15

17 What is the length of $\overline{AB}$ with endpoints $A(-1, 0)$ and $B(4, -3)$?
1) $\sqrt{6}$
2) $\sqrt{18}$
3) $\sqrt{34}$
4) $\sqrt{50}$

18 The sum of the interior angles of a polygon of n sides is
1) 360
2) $\frac{360}{n}$
3) $(n-2) \cdot 180$
4) $\frac{(n-2) \cdot 180}{n}$

19 What is the slope of a line perpendicular to the line whose equation is $20x - 2y = 6$?
1) -10
2) $-\frac{1}{10}$
3) 10
4) $\frac{1}{10}$

20 Which graph represents a circle whose equation is $(x+2)^2 + y^2 = 16$?

1) 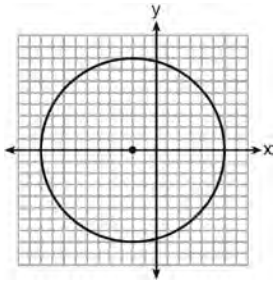

2) 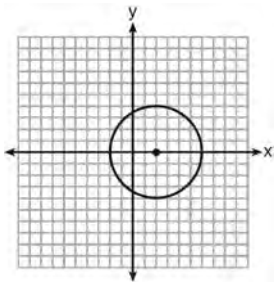

3) 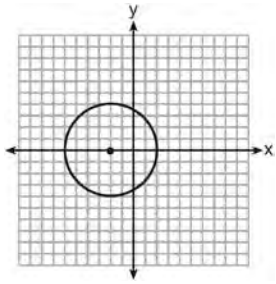

4) 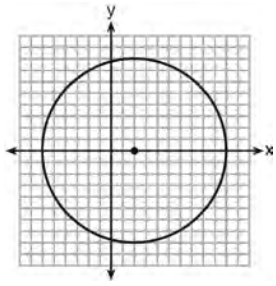

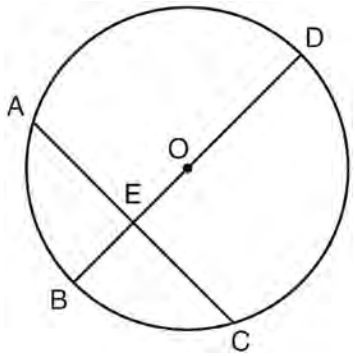

21 In circle O shown below, diameter $\overline{DB}$ is perpendicular to chord $\overline{AC}$ at E.

If $DB = 34$, $AC = 30$, and $DE > BE$, what is the length of $\overline{BE}$?
1) 8
2) 9
3) 16
4) 25

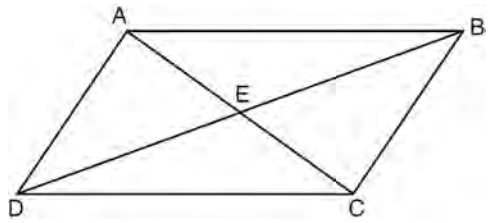

22 In parallelogram $ABCD$ shown below, diagonals $\overline{AC}$ and $\overline{BD}$ intersect at E.

Which statement must be true?
1) $\overline{AC} \cong \overline{DB}$
2) $\angle ABD \cong \angle CBD$
3) $\Delta AED \cong \Delta CEB$
4) $\Delta DCE \cong \Delta BCE$

23 Which equation of a circle will have a graph that lies entirely in the first quadrant?
1) $(x-4)^2 + (y-5)^2 = 9$
2) $(x+4)^2 + (y+5)^2 = 9$
3) $(x+4)^2 + (y+5)^2 = 25$
4) $(x-5)^2 + (y-4)^2 = 25$

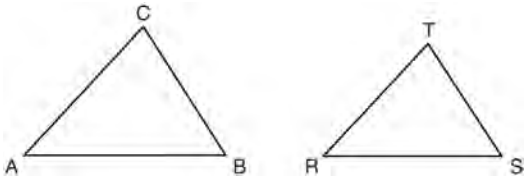

24 In the diagram below, $\Delta ABC \sim \Delta RST$.

Which statement is *not* true?
1) $\angle A \cong \angle R$
2) $\dfrac{AB}{RS} = \dfrac{BC}{ST}$
3) $\dfrac{AB}{BC} = \dfrac{ST}{RS}$
4) $\dfrac{AB+BC+AC}{RS+ST+RT} = \dfrac{AB}{RS}$

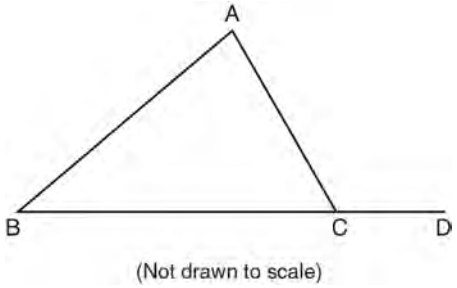

25 In the diagram below of ΔABC, $\overline{BC}$ is extended to D.

If $m\angle A = x^2 - 6x$, $m\angle B = 2x - 3$, and $m\angle ACD = 9x + 27$, what is the value of x?
1) 10
2) 2
3) 3
4) 15

26 An equation of the line that passes through $(2, -1)$ and is parallel to the line $2y + 3x = 8$ is
1) $y = \frac{3}{2}x - 4$
2) $y = \frac{3}{2}x + 4$
3) $y = -\frac{3}{2}x - 2$
4) $y = -\frac{3}{2}x + 2$

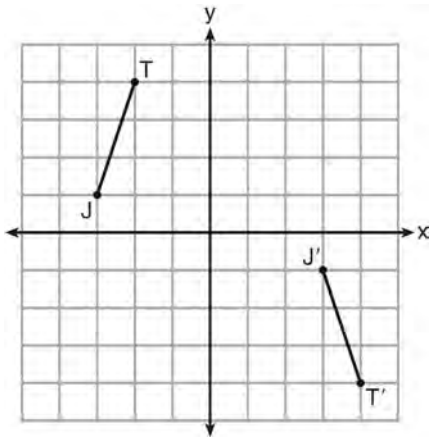

27 The graph below shows $\overline{JT}$ and its image, $\overline{J'T'}$, after a transformation.

Which transformation would map $\overline{JT}$ onto $\overline{J'T'}$?
1) translation
2) glide reflection
3) rotation centered at the origin
4) reflection through the origin

28 Which reason could be used to prove that a parallelogram is a rhombus?
1) Diagonals are congruent.
2) Opposite sides are parallel.
3) Diagonals are perpendicular.
4) Opposite angles are congruent.

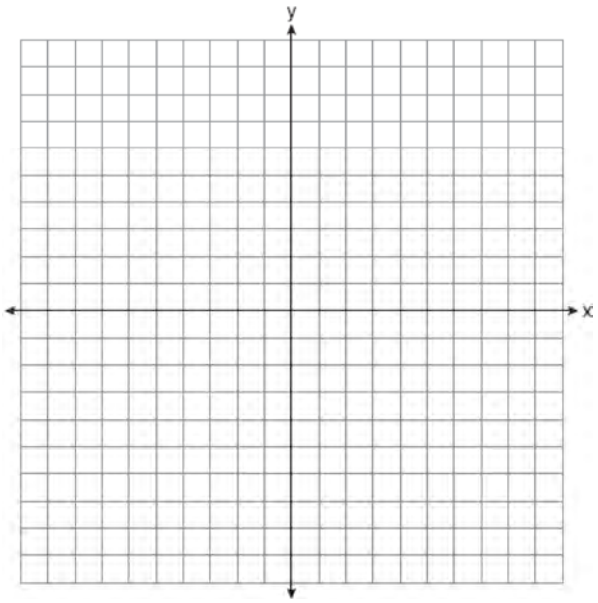

29 Triangle TAP has coordinates $T(-1,4)$, $A(2,4)$, and $P(2,0)$. On the set of axes below, graph and label $\Delta T'A'P'$, the image of ΔTAP after the translation $(x, y) \rightarrow (x-5, y-1)$.

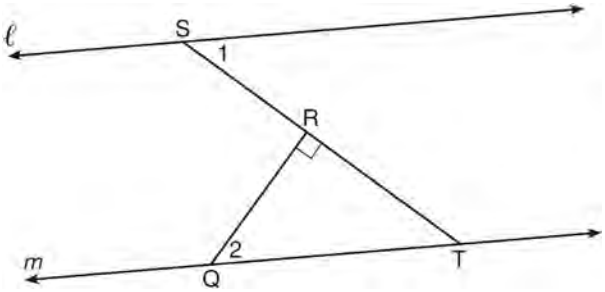

30 In the diagram below, $\ell \parallel m$ and $\overline{QR} \perp \overline{ST}$ at R.

If m∠1 = 63, find m∠2.

31 Two lines are represented by the equations $x + 2y = 4$ and $4y - 2x = 12$. Determine whether these lines are parallel, perpendicular, or neither. Justify your answer.

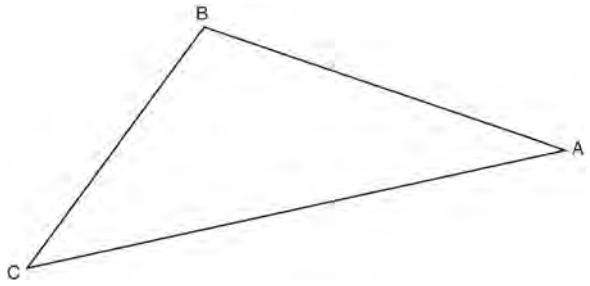

32 Using a compass and straightedge, construct the bisector of $\angle CBA$. [Leave all construction marks.]

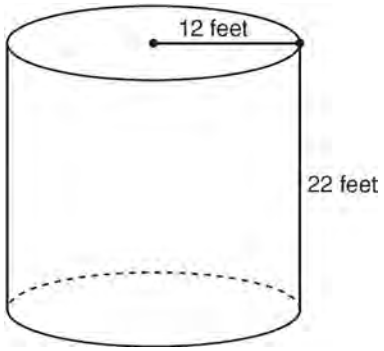

33 The cylindrical tank shown in the diagram below is to be painted. The tank is open at the top, and the bottom does *not* need to be painted. Only the outside needs to be painted. Each can of paint covers 600 square feet. How many cans of paint must be purchased to complete the job?

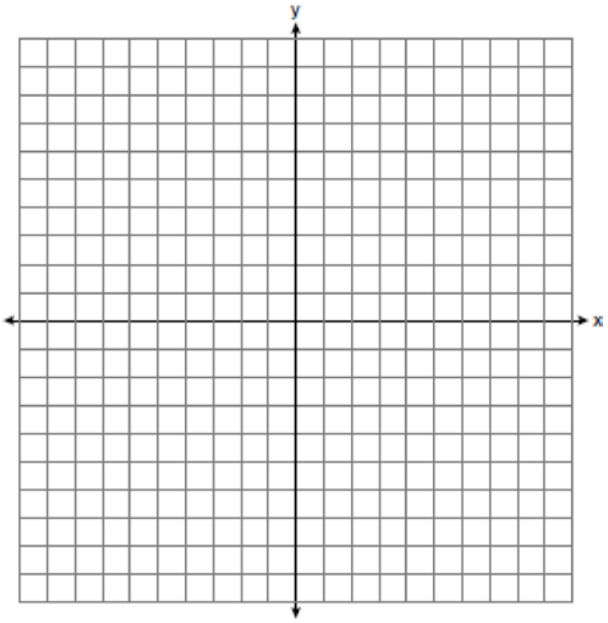

34 On the set of axes below, graph the locus of points that are 4 units from the line $x = 3$ and the locus of points that are 5 units from the point $(0, 2)$. Label with an **X** all points that satisfy both conditions.

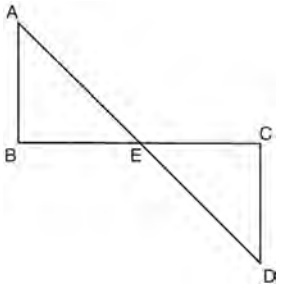

35 Given: $\overline{AD}$ bisects $\overline{BC}$ at E.
$\overline{AB} \perp \overline{BC}$
$\overline{DC} \perp \overline{BC}$
Prove: $\overline{AB} \cong \overline{DC}$

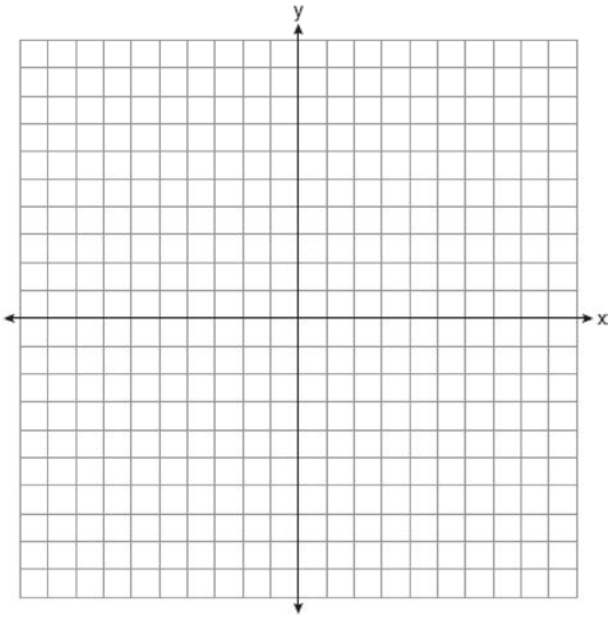

36 The coordinates of trapezoid $ABCD$ are $A(-4,5)$, $B(1,5)$, $C(1,2)$, and $D(-6,2)$. Trapezoid $A''B''C''D''$ is the image after the composition $r_{x-\text{axis}} \circ r_{y=x}$ is performed on trapezoid $ABCD$. State the coordinates of trapezoid $A''B''C''D''$. [The use of the set of axes below is optional.]

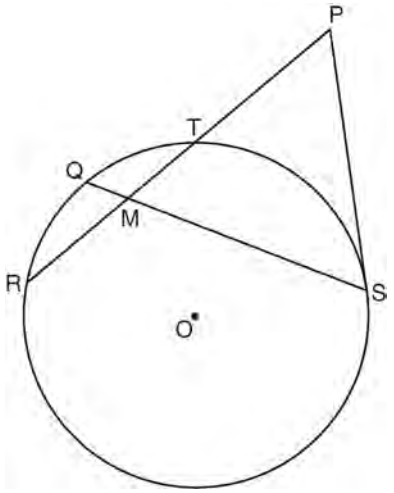

37 In the diagram below of circle O, chords $\overline{RT}$ and $\overline{QS}$ intersect at M. Secant $\overline{PTR}$ and tangent $\overline{PS}$ are drawn to circle O. The length of $\overline{RM}$ is two more than the length of $\overline{TM}$, $QM = 2$, $SM = 12$, and $PT = 8$.

Find the length of $\overline{RT}$. Find the length of $\overline{PS}$.

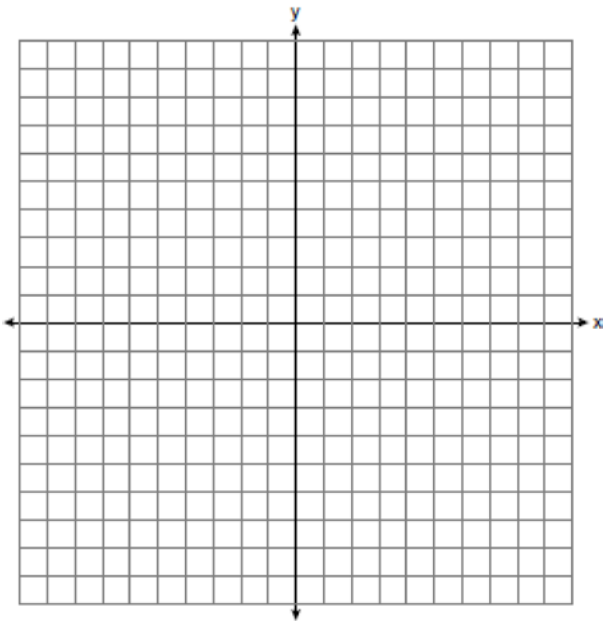

38 On the set of axes below, solve the system of equations graphically and state the coordinates of all points in the solution.

$$y = (x-2)^2 - 3$$

$$2y + 16 = 4x$$

0812ge

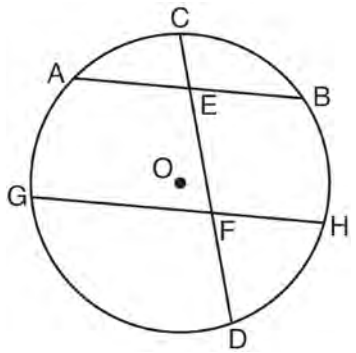

1 In the diagram below of circle O, chord $\overline{AB}$ is parallel to chord $\overline{GH}$. Chord $\overline{CD}$ intersects $\overline{AB}$ at E and $\overline{GH}$ at F.

Which statement must always be true?
1) $\widehat{AC} \cong \widehat{CB}$
2) $\widehat{DH} \cong \widehat{BH}$
3) $\widehat{AB} \cong \widehat{GH}$
4) $\widehat{AG} \cong \widehat{BH}$

2 The vertices of parallelogram $ABCD$ are $A(2,0)$, $B(0,-3)$, $C(3,-3)$, and $D(5,0)$. If $ABCD$ is reflected over the x-axis, how many vertices remain invariant?
1) 1
2) 2
3) 3
4) 0

3 Point M is the midpoint of $\overline{AB}$. If the coordinates of A are $(-3,6)$ and the coordinates of M are $(-5,2)$, what are the coordinates of B?
1) $(1,2)$
2) $(7,10)$
3) $(-4,4)$
4) $(-7,-2)$

4 When a dilation is performed on a hexagon, which property of the hexagon will *not* be preserved in its image?
1) parallelism
2) orientation
3) length of sides
4) measure of angles

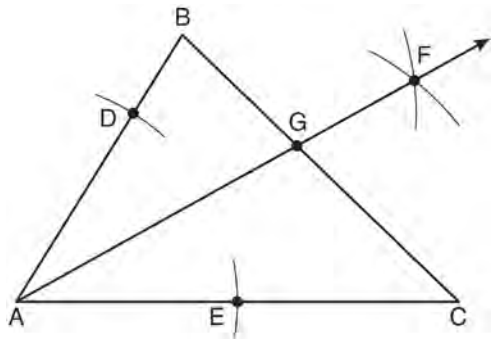

5 As shown in the diagram below of ΔABC, a compass is used to find points D and E, equidistant from point A. Next, the compass is used to find point F, equidistant from points D and E. Finally, a straightedge is used to draw $\overrightarrow{AF}$. Then, point G, the intersection of $\overrightarrow{AF}$ and side $\overline{BC}$ of ΔABC, is labeled.

Which statement must be true?
1) $\overrightarrow{AF}$ bisects side $\overline{BC}$
2) $\overrightarrow{AF}$ bisects $\angle BAC$
3) $\overrightarrow{AF} \perp \overline{BC}$
4) $\Delta ABG \sim \Delta ACG$

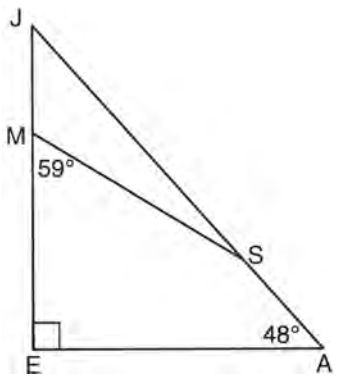

6 In the diagram of ΔJEA below, $m\angle JEA = 90$ and $m\angle EAJ = 48$. Line segment MS connects points M and S on the triangle, such that $m\angle EMS = 59$.

What is $m\angle JSM$?
1) 163
2) 121
3) 42
4) 17

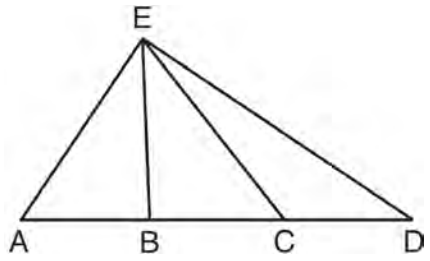

7 In ΔAED with $\overline{ABCD}$ shown in the diagram below, $\overline{EB}$ and $\overline{EC}$ are drawn.

If $\overline{AB} \cong \overline{CD}$, which statement could always be proven?
1) $\overline{AC} \cong \overline{DB}$
2) $\overline{AE} \cong \overline{ED}$
3) $\overline{AB} \cong \overline{BC}$
4) $\overline{EC} \cong \overline{EA}$

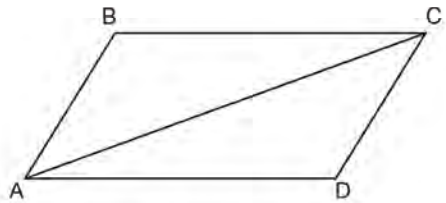

8 Given that $ABCD$ is a parallelogram, a student wrote the proof below to show that a pair of its opposite angles are congruent.

Statement	Reason
1. ABCD is a parallelogram.	1. Given
2. $\overline{BC} \cong \overline{AD}$ $\overline{AB} \cong \overline{DC}$	2. Opposite sides of a parallelogram are congruent.
3. $\overline{AC} \cong \overline{CA}$	3. Reflexive Postulate of Congruency
4. $\triangle ABC \cong \triangle CDA$	4. Side-Side-Side
5. $\angle B \cong \angle D$	5. _____

What is the reason justifying that $\angle B \cong \angle D$?
1) Opposite angles in a quadrilateral are congruent.
2) Parallel lines have congruent corresponding angles.
3) Corresponding parts of congruent triangles are congruent.
4) Alternate interior angles in congruent triangles are congruent.

9 The equation of a circle with its center at $(-3, 5)$ and a radius of 4 is
1) $(x+3)^2 + (y-5)^2 = 4$
2) $(x-3)^2 + (y+5)^2 = 4$
3) $(x+3)^2 + (y-5)^2 = 16$
4) $(x-3)^2 + (y+5)^2 = 16$

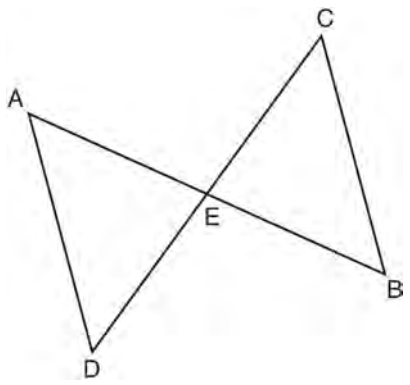

10 In the diagram below of ΔDAE and ΔBCE, $\overline{AB}$ and $\overline{CD}$ intersect at E, such that $\overline{AE} \cong \overline{CE}$ and $\angle BCE \cong \angle DAE$.

Triangle DAE can be proved congruent to triangle BCE by
1) ASA
2) SAS
3) SSS
4) HL

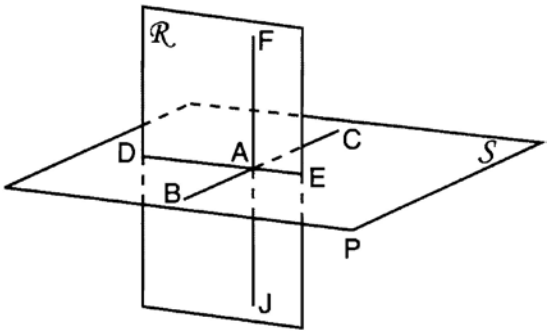

11 As shown in the diagram below, $\overline{FJ}$ is contained in plane $\mathcal{R}$, $\overline{BC}$ and $\overline{DE}$ are contained in plane $\mathcal{S}$, and $\overline{FJ}$, $\overline{BC}$, and $\overline{DE}$ intersect at A.

Which fact is sufficient to show that planes $\mathcal{R}$ and $\mathcal{S}$ are perpendicular?
1) $\overline{FA} \perp \overline{DE}$
2) $\overline{AD} \perp \overline{AF}$
3) $\overline{BC} \perp \overline{FJ}$
4) $\overline{DE} \perp \overline{BC}$

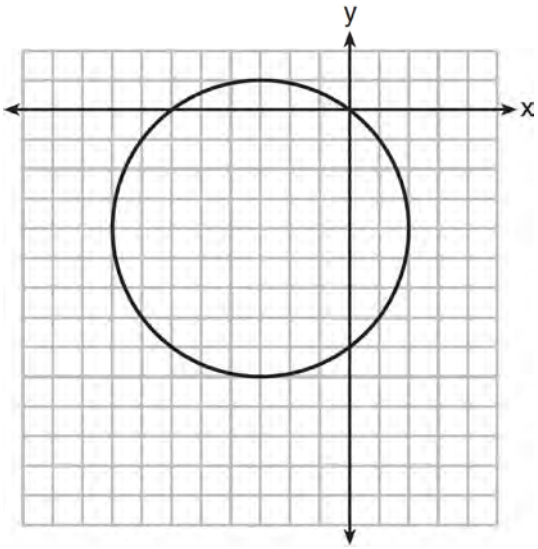

12 What is an equation of the circle shown in the graph below?

1) $(x-3)^2 + (y-4)^2 = 25$
2) $(x+3)^2 + (y+4)^2 = 25$
3) $(x-3)^2 + (y-4)^2 = 10$
4) $(x+3)^2 + (y+4)^2 = 10$

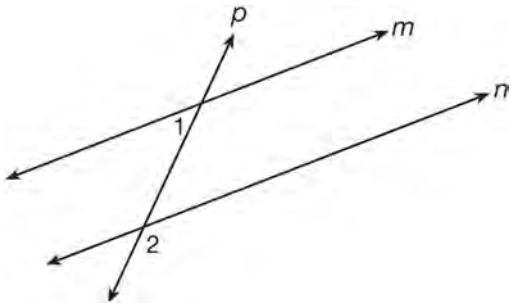

13 As shown in the diagram below, lines m and n are cut by transversal p.

If $m\angle 1 = 4x + 14$ and $m\angle 2 = 8x + 10$, lines m and n are parallel when x equals
1) 1
2) 6
3) 13
4) 17

14 The angle formed by the radius of a circle and a tangent to that circle has a measure of
1) 45°
2) 90°
3) 135°
4) 180°

15 A sphere is inscribed inside a cube with edges of 6 cm. In cubic centimeters, what is the volume of the sphere, in terms of π?
1) 12π
2) 36π
3) 48π
4) 288π

16 Scalene triangle ABC is similar to triangle DEF. Which statement is *false*?
1) $AB:BC=DE:EF$
2) $AC:DF=BC:EF$
3) $\angle ACB \cong \angle DFE$
4) $\angle ABC \cong \angle EDF$

17 Which equation represents a line that is parallel to the line whose equation is $y = \frac{3}{2}x - 3$ and passes through the point $(1, 2)$?
1) $y = \frac{3}{2}x + \frac{1}{2}$
2) $y = \frac{2}{3}x + \frac{4}{3}$
3) $y = \frac{3}{2}x - 2$
4) $y = -\frac{2}{3}x + \frac{8}{3}$

18 Lines a and b intersect at point P. Line c passes through P and is perpendicular to the plane containing lines a and b. Which statement must be true?
1) Lines a, b, and c are coplanar.
2) Line a is perpendicular to line b.
3) Line c is perpendicular to both line a and line b.
4) Line c is perpendicular to line a or line b, but not both.

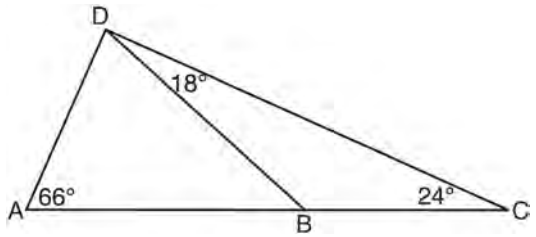

19 As shown in the diagram of ΔACD below, B is a point on $\overline{AC}$ and $\overline{DB}$ is drawn.

If m$\angle A$ = 66, m$\angle CDB$ = 18, and m$\angle C$ = 24, what is the longest side of ΔABD?
1) $\overline{AB}$
2) $\overline{DC}$
3) $\overline{AD}$
4) $\overline{BD}$

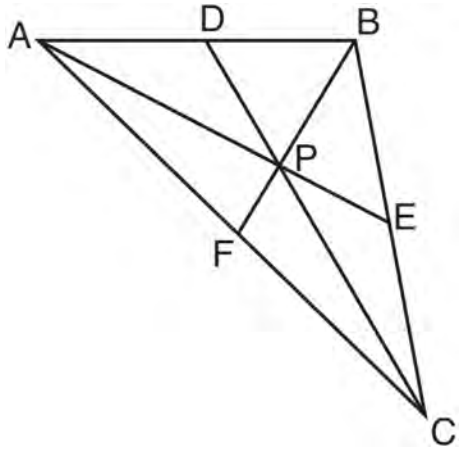

20 In ΔABC shown below, P is the centroid and $BF = 18$.

What is the length of $\overline{BP}$?
1) 6
2) 9
3) 3
4) 12

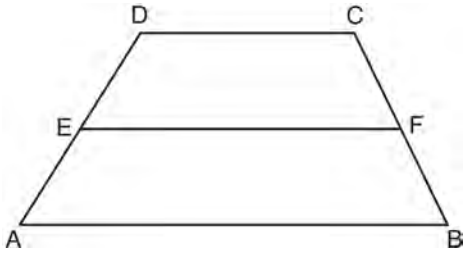

21 In the diagram below, $\overline{EF}$ is the median of trapezoid $ABCD$.

If $AB = 5x - 9$, $DC = x + 3$, and $EF = 2x + 2$, what is the value of x?
1) 5
2) 2
3) 7
4) 8

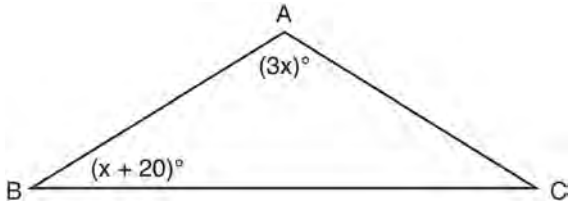

22 In the diagram below of ΔABC, $\overline{AB} \cong \overline{AC}$, $m\angle A = 3x$, and $m\angle B = x + 20$.

What is the value of x?
1) 10
2) 28
3) 32
4) 40

23 For which polygon does the sum of the measures of the interior angles equal the sum of the measures of the exterior angles?
1) hexagon
2) pentagon
3) quadrilateral
4) triangle

24 For a triangle, which two points of concurrence could be located outside the triangle?
1) incenter and centroid
2) centroid and orthocenter
3) incenter and circumcenter
4) circumcenter and orthocenter

25 The slope of line ℓ is $-\frac{1}{3}$. What is an equation of a line that is perpendicular to line ℓ?
1) $y + 2 = \frac{1}{3}x$
2) $-2x + 6 = 6y$
3) $9x - 3y = 27$
4) $3x + y = 0$

26 Which type of triangle can be drawn using the points $(-2, 3)$, $(-2, -7)$, and $(4, -5)$?
1) scalene
2) isosceles
3) equilateral
4) no triangle can be drawn

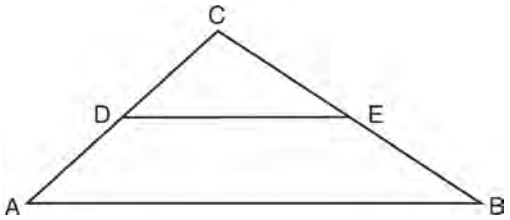

27 In the diagram below, $\overline{DE}$ joins the midpoints of two sides of ΔABC.

Which statement is *not* true?
1) $CE = \frac{1}{2}CB$
2) $DE = \frac{1}{2}AB$
3) area of $\Delta CDE = \frac{1}{2}$ area of ΔCAB
4) perimeter of $\Delta CDE = \frac{1}{2}$ perimeter of ΔCAB

28 Which equation represents the line that is perpendicular to $2y = x + 2$ and passes through the point $(4, 3)$?
1) $y = \frac{1}{2}x - 5$
2) $y = \frac{1}{2}x + 1$
3) $y = -2x + 11$
4) $y = -2x - 5$

29 Write the negation of the statement "2 is a prime number," and determine the truth value of the negation.

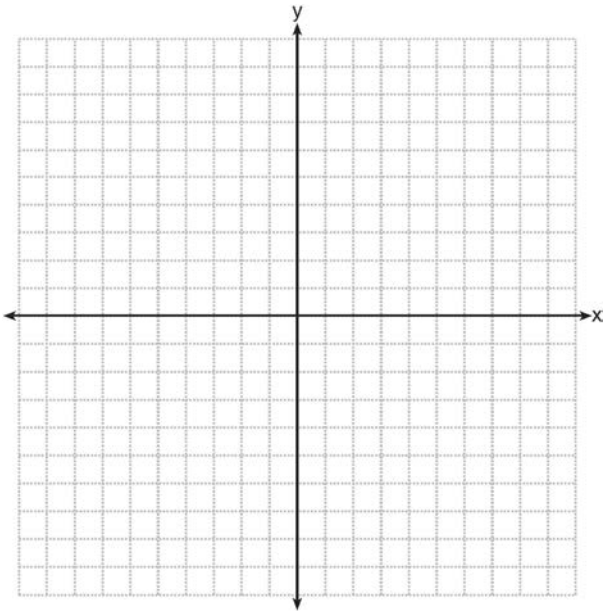

30 The coordinates of the vertices of ΔABC are $A(1,2)$, $B(-4,3)$, and $C(-3,-5)$. State the coordinates of $\Delta A'B'C'$, the image of ΔABC after a rotation of 90º about the origin. [The use of the set of axes below is optional.]

31 A cylinder has a height of 7 cm and a base with a diameter of 10 cm. Determine the volume, in cubic centimeters, of the cylinder in terms of π.

32 The coordinates of the endpoints of $\overline{FG}$ are $(-4,3)$ and $(2,5)$. Find the length of $\overline{FG}$ in simplest radical form.

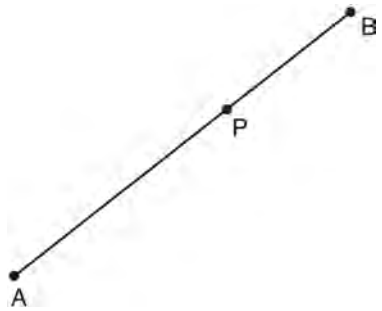

33 Using a compass and straightedge, construct a line perpendicular to $\overline{AB}$ through point P. [Leave all construction marks.]

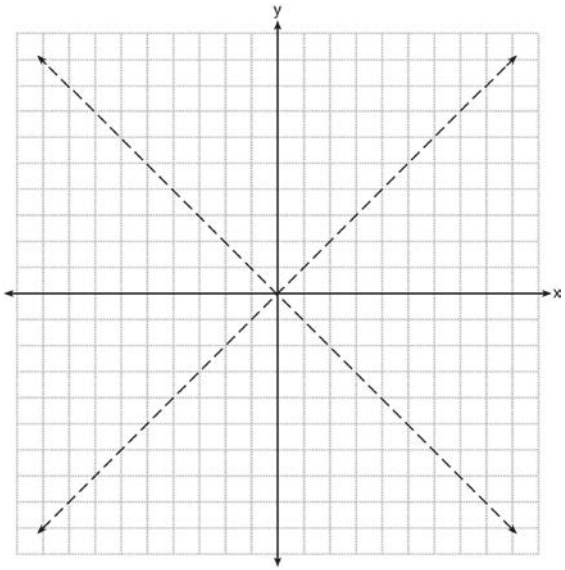

34 The graph below shows the locus of points equidistant from the x-axis and y-axis. On the same set of axes, graph the locus of points 3 units from the line $x = 0$. Label with an **X** *all* points that satisfy both conditions.

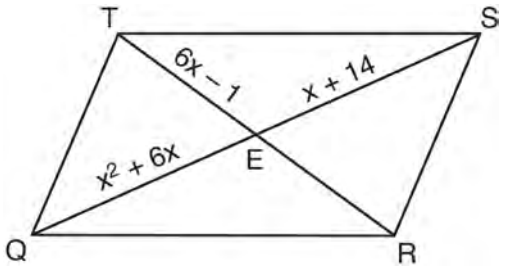

35 As shown in the diagram below, the diagonals of parallelogram $QRST$ intersect at E. If $QE = x^2 + 6x$, $SE = x + 14$, and $TE = 6x - 1$, determine TE algebraically.

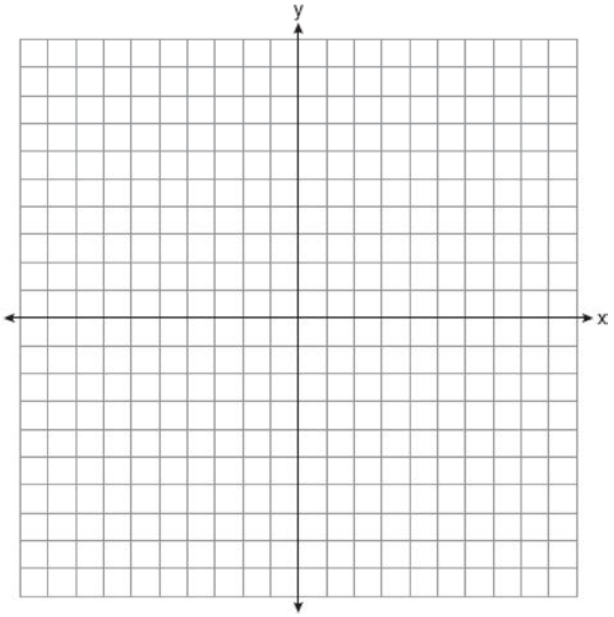

36 The vertices of ΔRST are $R(-6, 5)$, $S(-7, -2)$, and $T(1, 4)$. The image of ΔRST after the composition $T_{-2,3} \circ r_{y=x}$ is $\Delta R''S''T''$. State the coordinates of $\Delta R''S''T''$. [The use of the set of axes below is optional.]

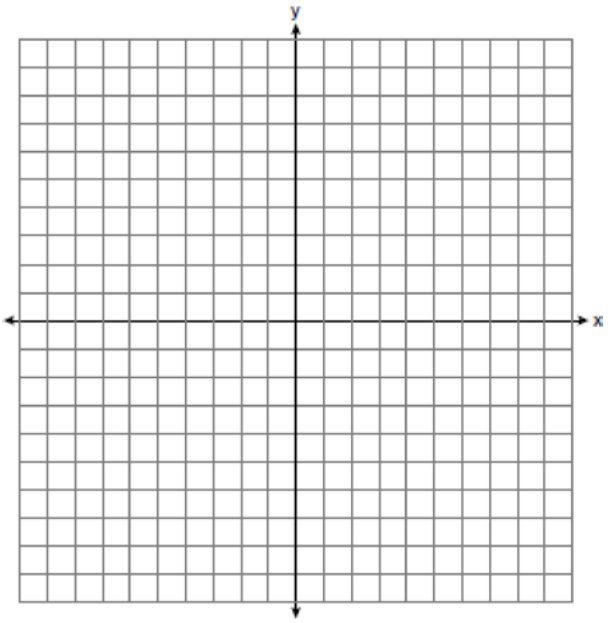

37 On the set of axes below, solve the following system of equations graphically and state the coordinates of *all* points in the solution.

$$(x + 3)^2 + (y - 2)^2 = 25$$

$$2y + 4 = -x$$

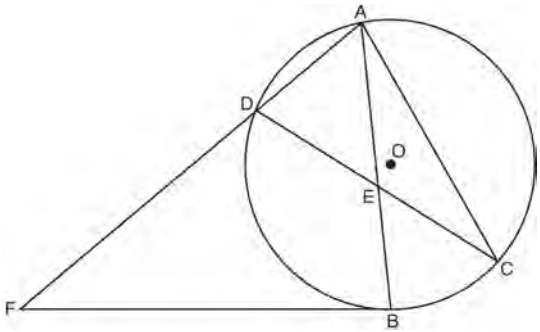

38 Chords $\overline{AB}$ and $\overline{CD}$ intersect at E in circle O, as shown in the diagram below. Secant $\overline{FDA}$ and tangent $\overline{FB}$ are drawn to circle O from external point F and chord $\overline{AC}$ is drawn. The $m\widehat{DA} = 56$, $m\widehat{DB} = 112$, and the ratio of $m\widehat{AC} : m\widehat{CB} = 3:1$.

Determine $m\angle CEB$. Determine $m\angle F$. Determine $m\angle DAC$.

0113ge

1 If $\Delta MNP \cong \Delta VWX$ and $\overline{PM}$ is the shortest side of ΔMNP, what is the shortest side of ΔVWX?
1) $\overline{XV}$
2) $\overline{WX}$
3) $\overline{VW}$
4) $\overline{NP}$

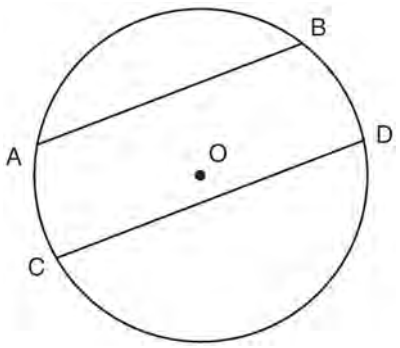

2 In circle O shown in the diagram below, chords $\overline{AB}$ and $\overline{CD}$ are parallel.

If m$\overset{\frown}{AB}$ = 104 and m$\overset{\frown}{CD}$ = 168, what is m$\overset{\frown}{BD}$?
1) 38
2) 44
3) 88
4) 96

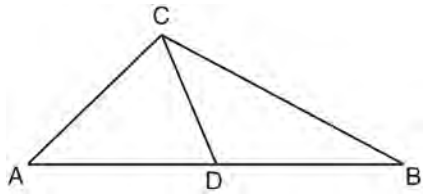

3 As shown in the diagram below, $\overline{CD}$ is a median of ΔABC.

Which statement is *always* true?
1) $\overline{AD} \cong \overline{DB}$
2) $\overline{AC} \cong \overline{AD}$
3) $\angle ACD \cong \angle CDB$
4) $\angle BCD \cong \angle ACD$

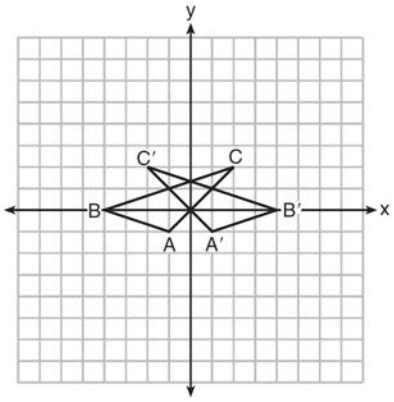

4 In the diagram below, under which transformation is $\Delta A'B'C'$ the image of ΔABC?

1) D_2
2) $r_{x\text{-axis}}$
3) $r_{y\text{-axis}}$
4) $(x, y) \rightarrow (x - 2, y)$

5 Line segment AB is a diameter of circle O whose center has coordinates $(6, 8)$. What are the coordinates of point B if the coordinates of point A are $(4, 2)$?
1) $(1, 3)$
2) $(5, 5)$
3) $(8, 14)$
4) $(10, 10)$

6 Plane $\mathcal{A}$ and plane $\mathcal{B}$ are two distinct planes that are both perpendicular to line ℓ. Which statement about planes $\mathcal{A}$ and $\mathcal{B}$ is true?
1) Planes $\mathcal{A}$ and $\mathcal{B}$ have a common edge, which forms a line.
2) Planes $\mathcal{A}$ and $\mathcal{B}$ are perpendicular to each other.
3) Planes $\mathcal{A}$ and $\mathcal{B}$ intersect each other at exactly one point.
4) Planes $\mathcal{A}$ and $\mathcal{B}$ are parallel to each other.

7 Triangle ABC is similar to triangle DEF. The lengths of the sides of ΔABC are 5, 8, and 11. What is the length of the shortest side of ΔDEF if its perimeter is 60?
1) 10
2) 12.5
3) 20
4) 27.5

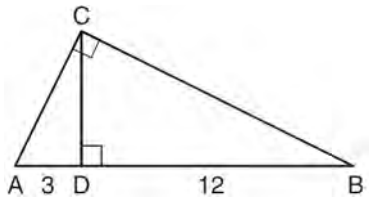

8 In the diagram below of right triangle ABC, altitude $\overline{CD}$ is drawn to hypotenuse $\overline{AB}$.

If $AD = 3$ and $DB = 12$, what is the length of altitude $\overline{CD}$?
1) 6
2) $6\sqrt{5}$
3) 3
4) $3\sqrt{5}$

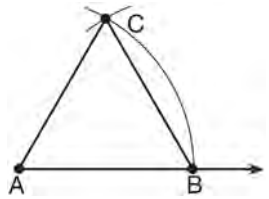

9 The diagram below shows the construction of an equilateral triangle.

Which statement justifies this construction?
1) $\angle A + \angle B + \angle C = 180$
2) $m\angle A = m\angle B = m\angle C$
3) $AB = AC = BC$
4) $AB + BC > AC$

10 What is the slope of the line perpendicular to the line represented by the equation $2x + 4y = 12$?
1) -2
2) 2
3) $-\frac{1}{2}$
4) $\frac{1}{2}$

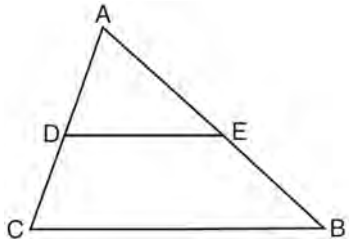

11 Triangle ABC is shown in the diagram below.

If $\overline{DE}$ joins the midpoints of $\overline{ADC}$ and $\overline{AEB}$, which statement is *not* true?
1) $DE = \frac{1}{2}CB$
2) $\overline{DE} \parallel \overline{CB}$
3) $\frac{AD}{DC} = \frac{DE}{CB}$
4) $\Delta ABC \sim \Delta AED$

12 The equations $x^2 + y^2 = 25$ and $y = 5$ are graphed on a set of axes. What is the solution of this system?
1) $(0,0)$
2) $(5,0)$
3) $(0,5)$
4) $(5,5)$

13 Square $ABCD$ has vertices $A(-2,-3)$, $B(4,-1)$, $C(2,5)$, and $D(-4,3)$. What is the length of a side of the square?
1) $2\sqrt{5}$
2) $2\sqrt{10}$
3) $4\sqrt{5}$
4) $10\sqrt{2}$

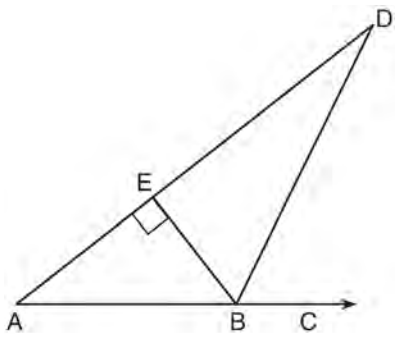

14 The diagram below shows ΔABD, with $\overrightarrow{ABC}$, $\overline{BE} \perp \overline{AD}$, and $\angle EBD \cong \angle CBD$.

If m$\angle ABE$ = 52, what is m$\angle D$?
1) 26
2) 38
3) 52
4) 64

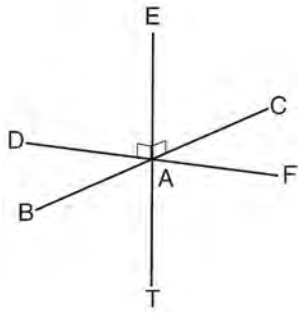

15 As shown in the diagram below, $\overline{FD}$ and $\overline{CB}$ intersect at point A and $\overline{ET}$ is perpendicular to both $\overline{FD}$ and $\overline{CB}$ at A.

Which statement is *not* true?
1) $\overline{ET}$ is perpendicular to plane BAD.
2) $\overline{ET}$ is perpendicular to plane FAB.
3) $\overline{ET}$ is perpendicular to plane CAD.
4) $\overline{ET}$ is perpendicular to plane BAT.

16 Which set of numbers could *not* represent the lengths of the sides of a right triangle?
1) $\{1, 3, \sqrt{10}\}$
2) $\{2, 3, 4\}$
3) $\{3, 4, 5\}$
4) $\{8, 15, 17\}$

17 How many points are 5 units from a line and also equidistant from two points on the line?
1) 1
2) 2
3) 3
4) 0

18 The equation of a circle is $(x-2)^2 + (y+5)^2 = 32$. What are the coordinates of the center of this circle and the length of its radius?
1) $(-2, 5)$ and 16
2) $(2, -5)$ and 16
3) $(-2, 5)$ and $4\sqrt{2}$
4) $(2, -5)$ and $4\sqrt{2}$

19 The equation of a line is $y = \frac{2}{3}x + 5$. What is an equation of the line that is perpendicular to the given line and that passes through the point $(4, 2)$?
1) $y = \frac{2}{3}x - \frac{2}{3}$
2) $y = \frac{3}{2}x - 4$
3) $y = -\frac{3}{2}x + 7$
4) $y = -\frac{3}{2}x + 8$

20 Consider the relationship between the two statements below.

If $\sqrt{16+9} \neq 4+3$, then $5 \neq 4+3$

If $\sqrt{16+9} = 4+3$, then $5 = 4+3$

These statements are
1) inverses
2) converses
3) contrapositives
4) biconditionals

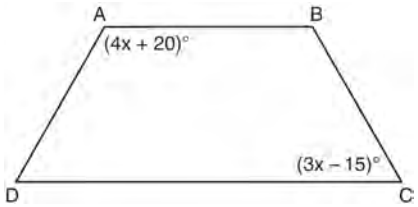

21 In the diagram of trapezoid $ABCD$ below, $\overline{AB} \parallel \overline{DC}$, $\overline{AD} \cong \overline{BC}$, $m\angle A = 4x + 20$, and $m\angle C = 3x - 15$.

What is $m\angle D$?
1) 25
2) 35
3) 60
4) 90

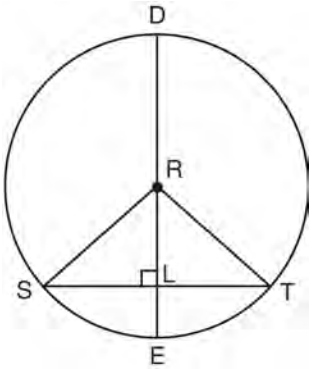

22 In circle R shown below, diameter $\overline{DE}$ is perpendicular to chord $\overline{ST}$ at point L.

Which statement is *not* always true?
1) $\overline{SL} \cong \overline{TL}$
2) $RS = DR$
3) $\overline{RL} \cong \overline{LE}$
4) $(DL)(LE) = (SL)(LT)$

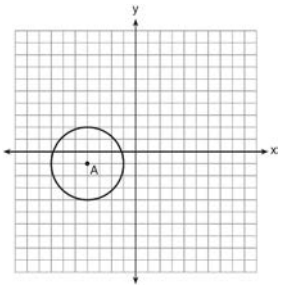

23 Which equation represents circle A shown in the diagram below?

1) $(x-4)^2 + (y-1)^2 = 3$
2) $(x+4)^2 + (y+1)^2 = 3$
3) $(x-4)^2 + (y-1)^2 = 9$
4) $(x+4)^2 + (y+1)^2 = 9$

24 Which equation represents a line that is parallel to the line whose equation is $3x - 2y = 7$?

1) $y = -\frac{3}{2}x + 5$
2) $y = -\frac{2}{3}x + 4$
3) $y = \frac{3}{2}x - 5$
4) $y = \frac{2}{3}x - 4$

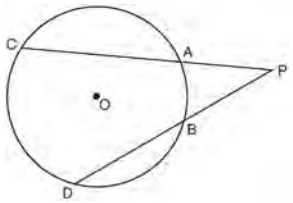

25 In the diagram below of circle O, $\overline{PAC}$ and $\overline{PBD}$ are secants.

If $m\widehat{CD} = 70$ and $m\widehat{AB} = 20$, what is the degree measure of $\angle P$?

1) 25
2) 35
3) 45
4) 50

26 The measure of an interior angle of a regular polygon is 120°. How many sides does the polygon have?

1) 5
2) 6
3) 3
4) 4

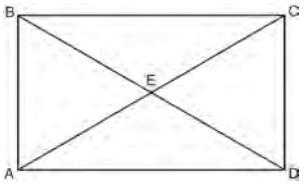

27 As shown in the diagram of rectangle $ABCD$ below, diagonals $\overline{AC}$ and $\overline{BD}$ intersect at E.

If $AE = x + 2$ and $BD = 4x - 16$, then the length of $\overline{AC}$ is

1) 6
2) 10
3) 12
4) 24

28 If the vertices of ΔABC are $A(-2, 4)$, $B(-2, 8)$, and $C(-5, 6)$, then ΔABC is classified as

1) right
2) scalene
3) isosceles
4) equilateral

29 After the transformation $r_{y=x}$, the image of ΔABC is $\Delta A'B'C'$. If $AB = 2x + 13$ and $A'B' = 9x - 8$, find the value of x.

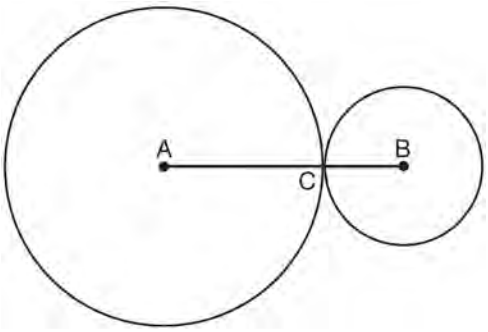

30 In the diagram below, circles A and B are tangent at point C and $\overline{AB}$ is drawn. Sketch all common tangent lines.

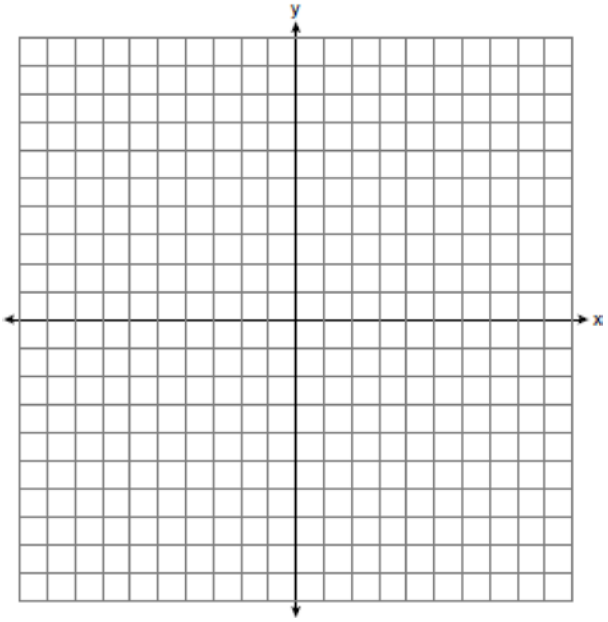

31 On the set of axes below, graph the locus of points 4 units from $(0, 1)$ and the locus of points 3 units from the origin. Label with an **X** *any* points that satisfy *both* conditions.

32 Write an equation of a circle whose center is $(-3, 2)$ and whose diameter is 10.

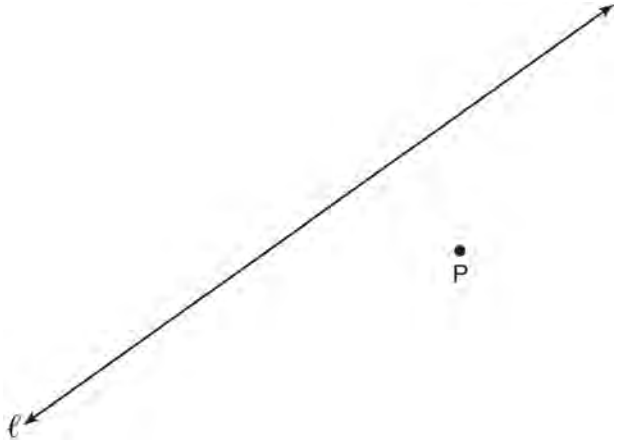

33 Using a compass and straightedge, construct a line perpendicular to line ℓ through point P. [Leave all construction marks.]

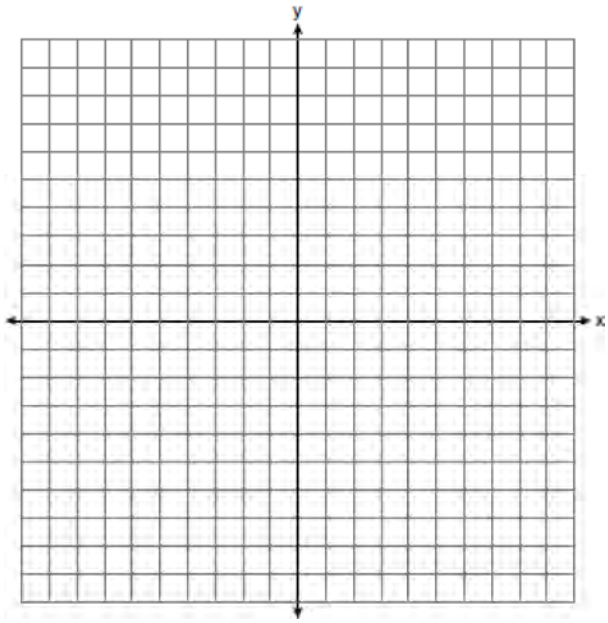

34 Write an equation of the line that is the perpendicular bisector of the line segment having endpoints $(3, -1)$ and $(3, 5)$. [The use of the grid below is optional]

35 A right circular cylinder with a height of 5 cm has a base with a diameter of 6 cm. Find the lateral area of the cylinder to the *nearest hundredth of a square centimeter*. Find the volume of the cylinder to the *nearest hundredth of a cubic centimeter*.

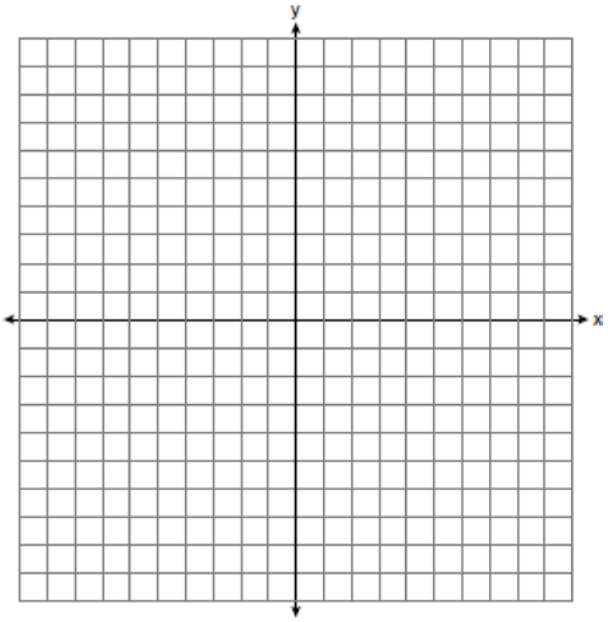

36 Triangle ABC has vertices $A(5,1)$, $B(1,4)$ and $C(1,1)$. State and label the coordinates of the vertices of $\Delta A''B''C''$, the image of ΔABC, following the composite transformation $T_{1,-1} \circ D_2$. [The use of the set of axes below is optional.]

37 In ΔABC, $m\angle A = x^2 + 12$, $m\angle B = 11x + 5$, and $m\angle C = 13x - 17$. Determine the longest side of ΔABC.

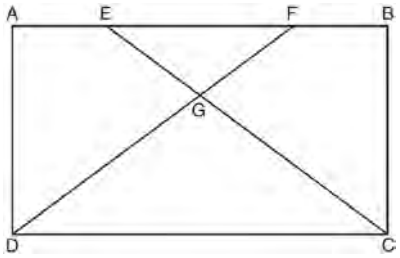

38 The diagram below shows rectangle $ABCD$ with points E and F on side $\overline{AB}$. Segments CE and DF intersect at G, and $\angle ADG \cong \angle BCG$. Prove: $\overline{AE} \cong \overline{BF}$

0613ge

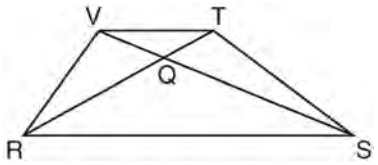

1 In trapezoid $RSTV$ with bases $\overline{RS}$ and $\overline{VT}$, diagonals $\overline{RT}$ and $\overline{SV}$ intersect at Q.

If trapezoid $RSTV$ is *not* isosceles, which triangle is equal in area to $\triangle RSV$?
1) $\triangle RQV$
2) $\triangle RST$
3) $\triangle RVT$
4) $\triangle SVT$

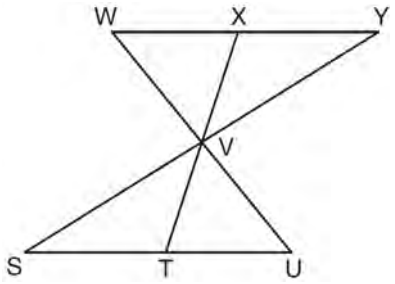

2 In the diagram below, $\triangle XYV \cong \triangle TSV$.

Which statement can *not* be proven?
1) $\angle XVY \cong \angle TVS$
2) $\angle VYX \cong \angle VUT$
3) $\overline{XY} \cong \overline{TS}$
4) $\overline{YV} \cong \overline{SV}$

3 In a park, two straight paths intersect. The city wants to install lampposts that are both equidistant from each path and also 15 feet from the intersection of the paths. How many lampposts are needed?
1) 1
2) 2
3) 3
4) 4

4 What are the coordinates of A', the image of $A(-3,4)$, after a rotation of 180° about the origin?
1) $(4,-3)$
2) $(-4,-3)$
3) $(3,4)$
4) $(3,-4)$

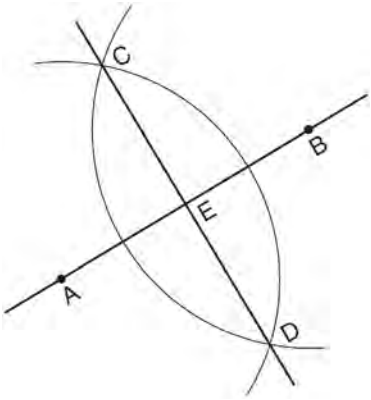

5 Based on the construction below, which conclusion is *not* always true?

1) $\overline{AB} \perp \overline{CD}$
2) $AB = CD$
3) $AE = EB$
4) $CE = DE$

6 Which equation represents the circle whose center is $(-5,3)$ and that passes through the point $(-1,3)$?
1) $(x+1)^2+(y-3)^2=16$
2) $(x-1)^2+(y+3)^2=16$
3) $(x+5)^2+(y-3)^2=16$
4) $(x-5)^2+(y+3)^2=16$

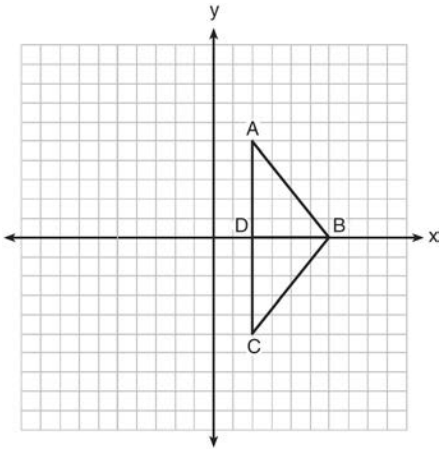

7 As shown in the diagram below, when right triangle *DAB* is reflected over the *x*-axis, its image is triangle *DCB*.

Which statement justifies why $\overline{AB} \cong \overline{CB}$?
1) Distance is preserved under reflection.
2) Orientation is preserved under reflection.
3) Points on the line of reflection remain invariant.
4) Right angles remain congruent under reflection.

8 In $\triangle ABC$, $m\angle A = 3x+1$, $m\angle B = 4x-17$, and $m\angle C = 5x-20$. Which type of triangle is $\triangle ABC$?
1) right
2) scalene
3) isosceles
4) equilateral

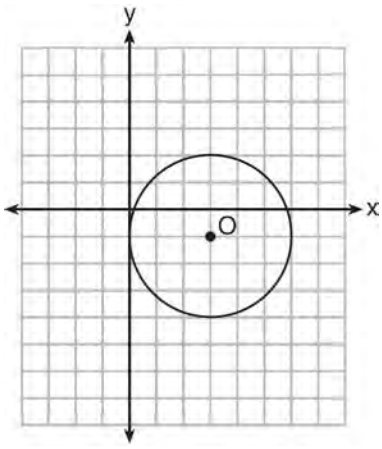

9 What is the equation for circle *O* shown in the graph below?

1) $(x-3)^2+(y+1)^2=6$
2) $(x+3)^2+(y-1)^2=6$
3) $(x-3)^2+(y+1)^2=9$
4) $(x+3)^2+(y-1)^2=9$

10 Point *A* is on line *m*. How many distinct planes will be perpendicular to line *m* and pass through point *A*?
1) one
2) two
3) zero
4) infinite

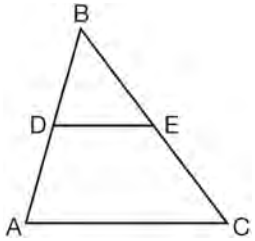

11 In $\triangle ABC$, D is the midpoint of $\overline{AB}$ and E is the midpoint of $\overline{BC}$. If $AC = 3x - 15$ and $DE = 6$, what is the value of x?

1) 6
2) 7
3) 9
4) 12

12 What are the coordinates of the center of a circle if the endpoints of its diameter are $A(8,-4)$ and $B(-3,2)$?
1) $(2.5,1)$
2) $(2.5,-1)$
3) $(5.5,-3)$
4) $(5.5,3)$

13 Which graph could be used to find the solution to the following system of equations?

$$y = (x+3)^2 - 1$$
$$x + y = 2$$

1)
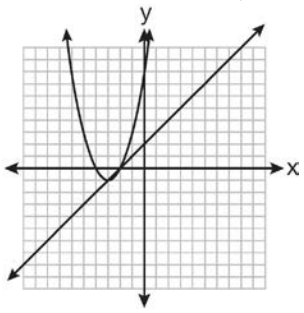

2)
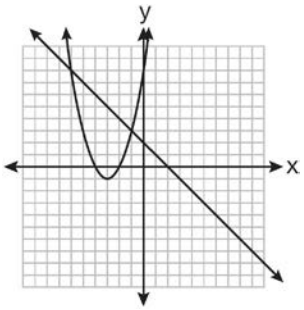

3)
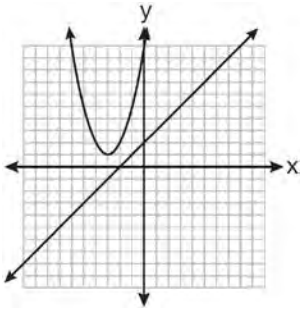

4)
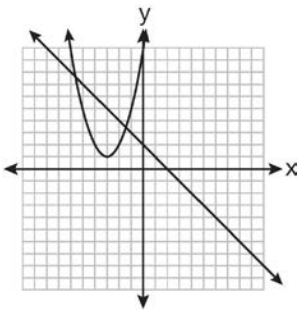

14 What is the converse of "If an angle measures 90 degrees, then it is a right angle"?
1) If an angle is a right angle, then it measures 90 degrees.
2) An angle is a right angle if it measures 90 degrees.
3) If an angle is not a right angle, then it does not measure 90 degrees.
4) If an angle does not measure 90 degrees, then it is not a right angle.

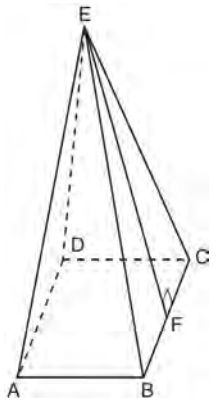

15 As shown in the diagram below, a right pyramid has a square base, $ABCD$, and $\overline{EF}$ is the slant height.

Which statement is *not* true?
1) $\overline{EA} \cong \overline{EC}$
2) $\overline{EB} \cong \overline{EF}$
3) $\triangle AEB \cong \triangle BEC$
4) $\triangle CED$ is isosceles

16 The volume of a sphere is approximately 44.6022 cubic centimeters. What is the radius of the sphere, to the *nearest tenth of a centimeter*?
1) 2.2
2) 3.3
3) 4.4
4) 4.7

17 What is the equation of a line passing through the point $(6,1)$ and parallel to the line whose equation is $3x = 2y + 4$?
1) $y = -\frac{2}{3}x + 5$
2) $y = -\frac{2}{3}x - 3$
3) $y = \frac{3}{2}x - 8$
4) $y = \frac{3}{2}x - 5$

18 Points $A(5,3)$ and $B(7,6)$ lie on $\overleftrightarrow{AB}$. Points $C(6,4)$ and $D(9,0)$ lie on $\overleftrightarrow{CD}$. Which statement is true?
1) $\overleftrightarrow{AB} \parallel \overleftrightarrow{CD}$
2) $\overleftrightarrow{AB} \perp \overleftrightarrow{CD}$
3) $\overleftrightarrow{AB}$ and $\overleftrightarrow{CD}$ are the same line.
4) $\overleftrightarrow{AB}$ and $\overleftrightarrow{CD}$ intersect, but are not perpendicular.

19 Which set of equations represents two circles that have the same center?
1) $x^2 + (y+4)^2 = 16$ and $(x+4)^2 + y^2 = 16$
2) $(x+3)^2 + (y-3)^2 = 16$ and $(x-3)^2 + (y+3)^2 = 25$
3) $(x-7)^2 + (y-2)^2 = 16$ and $(x+7)^2 + (y+2)^2 = 25$
4) $(x-2)^2 + (y-5)^2 = 16$ and $(x-2)^2 + (y-5)^2 = 25$

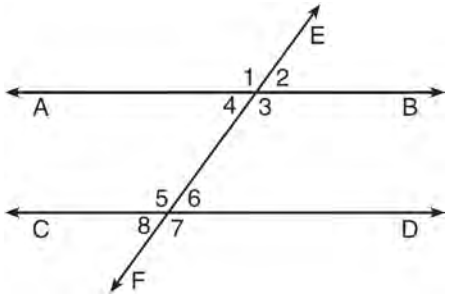

20 Transversal $\overleftrightarrow{EF}$ intersects $\overleftrightarrow{AB}$ and $\overleftrightarrow{CD}$, as shown in the diagram below.

Which statement could always be used to prove $\overleftrightarrow{AB} \parallel \overleftrightarrow{CD}$?

1) $\angle 2 \cong \angle 4$
2) $\angle 7 \cong \angle 8$
3) $\angle 3$ and $\angle 6$ are supplementary
4) $\angle 1$ and $\angle 5$ are supplementary

21 In $\triangle ABC$, $m\angle A = 60$, $m\angle B = 80$, and $m\angle C = 40$. Which inequality is true?

1) $AB > BC$
2) $AC > BC$
3) $AC < BA$
4) $BC < BA$

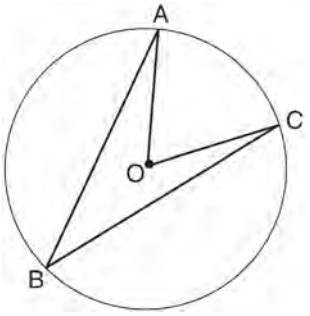

22 Circle O with $\angle AOC$ and $\angle ABC$ is shown in the diagram below.

What is the ratio of $m\angle AOC$ to $m\angle ABC$?

1) 1 : 1
2) 2 : 1
3) 3 : 1
4) 1 : 2

23 A rectangular prism has a base with a length of 25, a width of 9, and a height of 12. A second prism has a square base with a side of 15. If the volumes of the two prisms are equal, what is the height of the second prism?

1) 6
2) 8
3) 12
4) 15

24 In triangles ABC and DEF, $AB = 4$, $AC = 5$, $DE = 8$, $DF = 10$, and $\angle A \cong \angle D$. Which method could be used to prove $\triangle ABC \sim \triangle DEF$?

1) AA
2) SAS
3) SSS
4) ASA

25 Which graph represents a circle whose equation is $x^2 + (y-1)^2 = 9$?

1) 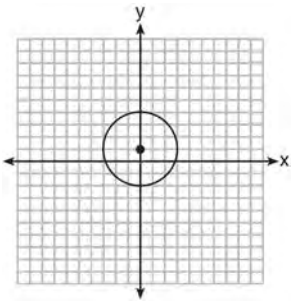

2) 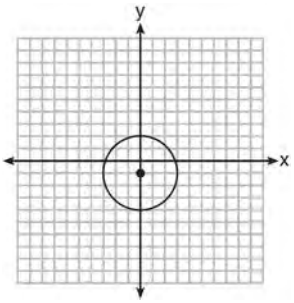

3) 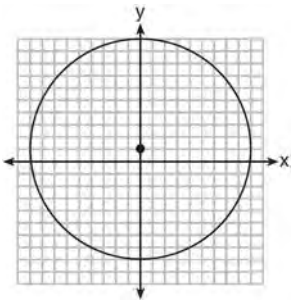

4) 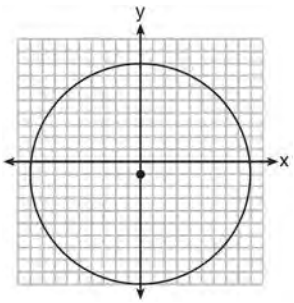

26 What is the perimeter of a rhombus whose diagonals are 16 and 30?
1) 92
2) 68
3) 60
4) 17

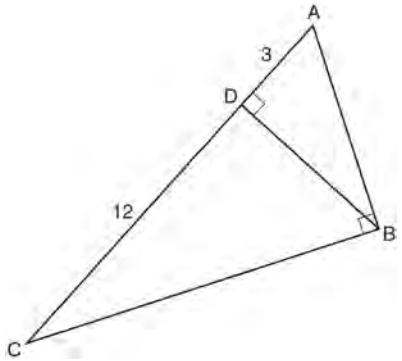

27 In right triangle ABC shown in the diagram below, altitude $\overline{BD}$ is drawn to hypotenuse $\overline{AC}$, $CD = 12$, and $AD = 3$.

What is the length of $\overline{AB}$?
1) $5\sqrt{3}$
2) 6
3) $3\sqrt{5}$
4) 9

28 Secants $\overline{JKL}$ and $\overline{JMN}$ are drawn to circle O from an external point, J. If $JK = 8$, $LK = 4$, and $JM = 6$, what is the length of $\overline{JN}$?
1) 16
2) 12
3) 10
4) 8

29 A right circular cylinder has a height of 7 inches and the base has a diameter of 6 inches. Determine the lateral area, in square inches, of the cylinder in terms of π.

30 Determine, in degrees, the measure of each interior angle of a regular octagon.

31 Triangle ABC has vertices at $A(3,0)$, $B(9,-5)$, and $C(7,-8)$. Find the length of $\overline{AC}$ in simplest radical form.

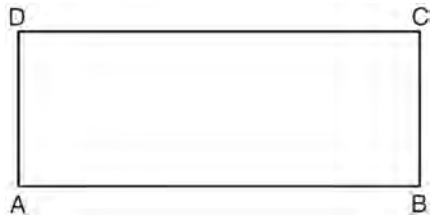

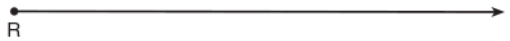

32 On the ray drawn below, using a compass and straightedge, construct an equilateral triangle with a vertex at R. The length of a side of the triangle must be equal to a length of the diagonal of rectangle $ABCD$.

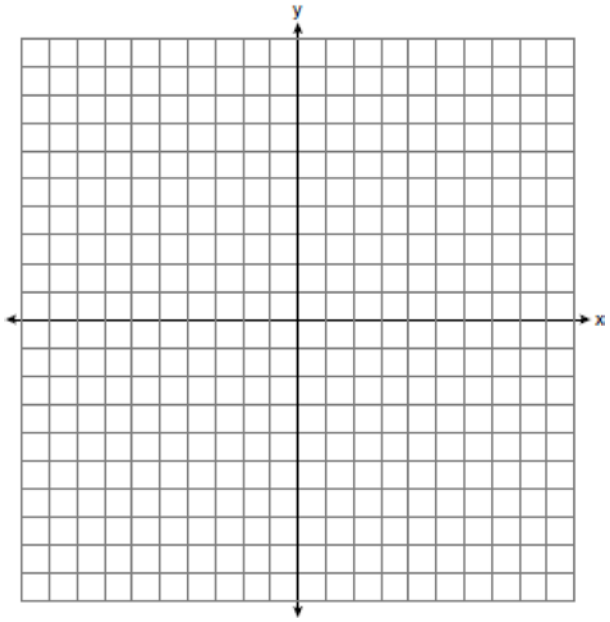

33 On the set of axes below, graph the locus of points 4 units from the x-axis and equidistant from the points whose coordinates are $(-2,0)$ and $(8,0)$. Mark with an **X** all points that satisfy *both* conditions.

34 The coordinates of two vertices of square $ABCD$ are $A(2,1)$ and $B(4,4)$. Determine the slope of side $\overline{BC}$.

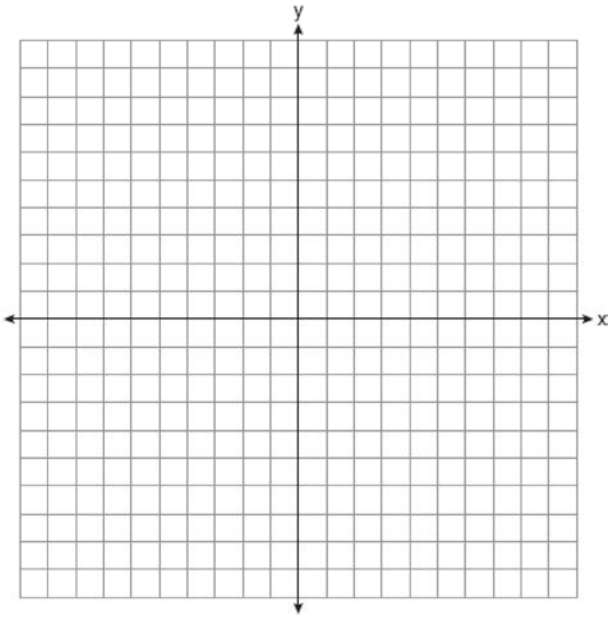

35 The coordinates of the vertices of parallelogram $SWAN$ are $S(2,-2)$, $W(-2,-4)$, $A(-4,6)$, and $N(0,8)$. State and label the coordinates of parallelogram $S''W''A''N''$, the image of $SWAN$ after the transformation $T_{4,-2} \circ D_{\frac{1}{2}}$. [The use of the set of axes below is optional.]

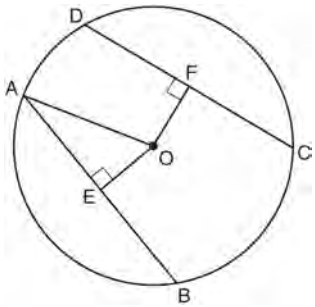

36 In circle O shown below, chords $\overline{AB}$ and $\overline{CD}$ and radius $\overline{OA}$ are drawn, such that $\overline{AB} \cong \overline{CD}$, $\overline{OE} \perp \overline{AB}$, $\overline{OF} \perp \overline{CD}$, $OF = 16$, $CF = y + 10$, and $CD = 4y - 20$.

Determine the length of $\overline{DF}$. Determine the length of $\overline{OA}$.

37 If $\triangle RST \sim \triangle ABC$, $m\angle A = x^2 - 8x$, $m\angle C = 4x - 5$, and $m\angle R = 5x + 30$, find $m\angle C$. [Only an algebraic solution can receive full credit.]

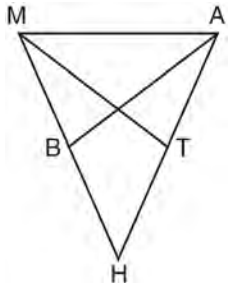

38 In the diagram of $\triangle MAH$ below, $\overline{MH} \cong \overline{AH}$ and medians $\overline{AB}$ and $\overline{MT}$ are drawn.
Prove: $\angle MBA \cong \angle ATM$

0813ge

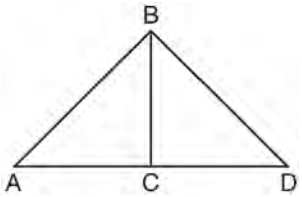

1 Given: ΔABD, $\overline{BC}$ is the perpendicular bisector of $\overline{AD}$

Which statement can *not* always be proven?
1) $\overline{AC} \cong \overline{DC}$
2) $\overline{BC} \cong \overline{CD}$
3) $\angle ACB \cong \angle DCB$
4) $\Delta ABC \cong \Delta DBC$

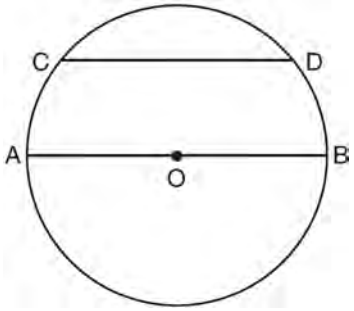

2 In the diagram of circle O below, chord $\overline{CD}$ is parallel to diameter $\overline{AOB}$ and $m\widehat{CD} = 110$.

What is $m\widehat{DB}$?
1) 35
2) 55
3) 70
4) 110

3 Given the statement: One is a prime number. What is the negation and the truth value of the negation?
1) One is not a prime number; true
2) One is not a prime number; false
3) One is a composite number; true
4) One is a composite number; false

4 Triangle ABC has the coordinates $A(1,2)$, $B(5,2)$, and $C(5,5)$. Triangle ABC is rotated 180° about the origin to form triangle $A'B'C'$. Triangle $A'B'C'$ is
1) acute
2) isosceles
3) obtuse
4) right

5 What is an equation of the circle with center $(-5,4)$ and a radius of 7?
1) $(x-5)^2 + (y+4)^2 = 14$
2) $(x-5)^2 + (y+4)^2 = 49$
3) $(x+5)^2 + (y-4)^2 = 14$
4) $(x+5)^2 + (y-4)^2 = 49$

6 In ΔABC, $\angle A \cong \angle B$ and $\angle C$ is an obtuse angle. Which statement is true?
1) $\overline{AC} \cong \overline{AB}$ and $\overline{BC}$ is the longest side.
2) $\overline{AC} \cong \overline{BC}$ and $\overline{AB}$ is the longest side.
3) $\overline{AC} \cong \overline{AB}$ and $\overline{BC}$ is the shortest side.
4) $\overline{AC} \cong \overline{BC}$ and $\overline{AB}$ is the shortest side.

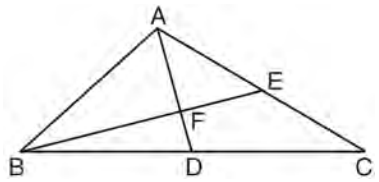

7 In the diagram of ΔABC below, medians $\overline{AD}$ and $\overline{BE}$ intersect at point F.

If $AF = 6$, what is the length of $\overline{FD}$?
1) 6
2) 2
3) 3
4) 9

8 In circle O, diameter $\overline{AB}$ intersects chord $\overline{CD}$ at E. If $CE = ED$, then $\angle CEA$ is which type of angle?
1) straight
2) obtuse
3) acute
4) right

9 If $\Delta ABC \cong \Delta JKL \cong \Delta RST$, then $\overline{BC}$ must be congruent to
1) $\overline{JL}$
2) $\overline{JK}$
3) $\overline{ST}$
4) $\overline{RS}$

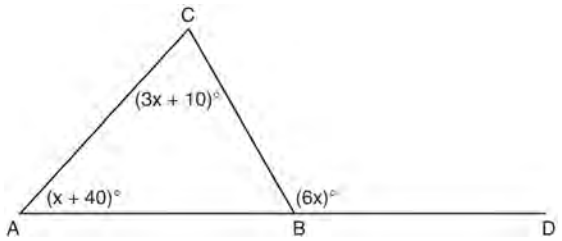

10 In the diagram of ΔABC below, $\overline{AB}$ is extended to point D.

If m$\angle CAB = x + 40$, m$\angle ACB = 3x + 10$, m$\angle CBD = 6x$, what is m$\angle CAB$?
1) 13
2) 25
3) 53
4) 65

11 The bases of a right triangular prism are ΔABC and ΔDEF. Angles A and D are right angles, $AB = 6$, $AC = 8$, and $AD = 12$. What is the length of edge $\overline{BE}$?
1) 10
2) 12
3) 14
4) 16

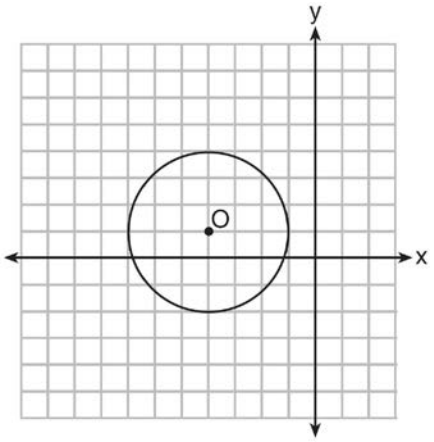

12 What is the equation of circle O shown in the diagram below?

1) $(x+4)^2 + (y-1)^2 = 3$
2) $(x-4)^2 + (y+1)^2 = 3$
3) $(x+4)^2 + (y-1)^2 = 9$
4) $(x-4)^2 + (y+1)^2 = 9$

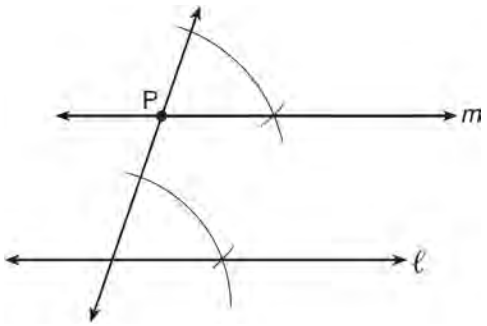

13 The diagram below shows the construction of line m, parallel to line ℓ, through point P.

Which theorem was used to justify this construction?
1) If two lines are cut by a transversal and the alternate interior angles are congruent, the lines are parallel.
2) If two lines are cut by a transversal and the interior angles on the same side are supplementary, the lines are parallel.
3) If two lines are perpendicular to the same line, they are parallel.
4) If two lines are cut by a transversal and the corresponding angles are congruent, they are parallel.

14 The lateral area of a right circular cone is equal to 120π cm^2. If the base of the cone has a diameter of 24 cm, what is the length of the slant height, in centimeters?
1) 2.5
2) 5
3) 10
4) 15.7

15 A student wrote the following equations:

$$3y + 6 = 2x$$

$$2y - 3x = 6$$

The lines represented by these equations are
1) parallel
2) the same line
3) perpendicular
4) intersecting, but *not* perpendicular

16 In a coordinate plane, the locus of points 5 units from the x-axis is the
1) lines $x = 5$ and $x = -5$
2) lines $y = 5$ and $y = -5$
3) line $x = 5$, only
4) line $y = 5$, only

17 The sides of a triangle are 8, 12, and 15. The longest side of a similar triangle is 18. What is the ratio of the perimeter of the smaller triangle to the perimeter of the larger triangle?
1) 2:3
2) 4:9
3) 5:6
4) 25:36

18 Lines m and n are in plane $\mathcal{A}$. What is the converse of the statement "If lines m and n are parallel, then lines m and n do not intersect"?
1) If lines m and n are not parallel, then lines m and n intersect.
2) If lines m and n are not parallel, then lines m and n do not intersect
3) If lines m and n intersect, then lines m and n are not parallel.
4) If lines m and n do not intersect, then lines m and n are parallel.

19 When the system of equations $y + 2 = (x - 4)^2$ and $2x + y - 6 = 0$ is solved graphically, the solution is
1) $(-4, -2)$ and $(-2, 2)$
2) $(4, -2)$ and $(2, 2)$
3) $(-4, 2)$ and $(-6, 6)$
4) $(4, 2)$ and $(6, 6)$

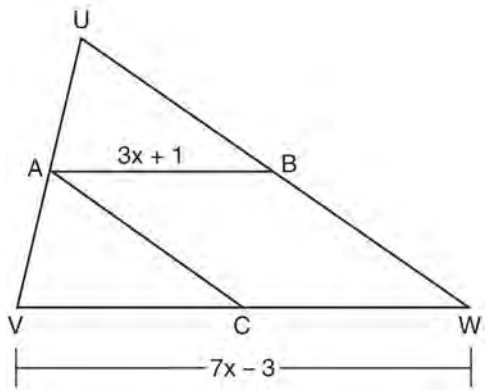

20 In the diagram of ΔUVW below, A is the midpoint of $\overline{UV}$, B is the midpoint of $\overline{UW}$, C is the midpoint of $\overline{VW}$, and $\overline{AB}$ and $\overline{AC}$ are drawn.

If $\overline{VW} = 7x - 3$ and $AB = 3x + 1$, what is the length of $\overline{VC}$?
1) 5
2) 13
3) 16
4) 32

21 Two prisms have equal heights and equal volumes. The base of one is a pentagon and the base of the other is a square. If the area of the pentagonal base is 36 square inches, how many inches are in the length of each side of the square base?
1) 6
2) 9
3) 24
4) 36

22 What is the difference between the sum of the measures of the interior angles of a regular pentagon and the sum of the measures of the exterior angles of a regular pentagon?
1) 36
2) 72
3) 108
4) 180

23 If line ℓ is perpendicular to distinct planes $\mathcal{P}$ and Q, then planes $\mathcal{P}$ and Q

1) are parallel
2) contain line ℓ
3) are perpendicular
4) intersect, but are *not* perpendicular

24 Which graph represents a circle whose equation is $x^2 + (y - 2)^2 = 4$?

1) 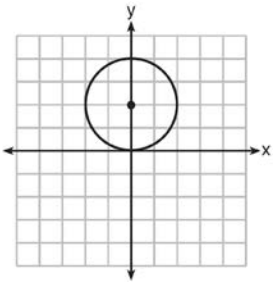

2) 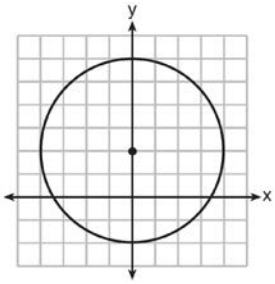

3) 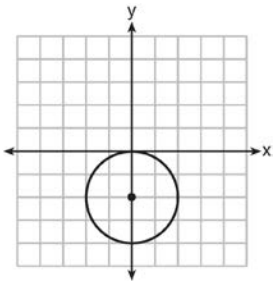

4) 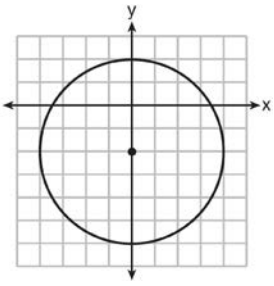

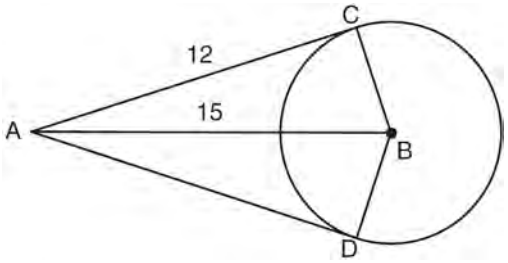

25 In the diagram below, $\overline{AC}$ and $\overline{AD}$ are tangent to circle B at points C and D, respectively, and $\overline{BC}$, $\overline{BD}$, and $\overline{BA}$ are drawn.

If $AC = 12$ and $AB = 15$, what is the length of $\overline{BD}$?

1) 5.5
2) 9
3) 12
4) 18

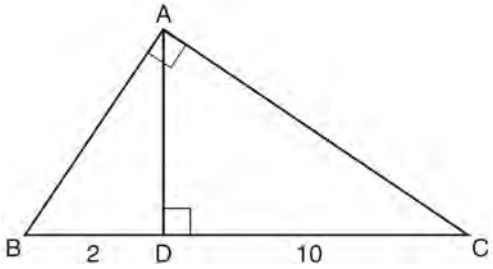

26 Triangle ABC shown below is a right triangle with altitude $\overline{AD}$ drawn to the hypotenuse $\overline{BC}$.

If $BD = 2$ and $DC = 10$, what is the length of $\overline{AB}$?

1) $2\sqrt{2}$
2) $2\sqrt{5}$
3) $2\sqrt{6}$
4) $2\sqrt{30}$

27 Triangle ABC has vertices $A(0,0)$, $B(6,8)$, and $C(8,4)$. Which equation represents the perpendicular bisector of $\overline{BC}$?

1) $y = 2x - 6$
2) $y = -2x + 4$
3) $y = \frac{1}{2}x + \frac{5}{2}$
4) $y = -\frac{1}{2}x + \frac{19}{2}$

28 Chords $\overline{AB}$ and $\overline{CD}$ intersect at point E in a circle with center at O. If $AE = 8$, $AB = 20$, and $DE = 16$, what is the length of $\overline{CE}$?
1) 6
2) 9
3) 10
4) 12

29 Triangle ABC has vertices $A(6,6)$, $B(9,0)$, and $C(3,-3)$. State and label the coordinates of $\Delta A'B'C'$, the image of ΔABC after a dilation of $D_{\frac{1}{3}}$.

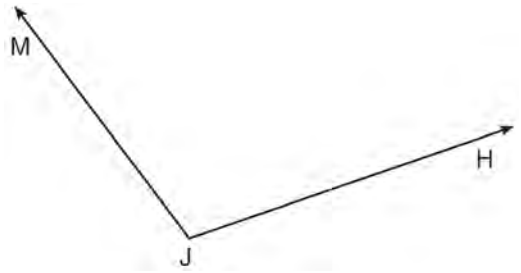

30 Using a compass and straightedge, construct the bisector of $\angle MJH$. [Leave all construction marks.]

31 Find, in simplest radical form, the length of the line segment with endpoints whose coordinates are $(-1,4)$ and $(3,-2)$.

32 In ΔABC, the measure of angle A is fifteen less than twice the measure of angle B. The measure of angle C equals the sum of the measures of angle A and angle B. Determine the measure of angle B.

33 A circle has the equation $(x-3)^2 + (y+4)^2 = 10$. Find the coordinates of the center of the circle and the length of the circle's radius.

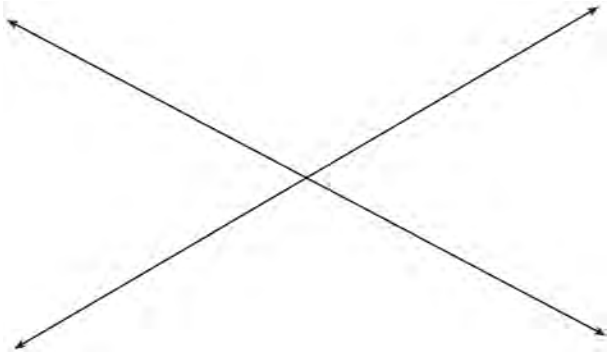

34 Two intersecting lines are shown in the diagram below. Sketch the locus of points that are equidistant from the two lines. Sketch the locus of points that are a given distance, d, from the point of intersection of the given lines. State the number of points that satisfy both conditions.

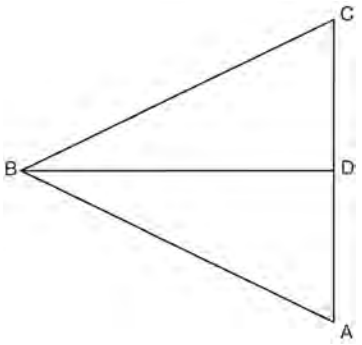

35 Given: ΔABC, $\overline{BD}$ bisects $\angle ABC$, $\overline{BD} \perp \overline{AC}$
Prove: $\overline{AB} \cong \overline{CB}$

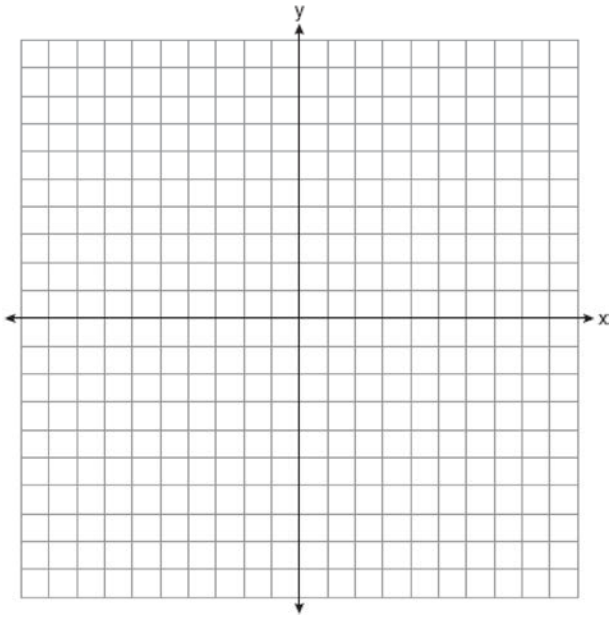

36 Quadrilateral *MATH* has coordinates $M(-6,-3)$, $A(-1,-3)$, $T(-2,-1)$, and $H(-4,-1)$. The image of quadrilateral *MATH* after the composition $r_{x\text{-axis}} \circ T_{7,5}$ is quadrilateral $M''A''T''H''$. State and label the coordinates of $M''A''T''H''$. [The use of the set of axes below is optional.]

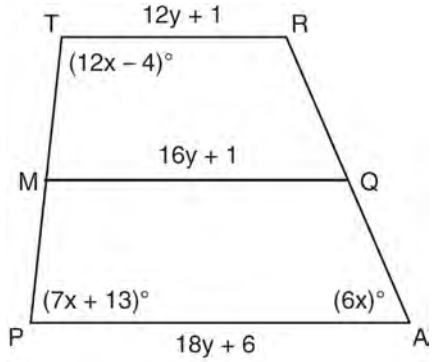

37 Trapezoid *TRAP*, with median $\overline{MQ}$, is shown in the diagram below. Solve algebraically for x and y.

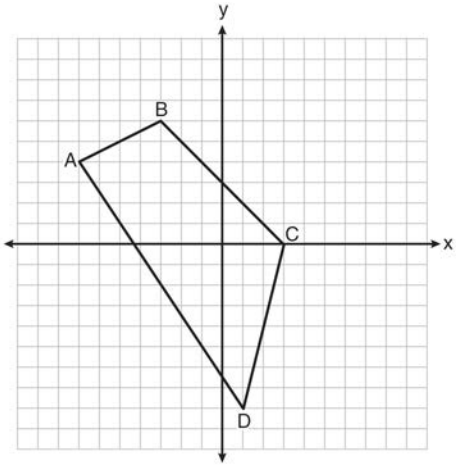

38 Quadrilateral *ABCD* with vertices $A(-7,4)$, $B(-3,6)$, $C(3,0)$, and $D(1,-8)$ is graphed on the set of axes below. Quadrilateral *MNPQ* is formed by joining *M*, *N*, *P*, and *Q*, the midpoints of $\overline{AB}$, $\overline{BC}$, $\overline{CD}$, and $\overline{AD}$, respectively. Prove that quadrilateral *MNPQ* is a parallelogram. Prove that quadrilateral *MNPQ* is *not* a rhombus.

0114ge

1 The midpoint of $\overline{AB}$ is $M(4, 2)$. If the coordinates of A are $(6, -4)$, what are the coordinates of B?
1) $(1, -3)$
2) $(2, 8)$
3) $(5, -1)$
4) $(14, 0)$

2 Which diagram shows the construction of a 45° angle?

1) 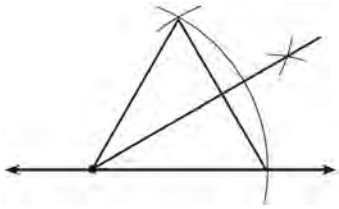

2) 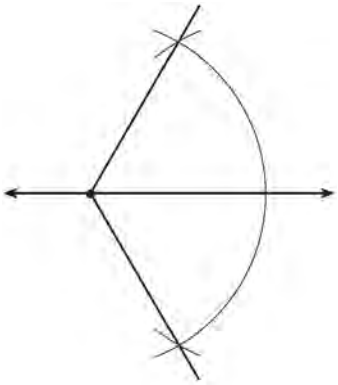

3) 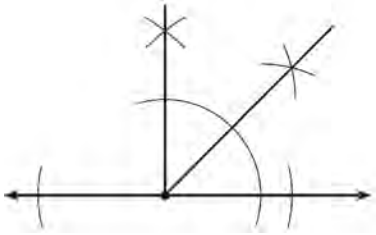

4) 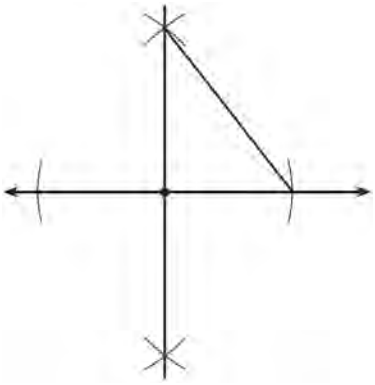

3 What are the coordinates of the center and the length of the radius of the circle whose equation is $(x + 1)^2 + (y - 5)^2 = 16$?
1) $(1, -5)$ and 16
2) $(-1, 5)$ and 16
3) $(1, -5)$ and 4
4) $(-1, 5)$ and 4

4 If distinct planes $\mathcal{R}$ and $\mathcal{S}$ are both perpendicular to line ℓ, which statement must always be true?
1) Plane $\mathcal{R}$ is parallel to plane $\mathcal{S}$.
2) Plane $\mathcal{R}$ is perpendicular to plane $\mathcal{S}$.
3) Planes $\mathcal{R}$ and $\mathcal{S}$ and line ℓ are all parallel.
4) The intersection of planes $\mathcal{R}$ and $\mathcal{S}$ is perpendicular to line ℓ.

5 If ΔABC and its image, $\Delta A'B'C'$, are graphed on a set of axes, $\Delta ABC \cong \Delta A'B'C'$ under each transformation *except*
1) D_2
2) $R_{90°}$
3) $r_{y = x}$
4) $T_{(-2, 3)}$

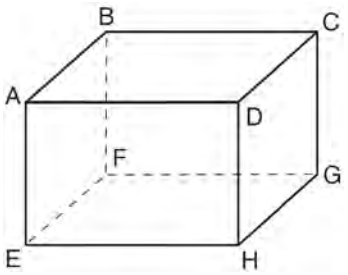

6 A rectangular right prism is shown in the diagram below.

Which pair of edges are *not* coplanar?
1) $\overline{BF}$ and $\overline{CG}$
2) $\overline{BF}$ and $\overline{DH}$
3) $\overline{EF}$ and $\overline{CD}$
4) $\overline{EF}$ and $\overline{BC}$

7 How many points in the coordinate plane are 3 units from the origin and also equidistant from both the x-axis and the y-axis?
1) 1
2) 2
3) 8
4) 4

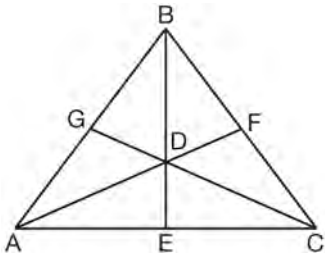

8 As shown below, the medians of ΔABC intersect at D.

If the length of $\overline{BE}$ is 12, what is the length of $\overline{BD}$?
1) 8
2) 9
3) 3
4) 4

9 The solution of the system of equations $y = x^2 - 2$ and $y = x$ is
1) $(1, 1)$ and $(-2, -2)$
2) $(2, 2)$ and $(-1, -1)$
3) $(1, 1)$ and $(2, 2)$
4) $(-2, -2)$ and $(-1, -1)$

10 Line ℓ passes through the point $(5, 3)$ and is parallel to line k whose equation is $5x + y = 6$. An equation of line ℓ is
1) $y = \frac{1}{5}x + 2$
2) $y = -5x + 28$
3) $y = \frac{1}{5}x - 2$
4) $y = -5x - 28$

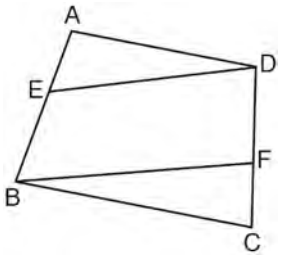

11 In the diagram below of quadrilateral $ABCD$, E and F are points on $\overline{AB}$ and $\overline{CD}$, respectively, $\overline{BE} \cong \overline{DF}$, and $\overline{AE} \cong \overline{CF}$.

Which conclusion can be proven?
1) $\overline{ED} \cong \overline{FB}$
2) $\overline{AB} \cong \overline{CD}$
3) $\angle A \cong \angle C$
4) $\angle AED \cong \angle CFB$

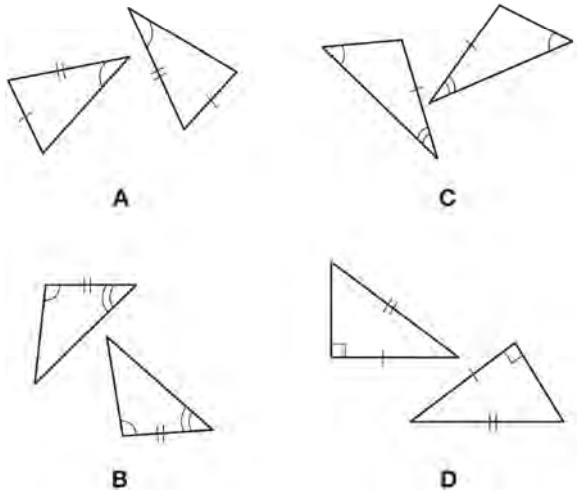

12 In the diagram below, four pairs of triangles are shown. Congruent corresponding parts are labeled in each pair.

Using only the information given in the diagrams, which pair of triangles can *not* be proven congruent?
1) *A*
2) *B*
3) *C*
4) *D*

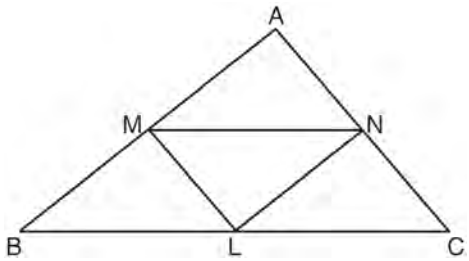

13 In ΔABC shown below, L is the midpoint of $\overline{BC}$, M is the midpoint of $\overline{AB}$, and N is the midpoint of $\overline{AC}$.

If $MN = 8$, $ML = 5$, and $NL = 6$, the perimeter of trapezoid $BMNC$ is
1) 35
2) 31
3) 28
4) 26

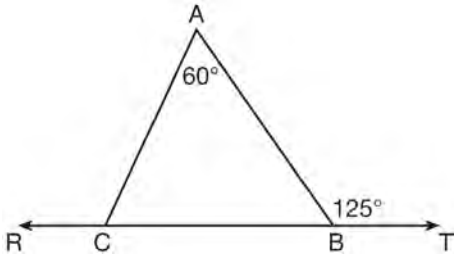

14 In the diagram below, $\overleftrightarrow{RCBT}$ and ΔABC are shown with $m\angle A = 60$ and $m\angle ABT = 125$.

What is $m\angle ACR$?
1) 125
2) 115
3) 65
4) 55

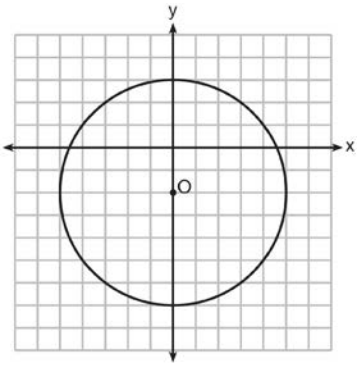

15 Which equation represents circle O shown in the graph below?

1) $x^2 + (y - 2)^2 = 10$
2) $x^2 + (y + 2)^2 = 10$
3) $x^2 + (y - 2)^2 = 25$
4) $x^2 + (y + 2)^2 = 25$

16 For which measures of the sides of ΔABC is angle B the largest angle of the triangle?
1) $AB = 2$, $BC = 6$, $AC = 7$
2) $AB = 6$, $BC = 12$, $AC = 8$
3) $AB = 16$, $BC = 9$, $AC = 10$
4) $AB = 18$, $BC = 14$, $AC = 5$

17 What is the measure of the largest exterior angle that any regular polygon can have?
1) 60º
2) 90º
3) 120º
4) 360º

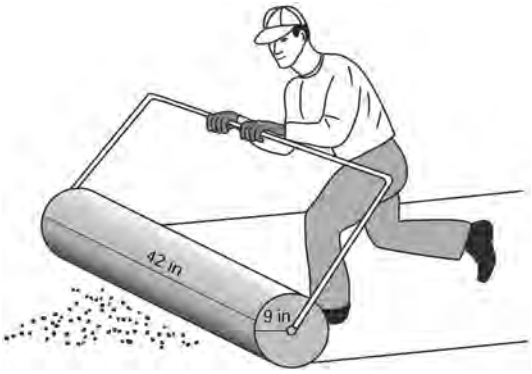

18 As shown in the diagram below, a landscaper uses a cylindrical lawn roller on a lawn. The roller has a radius of 9 inches and a width of 42 inches.

To the *nearest square inch*, the area the roller covers in one complete rotation is
1) 2,374
2) 2,375
3) 10,682
4) 10,688

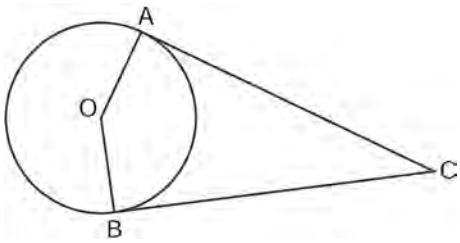

19 In the diagram below, $\overline{AC}$ and $\overline{BC}$ are tangent to circle O at A and B, respectively, from external point C.

If m$\angle ACB$ = 38, what is m$\angle AOB$?
1) 71
2) 104
3) 142
4) 161

20 What is the perimeter of a square whose diagonal is $3\sqrt{2}$?
1) 18
2) 12
3) 9
4) 6

21 The coordinates of point P are $(7, 1)$. What are the coordinates of the image of P after $R_{90°}$ about the origin?
1) $(1, 7)$
2) $(-7, -1)$
3) $(1, -7)$
4) $(-1, 7)$

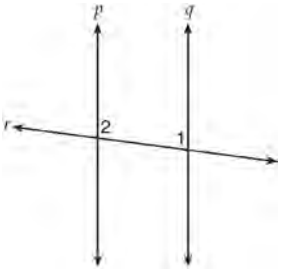

22 Lines p and q are intersected by line r, as shown below.

If m$\angle 1 = 7x - 36$ and m$\angle 2 = 5x + 12$, for which value of x would $p \parallel q$?
1) 17
2) 24
3) 83
4) 97

23 What is the equation of the circle with its center at $(-1, 2)$ and that passes through the point $(1, 2)$?
1) $(x+1)^2 + (y-2)^2 = 4$
2) $(x-1)^2 + (y+2)^2 = 4$
3) $(x+1)^2 + (y-2)^2 = 2$
4) $(x-1)^2 + (y+2)^2 = 2$

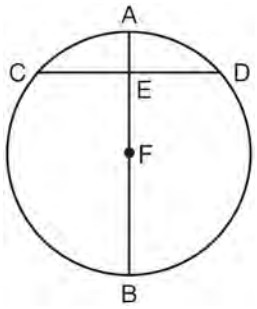

24 In the diagram below, diameter $\overline{AB}$ bisects chord $\overline{CD}$ at point E in circle F.

If $AE = 2$ and $FB = 17$, then the length of $\overline{CE}$ is
1) 7
2) 8
3) 15
4) 16

25 Which quadrilateral does *not* always have congruent diagonals?
1) isosceles trapezoid
2) rectangle
3) rhombus
4) square

26 A circle with the equation $(x + 6)^2 + (y - 7)^2 = 64$ does *not* include points in Quadrant
1) I
2) II
3) III
4) IV

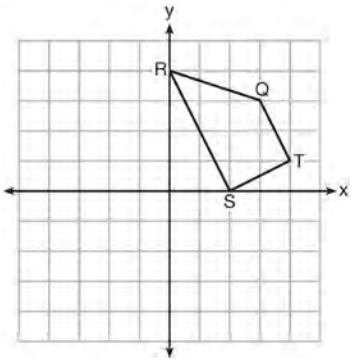

27 Trapezoid $QRST$ is graphed on the set of axes below.

Under which transformation will there be *no* invariant points?
1) $r_{y=0}$
2) $r_{x=0}$
3) $r_{(0,0)}$
4) $r_{y=x}$

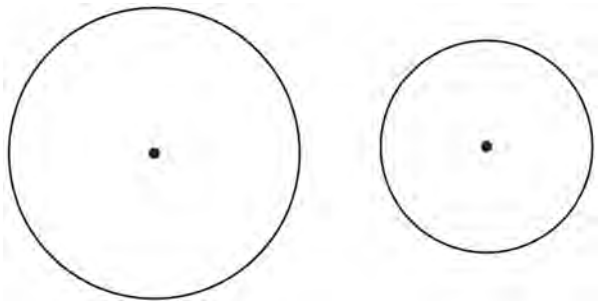

28 How many common tangent lines can be drawn to the circles shown below?

1) 1
2) 2
3) 3
4) 4

29 The diameter of a sphere is 5 inches. Determine and state the surface area of the sphere, to the *nearest hundredth of a square inch*.

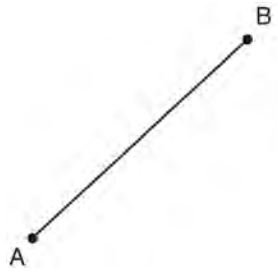

30 Using a compass and straightedge, construct the perpendicular bisector of $\overline{AB}$. [Leave all construction marks.]

31 The endpoints of $\overline{AB}$ are $A(3,-4)$ and $B(7,2)$. Determine and state the length of $\overline{AB}$ in simplest radical form.

32 A right prism has a square base with an area of 12 square meters. The volume of the prism is 84 cubic meters. Determine and state the height of the prism, in meters.

33 State whether the lines represented by the equations $y = \frac{1}{2}x - 1$ and $y + 4 = -\frac{1}{2}(x - 2)$ are parallel, perpendicular, or neither. Explain your answer.

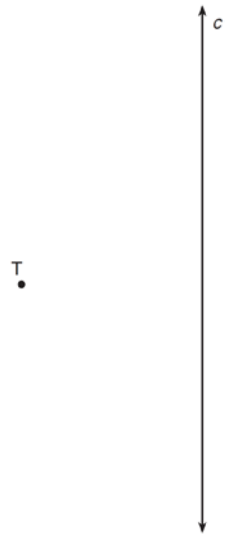

34 A tree, T, is 6 meters from a row of corn, c, as represented in the diagram below. A farmer wants to place a scarecrow 2 meters from the row of corn and also 5 meters from the tree. Sketch both loci. Indicate, with an **X**, all possible locations for the scarecrow.

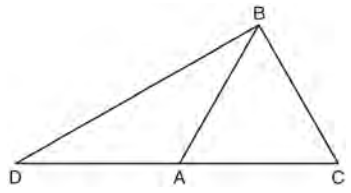

35 In the diagram of ΔBCD shown below, $\overline{BA}$ is drawn from vertex B to point A on $\overline{DC}$, such that $\overline{BC} \cong \overline{BA}$.

In ΔDAB, $m\angle D = x$, $m\angle DAB = 5x - 30$, and $m\angle DBA = 3x - 60$. In ΔABC, $AB = 6y - 8$ and $BC = 4y - 2$. [Only algebraic solutions can receive full credit.] Find $m\angle D$. Find $m\angle BAC$. Find the length of $\overline{BC}$. Find the length of $\overline{DC}$.

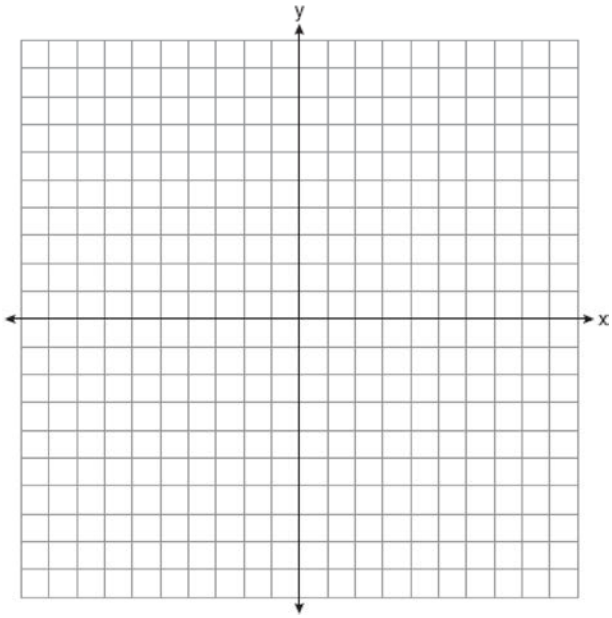

36 The coordinates of the vertices of ΔABC are $A(-6,5)$, $B(-4,8)$, and $C(1,6)$. State and label the coordinates of the vertices of $\Delta A''B''C''$, the image of ΔABC after the composition of transformations $T_{(4,-5)} \circ r_{y\text{-axis}}$. [The use of the set of axes below is optional.]

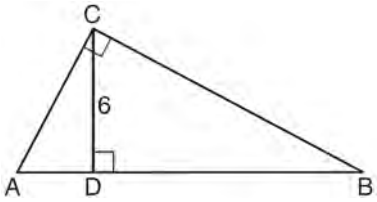

37 In right triangle ABC below, $\overline{CD}$ is the altitude to hypotenuse $\overline{AB}$. If $CD = 6$ and the ratio of AD to AB is 1:5, determine and state the length of $\overline{BD}$. [Only an algebraic solution can receive full credit.]

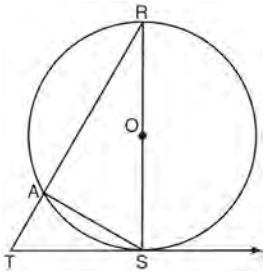

38 In the diagram of circle O below, diameter $\overline{RS}$, chord $\overline{AS}$, tangent $\overrightarrow{TS}$, and secant $\overline{TAR}$ are drawn.

Complete the following proof to show $(RS)^2 = RA \cdot RT$

Statements	Reasons
1. circle O, diameter $\overline{RS}$, chord $\overline{AS}$, tangent $\overrightarrow{TS}$, and secant $\overline{TAR}$	1. Given
2. $\overline{RS} \perp \overrightarrow{TS}$	2. _____
3. $\angle RST$ is a right angle	3. $\perp$ lines form right angles
4. $\angle RAS$ is a right angle	4. _____
5. $\angle RST \cong \angle RAS$	5. _____
6. $\angle R \cong \angle R$	6. Reflexive property
7. $\triangle RST \sim \triangle RAS$	7. _____
8. $\frac{RS}{RA} = \frac{RT}{RS}$	8. _____
9. $(RS)^2 = RA \cdot RT$	9. _____

0614ge

1 Plane $\mathcal{P}$ is parallel to plane Q. If plane $\mathcal{P}$ is perpendicular to line ℓ, then plane Q
1) contains line ℓ
2) is parallel to line ℓ
3) is perpendicular to line ℓ
4) intersects, but is not perpendicular to line ℓ

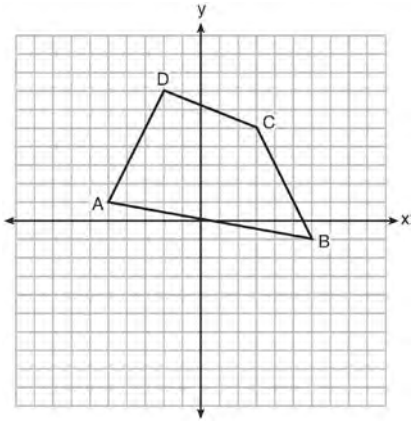

2 In the diagram below, quadrilateral $ABCD$ has vertices $A(-5,1)$, $B(6,-1)$, $C(3,5)$, and $D(-2,7)$.

What are the coordinates of the midpoint of diagonal $\overline{AC}$?
1) $(-1,3)$
2) $(1,3)$
3) $(1,4)$
4) $(2,3)$

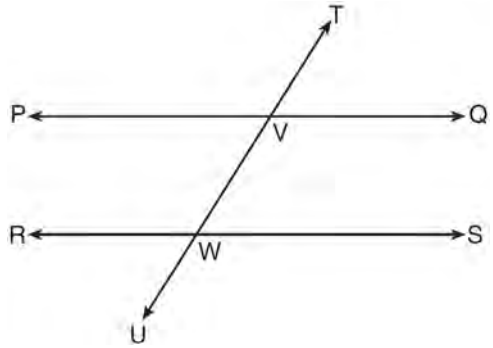

3 In the diagram below, transversal $\overleftrightarrow{TU}$ intersects $\overleftrightarrow{PQ}$ and $\overleftrightarrow{RS}$ at V and W, respectively.

If $m\angle TVQ = 5x - 22$ and $m\angle VWS = 3x + 10$, for which value of x is $\overleftrightarrow{PQ} \parallel \overleftrightarrow{RS}$?
1) 6
2) 16
3) 24
4) 28

4 The measures of the angles of a triangle are in the ratio $2:3:4$. In degrees, the measure of the *largest* angle of the triangle is
1) 20
2) 40
3) 80
4) 100

5 The diameter of the base of a right circular cylinder is 6 cm and its height is 15 cm. In square centimeters, the lateral area of the cylinder is
1) 180π
2) 135π
3) 90π
4) 45π

6 When the system of equations $y + 2x = x^2$ and $y = x$ is graphed on a set of axes, what is the total number of points of intersection?
1) 1
2) 2
3) 3
4) 0

7 The vertex angle of an isosceles triangle measures 15 degrees more than one of its base angles. How many degrees are there in a base angle of the triangle?
1) 50
2) 55
3) 65
4) 70

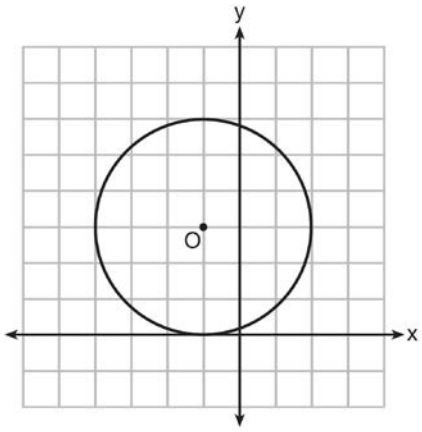

8 Circle O is graphed on the set of axes below. Which equation represents circle O?

1) $(x+1)^2+(y-3)^2=9$
2) $(x-1)^2+(y+3)^2=9$
3) $(x+1)^2+(y-3)^2=6$
4) $(x-1)^2+(y+3)^2=6$

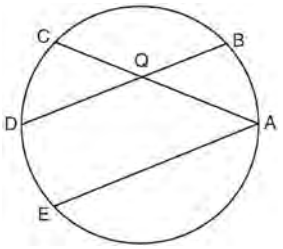

9 In the diagram of the circle shown below, chords $\overline{AC}$ and $\overline{BD}$ intersect at Q, and chords $\overline{AE}$ and $\overline{BD}$ are parallel.

Which statement must always be true?
1) $\overset{\frown}{AB} \cong \overset{\frown}{CD}$
2) $\overset{\frown}{DE} \cong \overset{\frown}{CD}$
3) $\overset{\frown}{AB} \cong \overset{\frown}{DE}$
4) $\overset{\frown}{BD} \cong \overset{\frown}{AE}$

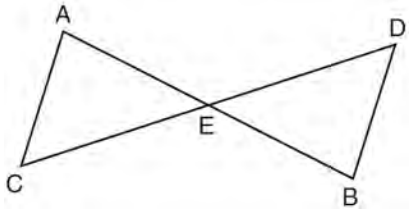

10 In the diagram below, $\Delta AEC \cong \Delta BED$.

Which statement is *not* always true?
1) $\overline{AC} \cong \overline{BD}$
2) $\overline{CE} \cong \overline{DE}$
3) $\angle EAC \cong \angle EBD$
4) $\angle ACE \cong \angle DBE$

11 What is the length of $\overline{RS}$ with $R(-2,3)$ and $S(4,5)$?
1) $2\sqrt{2}$
2) 40
3) $2\sqrt{10}$
4) $2\sqrt{17}$

12 What are the truth values of the statement "Two is prime" and its negation?
1) The statement is false and its negation is true.
2) The statement is false and its negation is false.
3) The statement is true and its negation is true.
4) The statement is true and its negation is false.

13 A regular polygon has an exterior angle that measures 45°. How many sides does the polygon have?
1) 10
2) 8
3) 6
4) 4

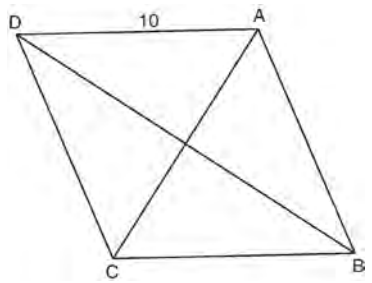

14 In rhombus $ABCD$, with diagonals $\overline{AC}$ and $\overline{DB}$, $AD = 10$.

If the length of diagonal $\overline{AC}$ is 12, what is the length of $\overline{DB}$?
1) 8
2) 16
3) $\sqrt{44}$
4) $\sqrt{136}$

15 If the surface area of a sphere is 144π square centimeters, what is the length of the diameter of the sphere, in centimeters?
1) 36
2) 18
3) 12
4) 6

16 Which numbers could represent the lengths of the sides of a triangle?
1) 5, 9, 14
2) 7, 7, 15
3) 1, 2, 4
4) 3, 6, 8

17 The equation of a line is $3y + 2x = 12$. What is the slope of the line perpendicular to the given line?
1) $\frac{2}{3}$
2) $\frac{3}{2}$
3) $-\frac{2}{3}$
4) $-\frac{3}{2}$

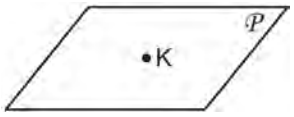

18 In the diagram below, point K is in plane $\mathcal{P}$.

How many lines can be drawn through K, perpendicular to plane $\mathcal{P}$?
1) 1
2) 2
3) 0
4) an infinite number

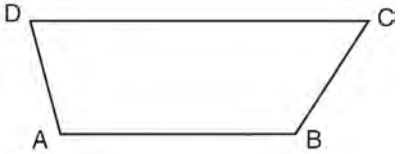

19 In the diagram below, $\overline{AB}$ and $\overline{CD}$ are bases of trapezoid $ABCD$.

(Not drawn to scale)

If $m\angle B = 123$ and $m\angle D = 75$, what is $m\angle C$?
1) 57
2) 75
3) 105
4) 123

20 What is the equation of a line passing through the point $(4, -1)$ and parallel to the line whose equation is $2y - x = 8$?

1) $y = \frac{1}{2}x - 3$
2) $y = \frac{1}{2}x - 1$
3) $y = -2x + 7$
4) $y = -2x + 2$

21 The image of rhombus $VWXY$ preserves which properties under the transformation $T_{2,-3}$?

1) parallelism, only
2) orientation, only
3) both parallelism and orientation
4) neither parallelism nor orientation

22 The equation of a circle is $(x-3)^2 + y^2 = 8$. The coordinates of its center and the length of its radius are

1) $(-3, 0)$ and 4
2) $(3, 0)$ and 4
3) $(-3, 0)$ and $2\sqrt{2}$
4) $(3, 0)$ and $2\sqrt{2}$

23 Which statement has the same truth value as the statement "If a quadrilateral is a square, then it is a rectangle"?

1) If a quadrilateral is a rectangle, then it is a square.
2) If a quadrilateral is a rectangle, then it is not a square.
3) If a quadrilateral is not a square, then it is not a rectangle.
4) If a quadrilateral is not a rectangle, then it is not a square.

24 The three medians of a triangle intersect at a point. Which measurements could represent the segments of one of the medians?

1) 2 and 3
2) 3 and 4.5
3) 3 and 6
4) 3 and 9

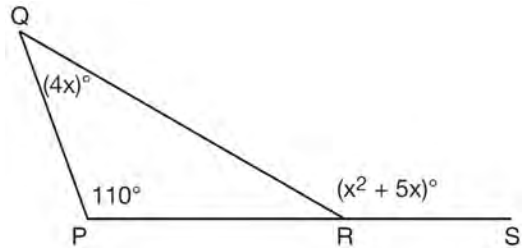

25 In the diagram of ΔPQR shown below, $\overline{PR}$ is extended to S, $m\angle P = 110$, $m\angle Q = 4x$, and $m\angle QRS = x^2 + 5x$.

What is $m\angle Q$?

1) 44
2) 40
3) 11
4) 10

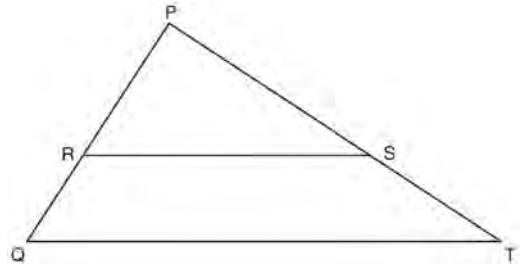

26 Triangle PQT with $\overline{RS} \parallel \overline{QT}$ is shown below.

If $PR = 12$, $RQ = 8$, and $PS = 21$, what is the length of $\overline{PT}$?

1) 14
2) 17
3) 35
4) 38

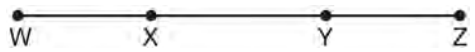

27 In the diagram of $\overline{WXYZ}$ below, $\overline{WY} \cong \overline{XZ}$.

Which reasons can be used to prove $\overline{WX} \cong \overline{YZ}$?

1) reflexive property and addition postulate
2) reflexive property and subtraction postulate
3) transitive property and addition postulate
4) transitive property and subtraction postulate

28 The coordinates of the endpoints of the diameter of a circle are $(2, 0)$ and $(2, -8)$. What is the equation of the circle?

1) $(x-2)^2 + (y+4)^2 = 16$
2) $(x+2)^2 + (y-4)^2 = 16$
3) $(x-2)^2 + (y+4)^2 = 8$
4) $(x+2)^2 + (y-4)^2 = 8$

29 The coordinates of the endpoints of $\overline{BC}$ are $B(5, 1)$ and $C(-3, -2)$. Under the transformation R_{90}, the image of $\overline{BC}$ is $\overline{B'C'}$. State the coordinates of points B' and C'.

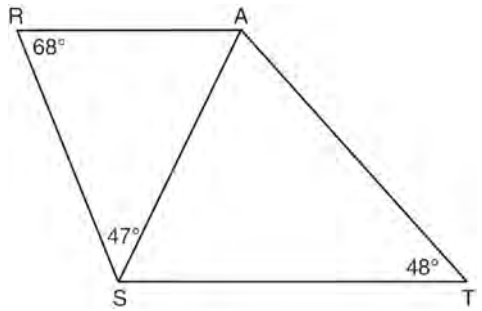

30 As shown in the diagram below, $\overline{AS}$ is a diagonal of trapezoid $STAR$, $\overline{RA} \parallel \overline{ST}$, $m\angle ATS = 48$, $m\angle RSA = 47$, and $m\angle ARS = 68$.

Determine and state the longest side of ΔSAT.

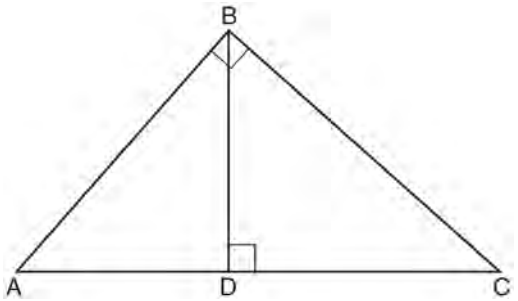

31 In right triangle ABC shown below, altitude $\overline{BD}$ is drawn to hypotenuse $\overline{AC}$.

If $AD = 8$ and $DC = 10$, determine and state the length of $\overline{AB}$.

32 Two prisms with equal altitudes have equal volumes. The base of one prism is a square with a side length of 5 inches. The base of the second prism is a rectangle with a side length of 10 inches. Determine and state, in inches, the measure of the width of the rectangle.

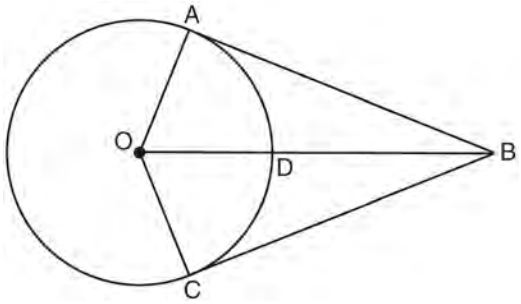

33 As shown in the diagram below, $\overline{BO}$ and tangents $\overline{BA}$ and $\overline{BC}$ are drawn from external point B to circle O. Radii $\overline{OA}$ and $\overline{OC}$ are drawn.

If $OA = 7$ and $DB = 18$, determine and state the length of $\overline{AB}$.

34 Triangle RST is similar to ΔXYZ with $RS = 3$ inches and $XY = 2$ inches. If the area of ΔRST is 27 square inches, determine and state the area of ΔXYZ, in square inches.

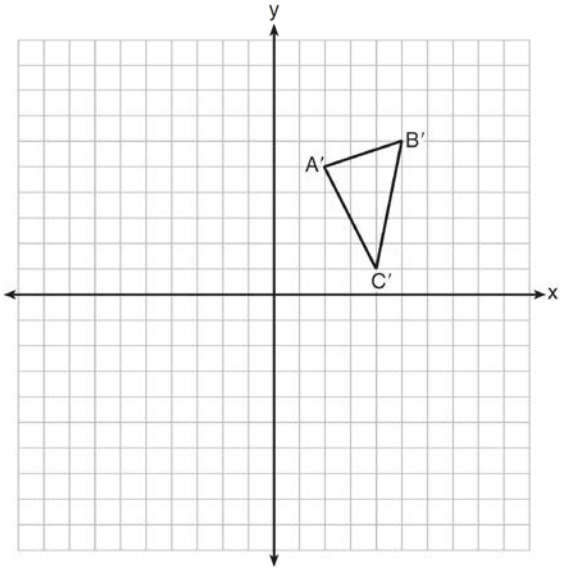

35 The graph below shows $\Delta A'B'C'$, the image of ΔABC after it was reflected over the y-axis. Graph and label ΔABC, the pre-image of $\Delta A'B'C'$. Graph and label $\Delta A''B''C''$, the image of $\Delta A'B'C'$ after it is reflected through the origin. State a single transformation that will map ΔABC onto $\Delta A''B''C''$.

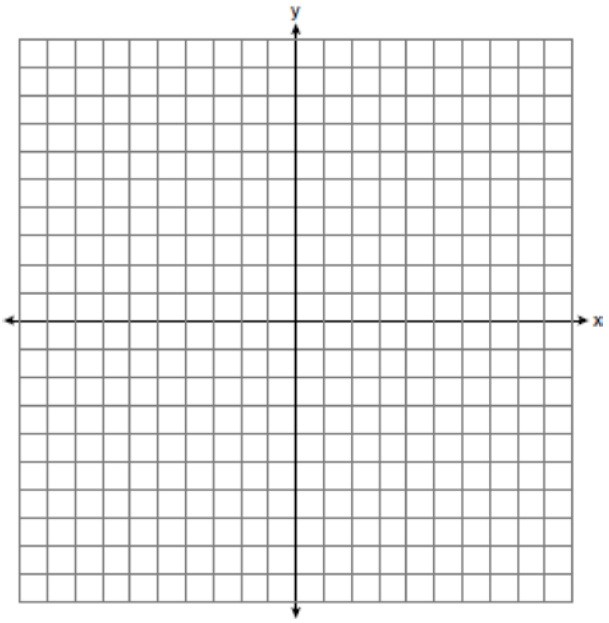

36 On the set of axes below, sketch the locus of points 2 units from the x-axis and sketch the locus of points 6 units from the point $(0,4)$. Label with an **X** all points that satisfy both conditions.

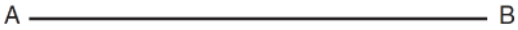

37 Using a compass and straightedge, construct an equilateral triangle with $\overline{AB}$ as a side. Using this triangle, construct a 30° angle with its vertex at A. [Leave all construction marks.]

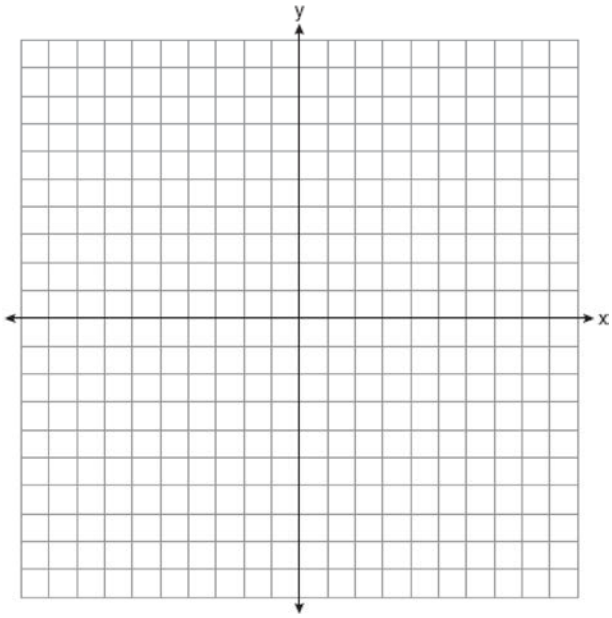

38 The vertices of quadrilateral $JKLM$ have coordinates $J(-3,1)$, $K(1,-5)$, $L(7,-2)$, and $M(3,4)$. Prove that $JKLM$ is a parallelogram. Prove that $JKLM$ is *not* a rhombus. [The use of the set of axes below is optional.]

0814ge

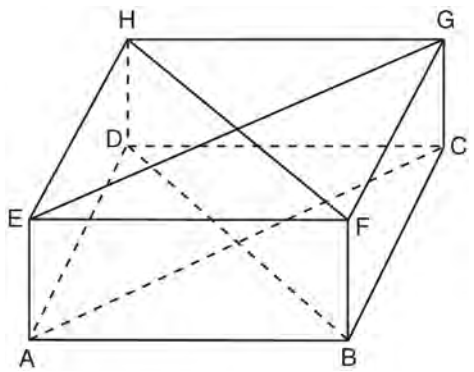

1 A rectangular prism is shown in the diagram below.

Which pair of line segments would always be both congruent and parallel?

1) $\overline{AC}$ and $\overline{FB}$
2) $\overline{FB}$ and $\overline{DB}$
3) $\overline{HF}$ and $\overline{AC}$
4) $\overline{DB}$ and $\overline{HF}$

2 In parallelogram $QRST$, diagonal $\overline{QS}$ is drawn. Which statement must always be true?

1) ΔQRS is an isosceles triangle.
2) ΔSTQ is an acute triangle.
3) $\Delta STQ \cong \Delta QRS$
4) $\overline{QS} \cong \overline{QT}$

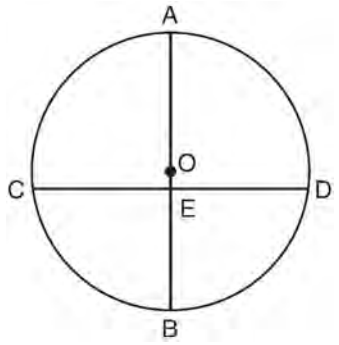

3 In the diagram below of circle O, diameter $\overline{AB}$ and chord $\overline{CD}$ intersect at E.

If $\overline{AB} \perp \overline{CD}$, which statement is always true?

1) $\overset{\frown}{AC} \cong \overset{\frown}{BD}$
2) $\overset{\frown}{BD} \cong \overset{\frown}{DA}$
3) $\overset{\frown}{AD} \cong \overset{\frown}{BC}$
4) $\overset{\frown}{CB} \cong \overset{\frown}{BD}$

4 What is an equation of the line that passes through $(-9, 12)$ and is perpendicular to the line whose equation is $y = \frac{1}{3}x + 6$?

1) $y = \frac{1}{3}x + 15$
2) $y = -3x - 15$
3) $y = \frac{1}{3}x - 13$
4) $y = -3x + 27$

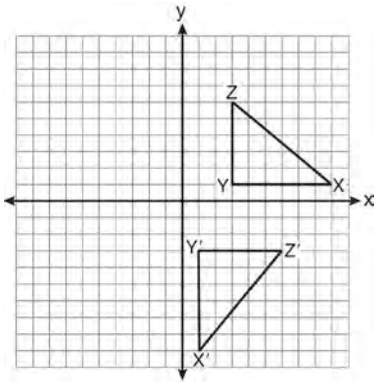

5 In the diagram below, under which transformation is $\Delta X'Y'Z'$ the image of ΔXYZ?

1) dilation
2) reflection
3) rotation
4) translation

6 What is the solution of the system of equations $y - x = 5$ and $y = x^2 + 5$?
1) $(0, 5)$ and $(1, 6)$
2) $(0, 5)$ and $(-1, 6)$
3) $(2, 9)$ and $(-1, 4)$
4) $(-2, 9)$ and $(-1, 4)$

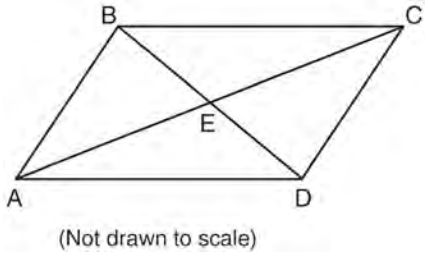

7 In the diagram below, parallelogram $ABCD$ has vertices $A(1, 3)$, $B(5, 7)$, $C(10, 7)$, and $D(6, 3)$. Diagonals $\overline{AC}$ and $\overline{BD}$ intersect at E.

What are the coordinates of point E?
1) $(0.5, 2)$
2) $(4.5, 2)$
3) $(5.5, 5)$
4) $(7.5, 7)$

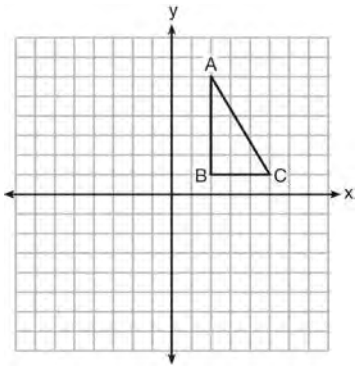

8 Right triangle ABC is shown in the graph below.

After a reflection over the y-axis, the image of ΔABC is $\Delta A'B'C'$. Which statement is *not* true?
1) $\overline{BC} \cong \overline{B'C'}$
2) $\overline{A'B'} \perp \overline{B'C'}$
3) $AB = A'B'$
4) $\overline{AC} \parallel \overline{A'C'}$

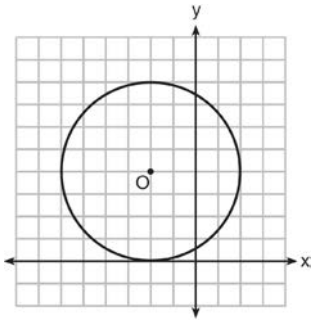

9 What is an equation of circle O shown in the graph below?

1) $(x-2)^2+(y+4)^2=4$
2) $(x-2)^2+(y+4)^2=16$
3) $(x+2)^2+(y-4)^2=4$
4) $(x+2)^2+(y-4)^2=16$

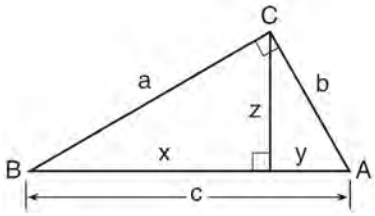

10 In the diagram below of right triangle ABC, an altitude is drawn to the hypotenuse $\overline{AB}$.

Which proportion would always represent a correct relationship of the segments?

1) $\frac{c}{z}=\frac{z}{y}$
2) $\frac{c}{a}=\frac{a}{y}$
3) $\frac{x}{z}=\frac{z}{y}$
4) $\frac{y}{b}=\frac{b}{x}$

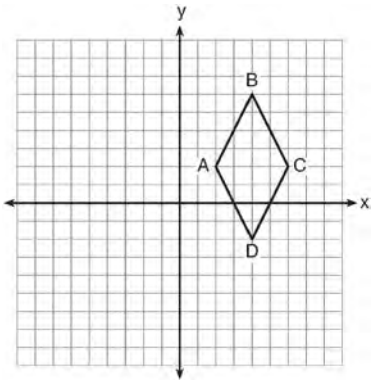

11 Quadrilateral $ABCD$ is graphed on the set of axes below.

Which quadrilateral best classifies $ABCD$?
1) trapezoid
2) rectangle
3) rhombus
4) square

12 Circle O is represented by the equation $(x+3)^2+(y-5)^2=48$. The coordinates of the center and the length of the radius of circle O are
1) $(-3,5)$ and $4\sqrt{3}$
2) $(-3,5)$ and 24
3) $(3,-5)$ and $4\sqrt{3}$
4) $(3,-5)$ and 24

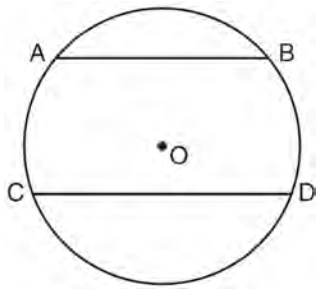

13 In the diagram below of circle O, chord $\overline{AB}$ is parallel to chord $\overline{CD}$.

A correct justification for $m\overset{\frown}{AC} = m\overset{\frown}{BD}$ in circle O is
1) parallel chords intercept congruent arcs
2) congruent chords intercept congruent arcs
3) if two chords are parallel, then they are congruent
4) if two chords are equidistant from the center, then the arcs they intercept are congruent

14 What is the slope of a line perpendicular to the line whose equation is $3x - 7y + 14 = 0$?
1) $\frac{3}{7}$
2) $-\frac{7}{3}$
3) 3
4) $-\frac{1}{3}$

15 Line segment AB has endpoint A located at the origin. Line segment AB is longest when the coordinates of B are
1) $(3, 7)$
2) $(2, -8)$
3) $(-6, 4)$
4) $(-5, -5)$

16 In ΔFGH, $m\angle F = m\angle H$, $GF = x + 40$, $HF = 3x - 20$, and $GH = 2x + 20$. The length of $\overline{GH}$ is
1) 20
2) 40
3) 60
4) 80

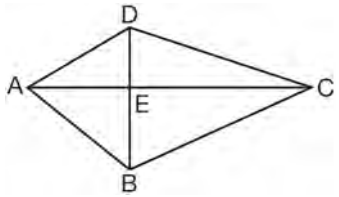

17 In the diagram below of quadrilateral $ABCD$, diagonals $\overline{AEC}$ and $\overline{BED}$ are perpendicular at E.

Which statement is always true based on the given information?
1) $\overline{DE} \cong \overline{EB}$
2) $\overline{AD} \cong \overline{AB}$
3) $\angle DAC \cong \angle BAC$
4) $\angle AED \cong \angle CED$

18 Which set of numbers could represent the lengths of the sides of a right triangle?
1) $\{2, 3, 4\}$
2) $\{5, 9, 13\}$
3) $\{7, 7, 12\}$
4) $\{8, 15, 17\}$

19 In quadrilateral $ABCD$, the diagonals bisect its angles. If the diagonals are *not* congruent, quadrilateral $ABCD$ must be a
1) square
2) rectangle
3) rhombus
4) trapezoid

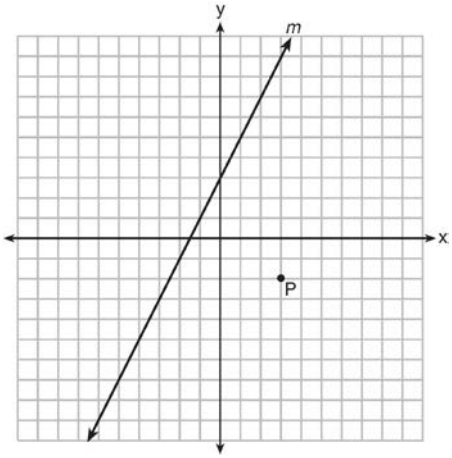

20 Line m and point P are shown in the graph below.

Which equation represents the line passing through P and parallel to line m?
1) $y - 3 = 2(x + 2)$
2) $y + 2 = 2(x - 3)$
3) $y - 3 = -\frac{1}{2}(x + 2)$
4) $y + 2 = -\frac{1}{2}(x - 3)$

21 Which compound statement is true?
1) A square has four sides or a hexagon has eight sides.
2) A square has four sides and a hexagon has eight sides.
3) If a square has four sides, then a hexagon has eight sides.
4) A square has four sides if and only if a hexagon has eight sides.

22 In ΔCAT, $m\angle C = 65$, $m\angle A = 40$, and B is a point on side $\overline{CA}$, such that $\overline{TB} \perp \overline{CA}$. Which line segment is shortest?
1) $\overline{CT}$
2) $\overline{BC}$
3) $\overline{TB}$
4) $\overline{AT}$

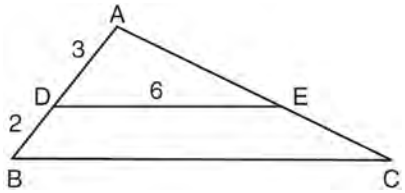

23 In the diagram of ΔABC below, $\overline{DE} \parallel \overline{BC}$, $AD = 3$, $DB = 2$, and $DE = 6$.

What is the length of $\overline{BC}$?
1) 12
2) 10
3) 8
4) 4

24 In ΔABC, an exterior angle at C measures 50º. If $m\angle A > 30$. which inequality must be true?
1) $m\angle B < 20$
2) $m\angle B > 20$
3) $m\angle BCA < 130$
4) $m\angle BCA > 130$

25 Which graph represents the graph of the equation $(x-1)^2 + y^2 = 4$?

1) 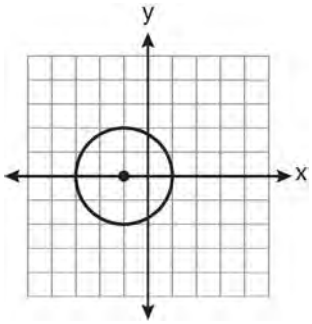

2) 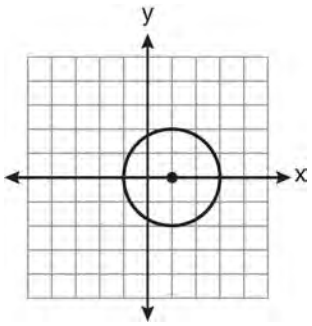

3) 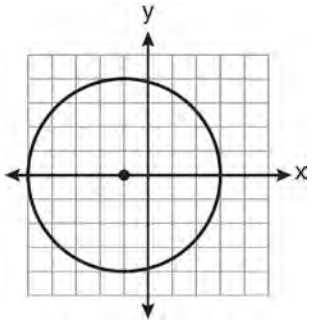

4) 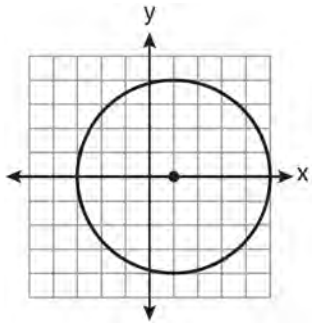

26 The equations of lines k, p, and m are given below:

$$k: x + 2y = 6$$

$$p: 6x + 3y = 12$$

$$m: -x + 2y = 10$$

Which statement is true?

1) $p \perp m$
2) $m \perp k$
3) $k \parallel p$
4) $m \parallel k$

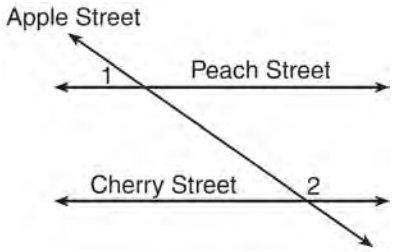

27 Peach Street and Cherry Street are parallel. Apple Street intersects them, as shown in the diagram below.

If $m\angle 1 = 2x + 36$ and $m\angle 2 = 7x - 9$, what is $m\angle 1$?

1) 9
2) 17
3) 54
4) 70

28 A regular pyramid has a height of 12 centimeters and a square base. If the volume of the pyramid is 256 cubic centimeters, how many centimeters are in the length of one side of its base?

1) 8
2) 16
3) 32
4) 64

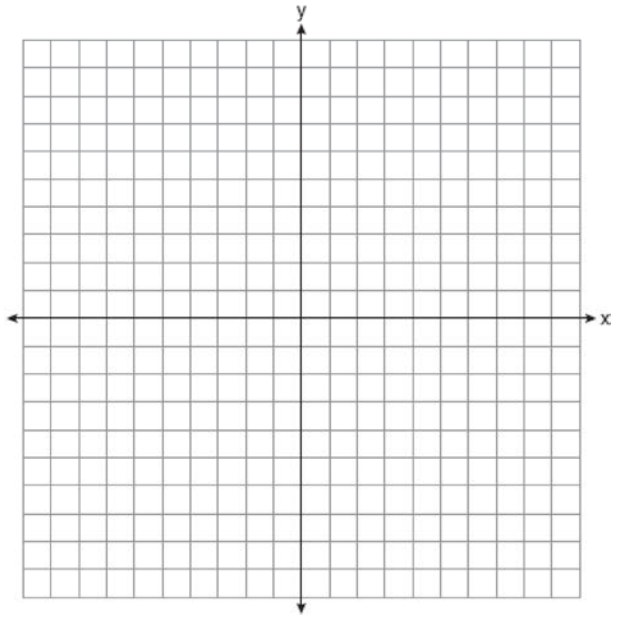

29 Triangle ABC has coordinates $A(-2, 1)$, $B(3, 1)$, and $C(0, -3)$. On the set of axes below, graph and label $\Delta A'B'C'$, the image of ΔABC after a dilation of 2.

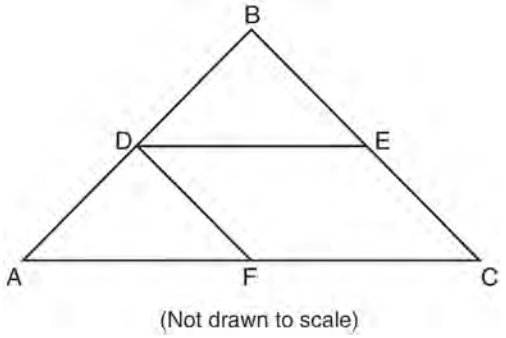

30 In the diagram below of ΔABC, $\overline{DE}$ and $\overline{DF}$ are midsegments.

If $DE = 9$, and $BC = 17$, determine and state the perimeter of quadrilateral $FDEC$.

31 The image of ΔABC under a translation is $\Delta A'B'C'$. Under this translation, $B(3, -2)$ maps onto $B'(1, -1)$. Using this translation, the coordinates of image A' are $(-2, 2)$. Determine and state the coordinates of point A.

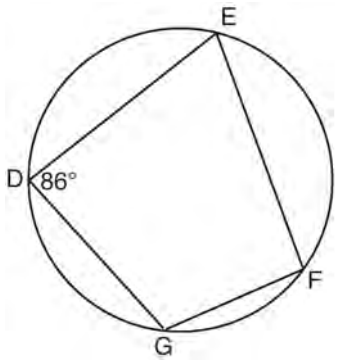

32 As shown in the diagram below, quadrilateral $DEFG$ is inscribed in a circle and $m\angle D = 86$.

Determine and state $m\widehat{GFE}$. Determine and state $m\angle F$.

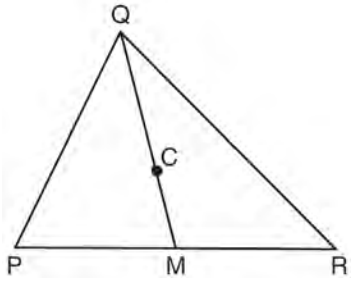

33 In the diagram below, $\overline{QM}$ is a median of triangle PQR and point C is the centroid of triangle PQR.

If $QC = 5x$ and $CM = x + 12$, determine and state the length of $\overline{QM}$.

34 The sum of the interior angles of a regular polygon is 540°. Determine and state the number of degrees in one interior angle of the polygon.

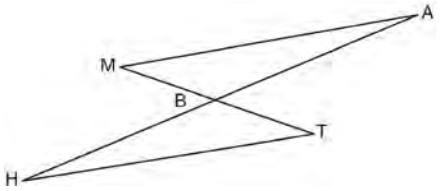

35 Given: $\overline{MT}$ and $\overline{HA}$ intersect at B, $\overline{MA} \parallel \overline{HT}$, and $\overline{MT}$ bisects $\overline{HA}$.

Prove: $\overline{MA} \cong \overline{HT}$

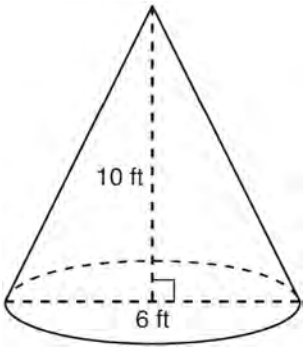

36 A right circular cone has an altitude of 10 ft and the diameter of the base is 6 ft as shown in the diagram below. Determine and state the lateral area of the cone, to the *nearest tenth of a square foot*.

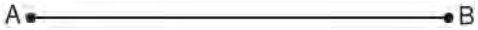

37 Use a compass and straightedge to divide line segment AB below into four congruent parts. [Leave all construction marks.]

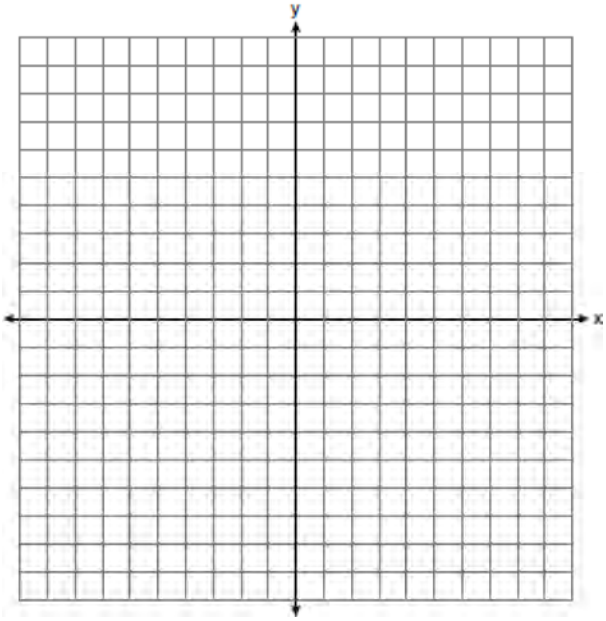

38 On the set of axes below, graph the locus of points 5 units from the point $(3, -2)$. On the same set of axes, graph the locus of points equidistant from the points $(0, -6)$ and $(2, -4)$. State the coordinates of all points that satisfy *both* conditions.

0115ge

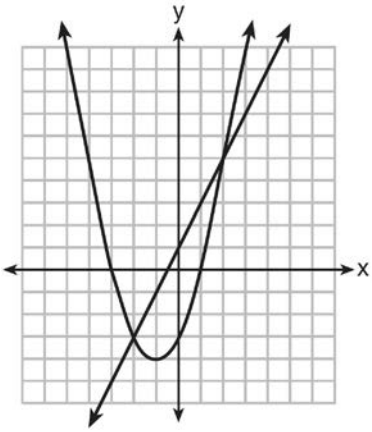

1 What is the solution of the system of equations graphed below?

$$y = 2x + 1$$

$$y = x^2 + 2x - 3$$

1) $(0, -3)$
2) $(-1, -4)$
3) $(-3, 0)$ and $(1, 0)$
4) $(-2, -3)$ and $(2, 5)$

2 What are the coordinates of the midpoint of the line segment with endpoints $(2, -5)$ and $(8, 3)$?
1) $(3, -4)$
2) $(3, -1)$
3) $(5, -4)$
4) $(5, -1)$

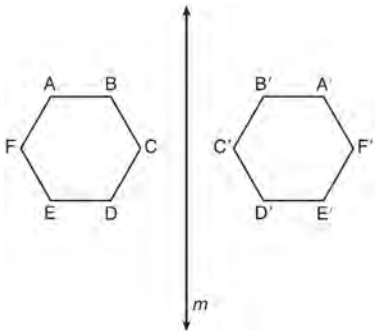

3 As shown in the diagram below, when hexagon *ABCDEF* is reflected over line *m*, the image is hexagon *A'B'C'D'E'F'*.

Under this transformation, which property is *not* preserved?
1) area
2) distance
3) orientation
4) angle measure

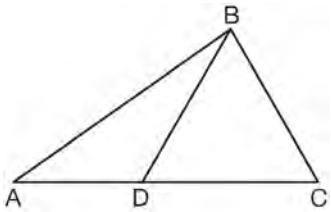

4 In the diagram of ΔABC below, $\overline{BD}$ is drawn to side $\overline{AC}$.

If $m\angle A = 35$, $m\angle ABD = 25$, and $m\angle C = 60$, which type of triangle is ΔBCD?
1) equilateral
2) scalene
3) obtuse
4) right

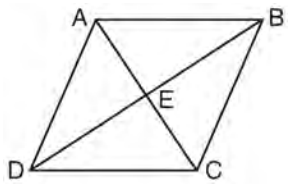

5 In the diagram below of rhombus $ABCD$, the diagonals $\overline{AC}$ and $\overline{BD}$ intersect at E.

If $AC = 18$ and $BD = 24$, what is the length of one side of rhombus $ABCD$?
1) 15
2) 18
3) 24
4) 30

6 What are the truth values of the statement "Opposite angles of a trapezoid are always congruent" and its negation?
1) The statement is true and its negation is true.
2) The statement is true and its negation is false.
3) The statement is false and its negation is true.
4) The statement is false and its negation is false.

7 What is the length of a line segment whose endpoints have coordinates $(5, 3)$ and $(1, 6)$?
1) 5
2) 25
3) $\sqrt{17}$
4) $\sqrt{29}$

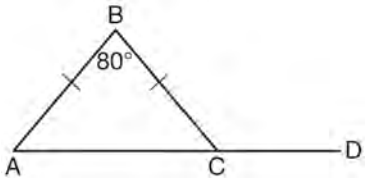

8 In the diagram below of isosceles ΔABC, the measure of vertex angle B is 80°. If $\overline{AC}$ extends to point D, what is $m\angle BCD$?

1) 50
2) 80
3) 100
4) 130

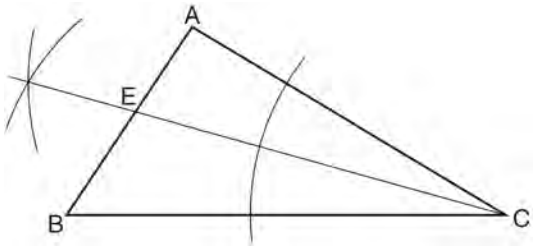

9 A student used a compass and a straightedge to construct $\overline{CE}$ in ΔABC as shown below.

Which statement must always be true for this construction?
1) $\angle CEA \cong \angle CEB$
2) $\angle ACE \cong \angle BCE$
3) $\overline{AE} \cong \overline{BE}$
4) $\overline{EC} \cong \overline{AC}$

10 In ΔABC, $AB = 4$, $BC = 7$, and $AC = 10$. Which statement is true?
1) $m\angle B > m\angle C > m\angle A$
2) $m\angle B > m\angle A > m\angle C$
3) $m\angle C > m\angle B > m\angle A$
4) $m\angle C > m\angle A > m\angle B$

11 A circle whose center has coordinates $(-3, 4)$ passes through the origin. What is the equation of the circle?

1) $(x+3)^2 + (y-4)^2 = 5$
2) $(x+3)^2 + (y-4)^2 = 25$
3) $(x-3)^2 + (y+4)^2 = 5$
4) $(x-3)^2 + (y+4)^2 = 25$

12 Point W is located in plane $\mathcal{R}$. How many distinct lines passing through point W are perpendicular to plane $\mathcal{R}$?

1) one
2) two
3) zero
4) infinite

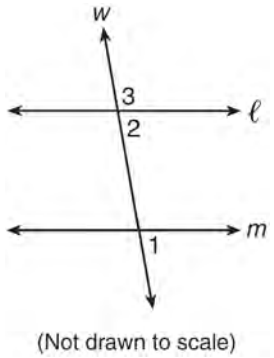

13 In the diagram below, line ℓ is parallel to line m, and line w is a transversal.

If $m\angle 2 = 3x + 17$ and $m\angle 3 = 5x - 21$, what is $m\angle 1$?

1) 19
2) 23
3) 74
4) 86

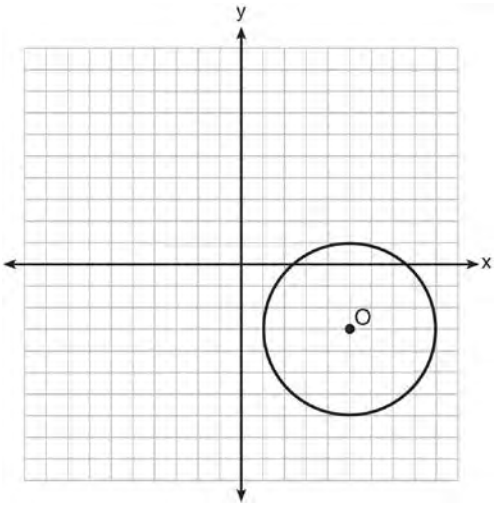

14 The diagram below is a graph of circle O.

Which equation represents circle O?

1) $(x-5)^2 + (y+3)^2 = 4$
2) $(x+5)^2 + (y-3)^2 = 4$
3) $(x-5)^2 + (y+3)^2 = 16$
4) $(x+5)^2 + (y-3)^2 = 16$

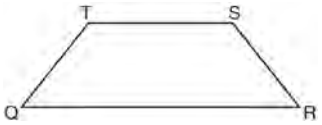

15 In isosceles trapezoid $QRST$ shown below, $\overline{QR}$ and $\overline{TS}$ are bases.

If $m\angle Q = 5x + 3$ and $m\angle R = 7x - 15$, what is $m\angle Q$?

1) 83
2) 48
3) 16
4) 9

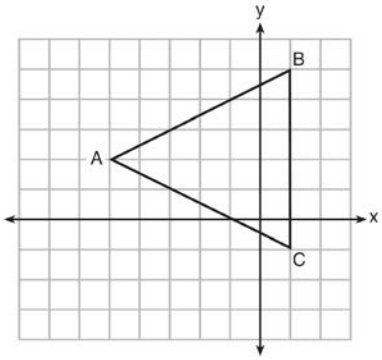

16 Triangle ABC is graphed on the set of axes below.

What are the coordinates of the point of intersection of the medians of ΔABC?
1) $(-1, 2)$
2) $(-3, 2)$
3) $(0, 2)$
4) $(1, 2)$

17 Given the statement, "If a number has exactly two factors, it is a prime number," what is the contrapositive of this statement?
1) If a number does not have exactly two factors, then it is not a prime number.
2) If a number is not a prime number, then it does not have exactly two factors.
3) If a number is a prime number, then it has exactly two factors.
4) A number is a prime number if it has exactly two factors.

18 Which graph represents a circle whose equation is $(x-2)^2 + (y+4)^2 = 4$?

1) 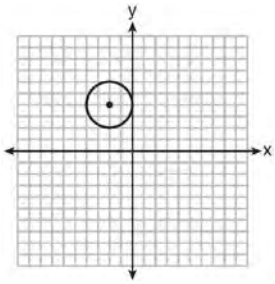

2) 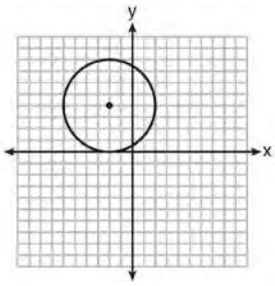

3) 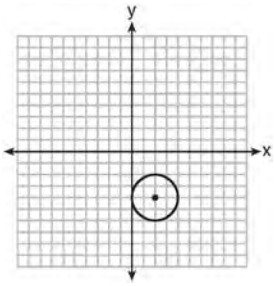

4) 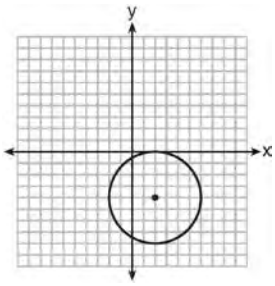

19 If two sides of a triangle have lengths of 4 and 10, the third side could be
1) 8
2) 2
3) 16
4) 4

20 The lines represented by the equations $4x + 6y = 6$ and $y = \frac{2}{3}x - 1$ are
1) parallel
2) the same line
3) perpendicular
4) intersecting, but *not* perpendicular

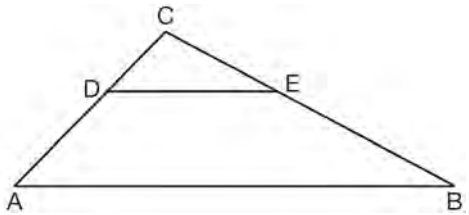

21 In the diagram of ΔABC below, $\overline{DE} \parallel \overline{AB}$.

If $CD = 4$, $CA = 10$, $CE = x + 2$, and $EB = 4x - 7$, what is the length of $\overline{CE}$?
1) 10
2) 8
3) 6
4) 4

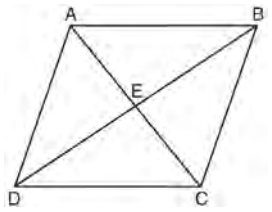

22 Parallelogram $ABCD$ with diagonals $\overline{AC}$ and $\overline{BD}$ intersecting at E is shown below.

Which statement must be true?
1) $\overline{BE} \cong \overline{CE}$
2) $\angle BAE \cong \angle DCE$
3) $\overline{AB} \cong \overline{BC}$
4) $\angle DAE \cong \angle CBE$

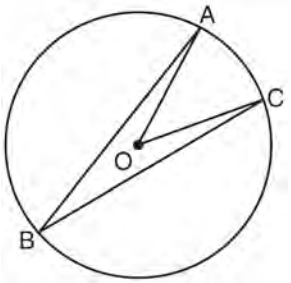

23 In the diagram below of circle O, $m\angle ABC = 24$.

What is the $m\angle AOC$?
1) 12
2) 24
3) 48
4) 60

24 Triangle $A'B'C'$ is the image of ΔABC after a dilation of 2. Which statement is true?
1) $AB = A'B'$
2) $BC = 2(B'C')$
3) $m\angle B = m\angle B'$
4) $m\angle A = \frac{1}{2}(m\angle A')$

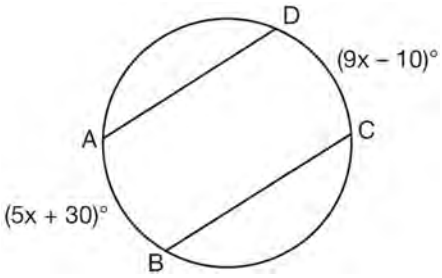

25 In the diagram of the circle below, $\overline{AD} \parallel \overline{BC}$, $\overset{\frown}{AB} = (5x + 30)°$, and $\overset{\frown}{CD} = (9x - 10)°$.

What is $m\overset{\frown}{AB}$?
1) 5
2) 10
3) 55
4) 80

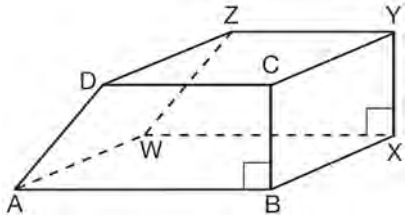

26 The bases of a prism are right trapezoids, as shown in the diagram below.

Which two edges do *not* lie in the same plane?

1) $\overline{BC}$ and $\overline{WZ}$
2) $\overline{AW}$ and $\overline{CY}$
3) $\overline{DC}$ and $\overline{WX}$
4) $\overline{BX}$ and $\overline{AB}$

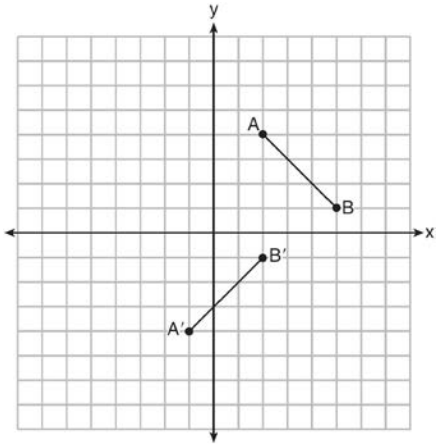

27 In the diagram below, $\overline{A'B'}$ is the image of $\overline{AB}$ under which single transformation?

1) dilation
2) rotation
3) translation
4) glide reflection

28 For which diagram is the statement $\Delta ABC \sim \Delta ADE$ *not* always true??

1) 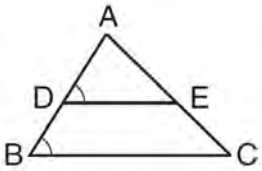

2) 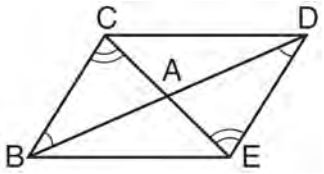

3) 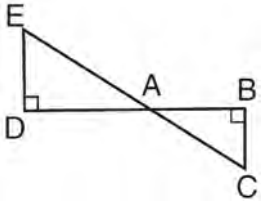

4) 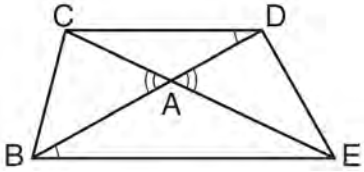

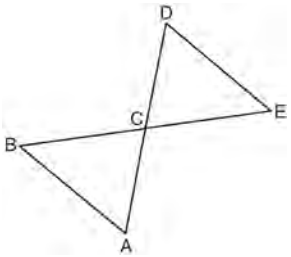

29 Given: $\overline{BE}$ and $\overline{AD}$ intersect at point C
$\overline{BC} \cong \overline{EC}$
$\overline{AC} \cong \overline{DC}$
$\overline{AB}$ and $\overline{DE}$ are drawn
Prove: $\Delta ABC \cong \Delta DEC$

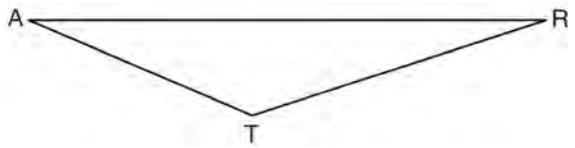

30 Using a compass and straightedge, construct the perpendicular bisector of side $\overline{AR}$ in ΔART shown below. [Leave all construction marks.]

31 Determine and state the measure, in degrees, of an interior angle of a regular decagon.

32 Write an equation of a line that is parallel to the line whose equation is $3y = x + 6$ and that passes through the point $(-3, 4)$.

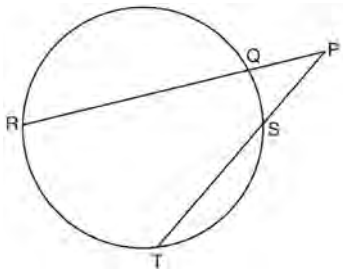

33 In the diagram below, secants $\overline{PQR}$ and $\overline{PST}$ are drawn to a circle from point P.

If $PR = 24$, $PQ = 6$, and $PS = 8$, determine and state the length of $\overline{PT}$.

34 The slope of $\overline{QR}$ is $\frac{x-1}{4}$ and the slope of $\overline{ST}$ is $\frac{8}{3}$. If $\overline{QR} \perp \overline{ST}$, determine and state the value of x.

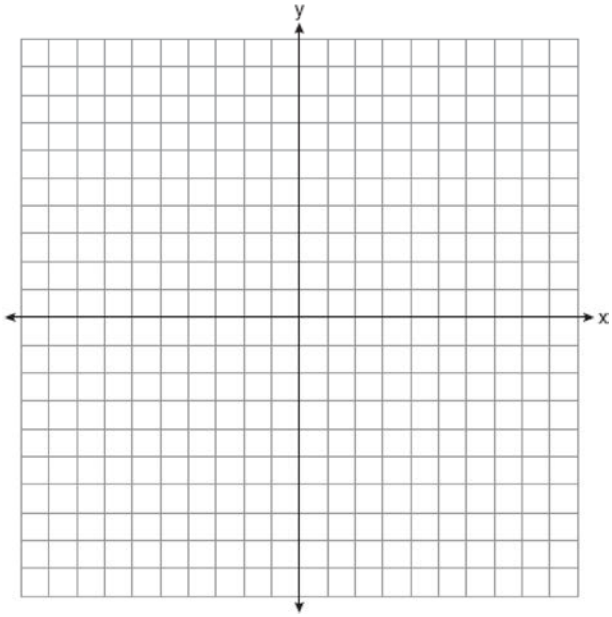

35 Quadrilateral $HYPE$ has vertices $H(2, 3)$, $Y(1, 7)$, $P(-2, 7)$, and $E(-2, 4)$. State and label the coordinates of the vertices of $H''Y''P''E''$ after the composition of transformations $r_{x-axis} \circ T_{5,-3}$. [The use of the set of axes below is optional.]

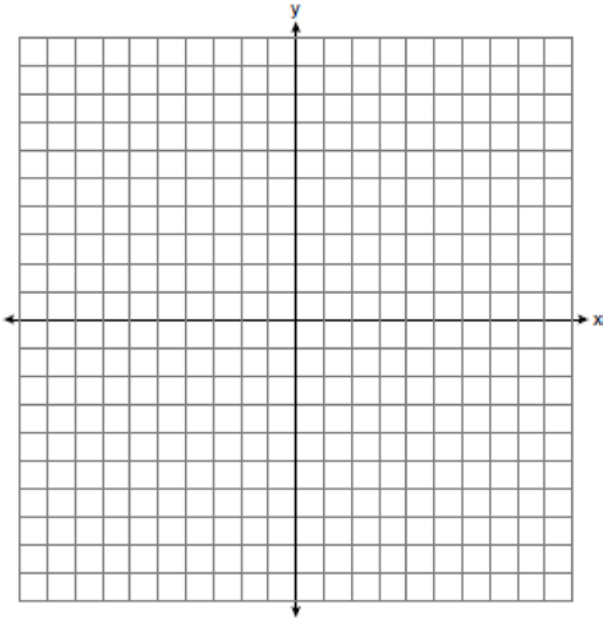

36 On the set of axes below, graph two horizontal lines whose y-intercepts are $(0, -2)$ and $(0, 6)$, respectively. Graph the locus of points equidistant from these horizontal lines. Graph the locus of points 3 units from the y-axis. State the coordinates of the points that satisfy both loci.

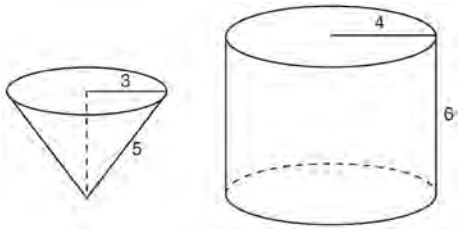

37 In the diagram below, a right circular cone with a radius of 3 inches has a slant height of 5 inches, and a right cylinder with a radius of 4 inches has a height of 6 inches.

Determine and state the number of full cones of water needed to completely fill the cylinder with water.

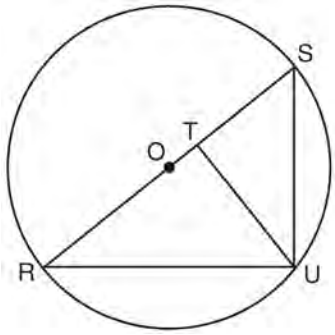

38 In the diagram below, right triangle RSU is inscribed in circle O, and $\overline{UT}$ is the altitude drawn to hypotenuse $\overline{RS}$. The length of $\overline{RT}$ is 16 more than the length of $\overline{TS}$ and $TU = 15$. Find the length of $\overline{TS}$. Find, in simplest radical form, the length of $\overline{RU}$.

0615ge

1 Quadrilateral $ABCD$ undergoes a transformation, producing quadrilateral $A'B'C'D'$. For which transformation would the area of $A'B'C'D'$ *not* be equal to the area of $ABCD$?
1) a rotation of 90° about the origin
2) a reflection over the y-axis
3) a dilation by a scale factor of 2
4) a translation defined by $(x, y) \rightarrow (x + 4, y - 1)$

2 The diameter of a sphere is 12 inches. What is the volume of the sphere to the *nearest cubic inch*?
1) 288
2) 452
3) 905
4) 7,238

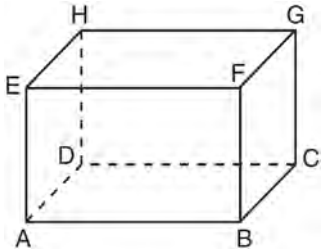

3 A right rectangular prism is shown in the diagram below.

Which line segments are coplanar?
1) $\overline{EF}$ and $\overline{BC}$
2) $\overline{HD}$ and $\overline{FG}$
3) $\overline{GH}$ and $\overline{FB}$
4) $\overline{EA}$ and $\overline{GC}$

4 What are the coordinates of the image of point $A(2, -7)$ under the translation $(x, y) \rightarrow (x - 3, y + 5)$?
1) $(-1, -2)$
2) $(-1, 2)$
3) $(5, -12)$
4) $(5, 12)$

5 Point M is the midpoint of $\overline{AB}$. If the coordinates of M are $(2, 8)$ and the coordinates of A are $(10, 12)$, what are the coordinates of B?
1) $(6, 10)$
2) $(-6, 4)$
3) $(-8, -4)$
4) $(18, 16)$

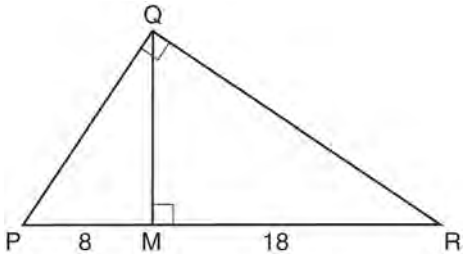

6 In the diagram below, $\overline{QM}$ is an altitude of right triangle PQR, $PM = 8$, and $RM = 18$.

What is the length of $\overline{QM}$?
1) 20
2) 16
3) 12
4) 10

7 What is an equation of the line that passes through the point $(2, 4)$ and is perpendicular to the line whose equation is $3y = 6x + 3$?
1) $y = -\frac{1}{2}x + 5$
2) $y = -\frac{1}{2}x + 4$
3) $y = 2x - 6$
4) $y = 2x$

8 In all isosceles triangles, the exterior angle of a base angle must always be
1) a right angle
2) an acute angle
3) an obtuse angle
4) equal to the vertex angle

9 If $\Delta W'X'Y'$ is the image of ΔWXY after the transformation $R_{90°}$, which statement is *false*?
1) $XY = X'Y'$
2) $\overline{WX} \parallel \overline{W'X'}$
3) $\Delta WXY \cong \Delta W'X'Y'$
4) $m\angle XWY = m\angle X'W'Y'$

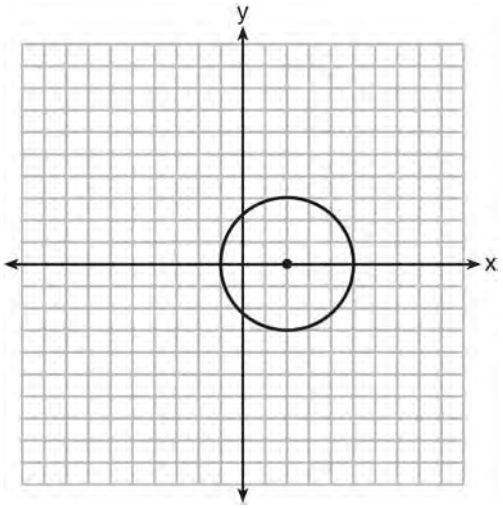

10 Which equation represents the circle shown in the graph below?

1) $(x-2)^2 + y^2 = 9$
2) $(x+2)^2 + y^2 = 9$
3) $(x-2)^2 + y^2 = 3$
4) $(x+2)^2 + y^2 = 3$

11 In quadrilateral *ABCD*, each diagonal bisects opposite angles. If $m\angle DAB = 70$, then *ABCD* must be a
1) rectangle
2) trapezoid
3) rhombus
4) square

12 Which diagram illustrates a correct construction of an altitude of ΔABC?

1)
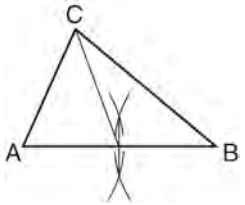

2)
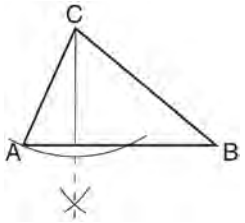

3)
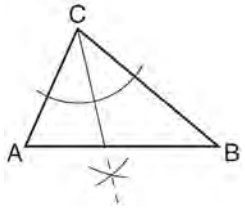

4)
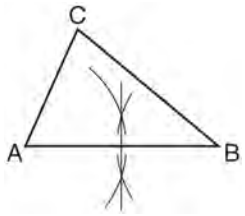

13 From external point *A*, two tangents to circle *O* are drawn. The points of tangency are *B* and *C*. Chord $\overline{BC}$ is drawn to form ΔABC. If $m\angle ABC = 66$, what is $m\angle A$?
1) 33
2) 48
3) 57
4) 66

14 Point A lies on plane $\mathcal{P}$. How many distinct lines passing through point A are perpendicular to plane $\mathcal{P}$?
1) 1
2) 2
3) 0
4) infinite

15 Students made four statements about a circle.
A: The coordinates of its center are $(4, -3)$.
B: The coordinates of its center are $(-4, 3)$.
C: The length of its radius is $5\sqrt{2}$.
D: The length of its radius is 25.
If the equation of the circle is $(x+4)^2 + (y-3)^2 = 50$, which statements are correct?
1) A and C
2) A and D
3) B and C
4) B and D

16 Points A, B, C, and D are located on circle O, forming trapezoid $ABCD$ with $\overline{AB} \parallel \overline{DC}$. Which statement must be true?
1) $\overline{AB} \cong \overline{DC}$
2) $\widehat{AD} \cong \widehat{BC}$
3) $\angle A \cong \angle D$
4) $\widehat{AB} \cong \widehat{DC}$

17 If $\Delta ABC \sim \Delta LMN$, which statement is *not* always true?
1) $m\angle A \cong m\angle N$
2) $m\angle B \cong m\angle M$
3) $\dfrac{\text{area of } \Delta ABC}{\text{area of } \Delta LMN} = \dfrac{(AC)^2}{(LN)^2}$
4) $\dfrac{\text{perimeter of } \Delta ABC}{\text{perimeter of } \Delta LMN} = \dfrac{AB}{LM}$

18 The equations of lines k, m, and n are given below.
k: $3y + 6 = 2x$
m: $3y + 2x + 6 = 0$
n: $2y = 3x + 6$
Which statement is true?
1) $k \parallel m$
2) $n \parallel m$
3) $m \perp k$
4) $m \perp n$

19 A regular polygon with an exterior angle of 40° is a
1) pentagon
2) hexagon
3) nonagon
4) decagon

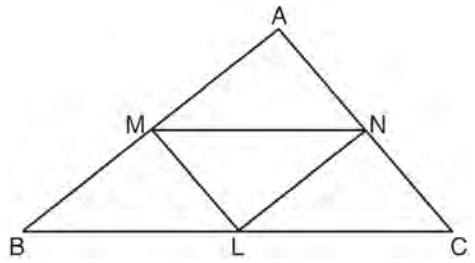

20 In ΔABC shown below, L is the midpoint of $\overline{BC}$, M is the midpoint of $\overline{AB}$, and N is the midpoint of $\overline{AC}$.

If $MN = 8$, $ML = 5$, and $NL = 6$, the perimeter of trapezoid $BMNC$ is
1) 26
2) 28
3) 30
4) 35

21 The sum of the interior angles of a regular polygon is 720°. How many sides does the polygon have?
1) 8
2) 6
3) 5
4) 4

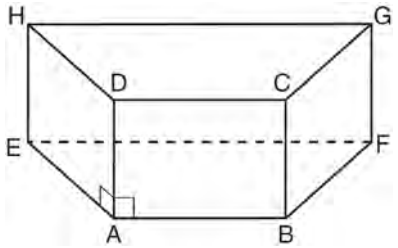

22 In the prism shown below, $\overline{AD} \perp \overline{AE}$ and $\overline{AD} \perp \overline{AB}$.

Which plane is perpendicular to $\overline{AD}$?
1) HEA
2) BAD
3) EAB
4) EHG

23 In ΔABC, $m\angle A = 65$ and $m\angle B$ is greater than $m\angle A$. The lengths of the sides of ΔABC in order from smallest to largest are
1) $\overline{AB}, \overline{BC}, \overline{AC}$
2) $\overline{BC}, \overline{AB}, \overline{AC}$
3) $\overline{AC}, \overline{BC}, \overline{AB}$
4) $\overline{AB}, \overline{AC}, \overline{BC}$

24 Which equation represents a circle whose center is the origin and that passes through the point $(-4, 0)$?
1) $x^2 + y^2 = 8$
2) $x^2 + y^2 = 16$
3) $(x+4)^2 + y^2 = 8$
4) $(x+4)^2 + y^2 = 16$

25 The lengths of two sides of a triangle are 7 and 11. Which inequality represents all possible values for x, the length of the third side of the triangle?
1) $4 \le x \le 18$
2) $4 < x \le 18$
3) $4 \le x < 18$
4) $4 < x < 18$

26 Which statement is the inverse of "If $x + 3 = 7$, then $x = 4$"?
1) If $x = 4$, then $x + 3 = 7$.
2) If $x \ne 4$, then $x + 3 \ne 7$.
3) If $x + 3 \ne 7$, then $x \ne 4$.
4) If $x + 3 = 7$, then $x \ne 4$.

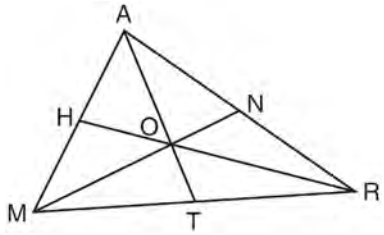

27 In the diagram below of ΔMAR, medians $\overline{MN}$, $\overline{AT}$, and $\overline{RH}$ intersect at O.

If $TO = 10$, what is the length of $\overline{TA}$?
1) 30
2) 25
3) 20
4) 15

28 What is an equation of the line that passes through the point $(4, 5)$ and is parallel to the line whose equation is $y = \frac{2}{3}x - 4$?
1) $2y + 3x = 11$
2) $2y + 3x = 22$
3) $3y - 2x = 2$
4) $3y - 2x = 7$

29 The measures of the angles of a triangle are in the ratio $5:6:7$. Determine the measure, in degrees, of the *smallest* angle of the triangle.

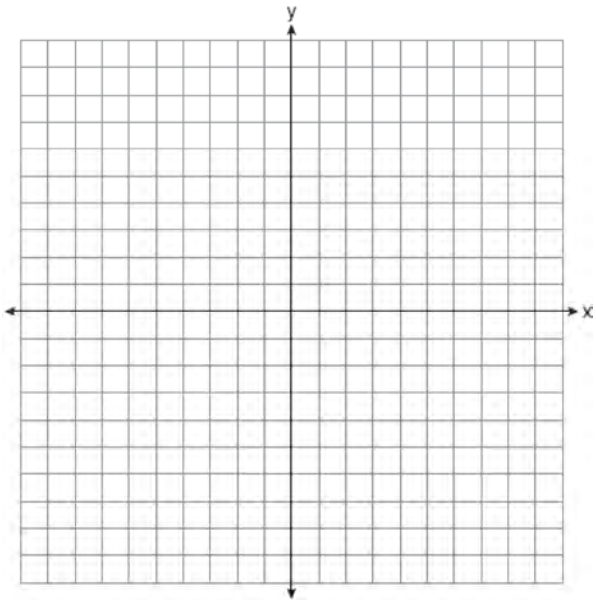

30 Triangle ABC has vertices $A(-1, 1)$, $B(1, 3)$, and $C(4, 1)$. The image of ΔABC after the transformation $r_{y=x}$ is $\Delta A'B'C'$. State and label the coordinates of $\Delta A'B'C'$. [The use of the set of axes below is optional.]

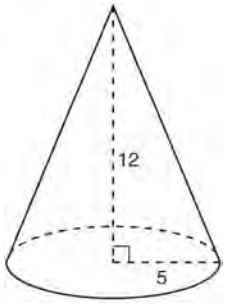

31 As shown in the diagram below, a right circular cone has a height of 12 and a radius of 5.

Determine, in terms of π, the lateral area of the right circular cone.

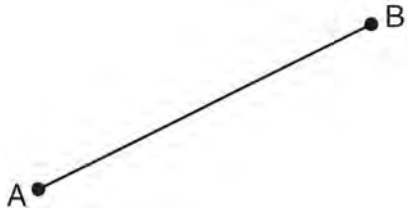

32 Using a compass and straightedge, locate the midpoint of $\overline{AB}$ by construction. [Leave all construction marks.]

33 The coordinates of the endpoints of $\overline{CD}$ are $C(3, 8)$ and $D(6, -1)$. Find the length of $\overline{CD}$ in simplest radical form.

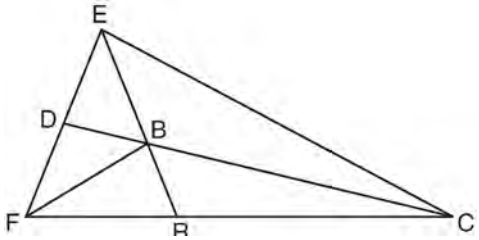

34 In the diagram below, point B is the incenter of ΔFEC, and $\overline{EBR}$, $\overline{CBD}$, and $\overline{FB}$ are drawn.

If m$\angle FEC$ = 84 and m$\angle ECF$ = 28, determine and state m$\angle BRC$.

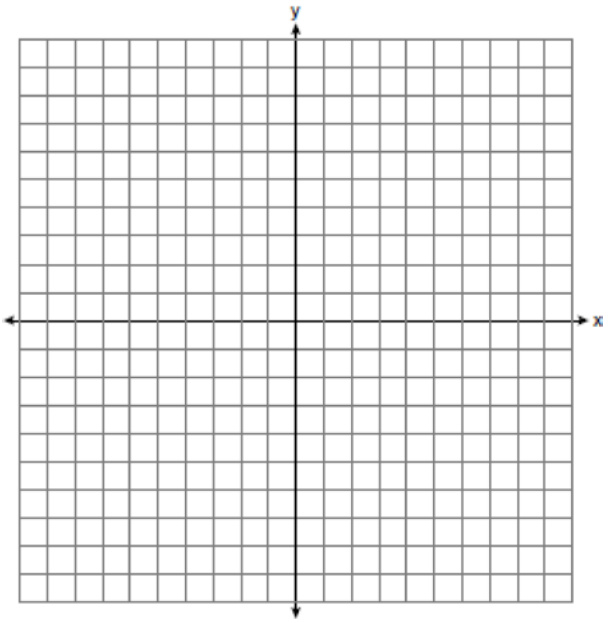

35 Solve the following system of equations graphically. State the coordinates of all points in the solution.

$$y + 4x = x^2 + 5$$

$$x + y = 5$$

36 In parallelogram *ABCD*, with diagonal $\overline{AC}$ drawn, m$\angle BCA = 4x + 2$, m$\angle DAC = 6x - 6$, m$\angle BAC = 5y - 1$, and m$\angle DCA = 7y - 15$. Determine m$\angle B$.

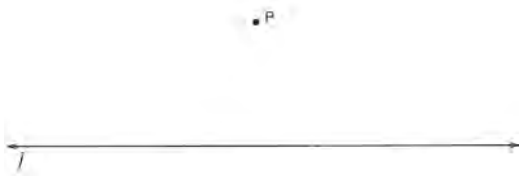

37 Point *P* is 5 units from line *j*. Sketch the locus of points that are 3 units from line *j* and also sketch the locus of points that are 8 units from *P*. Label with an **X** all points that satisfy *both* conditions.

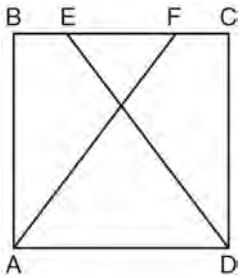

38 The diagram below shows square *ABCD* where *E* and *F* are points on $\overline{BC}$ such that $\overline{BE} \cong \overline{FC}$, and segments *AF* and *DE* are drawn. Prove that $\overline{AF} \cong \overline{DE}$.

0815ge

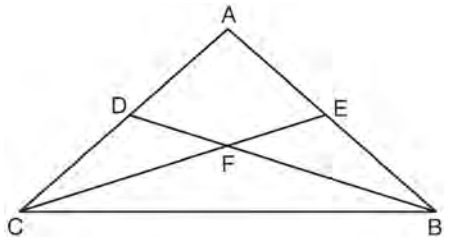

1 In $\triangle ABC$ shown below with $\overline{ADC}$, $\overline{AEB}$, $\overline{CFE}$, and $\overline{BFD}$, $\triangle ACE \cong \triangle ABD$.

Which statement must be true?
1) $\angle ACF \cong \angle BCF$
2) $\angle DAE \cong \angle DFE$
3) $\angle BCD \cong \angle ABD$
4) $\angle AEF \cong \angle ADF$

2 In a circle whose equation is $(x-1)^2 + (y+3)^2 = 9$, the coordinates of the center and length of its radius are
1) $(1,-3)$ and $r = 81$
2) $(-1,3)$ and $r = 81$
3) $(1,-3)$ and $r = 3$
4) $(-1,3)$ and $r = 3$

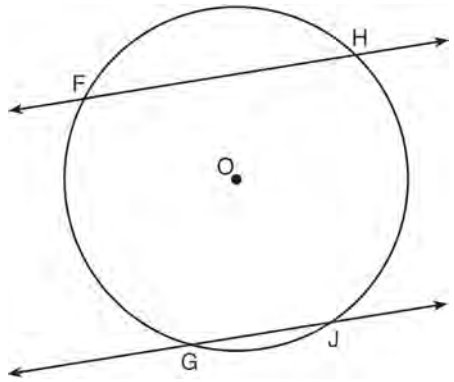

3 Parallel secants $\overleftrightarrow{FH}$ and $\overleftrightarrow{GJ}$ intersect circle O, as shown in the diagram below.

If m$\overset{\frown}{FH}$ = 106 and m$\overset{\frown}{GJ}$ = 24, then m$\overset{\frown}{FG}$ equals
1) 106
2) 115
3) 130
4) 156

4 What are the coordinates of P', the image of point $P(x,y)$ after translation $T_{4,4}$?
1) $(x-4, y-4)$
2) $(x+4, y+4)$
3) $(4x, 4y)$
4) $(4,4)$

5 The statement "$x > 5$ or $x < 3$" is *false* when x is equal to
1) 1
2) 2
3) 7
4) 4

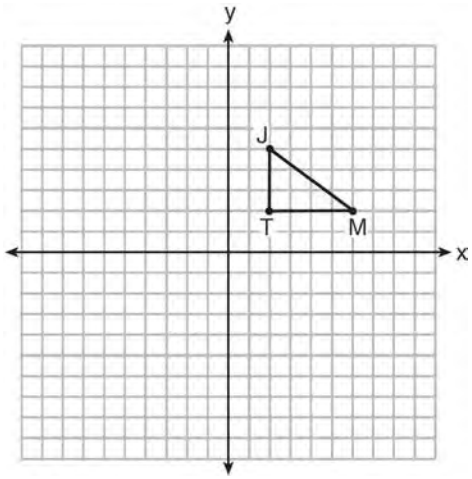

6 Triangle *JTM* is shown on the graph below.

Which transformation would result in an image that is *not* congruent to $\triangle JTM$?

1) $r_{y=x}$
2) $R_{90°}$
3) $T_{0,-3}$
4) D_2

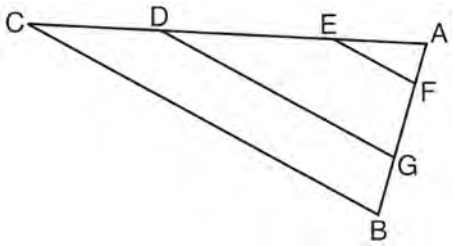

7 In the diagram below of $\triangle ABC$, with $\overline{CDEA}$ and $\overline{BGFA}$, $\overline{EF} \parallel \overline{DG} \parallel \overline{CB}$.

Which statement is *false*?

1) $\frac{AC}{AD} = \frac{AB}{AG}$
2) $\frac{AE}{AF} = \frac{AC}{AB}$
3) $\frac{AE}{AD} = \frac{EC}{AC}$
4) $\frac{BG}{BA} = \frac{CD}{CA}$

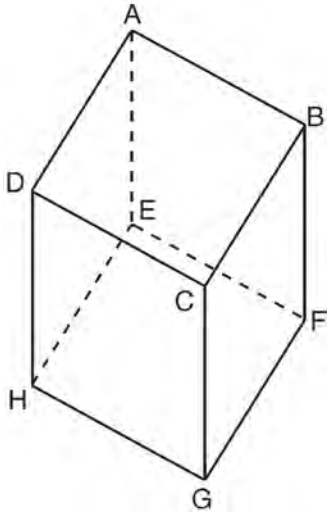

8 Which pair of edges is *not* coplanar in the cube shown below?

1) $\overline{EH}$ and $\overline{CD}$
2) $\overline{AD}$ and $\overline{FG}$
3) $\overline{DH}$ and $\overline{AE}$
4) $\overline{AB}$ and $\overline{EF}$

9 What is an equation of the line that passes through the point $(-2, 1)$ and is parallel to the line whose equation is $4x - 2y = 8$?

1) $y = \frac{1}{2}x + 2$
2) $y = \frac{1}{2}x - 2$
3) $y = 2x + 5$
4) $y = 2x - 5$

10 In $\triangle JKL$, $\overline{JL} \cong \overline{KL}$. If $m\angle J = 58$, then $m\angle L$ is

1) 61
2) 64
3) 116
4) 122

11 The corresponding medians of two similar triangles are 8 and 20. If the perimeter of the larger triangle is 45, what is the perimeter of the *smaller* triangle?
1) 14
2) 18
3) 33
4) 37

12 Which construction of parallel lines is justified by the theorem "If two lines are cut by a transversal to form congruent alternate interior angles, then the lines are parallel"?

1) 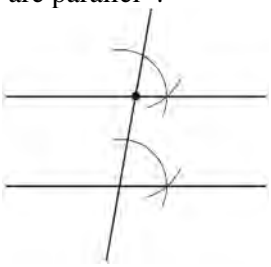

2) 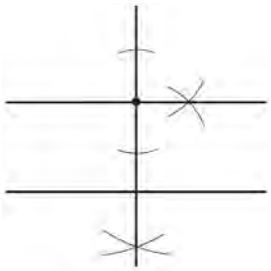

3) 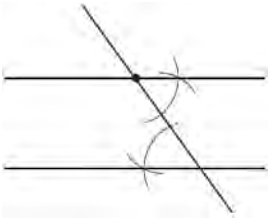

4) 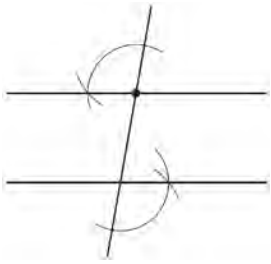

13 Given: "If a polygon is a triangle, then the sum of its interior angles is 180°." What is the contrapositive of this statement?
1) "If the sum of the interior angles of a polygon is not 180°, then it is not a triangle."
2) "A polygon is a triangle if and only if the sum of its interior angles is 180°."
3) "If a polygon is not a triangle, then the sum of the interior angles is not 180°."
4) "If the sum of the interior angles of a polygon is 180°, then it is a triangle."

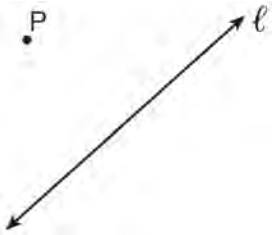

14 In the diagram below, point P is not on line ℓ.

How many distinct planes that contain point P are also perpendicular to line ℓ?
1) 1
2) 2
3) 0
4) an infinite amount

15 The image of $\triangle ABC$ after the transformation $r_{y-\text{axis}}$ is $\triangle A'B'C'$. Which property is *not* preserved?
1) distance
2) orientation
3) collinearity
4) angle measure

16 The equations $y = 2x + 3$ and $y = -x^2 - x + 1$ are graphed on the same set of axes. The coordinates of a point in the solution of this system of equations are
1) $(0,1)$
2) $(1,5)$
3) $(-1,-2)$
4) $(-2,-1)$

17 Which quadrilateral has diagonals that are always perpendicular bisectors of each other?
1) square
2) rectangle
3) trapezoid
4) parallelogram

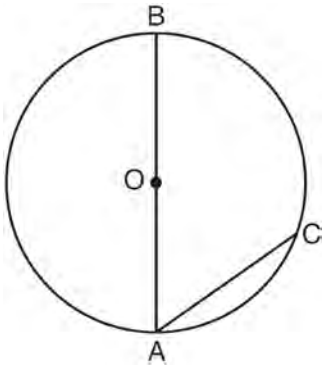

18 As shown in the diagram below, $\overline{AB}$ is a diameter of circle O, and chord $\overline{AC}$ is drawn.

If $m\angle BAC = 70$, then $m\overset{\frown}{AC}$ is
1) 40
2) 70
3) 110
4) 140

19 In parallelogram $JKLM$, $m\angle L$ exceeds $m\angle M$ by 30 degrees. What is the measure of $m\angle J$?
1) 75°
2) 105°
3) 165°
4) 195°

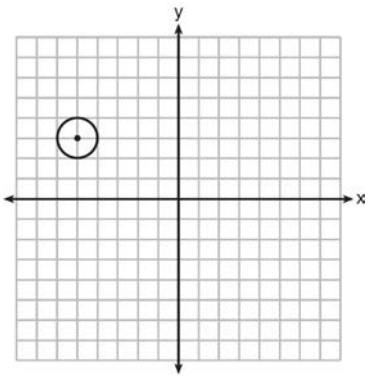

20 Which equation represents the circle shown in the graph below?

1) $(x-5)^2 + (y+3)^2 = 1$
2) $(x+5)^2 + (y-3)^2 = 1$
3) $(x-5)^2 + (y+3)^2 = 2$
4) $(x+5)^2 + (y-3)^2 = 2$

21 What is the measure of each interior angle in a regular octagon?
1) 108º
2) 135º
3) 144º
4)

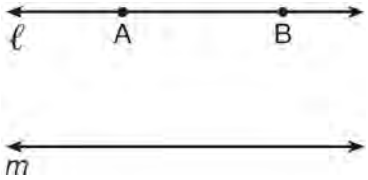

1080º

22 Points A and B are on line ℓ, and line ℓ is parallel to line m, as shown in the diagram below.

How many points are in the same plane as ℓ and m and equidistant from ℓ and m, and also equidistant from A and B?
1) 1
2) 2
3) 3
4) 0

23 A carpenter made a storage container in the shape of a rectangular prism. It is 5 feet high and has a volume of 720 cubic feet. He wants to make a second container with the same height and volume as the first one, but in the shape of a triangular prism. What will be the number of square feet in the area of the base of the new container?
1) 36
2) 72
3) 144
4) 288

24 In $\triangle ABC$, $m\angle B < m\angle A < m\angle C$. Which statement is *false*?
1) $AC > BC$
2) $BC > AC$
3) $AC < AB$
4) $BC < AB$

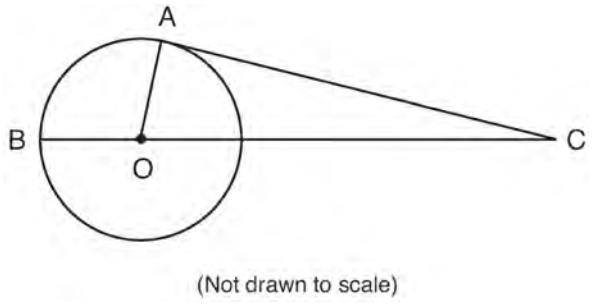

25 In the diagram below of circle O with radius $\overline{OA}$, tangent $\overline{CA}$ and secant $\overline{COB}$ are drawn.

If $AC = 20$ cm and $OA = 7$ cm, what is the length of $\overline{OC}$, to the *nearest centimeter*?
1) 19
2) 20
3) 21
4) 27

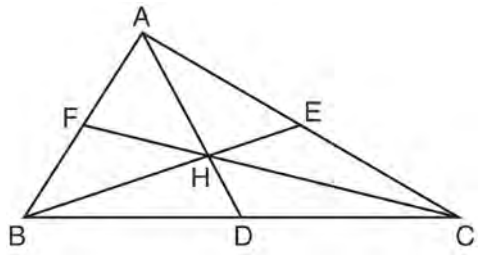

26 In the diagram below of $\triangle ABC$, point H is the intersection of the three medians.

If $\overline{DH}$ measures 2.4 centimeters, what is the length, in centimeters, of $\overline{AD}$?
1) 3.6
2) 4.8
3) 7.2
4) 9.6

27 Which set of numbers could be the lengths of the sides of an isosceles triangle?
1) $\{1,1,2\}$
2) $\{3,3,5\}$
3) $\{3,4,5\}$
4) $\{4,4,9\}$

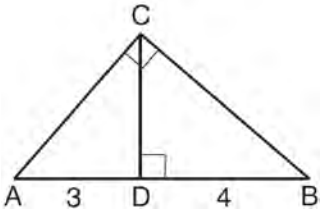

28 In the diagram below of right triangle ABC, $\overline{CD}$ is the altitude to hypotenuse $\overline{AB}$, $AD = 3$, and $DB = 4$.

What is the length of $\overline{CB}$?
1) $2\sqrt{3}$
2) $\sqrt{21}$
3) $2\sqrt{7}$
4) $4\sqrt{3}$

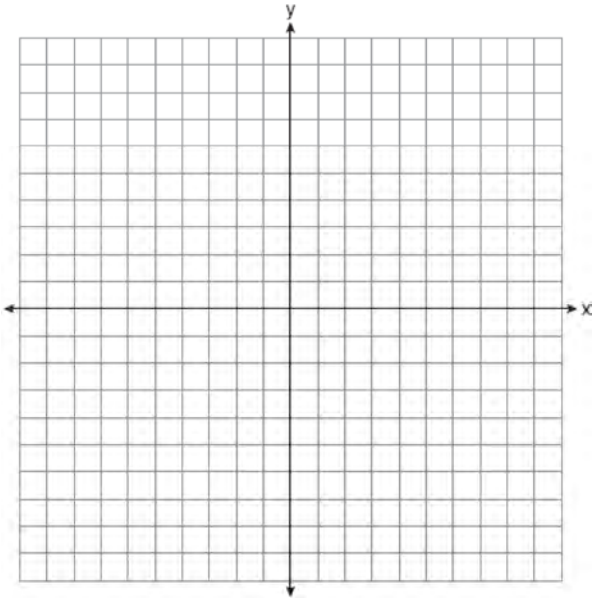

29 The image of $\overline{RS}$ after a reflection through the origin is $\overline{R'S'}$. If the coordinates of the endpoints of $\overline{RS}$ are $R(2,-3)$ and $S(5,1)$, state and label the coordinates of R' and S'. [The use of the set of axes below is optional.]

30 A paper container in the shape of a right circular cone has a radius of 3 inches and a height of 8 inches. Determine and state the number of cubic inches in the volume of the cone, in terms of π.

31 In isosceles triangle RST shown below, $\overline{RS} \cong \overline{RT}$, M and N are midpoints of $\overline{RS}$ and $\overline{RT}$, respectively, and $\overline{MN}$ is drawn. If $MN = 3.5$ and the perimeter of $\triangle RST$ is 25, determine and state the length of $\overline{NT}$.

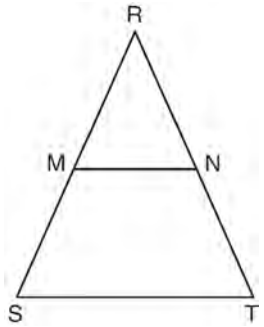

32 In the diagram below, $\triangle ABC$ is equilateral.

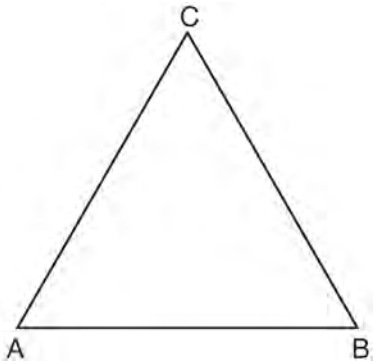

Using a compass and straightedge, construct a new equilateral triangle congruent to $\triangle ABC$ in the space below. [Leave all construction marks.]

33 Write an equation of the line that is perpendicular to the line whose equation is $2y = 3x + 12$ and that passes through the origin.

34 Rectangle $KLMN$ has vertices $K(0,4)$, $L(4,2)$, $M(1,-4)$, and $N(-3,-2)$. Determine and state the coordinates of the point of intersection of the diagonals.

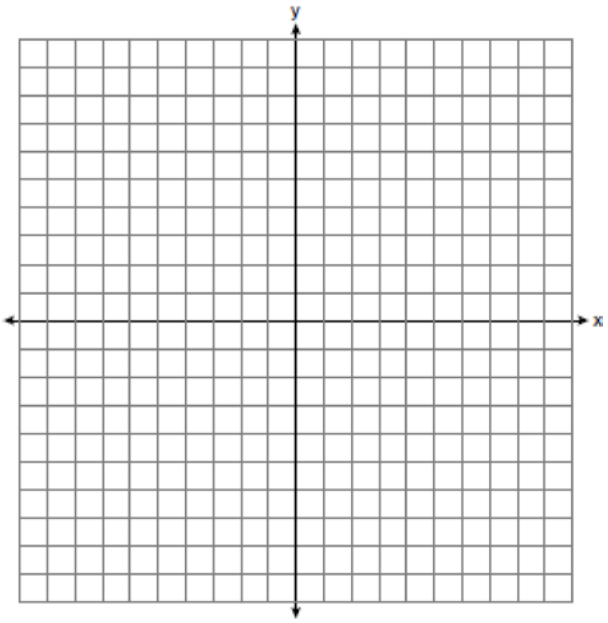

35 On the set of axes below, graph the locus of points 5 units from the point $(2,-3)$ and the locus of points 2 units from the line whose equation is $y=-1$. State the coordinates of all points that satisfy *both* conditions.

36 If $\overline{AB}$ is defined by the endpoints $A(4,2)$ and $B(8,6)$, write an equation of the line that is the perpendicular bisector of $\overline{AB}$.

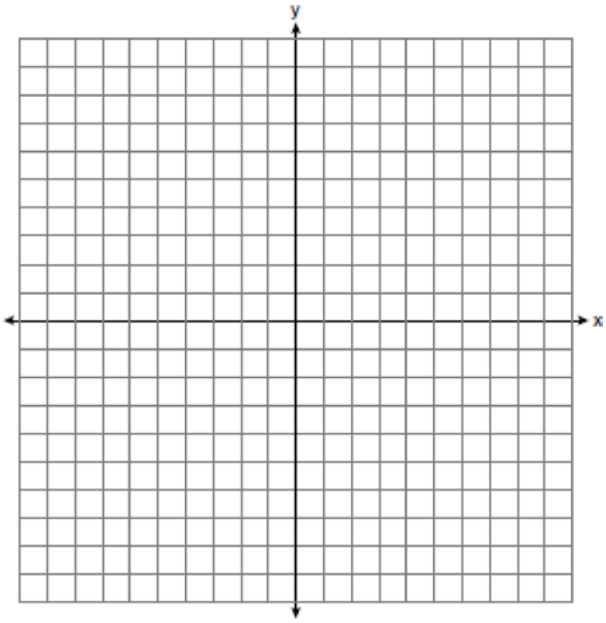

37 On the set of axes below, graph and label circle A whose equation is $(x+4)^2+(y-2)^2=16$ and circle B whose equation is $x^2+y^2=9$. Determine, in simplest radical form, the length of the line segment with endpoints at the centers of circles A and B.

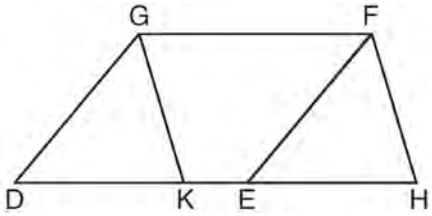

38 Given: Parallelogram $DEFG$, K and H are points on $\overrightarrow{DE}$ such that $\angle DGK \cong \angle EFH$ and $\overline{GK}$ and $\overline{FH}$ are drawn.

Prove: $\overline{DK} \cong \overline{EH}$

fall08ge
Answer Section

1 ANS: 3
The diagonals of an isosceles trapezoid are congruent. $5x + 3 = 11x - 5$.

$$6x = 18$$
$$x = 3$$

PTS: 2 REF: fall0801ge STA: G.G.40 TOP: Trapezoids

2 ANS: 4 PTS: 2 REF: fall0802ge STA: G.G.24
TOP: Negations

3 ANS: 1
$(x, y) \to (x + 3, y + 1)$

PTS: 2 REF: fall0803ge STA: G.G.54 TOP: Translations

4 ANS: 3 PTS: 2 REF: fall0804ge STA: G.G.18
TOP: Constructions

5 ANS: 3

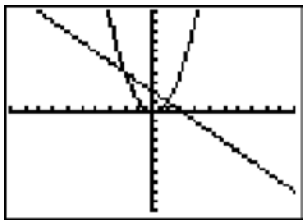

PTS: 2 REF: fall0805ge STA: G.G.70 TOP: Quadratic-Linear Systems

6 ANS: 2 PTS: 2 REF: fall0806ge STA: G.G.9
TOP: Planes

7 ANS: 1 PTS: 2 REF: fall0807ge STA: G.G.19
TOP: Constructions

8 ANS: 3
The lateral edges of a prism are parallel.

PTS: 2 REF: fall0808ge STA: G.G.10 TOP: Solids

9 ANS: 1
Since $\overline{AC} \cong \overline{BC}$, $m\angle A = m\angle B$ under the Isosceles Triangle Theorem.

PTS: 2 REF: fall0809ge STA: G.G.69 TOP: Triangles in the Coordinate Plane

10 ANS: 4
Median $\overline{BF}$ bisects $\overline{AC}$ so that $\overline{CF} \cong \overline{FA}$.

PTS: 2 REF: fall0810ge STA: G.G.24 TOP: Statements

11 ANS: 3
Because $\overline{OC}$ is a radius, its length is 5. Since $CE = 2\ OE = 3$. ΔEDO is a 3-4-5 triangle. If $ED = 4$, $BD = 8$.

PTS: 2 REF: fall0811ge STA: G.G.49 TOP: Chords

12 ANS: 2

The slope of a line in standard form is $-\frac{A}{B}$, so the slope of this line is $\frac{-2}{-1} = 2$. A parallel line would also have a slope of 2. Since the answers are in slope intercept form, find the y-intercept:

$$y = mx + b$$
$$-11 = 2(-3) + b$$
$$-5 = b$$

PTS: 2 REF: fall0812ge STA: G.G.65 TOP: Parallel and Perpendicular Lines

13 ANS: 2

$M_x = \frac{2 + (-4)}{2} = -1$. $M_Y = \frac{-3 + 6}{2} = \frac{3}{2}$.

PTS: 2 REF: fall0813ge STA: G.G.66 TOP: Midpoint

14 ANS: 3 PTS: 2 REF: fall0814ge STA: G.G.73
TOP: Equations of Circles

15 ANS: 1

$$\frac{3x^2 + 18x + 24}{3(x + 2)}$$

$$\frac{3(x^2 + 6x + 8)}{3(x + 2)}$$

$$\frac{3(x + 4)(x + 2)}{3(x + 2)}$$

$$x + 4$$

PTS: 2 REF: fall0815ge STA: G.G.12 TOP: Volume

16 ANS: 3 PTS: 2 REF: fall0816ge STA: G.G.1
TOP: Planes

17 ANS: 2

$$x^2 = 3(x + 18)$$
$$x^2 - 3x - 54 = 0$$
$$(x - 9)(x + 6) = 0$$
$$x = 9$$

PTS: 2 REF: fall0817ge STA: G.G.53 TOP: Segments Intercepted by Circle
KEY: tangent and secant

18 ANS: 4 PTS: 2 REF: fall0818ge STA: G.G.61
TOP: Analytical Representations of Transformations

19 ANS: 2

$7 + 18 > 6 + 12$

PTS: 2 REF: fall0819ge STA: G.G.33 TOP: Triangle Inequality Theorem

20 ANS: 1

$M_x = \frac{-2+6}{2} = 2$. $M_y = \frac{3+3}{2} = 3$. The center is $(2,3)$. $d = \sqrt{(-2-6)^2 + (3-3)^2} = \sqrt{64+0} = 8$. If the diameter is 8, the radius is 4 and $r^2 = 16$.

PTS: 2 REF: fall0820ge STA: G.G.71 TOP: Equations of Circles

21 ANS: 1

ΔPRT and ΔSRQ share $\angle R$ and it is given that $\angle RPT \cong \angle RSQ$.

PTS: 2 REF: fall0821ge STA: G.G.44 TOP: Similarity Proofs

22 ANS: 4

$3y + 1 = 6x + 4$. $2y + 1 = x - 9$

$3y = 6x + 3$ $\quad$ $2y = x - 10$

$y = 2x + 1$ $\quad$ $y = \frac{1}{2}x - 5$

PTS: 2 REF: fall0822ge STA: G.G.63 TOP: Parallel and Perpendicular Lines

23 ANS: 1

After the translation, the coordinates are $A'(-1,5)$ and $B'(3,4)$. After the dilation, the coordinates are $A''(-2,10)$ and $B''(6,8)$.

PTS: 2 REF: fall0823ge STA: G.G.58 TOP: Compositions of Transformations

24 ANS: 4 PTS: 2 REF: fall0824ge STA: G.G.50
TOP: Tangents KEY: common tangency

25 ANS: 3 PTS: 2 REF: fall0825ge STA: G.G.21
TOP: Centroid, Orthocenter, Incenter and Circumcenter

26 ANS: 4

Corresponding angles of similar triangles are congruent.

PTS: 2 REF: fall0826ge STA: G.G.45 TOP: Similarity
KEY: perimeter and area

27 ANS: 4

$(n-2)180 = (8-2)180 = 1080$. $\frac{1080}{8} = 135$.

PTS: 2 REF: fall0827ge STA: G.G.37 TOP: Interior and Exterior Angles of Polygons

28 ANS: 2

The slope of a line in standard form is $-\frac{A}{B}$ so the slope of this line is $-\frac{5}{3}$ Perpendicular lines have slope that are the opposite and reciprocal of each other.

PTS: 2 REF: fall0828ge STA: G.G.62 TOP: Parallel and Perpendicular Lines

29 ANS:

$2\sqrt{3}$. $x^2 = 3 \cdot 4$

$x = \sqrt{12} = 2\sqrt{3}$

PTS: 2 REF: fall0829ge STA: G.G.47 TOP: Similarity
KEY: altitude

30 ANS:

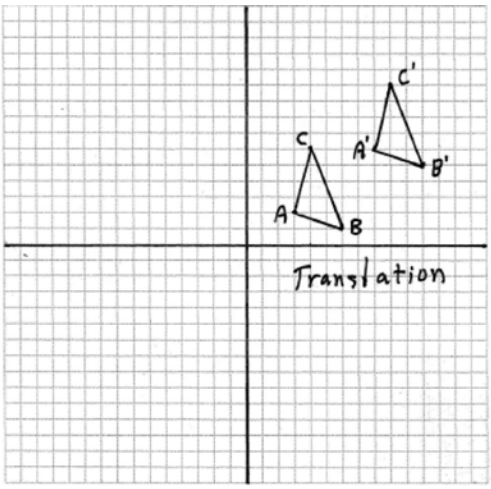

PTS: 2 REF: fall0830ge STA: G.G.55 TOP: Properties of Transformations

31 ANS:

25. $d = \sqrt{(-3-4)^2 + (1-25)^2} = \sqrt{49 + 576} = \sqrt{625} = 25.$

PTS: 2 REF: fall0831ge STA: G.G.67 TOP: Distance

32 ANS:

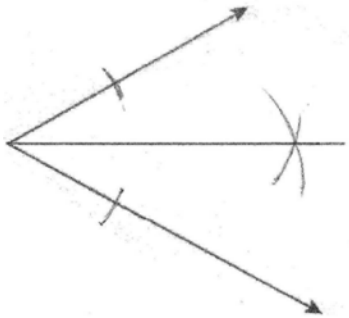

PTS: 2 REF: fall0832ge STA: G.G.17 TOP: Constructions

33 ANS:

22.4.

$$V = \pi r^2 h$$

$$12566.4 = \pi r^2 \cdot 8$$

$$r^2 = \frac{12566.4}{8\pi}$$

$$r \approx 22.4$$

PTS: 2 REF: fall0833ge STA: G.G.14 TOP: Volume and Lateral Area

34 ANS:

Contrapositive-If two angles of a triangle are not congruent, the sides opposite those angles are not congruent.

PTS: 2 REF: fall0834ge STA: G.G.26 TOP: Conditional Statements

35 ANS:

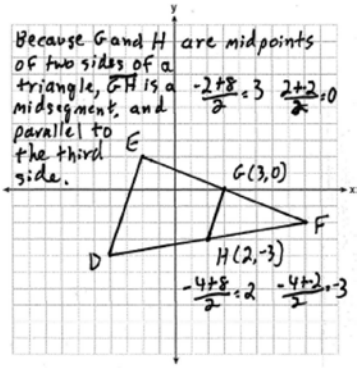

PTS: 4 REF: fall0835ge STA: G.G.42 TOP: Midsegments

36 ANS:

$\angle D$, $\angle G$ and 24° or $\angle E$, $\angle F$ and 84°. $m\widehat{FE} = \frac{2}{15} \times 360 = 48$. Since the chords forming $\angle D$ and $\angle G$ are intercepted by $\widehat{FE}$, their measure is 24°. $m\widehat{GD} = \frac{7}{15} \times 360 = 168$. Since the chords forming $\angle E$ and $\angle F$ are intercepted by $\widehat{GD}$, their measure is 84°.

PTS: 4 REF: fall0836ge STA: G.G.51 TOP: Arcs Determined by Angles
KEY: inscribed

37 ANS:

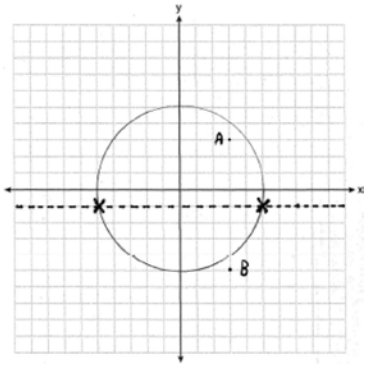

PTS: 4 REF: fall0837ge STA: G.G.23 TOP: Locus

38 ANS:

Because $\overline{AB} \parallel \overline{DC}$, $\overset{\frown}{AD} \cong \overset{\frown}{BC}$ since parallel chords intersect congruent arcs. $\angle BDC \cong \angle ACD$ because inscribed angles that intercept congruent arcs are congruent. $\overline{AD} \cong \overline{BC}$ since congruent chords intersect congruent arcs. $\angle DAC \cong \angle DBC$ because inscribed angles that intercept the same arc are congruent. Therefore, $\Delta ACD \cong \Delta BDC$ because of AAS.

PTS: 6 REF: fall0838ge STA: G.G.27 TOP: Circle Proofs

0609ge
Answer Section

1 ANS: 1
If $\angle A$ is at minimum (50°) and $\angle B$ is at minimum (90°), $\angle C$ is at maximum of 40° (180° - (50° + 90°)). If $\angle A$ is at maximum (60°) and $\angle B$ is at maximum (100°), $\angle C$ is at minimum of 20° (180° - (60° + 100°)).

PTS: 2 REF: 060901ge STA: G.G.30 TOP: Interior and Exterior Angles of Triangles

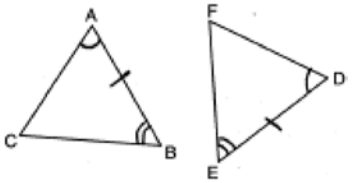

2 ANS: 3

PTS: 2 REF: 060902ge STA: G.G.28 TOP: Triangle Congruency

3 ANS: 1 PTS: 2 REF: 060903ge STA: G.G.56
TOP: Identifying Transformations

4 ANS: 4 PTS: 2 REF: 060904ge STA: G.G.13
TOP: Solids

5 ANS: 3 PTS: 2 REF: 060905ge STA: G.G.54
TOP: Reflections KEY: basic

6 ANS: 2
Parallel chords intercept congruent arcs. $m\widehat{AD} = m\widehat{BC} = 60$. $m\angle CDB = \frac{1}{2} m\widehat{BC} = 30$.

PTS: 2 REF: 060906ge STA: G.G.52 TOP: Chords

7 ANS: 2
The slope of $y = \frac{1}{2}x + 5$ is $\frac{1}{2}$. The slope of a perpendicular line is –2. $y = mx + b$.

$$5 = (-2)(-2) + b$$
$$b = 1$$

PTS: 2 REF: 060907ge STA: G.G.64 TOP: Parallel and Perpendicular Lines

8 ANS: 3 PTS: 2 REF: 060908ge STA: G.G.60
TOP: Identifying Transformations

9 ANS: 1
In an equilateral triangle, each interior angle is 60° and each exterior angle is 120° (180° - 120°). The sum of the three interior angles is 180° and the sum of the three exterior angles is 360°.

PTS: 2 REF: 060909ge STA: G.G.30 TOP: Interior and Exterior Angles of Triangles

10 ANS: 2 PTS: 2 REF: 060910ge STA: G.G.71
TOP: Equations of Circles

11 ANS: 2
Longest side of a triangle is opposite the largest angle. Shortest side is opposite the smallest angle.

PTS: 2 REF: 060911ge STA: G.G.34 TOP: Angle Side Relationship

12 ANS: 4 PTS: 2 REF: 060912ge STA: G.G.23
TOP: Locus
13 ANS: 4 PTS: 2 REF: 060913ge STA: G.G.26
TOP: Conditional Statements
14 ANS: 2
The centroid divides each median into segments whose lengths are in the ratio 2 : 1.

PTS: 2 REF: 060914ge STA: G.G.43 TOP: Centroid
15 ANS: 1
$\overline{AB} = 10$ since $\triangle ABC$ is a 6-8-10 triangle. $6^2 = 10x$

$$3.6 = x$$

PTS: 2 REF: 060915ge STA: G.G.47 TOP: Similarity
KEY: leg
16 ANS: 3
$4(x+4) = 8^2$

$4x + 16 = 64$

$x = 12$

PTS: 2 REF: 060916ge STA: G.G.53 TOP: Segments Intercepted by Circle
KEY: tangent and secant
17 ANS: 2

$\angle ACB$ and $\angle ECD$ are congruent vertical angles and $\angle CAB \cong \angle CED$. 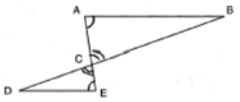

PTS: 2 REF: 060917ge STA: G.G.44 TOP: Similarity Proofs
18 ANS: 1 PTS: 2 REF: 060918ge STA: G.G.2
TOP: Planes
19 ANS: 4
$M_x = \frac{-6+1}{2} = -\frac{5}{2}$. $M_y = \frac{1+8}{2} = \frac{9}{2}$.

PTS: 2 REF: 060919ge STA: G.G.66 TOP: Midpoint
20 ANS: 1 PTS: 2 REF: 060920ge STA: G.G.74
TOP: Graphing Circles
21 ANS: 1
$V = \frac{1}{3}\pi r^2 h = \frac{1}{3}\pi \cdot 4^2 \cdot 12 \approx 201$

PTS: 2 REF: 060921ge STA: G.G.15 TOP: Volume and Lateral Area
22 ANS: 4 PTS: 2 REF: 060922ge STA: G.G.73
TOP: Equations of Circles

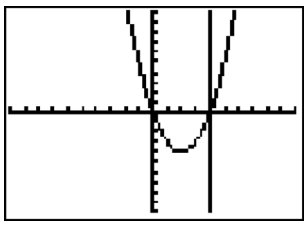

23 ANS: 1

$y = x^2 - 4x = (4)^2 - 4(4) = 0$. (4,0) is the only intersection.

PTS: 2 REF: 060923ge STA: G.G.70 TOP: Quadratic-Linear Systems

24 ANS: 4

(4) is not true if $\angle PQR$ is obtuse.

PTS: 2 REF: 060924ge STA: G.G.32 TOP: Exterior Angle Theorem

25 ANS: 3 PTS: 2 REF: 060925ge STA: G.G.17
TOP: Constructions

26 ANS: 2

The slope of $2x + 3y = 12$ is $-\frac{A}{B} = -\frac{2}{3}$. The slope of a perpendicular line is $\frac{3}{2}$. Rewritten in slope intercept form, (2) becomes $y = \frac{3}{2}x + 3$.

PTS: 2 REF: 060926ge STA: G.G.63 TOP: Parallel and Perpendicular Lines

27 ANS: 4

$\triangle ABC \sim \triangle DBE$. $\frac{\overline{AB}}{\overline{DB}} = \frac{\overline{AC}}{\overline{DE}}$

$\frac{9}{2} = \frac{x}{3}$

$x = 13.5$

PTS: 2 REF: 060927ge STA: G.G.46 TOP: Side Splitter Theorem

28 ANS: 3 PTS: 2 REF: 060928ge STA: G.G.8
TOP: Planes

29 ANS:

20.

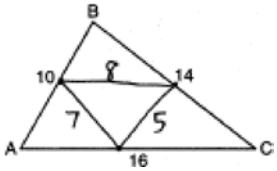

The sides of the triangle formed by connecting the midpoints are half the sides of the original triangle.

$5 + 7 + 8 = 20$.

PTS: 2 REF: 060929ge STA: G.G.42 TOP: Midsegments

30 ANS:

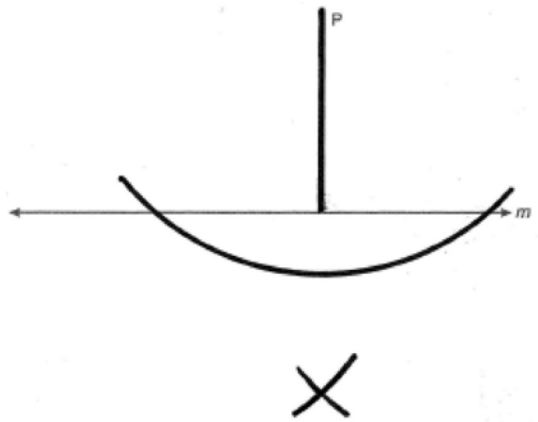

PTS: 2 REF: 060930ge STA: G.G.19 TOP: Constructions

31 ANS:

$y = -2x + 14$. The slope of $2x + y = 3$ is $\frac{-A}{B} = \frac{-2}{1} = -2$. $y = mx + b$.

$4 = (-2)(5) + b$

$b = 14$

PTS: 2 REF: 060931ge STA: G.G.65 TOP: Parallel and Perpendicular Lines

32 ANS:

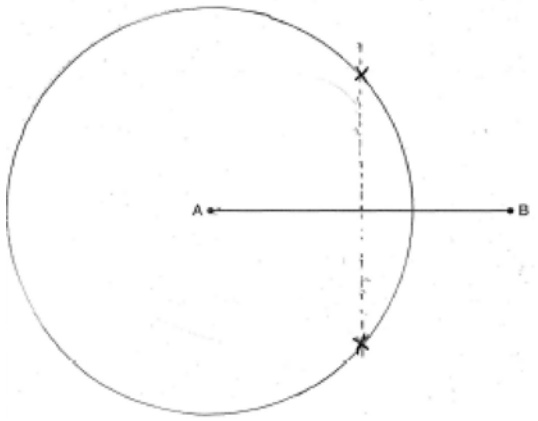

PTS: 2 REF: 060932ge STA: G.G.22 TOP: Locus

33 ANS:

True. The first statement is true and the second statement is false. In a disjunction, if either statement is true, the disjunction is true.

PTS: 2 REF: 060933ge STA: G.G.25 TOP: Compound Statements
KEY: disjunction

34 ANS:
20. $5x + 10 = 4x + 30$

$x = 20$

PTS: 2 REF: 060934ge STA: G.G.45 TOP: Similarity
KEY: basic

35 ANS:
18. If the ratio of *TA* to *AC* is 1:3, the ratio of *TE* to *ES* is also 1:3. $x + 3x = 24$. $3(6) = 18$.

$x = 6$

PTS: 4 REF: 060935ge STA: G.G.50 TOP: Tangents
KEY: common tangency

36 ANS:

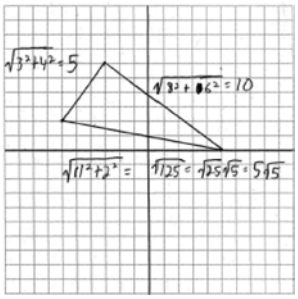

$15 + 5\sqrt{5}$.

PTS: 4 REF: 060936ge STA: G.G.69 TOP: Triangles in the Coordinate Plane

37 ANS:

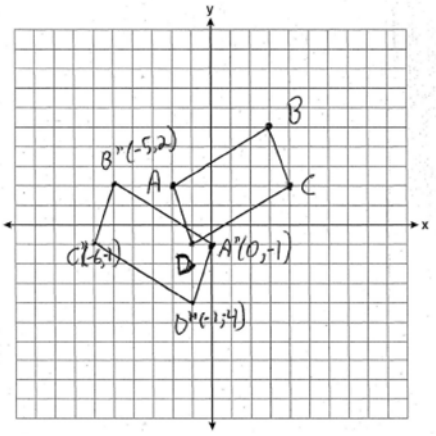

PTS: 4 REF: 060937ge STA: G.G.54 TOP: Compositions of Transformations
KEY: grids

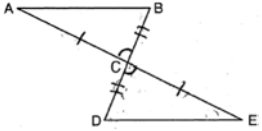

38 ANS:

$\overline{AC} \cong \overline{EC}$ and $\overline{DC} \cong \overline{BC}$ because of the definition of midpoint. $\angle ACB \cong \angle ECD$ because of vertical angles. $\triangle ABC \cong \triangle EDC$ because of SAS. $\angle CDE \cong \angle CBA$ because of CPCTC. $\overline{BD}$ is a transversal intersecting $\overline{AB}$ and $\overline{ED}$. Therefore $\overline{AB} \parallel \overline{DE}$ because $\angle CDE$ and $\angle CBA$ are congruent alternate interior angles.

PTS: 6 REF: 060938ge STA: G.G.27 TOP: Triangle Proofs

0809ge
Answer Section

1 ANS: 4
The marked 60º angle and the angle above it are on the same straight line and supplementary. This unmarked supplementary angle is 120º. Because the unmarked 120º angle and the marked 120º angle are alternate exterior angles and congruent, $d \parallel e$.

PTS: 2 REF: 080901ge STA: G.G.35 TOP: Parallel Lines and Transversals
2 ANS: 3 PTS: 2 REF: 080902ge STA: G.G.17
TOP: Constructions
3 ANS: 4
$180 - (40 + 40) = 100$

PTS: 2 REF: 080903ge STA: G.G.31 TOP: Isosceles Triangle Theorem
4 ANS: 2
Parallel chords intercept congruent arcs. $m\overset{\frown}{AC} = m\overset{\frown}{BD} = 30$. $180 - 30 - 30 = 120$.

PTS: 2 REF: 080904ge STA: G.G.52 TOP: Chords
5 ANS: 4 PTS: 2 REF: 080905ge STA: G.G.29
TOP: Triangle Congruency
6 ANS: 2
A dilation affects distance, not angle measure.

PTS: 2 REF: 080906ge STA: G.G.60 TOP: Identifying Transformations
7 ANS: 1
$\angle DCB$ and $\angle ADC$ are supplementary adjacent angles of a parallelogram. $180 - 120 = 60$. $\angle 2 = 60 - 45 = 15$.

PTS: 2 REF: 080907ge STA: G.G.38 TOP: Parallelograms
8 ANS: 1
Translations and reflections do not affect distance.

PTS: 2 REF: 080908ge STA: G.G.59 TOP: Properties of Transformations
9 ANS: 3
The slope of $y = x + 2$ is 1. The slope of $y - x = -1$ is $\frac{-A}{B} = \frac{-(-1)}{1} = 1$.

PTS: 2 REF: 080909ge STA: G.G.63 TOP: Parallel and Perpendicular Lines
10 ANS: 2
$M_x = \frac{-2+6}{2} = 2$. $M_y = \frac{-4+2}{2} = -1$

PTS: 2 REF: 080910ge STA: G.G.66 TOP: Midpoint
11 ANS: 1 PTS: 2 REF: 080911ge STA: G.G.73
TOP: Equations of Circles

12 ANS: 4

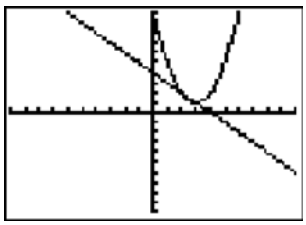

$y + x = 4$. $x^2 - 6x + 10 = -x + 4$. $y + x = 4$. $y + 2 = 4$

$y = -x + 4$ $x^2 - 5x + 6 = 0$ $y + 3 = 4$ $y = 2$

$(x - 3)(x - 2) = 0$ $y = 1$

$x = 3$ or 2

PTS: 2 REF: 080912ge STA: G.G.70 TOP: Quadratic-Linear Systems

13 ANS: 3 PTS: 2 REF: 080913ge STA: G.G.28
TOP: Triangle Congruency

14 ANS: 4 PTS: 2 REF: 080914ge STA: G.G.7
TOP: Planes

15 ANS: 4 PTS: 2 REF: 080915ge STA: G.G.56
TOP: Identifying Transformations

16 ANS: 2
$6 + 17 > 22$

PTS: 2 REF: 080916ge STA: G.G.33 TOP: Triangle Inequality Theorem

17 ANS: 4
The slope of $y = -\frac{2}{3}x - 5$ is $-\frac{2}{3}$. Perpendicular lines have slope that are opposite reciprocals.

PTS: 2 REF: 080917ge STA: G.G.62 TOP: Parallel and Perpendicular Lines

18 ANS: 1 PTS: 2 REF: 080918ge STA: G.G.41
TOP: Special Quadrilaterals

19 ANS: 1
$d = \sqrt{(-4-2)^2 + (5-(-5))^2} = \sqrt{36 + 100} = \sqrt{136} = \sqrt{4} \cdot \sqrt{34} = 2\sqrt{34}$.

PTS: 2 REF: 080919ge STA: G.G.67 TOP: Distance

20 ANS: 3

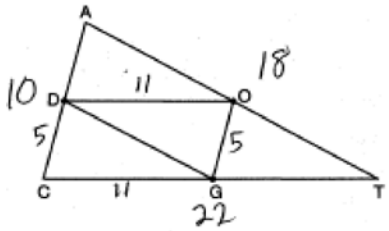

PTS: 2 REF: 080920ge STA: G.G.42 TOP: Midsegments

21 ANS: 2 PTS: 2 REF: 080921ge STA: G.G.72
TOP: Equations of Circles

22 ANS: 4

Let $\overline{AD} = x$. $36x = 12^2$

$x = 4$

PTS: 2 REF: 080922ge STA: G.G.47 TOP: Similarity
KEY: leg

23 ANS: 2

$4(4x - 3) = 3(2x + 8)$

$16x - 12 = 6x + 24$

$10x = 36$

$x = 3.6$

PTS: 2 REF: 080923ge STA: G.G.53 TOP: Segments Intercepted by Circle
KEY: two chords

24 ANS: 3 PTS: 2 REF: 080924ge STA: G.G.24
TOP: Negations

25 ANS: 4 PTS: 2 REF: 080925ge STA: G.G.21
TOP: Centroid, Orthocenter, Incenter and Circumcenter

26 ANS: 1

$V = \pi r^2 h$

$1000 = \pi r^2 \cdot 8$

$r^2 = \frac{1000}{8\pi}$

$r \approx 6.3$

PTS: 2 REF: 080926ge STA: G.G.14 TOP: Volume and Lateral Area

27 ANS: 2 PTS: 2 REF: 080927ge STA: G.G.4
TOP: Planes

28 ANS: 3 PTS: 2 REF: 080928ge STA: G.G.50
TOP: Tangents KEY: common tangency

29 ANS:

3. The non-parallel sides of an isosceles trapezoid are congruent. $2x + 5 = 3x + 2$

$x = 3$

PTS: 2 REF: 080929ge STA: G.G.40 TOP: Trapezoids

30 ANS:

2016. $V = \frac{1}{3}Bh = \frac{1}{3}s^2h = \frac{1}{3}12^2 \cdot 42 = 2016$

PTS: 2 REF: 080930ge STA: G.G.13 TOP: Volume

31 ANS:

$y = \frac{2}{3}x - 9$. The slope of $2x - 3y = 11$ is $-\frac{A}{B} = \frac{-2}{-3} = \frac{2}{3}$. $-5 = \left(\frac{2}{3}\right)(6) + b$

$$-5 = 4 + b$$
$$b = -9$$

PTS: 2 REF: 080931ge STA: G.G.65 TOP: Parallel and Perpendicular Lines

32 ANS:

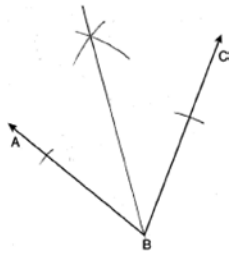

PTS: 2 REF: 080932ge STA: G.G.17 TOP: Constructions

33 ANS:

26. $x + 3x + 5x - 54 = 180$

$$9x = 234$$
$$x = 26$$

PTS: 2 REF: 080933ge STA: G.G.30 TOP: Interior and Exterior Angles of Triangles

34 ANS:

$\overline{AC}$. $m\angle BCA = 63$ and $m\angle ABC = 80$. $\overline{AC}$ is the longest side as it is opposite the largest angle.

PTS: 2 REF: 080934ge STA: G.G.34 TOP: Angle Side Relationship

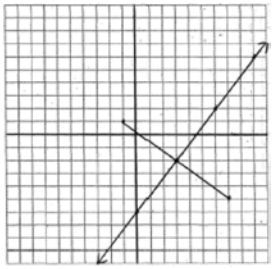

35 ANS:

$y = \frac{4}{3}x - 6$. $M_x = \frac{-1+7}{2} = 3$ The perpendicular bisector goes through $(3, -2)$ and has a slope of $\frac{4}{3}$.

$$M_y = \frac{1+(-5)}{2} = -2$$

$$m = \frac{1-(-5)}{-1-7} = -\frac{3}{4}$$

$y - y_M = m(x - x_M)$.

$$y - 1 = \frac{4}{3}(x - 2)$$

PTS: 4 REF: 080935ge STA: G.G.68 TOP: Perpendicular Bisector

36 ANS:

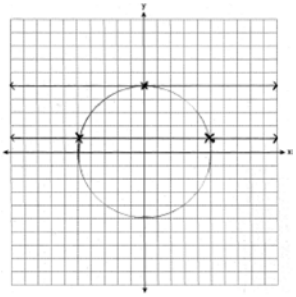

PTS: 4 REF: 080936ge STA: G.G.23 TOP: Locus

37 ANS:

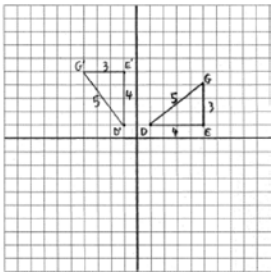

$D'(-1, 1)$, $E'(-1, 5)$, $G'(-4, 5)$

PTS: 4 REF: 080937ge STA: G.G.55 TOP: Properties of Transformations

38 ANS:

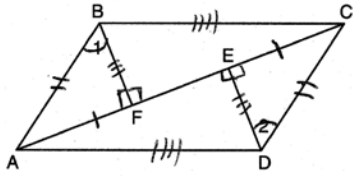

$\overline{FE} \cong \overline{FE}$ (Reflexive Property); $\overline{AE} - \overline{FE} \cong \overline{FC} - \overline{EF}$ (Line Segment Subtraction Theorem); $\overline{AF} \cong \overline{CE}$ (Substitution); $\angle BFA \cong \angle DEC$ (All right angles are congruent); $\Delta BFA \cong \Delta DEC$ (AAS); $\overline{AB} \cong \overline{CD}$ and $\overline{BF} \cong \overline{DE}$ (CPCTC); $\angle BFC \cong \angle DEA$ (All right angles are congruent); $\Delta BFC \cong \Delta DEA$ (SAS); $\overline{AD} \cong \overline{CB}$ (CPCTC); *ABCD* is a parallelogram (opposite sides of quadrilateral *ABCD* are congruent)

PTS: 6 REF: 080938ge STA: G.G.27 TOP: Quadrilateral Proofs

0110ge
Answer Section

1 ANS: 2

The length of the midsegment of a trapezoid is the average of the lengths of its bases. $\frac{x+30}{2} = 44.$

$$x + 30 = 88$$
$$x = 58$$

PTS: 2 REF: 011001ge STA: G.G.40 TOP: Trapezoids

2 ANS: 1

$x + 2x + 2 + 3x + 4 = 180$

$6x + 6 = 180$

$x = 29$

PTS: 2 REF: 011002ge STA: G.G.30 TOP: Interior and Exterior Angles of Triangles

3 ANS: 2 PTS: 2 REF: 011003ge STA: G.G.55
TOP: Properties of Transformations

4 ANS: 2 PTS: 2 REF: 011004ge STA: G.G.17
TOP: Constructions

5 ANS: 1

The closer a chord is to the center of a circle, the longer the chord.

PTS: 2 REF: 011005ge STA: G.G.49 TOP: Chords

6 ANS: 2 PTS: 2 REF: 011006ge STA: G.G.56
TOP: Isometries

7 ANS: 3 PTS: 2 REF: 011007ge STA: G.G.31
TOP: Isosceles Triangle Theorem

8 ANS: 4

$x^2 = (4 + 5) \times 4$

$x^2 = 36$

$x = 6$

PTS: 2 REF: 011008ge STA: G.G.53 TOP: Segments Intercepted by Circle
KEY: tangent and secant

9 ANS: 4 PTS: 2 REF: 011009ge STA: G.G.19
TOP: Constructions

10 ANS: 3 PTS: 2 REF: 011010ge STA: G.G.71
TOP: Equations of Circles

11 ANS: 2 PTS: 2 REF: 011011ge STA: G.G.22
TOP: Locus

12 ANS: 4 PTS: 2 REF: 011012ge STA: G.G.1
TOP: Planes

13 ANS: 1

Opposite sides of a parallelogram are congruent. $4x - 3 = x + 3$. $SV = (2) + 3 = 5$.

$$3x = 6$$
$$x = 2$$

PTS: 2 REF: 011013ge STA: G.G.38 TOP: Parallelograms

14 ANS: 3

$m = \frac{-A}{B} = \frac{5}{2}$. $m = \frac{-A}{B} = \frac{10}{4} = \frac{5}{2}$

PTS: 2 REF: 011014ge STA: G.G.63 TOP: Parallel and Perpendicular Lines

15 ANS: 2

$\frac{87 + 35}{2} = \frac{122}{2} = 61$

PTS: 2 REF: 011015ge STA: G.G.51 TOP: Arcs Determined by Angles
KEY: inside circle

16 ANS: 1

$a^2 + (5\sqrt{2})^2 = (2\sqrt{15})^2$

$a^2 + (25 \times 2) = 4 \times 15$

$a^2 + 50 = 60$

$a^2 = 10$

$a = \sqrt{10}$

PTS: 2 REF: 011016ge STA: G.G.48 TOP: Pythagorean Theorem

17 ANS: 4

$d = \sqrt{(-3-1)^2 + (2-0)^2} = \sqrt{16+4} = \sqrt{20} = \sqrt{4} \cdot \sqrt{5} = 2\sqrt{5}$

PTS: 2 REF: 011017ge STA: G.G.67 TOP: Distance

18 ANS: 4

The slope of $y = -3x + 2$ is -3. The perpendicular slope is $\frac{1}{3}$. $-1 = \frac{1}{3}(3) + b$

$$-1 = 1 + b$$
$$b = -2$$

PTS: 2 REF: 011018ge STA: G.G.64 TOP: Parallel and Perpendicular Lines

19 ANS: 4 PTS: 2 REF: 011019ge STA: G.G.44
TOP: Similarity Proofs

20 ANS: 2 PTS: 2 REF: 011020ge STA: G.G.74
TOP: Graphing Circles

21 ANS: 1

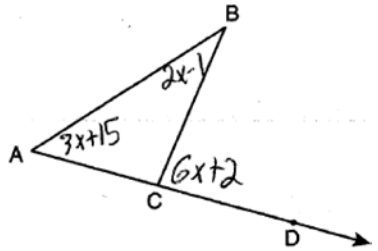

$$3x + 15 + 2x - 1 = 6x + 2$$
$$5x + 14 = 6x + 2$$
$$x = 12$$

PTS: 2 REF: 011021ge STA: G.G.32 TOP: Exterior Angle Theorem

22 ANS: 2

Because the triangles are similar, $\frac{\text{m}\angle A}{\text{m}\angle D} = 1$

PTS: 2 REF: 011022ge STA: G.G.45 TOP: Similarity
KEY: perimeter and area

23 ANS: 3

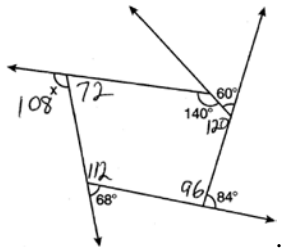

. The sum of the interior angles of a pentagon is $(5 - 2)180 = 540$.

PTS: 2 REF: 011023ge STA: G.G.36 TOP: Interior and Exterior Angles of Polygons

24 ANS: 1 PTS: 2 REF: 011024ge STA: G.G.3
TOP: Planes

25 ANS: 3

$m = \frac{-A}{B} = -\frac{3}{4}$

PTS: 2 REF: 011025ge STA: G.G.62 TOP: Parallel and Perpendicular Lines

26 ANS: 1

$A'(2, 4)$

PTS: 2 REF: 011023ge STA: G.G.54 TOP: Compositions of Transformations
KEY: basic

27 ANS: 3

$V = \pi r^2 h = \pi \cdot 6^2 \cdot 27 = 972\pi$

PTS: 2 REF: 011027ge STA: G.G.14 TOP: Volume and Lateral Area

28 ANS: 3 PTS: 2 REF: 011028ge STA: G.G.26
TOP: Conditional Statements

29 ANS:

67. $\frac{180-46}{2}=67$

PTS: 2 REF: 011029ge STA: G.G.31 TOP: Isosceles Triangle Theorem

30 ANS:

4. $l_1w_1h_1 = l_2w_2h_2$

$10\times 2\times h = 5\times w_2\times h$

$20 = 5w_2$

$w_2 = 4$

PTS: 2 REF: 011030ge STA: G.G.11 TOP: Volume

31 ANS:

$(6,-4)$. $C_x = \frac{Q_x+R_x}{2}$. $C_y = \frac{Q_y+R_y}{2}$.

$3.5 = \frac{1+R_x}{2}$ $\quad 2 = \frac{8+R_y}{2}$

$7 = 1+R_x$ $\quad 4 = 8+R_y$

$6 = R_x$ $\quad -4 = R_y$

PTS: 2 REF: 011031ge STA: G.G.66 TOP: Midpoint

32 ANS:

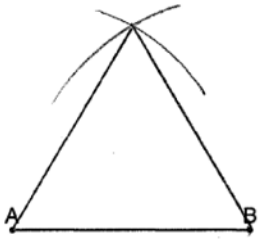

PTS: 2 REF: 011032ge STA: G.G.20 TOP: Constructions

33 ANS:

5. $\frac{3}{x}=\frac{6+3}{15}$

$9x = 45$

$x = 5$

PTS: 2 REF: 011033ge STA: G.G.46 TOP: Side Splitter Theorem

34 ANS:

6. The centroid divides each median into segments whose lengths are in the ratio 2 : 1. $\overline{TD} = 6$ and $\overline{DB} = 3$

PTS: 2 REF: 011034ge STA: G.G.43 TOP: Centroid

35 ANS:
36, because a dilation does not affect angle measure. 10, because a dilation does affect distance.

PTS: 4 REF: 011035ge STA: G.G.59 TOP: Properties of Transformations

36 ANS:
$\overline{JK} \cong \overline{LM}$ because opposite sides of a parallelogram are congruent. $\overline{LM} \cong \overline{LN}$ because of the Isosceles Triangle Theorem. $\overline{LM} \cong \overline{JM}$ because of the transitive property. $JKLM$ is a rhombus because all sides are congruent.

PTS: 4 REF: 011036ge STA: G.G.27 TOP: Quadrilateral Proofs

37 ANS:

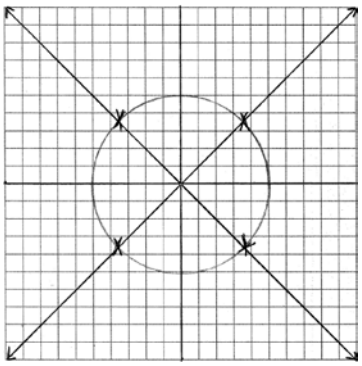

PTS: 4 REF: 011037ge STA: G.G.23 TOP: Locus

38 ANS:

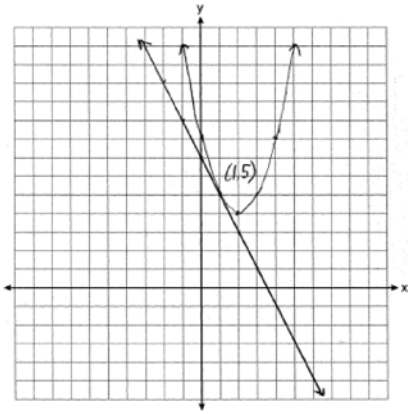

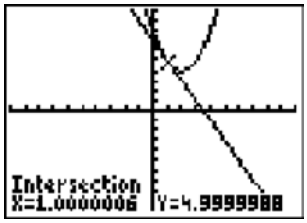

PTS: 6 REF: 011038ge STA: G.G.70 TOP: Quadratic-Linear Systems

0610ge
Answer Section

1 ANS: 1
Parallel lines intercept congruent arcs.

PTS: 2 REF: 061001ge STA: G.G.52 TOP: Chords
2 ANS: 2 PTS: 2 REF: 061002ge STA: G.G.24
TOP: Negations
3 ANS: 4 PTS: 2 REF: 061003ge STA: G.G.10
TOP: Solids
4 ANS: 3 PTS: 2 REF: 061004ge STA: G.G.31
TOP: Isosceles Triangle Theorem
5 ANS: 1 PTS: 2 REF: 061005ge STA: G.G.55
TOP: Properties of Transformations
6 ANS: 4
$L = 2\pi rh = 2\pi \cdot 5 \cdot 11 \approx 345.6$

PTS: 2 REF: 061006ge STA: G.G.14 TOP: Volume and Lateral Area
7 ANS: 2 PTS: 2 REF: 061007ge STA: G.G.35
TOP: Parallel Lines and Transversals
8 ANS: 4 PTS: 2 REF: 061008ge STA: G.G.40
TOP: Trapezoids
9 ANS: 1 PTS: 2 REF: 061009ge STA: G.G.26
TOP: Converse
10 ANS: 1 PTS: 2 REF: 061010ge STA: G.G.34
TOP: Angle Side Relationship
11 ANS: 3

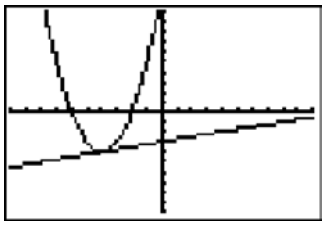

PTS: 2 REF: 061011ge STA: G.G.70 TOP: Quadratic-Linear Systems
12 ANS: 1 PTS: 2 REF: 061012ge STA: G.G.20
TOP: Constructions
13 ANS: 1 PTS: 2 REF: 061013ge STA: G.G.50
TOP: Tangents KEY: point of tangency
14 ANS: 4
The radius is 4. $r^2 = 16$.

PTS: 2 REF: 061014ge STA: G.G.72 TOP: Equations of Circles
15 ANS: 4 PTS: 2 REF: 061015ge STA: G.G.56
TOP: Identifying Transformations

16 ANS: 3

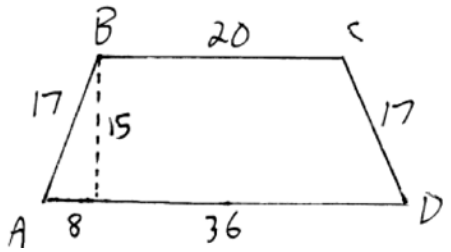

$\frac{36-20}{2} = 8.$ $\sqrt{17^2 - 8^2} = 15$

PTS: 2 REF: 061016ge STA: G.G.40 TOP: Trapezoids

17 ANS: 3 PTS: 2 REF: 061017ge STA: G.G.1
TOP: Planes

18 ANS: 4 PTS: 2 REF: 061018ge STA: G.G.56
TOP: Identifying Transformations

19 ANS: 3

$\frac{36+20}{2} = 28$

PTS: 2 REF: 061019ge STA: G.G.51 TOP: Arcs Determined by Angles
KEY: inside circle

20 ANS: 2 PTS: 2 REF: 061020ge STA: G.G.19
TOP: Constructions

21 ANS: 4

$d = \sqrt{(146-(-4))^2 + (52-2)^2} = \sqrt{25,000} \approx 158.1$

PTS: 2 REF: 061021ge STA: G.G.67 TOP: Distance

22 ANS: 2 PTS: 2 REF: 061022ge STA: G.G.62
TOP: Parallel and Perpendicular Lines

23 ANS: 2

$(d+4)4 = 12(6)$

$4d + 16 = 72$

$d = 14$

$r = 7$

PTS: 2 REF: 061023ge STA: G.G.53 TOP: Segments Intercepted by Circle
KEY: two secants

24 ANS: 2

$$x^2 + (x+7)^2 = 13^2$$
$$x^2 + x^2 + 7x + 7x + 49 = 169$$
$$2x^2 + 14x - 120 = 0$$
$$x^2 + 7x - 60 = 0$$
$$(x+12)(x-5) = 0$$
$$x = 5$$
$$2x = 10$$

PTS: 2 REF: 061024ge STA: G.G.48 TOP: Pythagorean Theorem

25 ANS: 4

$\overline{BG}$ is also an angle bisector since it intersects the concurrence of $\overline{CD}$ and $\overline{AE}$

PTS: 2 REF: 061025ge STA: G.G.21
KEY: Centroid, Orthocenter, Incenter and Circumcenter

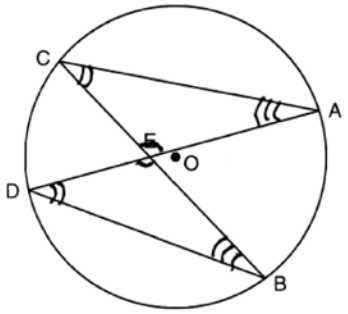

26 ANS: 2

PTS: 2 REF: 061026ge STA: G.G.51 TOP: Arcs Determined by Angles
KEY: inscribed

27 ANS: 1

$$-2\left(-\frac{1}{2}y = 6x + 10\right)$$
$$y = -12x - 20$$

PTS: 2 REF: 061027ge STA: G.G.63 TOP: Parallel and Perpendicular Lines

28 ANS: 2

Adjacent sides of a rectangle are perpendicular and have opposite and reciprocal slopes.

PTS: 2 REF: 061028ge STA: G.G.69 TOP: Quadrilaterals in the Coordinate Plane

29 ANS:

452. $SA = 4\pi r^2 = 4\pi \cdot 6^2 = 144\pi \approx 452$

PTS: 2 REF: 061029ge STA: G.G.16 TOP: Volume and Surface Area

30 ANS:

37. Since $\overline{DE}$ is a midsegment, $AC = 14$. $10 + 13 + 14 = 37$

PTS: 2 REF: 061030ge STA: G.G.42 TOP: Midsegments

31 ANS:

34. $2x - 12 + x + 90 = 180$

$$3x + 78 = 90$$

$$3x = 102$$

$$x = 34$$

PTS: 2 REF: 061031ge STA: G.G.30 TOP: Interior and Exterior Angles of Triangles

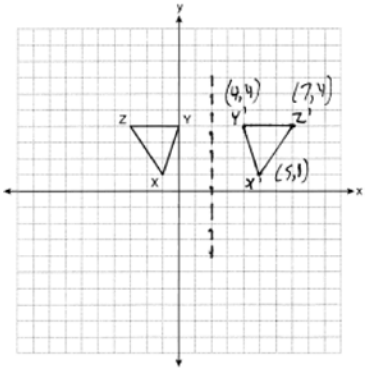

32 ANS:

PTS: 2 REF: 061032ge STA: G.G.54 TOP: Reflections

KEY: grids

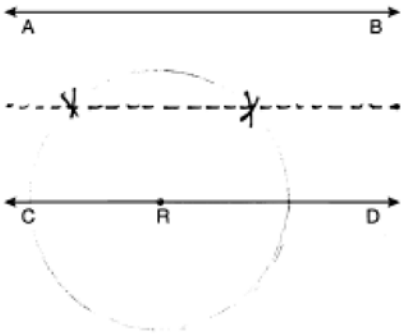

33 ANS:

PTS: 2 REF: 061033ge STA: G.G.22 TOP: Locus

34 ANS:

18. $V = \frac{1}{3}Bh = \frac{1}{3}lwh$

$288 = \frac{1}{3} \cdot 8 \cdot 6 \cdot h$

$288 = 16h$

$18 = h$

PTS: 2 REF: 061034ge STA: G.G.13 TOP: Volume

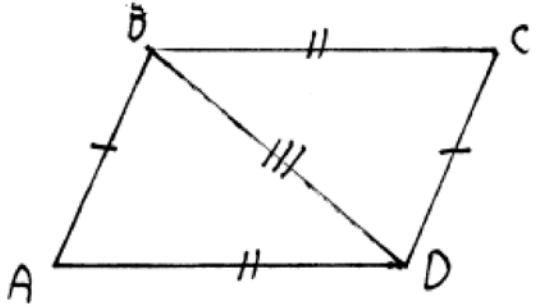

35 ANS:

$\overline{BD} \cong \overline{DB}$ (Reflexive Property); $\Delta ABD \cong \Delta CDB$ (SSS); $\angle BDC \cong \angle ABD$ (CPCTC).

PTS: 4 REF: 061035ge STA: G.G.27 TOP: Quadrilateral Proofs

36 ANS:

$y = \frac{2}{3}x + 1$. $2y + 3x = 6$

$2y = -3x + 6$

$y = -\frac{3}{2}x + 3$

$m = -\frac{3}{2}$

$m_{\perp} = \frac{2}{3}$

. $y = mx + b$

$5 = \frac{2}{3}(6) + b$

$5 = 4 + b$

$1 = b$

$y = \frac{2}{3}x + 1$

PTS: 4 REF: 061036ge STA: G.G.64 TOP: Parallel and Perpendicular Lines

37 ANS:

Midpoint: $\left(\frac{-4+4}{2}, \frac{2+(-4)}{2}\right) = (0, -1)$. Distance: $d = \sqrt{(-4-4)^2 + (2-(-4))^2} = \sqrt{100} = 10$

$r = 5$

$r^2 = 25$

$x^2 + (y+1)^2 = 25$

PTS: 4 REF: 061037ge STA: G.G.71 TOP: Equations of Circles

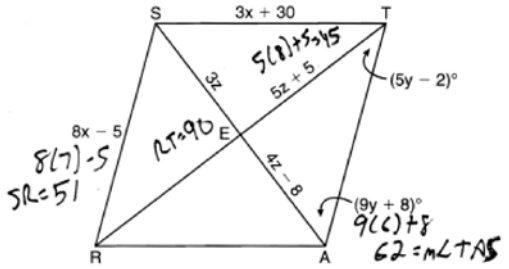

38 ANS:

$8x - 5 = 3x + 30.$ $4z - 8 = 3z.$ $9y + 8 + 5y - 2 = 90.$

$5x = 35$ $z = 8$ $14y + 6 = 90$

$x = 7$ $14y = 84$

$y = 6$

PTS: 6 REF: 061038ge STA: G.G.39 TOP: Special Parallelograms

0810ge
Answer Section

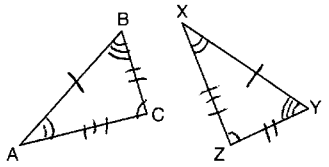

1 ANS: 4

PTS: 2 REF: 081001ge STA: G.G.29 TOP: Triangle Congruency

2 ANS: 3 PTS: 2 REF: 081002ge STA: G.G.9
TOP: Planes

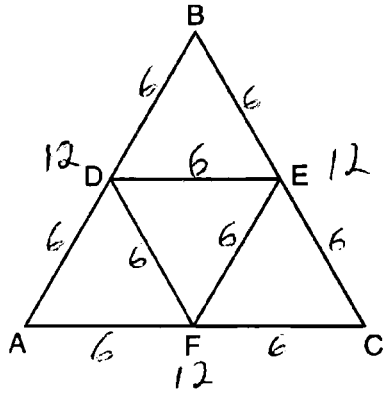

3 ANS: 1

PTS: 2 REF: 081003ge STA: G.G.42 TOP: Midsegments

4 ANS: 3

$$(x+3)^2 - 4 = 2x + 5$$
$$x^2 + 6x + 9 - 4 = 2x + 5$$
$$x^2 + 4x = 0$$
$$x(x+4) = 0$$
$$x = 0, -4$$

PTS: 2 REF: 081004ge STA: G.G.70 TOP: Quadratic-Linear Systems

5 ANS: 4 PTS: 2 REF: 081005ge STA: G.G.18
TOP: Constructions

6 ANS: 4
$180 - (50 + 30) = 100$

PTS: 2 REF: 081006ge STA: G.G.45 TOP: Similarity
KEY: basic

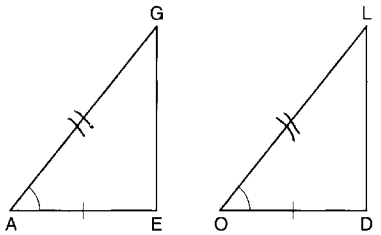

7 ANS: 2

PTS: 2 REF: 081007ge STA: G.G.28 TOP: Triangle Congruency

8 ANS: 1 PTS: 2 REF: 081008ge STA: G.G.3
TOP: Planes

9 ANS: 1 PTS: 2 REF: 081009ge STA: G.G.73
TOP: Equations of Circles

10 ANS: 4

The slope of a line in standard form is $-\frac{A}{B}$, so the slope of this line is $\frac{-4}{2} = -2$. A parallel line would also have a slope of -2. Since the answers are in slope intercept form, find the y-intercept:

$$y = mx + b$$
$$3 = -2(7) + b$$
$$17 = b$$

PTS: 2 REF: 081010ge STA: G.G.65 TOP: Parallel and Perpendicular Lines

11 ANS: 4
Longest side of a triangle is opposite the largest angle. Shortest side is opposite the smallest angle.

PTS: 2 REF: 081011ge STA: G.G.34 TOP: Angle Side Relationship

12 ANS: 1 PTS: 2 REF: 081012ge STA: G.G.50
TOP: Tangents KEY: two tangents

13 ANS: 4

$$d = \sqrt{(-6-2)^2 + (4-(-5))^2} = \sqrt{64+81} = \sqrt{145}$$

PTS: 2 REF: 081013ge STA: G.G.67 TOP: Distance

14 ANS: 2

$$y + \frac{1}{2}x = 4 \qquad 3x + 6y = 12$$
$$y = -\frac{1}{2}x + 4 \qquad 6y = -3x + 12$$
$$y = -\frac{3}{6}x + 2$$
$$m = -\frac{1}{2} \qquad y = -\frac{1}{2}x + 2$$

PTS: 2 REF: 081014ge STA: G.G.63 TOP: Parallel and Perpendicular Lines

15 ANS: 2 PTS: 2 REF: 081015ge STA: G.G.56
TOP: Identifying Transformations

16 ANS: 4

sum of interior ∠s = sum of exterior ∠s

$$(n-2)180 = n\left(180 - \frac{(n-2)180}{n}\right)$$

$$180n - 360 = 180n - 180n + 360$$

$$180n = 720$$

$$n = 4$$

PTS: 2 REF: 081016ge STA: G.G.36 TOP: Interior and Exterior Angles of Polygons

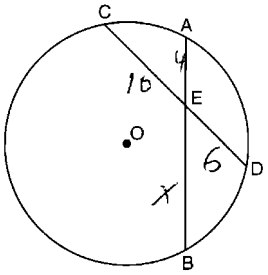

17 ANS: 1

$4x = 6 \cdot 10$

$x = 15$

PTS: 2 REF: 081017ge STA: G.G.53 TOP: Segments Intercepted by Circle

KEY: two chords

18 ANS: 1

The centroid divides each median into segments whose lengths are in the ratio 2 : 1.

$$\overline{GC} = 2\overline{FG}$$

$$\overline{GC} + \overline{FG} = 24$$

$$2\overline{FG} + \overline{FG} = 24$$

$$3\overline{FG} = 24$$

$$\overline{FG} = 8$$

PTS: 2 REF: 081018ge STA: G.G.43 TOP: Centroid

19 ANS: 2

$M_x = \dfrac{3x+5+x-1}{2} = \dfrac{4x+4}{2} = 2x+2.$ $M_Y = \dfrac{3y+(-y)}{2} = \dfrac{2y}{2} = y.$

PTS: 2 REF: 081019ge STA: G.G.66 TOP: Midpoint

20 ANS: 4

$\text{SA} = 4\pi r^2 \quad V = \frac{4}{3}\pi r^3 = \frac{4}{3}\pi \cdot 6^3 = 288\pi$

$144\pi = 4\pi r^2$

$36 = r^2$

$6 = r$

PTS: 2 REF: 081020ge STA: G.G.16 TOP: Volume and Surface Area

21 ANS: 3 PTS: 2 REF: 081021ge STA: G.G.57
TOP: Properties of Transformations

22 ANS: 1

$\angle A = \frac{(n-2)180}{n} = \frac{(5-2)180}{5} = 108 \quad \angle AEB = \frac{180-108}{2} = 36$

PTS: 2 REF: 081022ge STA: G.G.37 TOP: Interior and Exterior Angles of Polygons

23 ANS: 4 PTS: 2 REF: 081023ge STA: G.G.45
TOP: Similarity KEY: perimeter and area

24 ANS: 3

$2y = -6x + 8$ Perpendicular lines have slope the opposite and reciprocal of each other.

$y = -3x + 4$

$m = -3$

$m_{\perp} = \frac{1}{3}$

PTS: 2 REF: 081024ge STA: G.G.62 TOP: Parallel and Perpendicular Lines

25 ANS: 2

$\frac{140 - \overline{RS}}{2} = 40$

$140 - \overline{RS} = 80$

$\overline{RS} = 60$

PTS: 2 REF: 081025ge STA: G.G.51 TOP: Arcs Determined by Angles
KEY: outside circle

26 ANS: 3 PTS: 2 REF: 081026ge STA: G.G.26
TOP: Contrapositive

27 ANS: 2

$\frac{3}{7} = \frac{6}{x}$

$3x = 42$

$x = 14$

PTS: 2 REF: 081027ge STA: G.G.46 TOP: Side Splitter Theorem

28 ANS: 1 PTS: 2 REF: 081028ge STA: G.G.21
TOP: Centroid, Orthocenter, Incenter and Circumcenter

29 ANS:
70. $3x + 5 + 3x + 5 + 2x + 2x = 180$

$$10x + 10 = 360$$
$$10x = 350$$
$$x = 35$$
$$2x = 70$$

PTS: 2 REF: 081029ge STA: G.G.40 TOP: Trapezoids

30 ANS:
375π $L = \pi r l = \pi(15)(25) = 375\pi$

PTS: 2 REF: 081030ge STA: G.G.15 TOP: Volume and Lateral Area

31 ANS:
110.

$$6x + 20 = x + 40 + 4x - 5$$
$$6x + 20 = 5x + 35$$
$$x = 15$$
$$6((15) + 20 = 110$$

PTS: 2 REF: 081031ge STA: G.G.31 TOP: Isosceles Triangle Theorem

32 ANS:

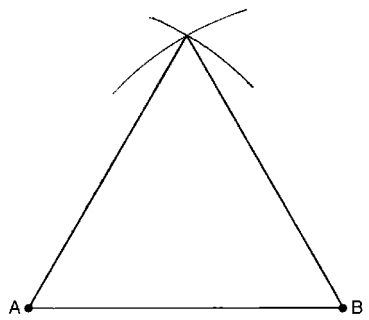

PTS: 2 REF: 081032ge STA: G.G.20 TOP: Constructions

33 ANS:

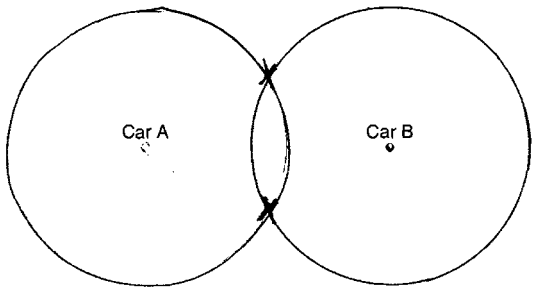

PTS: 2 REF: 081033ge STA: G.G.22 TOP: Locus

34 ANS:

$(x+1)^2 + (y-2)^2 = 36$

PTS: 2 REF: 081034ge STA: G.G.72 TOP: Equations of Circles

35 ANS:

Yes, m$\angle ABD$ = m$\angle BDC$ = 44 $180 - (93 + 43) = 44$ $x + 19 + 2x + 6 + 3x + 5 = 180$. Because alternate interior

$$6x + 30 = 180$$
$$6x = 150$$
$$x = 25$$
$$x + 19 = 44$$

angles $\angle ABD$ and $\angle CDB$ are congruent, $\overline{AB}$ is parallel to $\overline{DC}$.

PTS: 4 REF: 081035ge STA: G.G.35 TOP: Parallel Lines and Transversals

36 ANS:

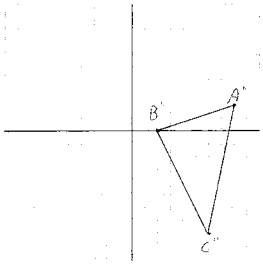

$A''(8,2),\ B''(2,0),\ C''(6,-8)$

PTS: 4 REF: 081036ge STA: G.G.58 TOP: Compositions of Transformations

37 ANS:

2.4. $5a = 4^2$ $5b = 3^2$ $h^2 = ab$

$a = 3.2$ $b = 1.8$ $h^2 = 3.2 \cdot 1.8$

$h = \sqrt{5.76} = 2.4$

PTS: 4 REF: 081037ge STA: G.G.47 TOP: Similarity

KEY: altitude

38 ANS:

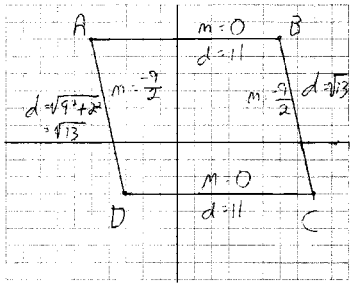

$\overline{AB} \parallel \overline{CD}$ and $\overline{AD} \parallel \overline{CB}$ because their slopes are equal. $ABCD$ is a parallelogram because opposite side are parallel. $\overline{AB} \neq \overline{BC}$. $ABCD$ is not a rhombus because all sides are not equal. $\overline{AB} \sim \perp \overline{BC}$ because their slopes are not opposite reciprocals. $ABCD$ is not a rectangle because $\angle ABC$ is not a right angle.

PTS: 4 REF: 081038ge STA: G.G.69 TOP: Quadrilaterals in the Coordinate Plane

0111ge
Answer Section

1 ANS: 3

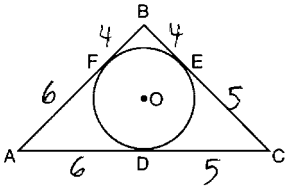

PTS: 2 REF: 011101ge STA: G.G.53 TOP: Segments Intercepted by Circle
KEY: two tangents

2 ANS: 1 PTS: 2 REF: 011102ge STA: G.G.55
TOP: Properties of Transformations

3 ANS: 2

$$\frac{4x+10}{2} = 2x+5$$

PTS: 2 REF: 011103ge STA: G.G.42 TOP: Midsegments

4 ANS: 3 PTS: 2 REF: 011104ge STA: G.G.38
TOP: Parallelograms

5 ANS: 3 PTS: 2 REF: 011105ge STA: G.G.10
TOP: Solids

6 ANS: 2

$$M_x = \frac{7+(-3)}{2} = 2. \quad M_Y = \frac{-1+3}{2} = 1.$$

PTS: 2 REF: 011106ge STA: G.G.66 TOP: Midpoint

7 ANS: 3

$-5+3=-2 \qquad 2+-4=-2$

PTS: 2 REF: 011107ge STA: G.G.54 TOP: Translations

8 ANS: 4 PTS: 2 REF: 011108ge STA: G.G.27
TOP: Angle Proofs

9 ANS: 2 PTS: 2 REF: 011109ge STA: G.G.9
TOP: Planes

10 ANS: 3 PTS: 2 REF: 011110ge STA: G.G.21
KEY: Centroid, Orthocenter, Incenter and Circumcenter

11 ANS: 3

$8^2 + 24^2 \neq 25^2$

PTS: 2 REF: 011111ge STA: G.G.48 TOP: Pythagorean Theorem

12 ANS: 1 PTS: 2 REF: 011112ge STA: G.G.39
TOP: Special Parallelograms

13 ANS: 3

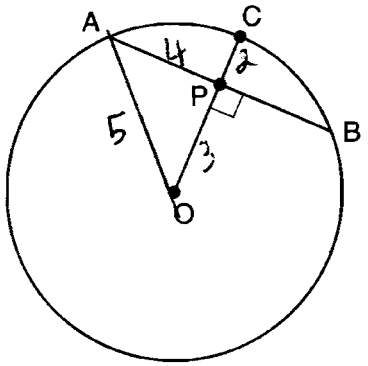

PTS: 2 REF: 011112ge STA: G.G.49 TOP: Chords

14 ANS: 4

$y = mx + b$

$3 = \frac{3}{2}(-2) + b$

$3 = -3 + b$

$6 = b$

PTS: 2 REF: 011114ge STA: G.G.65 TOP: Parallel and Perpendicular Lines

15 ANS: 4

$m\angle A = 80$

PTS: 2 REF: 011115ge STA: G.G.34 TOP: Angle Side Relationship

16 ANS: 3 PTS: 2 REF: 011116ge STA: G.G.71
TOP: Equations of Circles

17 ANS: 2

$V = \pi r^2 h = \pi \cdot 6^2 \cdot 15 = 540\pi$

PTS: 2 REF: 011117ge STA: G.G.14 TOP: Volume and Lateral Area

18 ANS: 4 PTS: 2 REF: 011118ge STA: G.G.25
TOP: Compound Statements KEY: general

19 ANS: 4

$x + 6y = 12$

$6y = -x + 12$

$y = -\frac{1}{6}x + 2$

$m = -\frac{1}{6}$

$3(x - 2) = -y - 4$

$-3(x - 2) = y + 4$

$m = -3$

PTS: 2 REF: 011119ge STA: G.G.63 TOP: Parallel and Perpendicular Lines

20 ANS: 1 PTS: 2 REF: 011120ge STA: G.G.18
TOP: Constructions

21 ANS: 4

$d = \sqrt{(-5-3)^2 + (4-(-6))^2} = \sqrt{64+100} = \sqrt{164} = \sqrt{4}\sqrt{41} = 2\sqrt{41}$

PTS: 2 REF: 011121ge STA: G.G.67 TOP: Distance
KEY: general

22 ANS: 1 PTS: 2 REF: 011122GE STA: G.G.28
TOP: Triangle Congruency

23 ANS: 4

$6^2 = x(x+5)$

$36 = x^2 + 5x$

$0 = x^2 + 5x - 36$

$0 = (x+9)(x-4)$

$x = 4$

PTS: 2 REF: 011123ge STA: G.G.47 TOP: Similarity
KEY: leg

24 ANS: 4 PTS: 2 REF: 011124ge STA: G.G.51
TOP: Arcs Determined by Angles KEY: inscribed

25 ANS: 2 PTS: 2 REF: 011125ge STA: G.G.74
TOP: Graphing Circles

26 ANS: 3

$(3,-2) \to (2,3) \to (8,12)$

PTS: 2 REF: 011126ge STA: G.G.54 TOP: Compositions of Transformations
KEY: basic

27 ANS: 3

$x + 2x + 15 = 5x + 15$ $2(5) + 15 = 25$

$3x + 15 = 5x + 5$

$10 = 2x$

$5 = x$

PTS: 2 REF: 011127ge STA: G.G.32 TOP: Exterior Angle Theorem

28 ANS: 1 PTS: 2 REF: 011128ge STA: G.G.2
TOP: Planes

29 ANS:

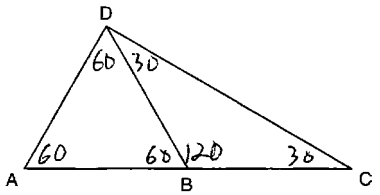

PTS: 2 REF: 011129ge STA: G.G.31 TOP: Isosceles Triangle Theorem

30 ANS:

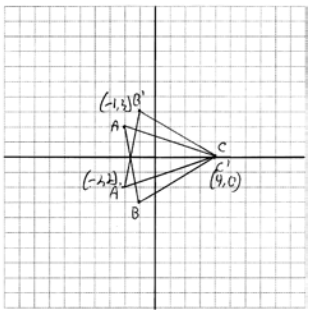

PTS: 2 REF: 011130ge STA: G.G.54 TOP: Reflections
KEY: grids

31 ANS:

$(5-2)180 = 540$. $\frac{540}{5} = 108$ interior. $180 - 108 = 72$ exterior

PTS: 2 REF: 011131ge STA: G.G.37 TOP: Interior and Exterior Angles of Polygons

32 ANS:

$x^2 = 9 \cdot 8$

$x = \sqrt{72}$

$x = \sqrt{36}\sqrt{2}$

$x = 6\sqrt{2}$

PTS: 2 REF: 011132ge STA: G.G.53 TOP: Segments Intercepted by Circle
KEY: two chords

33 ANS:

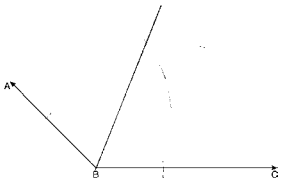

PTS: 2 REF: 011133ge STA: G.G.17 TOP: Constructions

34 ANS:

$m = \frac{-A}{B} = \frac{6}{2} = 3$. $m_{\perp} = -\frac{1}{3}$.

PTS: 2 REF: 011134ge STA: G.G.62 TOP: Parallel and Perpendicular Lines

35 ANS:

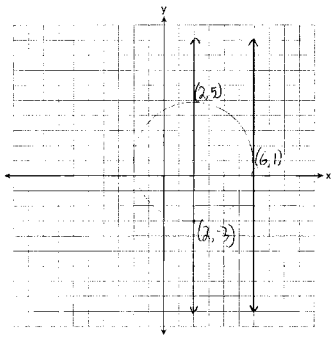

PTS: 4 REF: 011135ge STA: G.G.23 TOP: Locus

36 ANS:

$\angle B$ and $\angle E$ are right angles because of the definition of perpendicular lines. $\angle B \cong \angle E$ because all right angles are congruent. $\angle BFD$ and $\angle DFE$ are supplementary and $\angle ECA$ and $\angle ACB$ are supplementary because of the definition of supplementary angles. $\angle DFE \cong \angle ACB$ because angles supplementary to congruent angles are congruent. $\Delta ABC \sim \Delta DEF$ because of AA.

PTS: 4 REF: 011136ge STA: G.G.44 TOP: Similarity Proofs

37 ANS:

32. $\frac{16}{20} = \frac{x-3}{x+5}$. $\overline{AC} = x - 3 = 35 - 3 = 32$

$$16x + 80 = 20x - 60$$
$$140 = 4x$$
$$35 = x$$

PTS: 4 REF: 011137ge STA: G.G.46 TOP: Side Splitter Theorem

38 ANS:

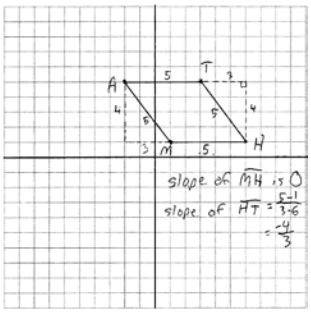

The length of each side of quadrilateral is 5. Since each side is congruent, quadrilateral *MATH* is a rhombus. The slope of $\overline{MH}$ is 0 and the slope of $\overline{HT}$ is $-\frac{4}{3}$. Since the slopes are not negative reciprocals, the sides are not perpendicular and do not form rights angles. Since adjacent sides are not perpendicular, quadrilateral *MATH* is not a square.

PTS: 6 REF: 011138ge STA: G.G.69 TOP: Quadrilaterals in the Coordinate Plane

0611ge
Answer Section

1 ANS: 2 PTS: 2 REF: 061101ge STA: G.G.18
TOP: Constructions
2 ANS: 3 PTS: 2 REF: 061102ge STA: G.G.29
TOP: Triangle Congruency
3 ANS: 4 PTS: 2 REF: 061103ge STA: G.G.60
TOP: Identifying Transformations
4 ANS: 1 PTS: 2 REF: 061104ge STA: G.G.43
TOP: Centroid
5 ANS: 1
Parallel lines intercept congruent arcs.

PTS: 2 REF: 061105ge STA: G.G.52 TOP: Chords
6 ANS: 2
$7x = 5x + 30$

$2x = 30$

$x = 15$

PTS: 2 REF: 061106ge STA: G.G.35 TOP: Parallel Lines and Transversals
7 ANS: 2 PTS: 2 REF: 061107ge STA: G.G.32
TOP: Exterior Angle Theorem
8 ANS: 1 PTS: 2 REF: 061108ge STA: G.G.9
TOP: Planes
9 ANS: 2
$d = \sqrt{(-1-7)^2 + (9-4)^2} = \sqrt{64+25} = \sqrt{89}$

PTS: 2 REF: 061109ge STA: G.G.67 TOP: Distance
KEY: general
10 ANS: 1 PTS: 2 REF: 061110ge STA: G.G.72
TOP: Equations of Circles
11 ANS: 3 PTS: 2 REF: 061111ge STA: G.G.38
TOP: Parallelograms
12 ANS: 2
$V = \frac{4}{3}\pi r^3 = \frac{4}{3}\pi \cdot 3^3 = 36\pi$

PTS: 2 REF: 061112ge STA: G.G.16 TOP: Volume and Surface Area
13 ANS: 1 PTS: 2 REF: 061113ge STA: G.G.63
TOP: Parallel and Perpendicular Lines
14 ANS: 4 PTS: 2 REF: 061114ge STA: G.G.73
TOP: Equations of Circles
15 ANS: 2 PTS: 2 REF: 061115ge STA: G.G.69
TOP: Triangles in the Coordinate Plane

16 ANS: 3

$\sqrt{5^2 + 12^2} = 13$

PTS: 2 REF: 061116ge STA: G.G.39 TOP: Special Parallelograms

17 ANS: 4

$4(x + 4) = 8^2$

$4x + 16 = 64$

$4x = 48$

$x = 12$

PTS: 2 REF: 061117ge STA: G.G.53 TOP: Segments Intercepted by Circle
KEY: tangent and secant

18 ANS: 4 PTS: 2 REF: 061118ge STA: G.G.1
TOP: Planes

19 ANS: 1

$3x + 5 + 4x - 15 + 2x + 10 = 180$. $m\angle D = 3(20) + 5 = 65$. $m\angle E = 4(20) - 15 = 65$.

$9x = 180$

$x = 20$

PTS: 2 REF: 061119ge STA: G.G.30 TOP: Interior and Exterior Angles of Triangles

20 ANS: 3

$\frac{7x}{4} = \frac{7}{x}$. $7(2) = 14$

$7x^2 = 28$

$x = 2$

PTS: 2 REF: 061120ge STA: G.G.45 TOP: Similarity
KEY: basic

21 ANS: 2 PTS: 2 REF: 061121ge STA: G.G.22
TOP: Locus

22 ANS: 3 PTS: 2 REF: 061122ge STA: G.G.56
TOP: Identifying Transformations

23 ANS: 2

The slope of a line in standard form is $\frac{-A}{B}$, so the slope of this line is $\frac{-4}{3}$. A parallel line would also have a slope of $\frac{-4}{3}$. Since the answers are in standard form, use the point-slope formula. $y - 2 = -\frac{4}{3}(x + 5)$

$3y - 6 = -4x - 20$

$4x + 3y = -14$

PTS: 2 REF: 061123ge STA: G.G.65 TOP: Parallel and Perpendicular Lines

24 ANS: 4 PTS: 2 REF: 061124ge STA: G.G.31
TOP: Isosceles Triangle Theorem

25 ANS: 1 PTS: 2 REF: 061125ge STA: G.G.39
TOP: Special Parallelograms

26 ANS: 2 PTS: 2 REF: 061126ge STA: G.G.59
TOP: Properties of Transformations

27 ANS: 4

The slope of $3x + 5y = 4$ is $m = \frac{-A}{B} = \frac{-3}{5}$. $m_{\perp} = \frac{5}{3}$.

PTS: 2 REF: 061127ge STA: G.G.62 TOP: Parallel and Perpendicular Lines

28 ANS: 1

$x^2 = 7(16 - 7)$

$x^2 = 63$

$x = \sqrt{9}\sqrt{7}$

$x = 3\sqrt{7}$

PTS: 2 REF: 061128ge STA: G.G.47 TOP: Similarity
KEY: altitude

29 ANS:
The medians of a triangle are not concurrent. False.

PTS: 2 REF: 061129ge STA: G.G.24 TOP: Negations

30 ANS:

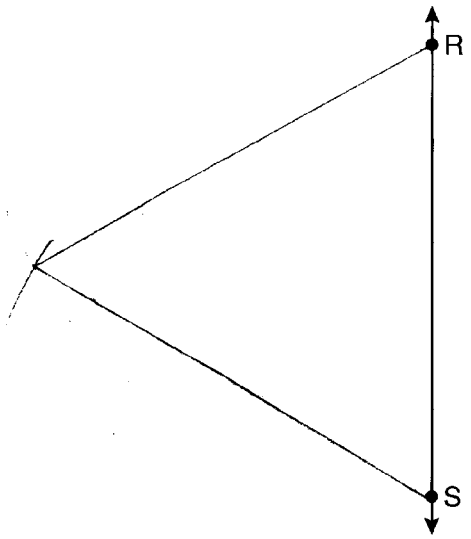

PTS: 2 REF: 061130ge STA: G.G.20 TOP: Constructions

31 ANS:
9.1. $(11)(8)h = 800$

$h \approx 9.1$

PTS: 2 REF: 061131ge STA: G.G.12 TOP: Volume

32 ANS:
Yes. A reflection is an isometry.

PTS: 2 REF: 061132ge STA: G.G.55 TOP: Properties of Transformations

33 ANS:
16.7. $\frac{x}{25} = \frac{12}{18}$

$18x = 300$

$x \approx 16.7$

PTS: 2 REF: 061133ge STA: G.G.46 TOP: Side Splitter Theorem

34 ANS:
$(2a-3, 3b+2)$. $\left(\frac{3a+a-6}{2}, \frac{2b-1+4b+5}{2}\right) = \left(\frac{4a-6}{2}, \frac{6b+4}{2}\right) = (2a-3, 3b+2)$

PTS: 2 REF: 061134ge STA: G.G.66 TOP: Midpoint

35 ANS:

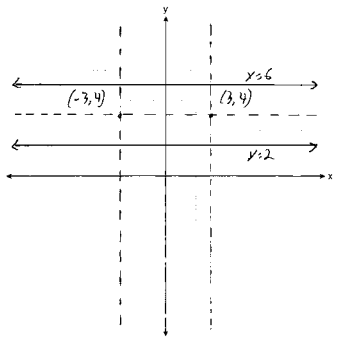

PTS: 4 REF: 061135ge STA: G.G.23 TOP: Locus

36 ANS:
30. $3x + 4x + 5x = 360$. $m\widehat{LN} : m\widehat{NK} : m\widehat{KL} = 90:120:150$. $\frac{150-90}{2} = 30$

$x = 20$

PTS: 4 REF: 061136ge STA: G.G.51 TOP: Arcs Determined by Angles
KEY: outside circle

37 ANS:

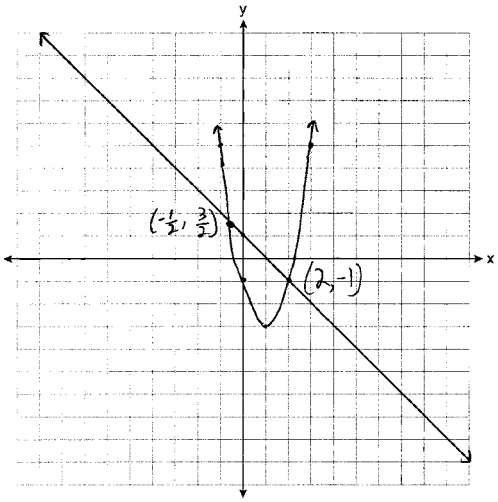

PTS: 4 REF: 061137ge STA: G.G.70 TOP: Quadratic-Linear Systems

38 ANS:

$\overline{OA} \cong \overline{OB}$ because all radii are equal. $\overline{OP} \cong \overline{OP}$ because of the reflexive property. $\overline{OA} \perp \overline{PA}$ and $\overline{OB} \perp \overline{PB}$ because tangents to a circle are perpendicular to a radius at a point on a circle. $\angle PAO$ and $\angle PBO$ are right angles because of the definition of perpendicular. $\angle PAO \cong \angle PBO$ because all right angles are congruent. $\Delta AOP \cong \Delta BOP$ because of HL. $\angle AOP \cong \angle BOP$ because of CPCTC.

PTS: 6 REF: 061138ge STA: G.G.27 TOP: Circle Proofs

0811ge
Answer Section

1 ANS: 4 PTS: 2 REF: 081101ge STA: G.G.25
TOP: Compound Statements KEY: conjunction
2 ANS: 2 PTS: 2 REF: 081102ge STA: G.G.29
TOP: Triangle Congruency
3 ANS: 3

$$\frac{5}{7} = \frac{10}{x}$$

$$5x = 70$$

$$x = 14$$

PTS: 2 REF: 081103ge STA: G.G.46 TOP: Side Splitter Theorem
4 ANS: 3 PTS: 2 REF: 081104ge STA: G.G.55
TOP: Properties of Transformations
5 ANS: 4

$$\sqrt{25^2 - 7^2} = 24$$

PTS: 2 REF: 081105ge STA: G.G.50 TOP: Tangents
KEY: point of tangency
6 ANS: 4 PTS: 2 REF: 081106ge STA: G.G.17
TOP: Constructions
7 ANS: 3

$$d = \sqrt{(1-9)^2 + (-4-2)^2} = \sqrt{64+36} = \sqrt{100} = 10$$

PTS: 2 REF: 081107ge STA: G.G.67 TOP: Distance
KEY: general
8 ANS: 2 PTS: 2 REF: 081108ge STA: G.G.54
TOP: Reflections KEY: basic
9 ANS: 3

$$7x = 5x + 30$$

$$2x = 30$$

$$x = 15$$

PTS: 2 REF: 081109ge STA: G.G.35 TOP: Parallel Lines and Transversals
10 ANS: 4 PTS: 2 REF: 081110ge STA: G.G.71
TOP: Equations of Circles
11 ANS: 3 PTS: 2 REF: 081111ge STA: G.G.32
TOP: Exterior Angle Theorem

12 ANS: 2

$m = \frac{-A}{B} = \frac{-4}{2} = -2$ $\quad y = mx + b$

$2 = -2(2) + b$

$6 = b$

PTS: 2 REF: 081112ge STA: G.G.65 TOP: Parallel and Perpendicular Lines

13 ANS: 1 PTS: 2 REF: 081113ge STA: G.G.54
TOP: Reflections KEY: basic

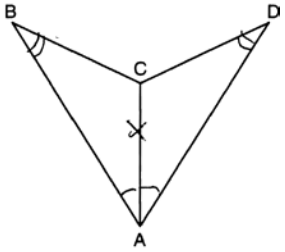

14 ANS: 4

PTS: 2 REF: 081114ge STA: G.G.28 TOP: Triangle Congruency

15 ANS: 1

$1 = \frac{-4 + x}{2}.$ $\quad 5 = \frac{3 + y}{2}.$

$-4 + x = 2$ $\quad 3 + y = 10$

$x = 6$ $\quad y = 7$

PTS: 2 REF: 081115ge STA: G.G.66 TOP: Midpoint

16 ANS: 1 PTS: 2 REF: 081116ge STA: G.G.7
TOP: Planes

17 ANS: 2 PTS: 2 REF: 081117ge STA: G.G.23
TOP: Locus

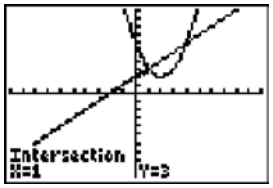

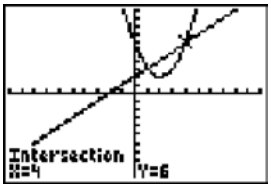

18 ANS: 3

PTS: 2 REF: 081118ge STA: G.G.70 TOP: Quadratic-Linear Systems

19 ANS: 4

$\frac{5}{2+3+5} \times 180 = 90$

PTS: 2 REF: 081119ge STA: G.G.30 TOP: Interior and Exterior Angles of Triangles

20 ANS: 2 PTS: 2 REF: 081120ge STA: G.G.8
TOP: Planes

21 ANS: 1 PTS: 2 REF: 081121ge STA: G.G.39
TOP: Special Parallelograms

22 ANS: 2

The slope of $x + 2y = 3$ is $m = \frac{-A}{B} = \frac{-1}{2}$. $m_{\perp} = 2$.

PTS: 2 REF: 081122ge STA: G.G.62 TOP: Parallel and Perpendicular Lines

23 ANS: 3 PTS: 2 REF: 081123ge STA: G.G.12
TOP: Volume

24 ANS: 4

$\sqrt{6^2 - 2^2} = \sqrt{32} = \sqrt{16}\sqrt{2} = 4\sqrt{2}$

PTS: 2 REF: 081124ge STA: G.G.49 TOP: Chords

25 ANS: 2

$(n - 2)180 = (6 - 2)180 = 720$. $\frac{720}{6} = 120$.

PTS: 2 REF: 081125ge STA: G.G.37 TOP: Interior and Exterior Angles of Polygons

26 ANS: 1

$m = \left(\frac{8+0}{2}, \frac{2+6}{2}\right) = (4, 4)$ $m = \frac{6-2}{0-8} = \frac{4}{-8} = -\frac{1}{2}$ $m_{\perp} = 2$ $y = mx + b$

$4 = 2(4) + b$

$-4 = b$

PTS: 2 REF: 081126ge STA: G.G.68 TOP: Perpendicular Bisector

27 ANS: 3

$x^2 + 7^2 = (x + 1)^2$ $x + 1 = 25$

$x^2 + 49 = x^2 + 2x + 1$

$48 = 2x$

$24 = x$

PTS: 2 REF: 081127ge STA: G.G.48 TOP: Pythagorean Theorem

28 ANS: 3 PTS: 2 REF: 081128ge STA: G.G.39
TOP: Special Parallelograms

29 ANS:

$\frac{180 - 80}{2} = 50$

PTS: 2 REF: 081129ge STA: G.G.52 TOP: Chords

30 ANS:

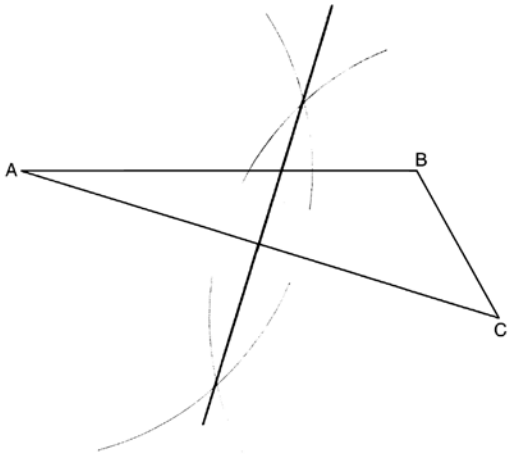

PTS: 2 REF: 081130ge STA: G.G.18 TOP: Constructions

31 ANS:

$V = \frac{4}{3}\pi \cdot 9^3 = 972\pi$

PTS: 2 REF: 081131ge STA: G.G.16 TOP: Volume and Surface Area

32 ANS:

$(x-5)^2 + (y+4)^2 = 36$

PTS: 2 REF: 081132ge STA: G.G.72 TOP: Equations of Circles

33 ANS:

$\angle ACB \cong \angle AED$ is given. $\angle A \cong \angle A$ because of the reflexive property. Therefore $\Delta ABC \sim \Delta ADE$ because of AA.

PTS: 2 REF: 081133ge STA: G.G.44 TOP: Similarity Proofs

34 ANS:

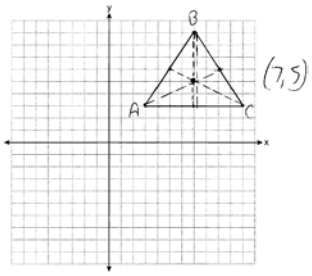

$(7,5)$ $m_{\overline{AB}} = \left(\frac{3+7}{2}, \frac{3+9}{2}\right) = (5,6)$ $m_{\overline{BC}} = \left(\frac{7+11}{2}, \frac{9+3}{2}\right) = (9,6)$

PTS: 2 REF: 081134ge STA: G.G.21
TOP: Centroid, Orthocenter, Incenter and Circumcenter

35 ANS:

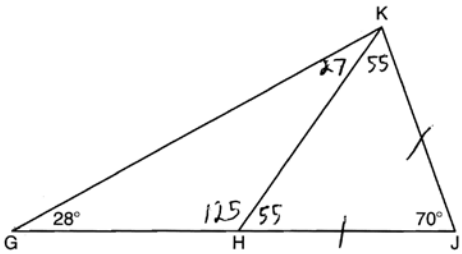

No, $\angle KGH$ is not congruent to $\angle GKH$.

PTS: 2 REF: 081135ge STA: G.G.31 TOP: Isosceles Triangle Theorem

36 ANS:

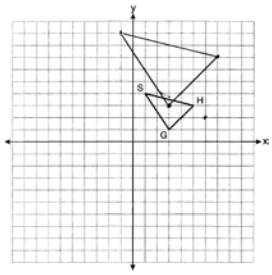

$G''(3,3), H''(7,7), S''(-1,9)$

PTS: 4 REF: 081136ge STA: G.G.58 TOP: Compositions of Transformations

37 ANS:

2

$$\frac{x+2}{x} = \frac{x+6}{4}$$

$$x^2 + 6x = 4x + 8$$

$$x^2 + 2x - 8 = 0$$

$$(x+4)(x-2) = 0$$

$$x = 2$$

PTS: 4 REF: 081137ge STA: G.G.45 TOP: Similarity
KEY: basic

38 ANS:

$m_{\overline{AB}} = \left(\frac{-6+2}{2}, \frac{-2+8}{2}\right) = D(2,3)$ $m_{\overline{BC}} = \left(\frac{2+6}{2}, \frac{8+-2}{2}\right) = E(4,3)$ $F(0,-2)$. To prove that $ADEF$ is a parallelogram, show that both pairs of opposite sides of the parallelogram are parallel by showing the opposite sides have the same slope: $\mathrm{m}_{\overline{AD}} = \frac{3--2}{-2--6} = \frac{5}{4}$ $\overline{AF} \parallel \overline{DE}$ because all horizontal lines have the same slope. $ADEF$

$$\mathrm{m}_{FE} = \frac{3--2}{4-0} = \frac{5}{4}$$

is not a rhombus because not all sides are congruent. $AD = \sqrt{5^2 + 4^2} = \sqrt{41}$ $AF = 6$

PTS: 6 REF: 081138ge STA: G.G.69 TOP: Quadrilaterals in the Coordinate Plane

0112ge
Answer Section

1 ANS: 2

$6x + 42 = 18x - 12$

$54 = 12x$

$x = \frac{54}{12} = 4.5$

PTS: 2 REF: 011201ge STA: G.G.35 TOP: Parallel Lines and Transversals

2 ANS: 3 PTS: 2 REF: 011202ge STA: G.G.21
TOP: Centroid, Orthocenter, Incenter and Circumcenter

3 ANS: 2 PTS: 2 REF: 011203ge STA: G.G.73
TOP: Equations of Circles

4 ANS: 2

The diagonals of a rhombus are perpendicular. $180 - (90 + 12) = 78$

PTS: 2 REF: 011204ge STA: G.G.39 TOP: Special Parallelograms

5 ANS: 1

$d = \sqrt{(4-1)^2 + (7-11)^2} = \sqrt{9+16} = \sqrt{25} = 5$

PTS: 2 REF: 011205ge STA: G.G.67 TOP: Distance
KEY: general

6 ANS: 2 PTS: 2 REF: 011206ge STA: G.G.32
TOP: Exterior Angle Theorem

7 ANS: 1 PTS: 2 REF: 011207ge STA: G.G.20
TOP: Constructions

8 ANS: 4 PTS: 2 REF: 011208ge STA: G.G.53
TOP: Segments Intercepted by Circle KEY: two tangents

9 ANS: 3 PTS: 2 REF: 011209ge STA: G.G.44
TOP: Similarity Proofs

10 ANS: 3

$\frac{3}{8+3+4} \times 180 = 36$

PTS: 2 REF: 011210ge STA: G.G.30 TOP: Interior and Exterior Angles of Triangles

11 ANS: 2 PTS: 2 REF: 011211ge STA: G.G.55
TOP: Properties of Transformations

12 ANS: 4 PTS: 2 REF: 011212ge STA: G.G.71
TOP: Equations of Circles

13 ANS: 1 PTS: 2 REF: 011213ge STA: G.G.24
TOP: Negations

14 ANS: 2

$$\frac{50+x}{2} = 34$$

$$50 + x = 68$$

$$x = 18$$

PTS: 2 REF: 011214ge STA: G.G.51 TOP: Arcs Determined by Angles
KEY: inside circle

15 ANS: 2 PTS: 2 REF: 011215ge STA: G.G.12
TOP: Volume

16 ANS: 4 PTS: 2 REF: 011216ge STA: G.G.29
TOP: Triangle Congruency

17 ANS: 3 PTS: 2 REF: 011217ge STA: G.G.64
TOP: Parallel and Perpendicular Lines

18 ANS: 1 PTS: 2 REF: 011218ge STA: G.G.3
TOP: Planes

19 ANS: 4

$$\sqrt{25^2 - \left(\frac{26-12}{2}\right)^2} = 24$$

PTS: 2 REF: 011219ge STA: G.G.40 TOP: Trapezoids

20 ANS: 1 PTS: 2 REF: 011220ge STA: G.G.72
TOP: Equations of Circles

21 ANS: 1 PTS: 2 REF: 011221ge STA: G.G.10
TOP: Solids

22 ANS: 4 PTS: 2 REF: 011222ge STA: G.G.34
TOP: Angle Side Relationship

23 ANS: 3

$$(n-2)180 = (5-2)180 = 540$$

PTS: 2 REF: 011223ge STA: G.G.36 TOP: Interior and Exterior Angles of Polygons

24 ANS: 3

$$y = mx + b$$

$$-1 = 2(2) + b$$

$$-5 = b$$

PTS: 2 REF: 011224ge STA: G.G.65 TOP: Parallel and Perpendicular Lines

25 ANS: 4

$\overline{AB}$ is a vertical line, so its perpendicular bisector is a horizontal line through the midpoint of $\overline{AB}$, which is $(0, 3)$.

PTS: 2 REF: 011225ge STA: G.G.68 TOP: Perpendicular Bisector

26 ANS: 1

$7x + 4 = 2(2x + 5)$. $PM = 2(2) + 5 = 9$

$7x + 4 = 4x + 10$

$3x = 6$

$x = 2$

PTS: 2 REF: 011226ge STA: G.G.43 TOP: Centroid

27 ANS: 4

$x \cdot 4x = 6^2$. $PQ = 4x + x = 5x = 5(3) = 15$

$4x^2 = 36$

$x = 3$

PTS: 2 REF: 011227ge STA: G.G.47 TOP: Similarity
KEY: leg

28 ANS: 2

$5 - 3 = 2, 5 + 3 = 8$

PTS: 2 REF: 011228ge STA: G.G.33 TOP: Triangle Inequality Theorem

29 ANS:

$2x - 20 = x + 20$. $m\overset{\frown}{AB} = x + 20 = 40 + 20 = 60$

$x = 40$

PTS: 2 REF: 011229ge STA: G.G.52 TOP: Chords

30 ANS:

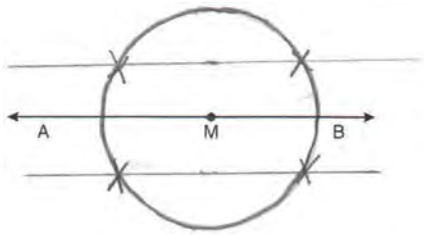

PTS: 2 REF: 011230ge STA: G.G.22 TOP: Locus

31 ANS:

The slope of $y = 2x + 3$ is 2. The slope of $2y + x = 6$ is $\frac{-A}{B} = \frac{-1}{2}$. Since the slopes are opposite reciprocals, the lines are perpendicular.

PTS: 2 REF: 011231ge STA: G.G.63 TOP: Parallel and Perpendicular Lines

32 ANS:

$R'(-3, -2)$, $S'(-4, 4)$, and $T'(2, 2)$.

PTS: 2 REF: 011232ge STA: G.G.54 TOP: Rotations

33 ANS:

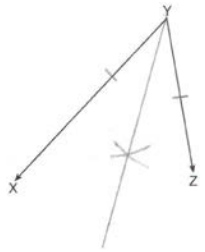

PTS: 2 REF: 011233ge STA: G.G.17 TOP: Constructions

34 ANS:

$EO = 6.\ CE = \sqrt{10^2 - 6^2} = 8$

PTS: 2 REF: 011234ge STA: G.G.49 TOP: Chords

35 ANS:

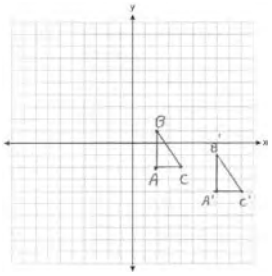

$A'(7,-4), B'(7,-1). C'(9,-4)$. The areas are equal because translations preserve distance.

PTS: 4 REF: 011235ge STA: G.G.55 TOP: Properties of Transformations

36 ANS:

$$V = \pi r^2 h \quad . \ L = 2\pi rh = 2\pi \cdot 5\sqrt{2} \cdot 12 \approx 533.1$$

$$600\pi = \pi r^2 \cdot 12$$

$$50 = r^2$$

$$\sqrt{25}\sqrt{2} = r$$

$$5\sqrt{2} = r$$

PTS: 4 REF: 011236ge STA: G.G.14 TOP: Volume and Lateral Area

37 ANS:

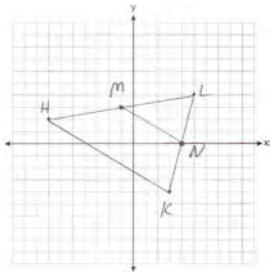

$M\left(\frac{-7+5}{2}, \frac{2+4}{2}\right) = M(-1,3).\ N\left(\frac{3+5}{2}, \frac{-4+4}{2}\right) = N(4,0).$ $\overline{MN}$ is a midsegment.

PTS: 4 REF: 011237ge STA: G.G.42 TOP: Midsegments

38 ANS:

Quadrilateral $ABCD$, $\overline{AD} \cong \overline{BC}$ and $\angle DAE \cong \angle BCE$ are given. $\overline{AD} \parallel \overline{BC}$ because if two lines are cut by a transversal so that a pair of alternate interior angles are congruent, the lines are parallel. $ABCD$ is a parallelogram because if one pair of opposite sides of a quadrilateral are both congruent and parallel, the quadrilateral is a parallelogram. $\overline{AE} \cong \overline{CE}$ because the diagonals of a parallelogram bisect each other. $\angle FEA \cong \angle GEC$ as vertical angles. $\Delta AEF \cong \Delta CEG$ by ASA.

PTS: 6 REF: 011238ge STA: G.G.27 TOP: Quadrilateral Proofs

0612ge
Answer Section

1 ANS: 2 PTS: 2 REF: 061201ge STA: G.G.59
TOP: Properties of Transformations

2 ANS: 2 PTS: 2 REF: 061202ge STA: G.G.24
TOP: Negations

3 ANS: 4 PTS: 2 REF: 061203ge STA: G.G.9
TOP: Planes

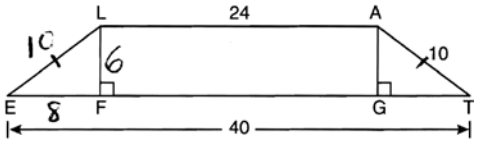

4 ANS: 1

$\frac{40-24}{2} = 8.$ $\sqrt{10^2 - 8^2} = 6.$

PTS: 2 REF: 061204ge STA: G.G.40 TOP: Trapezoids

5 ANS: 3

$\frac{180-70}{2} = 55$

PTS: 2 REF: 061205ge STA: G.G.52 TOP: Chords

6 ANS: 2

$AC = BD$

$AC - BC = BD - BC$

$AB = CD$

PTS: 2 REF: 061206ge STA: G.G.27 TOP: Line Proofs

7 ANS: 2

$V = \frac{4}{3}\pi r^3 = \frac{4}{3}\pi \cdot \left(\frac{15}{2}\right)^3 \approx 1767.1$

PTS: 2 REF: 061207ge STA: G.G.16 TOP: Volume and Surface Area

8 ANS: 2 PTS: 2 REF: 061208ge STA: G.G.19
TOP: Constructions

9 ANS: 1

The diagonals of a parallelogram intersect at their midpoints. $M_{\overline{AC}}\left(\frac{1+3}{2}, \frac{5+(-1)}{2}\right) = (2,2)$

PTS: 2 REF: 061209ge STA: G.G.69 TOP: Quadrilaterals in the Coordinate Plane

10 ANS: 3 PTS: 2 REF: 061210ge STA: G.G.71
TOP: Equations of Circles

11 ANS: 4

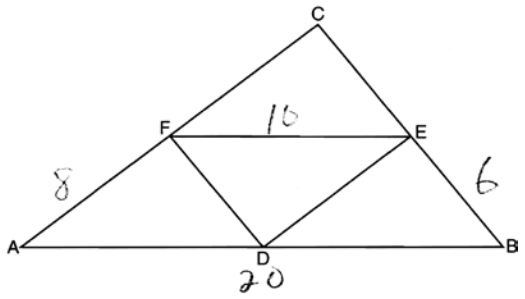

$20 + 8 + 10 + 6 = 44.$

PTS: 2 REF: 061211ge STA: G.G.42 TOP: Midsegments

12 ANS: 1

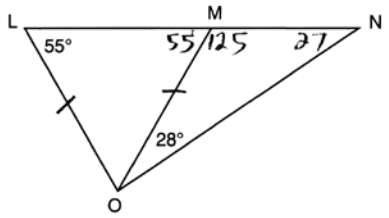

PTS: 2 REF: 061211ge STA: G.G.31 TOP: Isosceles Triangle Theorem

13 ANS: 4 PTS: 2 REF: 061213ge STA: G.G.5
TOP: Planes

14 ANS: 1 PTS: 2 REF: 061214ge STA: G.G.21
TOP: Centroid, Orthocenter, Incenter and Circumcenter

15 ANS: 4

$m_{\perp} = -\frac{1}{3}$. $y = mx + b$

$6 = -\frac{1}{3}(-9) + b$

$6 = 3 + b$

$3 = b$

PTS: 2 REF: 061215ge STA: G.G.64 TOP: Parallel and Perpendicular Lines

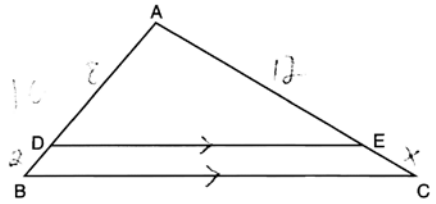

16 ANS: 3

$\frac{8}{2} = \frac{12}{x}$.

$8x = 24$

$x = 3$

PTS: 2 REF: 061216ge STA: G.G.46 TOP: Side Splitter Theorem

17 ANS: 3

$d = \sqrt{(-1-4)^2 + (0-(-3))^2} = \sqrt{25+9} = \sqrt{34}$

PTS: 2 REF: 061217ge STA: G.G.67 TOP: Distance
KEY: general

18 ANS: 3 PTS: 2 REF: 061218ge STA: G.G.36
TOP: Interior and Exterior Angles of Polygons

19 ANS: 2

$m = \frac{-A}{B} = \frac{-20}{-2} = 10.\ \ m_{\perp} = -\frac{1}{10}$

PTS: 2 REF: 061219ge STA: G.G.62 TOP: Parallel and Perpendicular Lines

20 ANS: 3 PTS: 2 REF: 061220ge STA: G.G.74
TOP: Graphing Circles

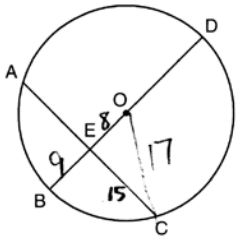

21 ANS: 2

$\sqrt{17^2 - 15^2} = 8.\ \ 17 - 8 = 9$

PTS: 2 REF: 061221ge STA: G.G.49 TOP: Chords

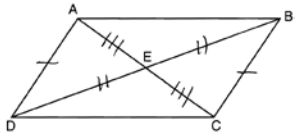

22 ANS: 3

. Opposite sides of a parallelogram are congruent and the diagonals of a parallelogram bisect each other.

PTS: 2 REF: 061222ge STA: G.G.28 TOP: Triangle Congruency

23 ANS: 1 PTS: 2 REF: 061223ge STA: G.G.73
TOP: Equations of Circles

24 ANS: 3 PTS: 2 REF: 061224ge STA: G.G.45
TOP: Similarity KEY: basic

25 ANS: 4

$$x^2 - 6x + 2x - 3 = 9x + 27$$
$$x^2 - 4x - 3 = 9x + 27$$
$$x^2 - 13x - 30 = 0$$
$$(x-15)(x+2) = 0$$
$$x = 15, -2$$

PTS: 2 REF: 061225ge STA: G.G.32 TOP: Exterior Angle Theorem

26 ANS: 4

$m = \frac{-A}{B} = \frac{-3}{2}$. $y = mx + b$

$$-1 = \left(\frac{-3}{2}\right)(2) + b$$

$$-1 = -3 + b$$

$$2 = b$$

PTS: 2 REF: 061226ge STA: G.G.65 TOP: Parallel and Perpendicular Lines

27 ANS: 2 PTS: 2 REF: 061227ge STA: G.G.56
TOP: Identifying Transformations

28 ANS: 3 PTS: 2 REF: 061228ge STA: G.G.39
TOP: Special Parallelograms

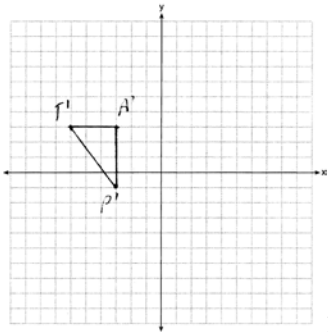

29 ANS:

$T'(-6, 3), A'(-3, 3), P'(-3, -1)$

PTS: 2 REF: 061229ge STA: G.G.61
TOP: Analytical Representations of Transformations

30 ANS:
$180 - (90 + 63) = 27$

PTS: 2 REF: 061230ge STA: G.G.35 TOP: Parallel Lines and Transversals

31 ANS:

The slope of $x + 2y = 4$ is $m = \frac{-A}{B} = \frac{-1}{2}$. The slope of $4y - 2x = 12$ is $\frac{-A}{B} = \frac{2}{4} = \frac{1}{2}$. Since the slopes are neither equal nor opposite reciprocals, the lines are neither parallel nor perpendicular.

PTS: 2 REF: 061231ge STA: G.G.63 TOP: Parallel and Perpendicular Lines

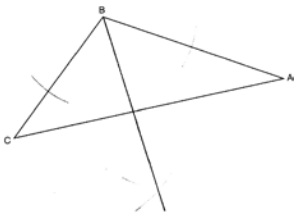

32 ANS:

PTS: 2 REF: 061232ge STA: G.G.17 TOP: Constructions

33 ANS:

$L = 2\pi rh = 2\pi \cdot 12 \cdot 22 \approx 1659$. $\frac{1659}{600} \approx 2.8$. 3 cans are needed.

PTS: 2 REF: 061233ge STA: G.G.14 TOP: Volume and Lateral Area

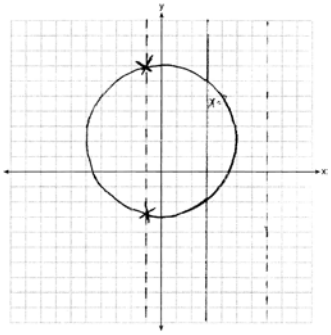

34 ANS:

PTS: 2 REF: 061234ge STA: G.G.23 TOP: Locus

35 ANS:

$\angle B$ and $\angle C$ are right angles because perpendicular lines form right angles. $\angle B \cong \angle C$ because all right angles are congruent. $\angle AEB \cong \angle DEC$ because vertical angles are congruent. $\Delta ABE \cong \Delta DCE$ because of ASA. $\overline{AB} \cong \overline{DC}$ because CPCTC.

PTS: 4 REF: 061235ge STA: G.G.27 TOP: Triangle Proofs

36 ANS:

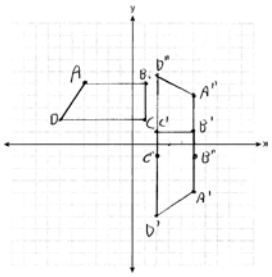

$A'(5,-4)$, $B'(5,1)$, $C'(2,1)$, $D'(2,-6)$; $A''(5,4)$, $B''(5,-1)$, $C''(2,-1)$, $D''(2,6)$

PTS: 4 REF: 061236ge STA: G.G.58 TOP: Compositions of Transformations
KEY: grids

37 ANS:

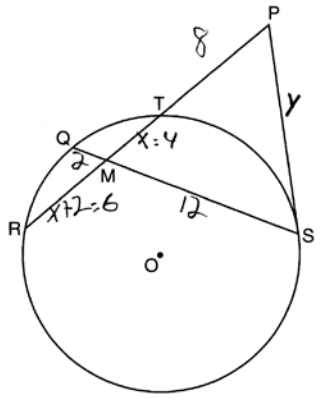

$x(x+2) = 12 \cdot 2.$ $\overline{RT} = 6 + 4 = 10.$ $y \cdot y = 18 \cdot 8$

$x^2 + 2x - 24 = 0$ $\qquad$ $y^2 = 144$

$(x+6)(x-4) = 0$ $\qquad$ $y = 12$

$x = 4$

PTS: 4 REF: 061237ge STA: G.G.53 TOP: Segments Intercepted by Circle
KEY: tangent and secant

38 ANS:

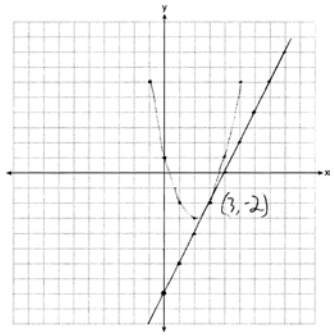

PTS: 6 REF: 061238ge STA: G.G.70 TOP: Quadratic-Linear Systems

0812ge
Answer Section

1 ANS: 4
Parallel lines intercept congruent arcs.

PTS: 2 REF: 081201ge STA: G.G.52 TOP: Chords

2 ANS: 2 PTS: 2 REF: 081202ge STA: G.G.55
TOP: Properties of Transformations

3 ANS: 4

$-5 = \frac{-3+x}{2}$. $2 = \frac{6+y}{2}$

$-10 = -3 + x$ $4 = 6 + y$

$-7 = x$ $-2 = y$

PTS: 2 REF: 081203ge STA: G.G.66 TOP: Midpoint

4 ANS: 3 PTS: 2 REF: 081204ge STA: G.G.59
TOP: Properties of Transformations

5 ANS: 2 PTS: 2 REF: 081205ge STA: G.G.17
TOP: Constructions

6 ANS: 4 PTS: 2 REF: 081206ge STA: G.G.30
TOP: Interior and Exterior Angles of Triangles

7 ANS: 1

$AB = CD$

$AB + BC = CD + BC$

$AC = BD$

PTS: 2 REF: 081207ge STA: G.G.27 TOP: Triangle Proofs

8 ANS: 3 PTS: 2 REF: 081208ge STA: G.G.27
TOP: Quadrilateral Proofs

9 ANS: 3 PTS: 2 REF: 081209ge STA: G.G.71
TOP: Equations of Circles

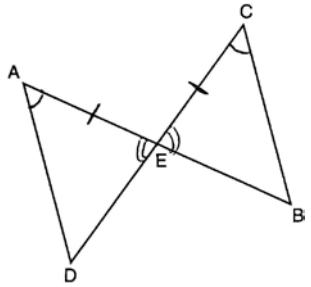

10 ANS: 1

PTS: 2 REF: 081210ge STA: G.G.28 TOP: Triangle Congruency

11 ANS: 3

As originally administered, this question read, "Which fact is *not* sufficient to show that planes $\mathcal{R}$ and $\mathcal{S}$ are perpendicular?" The State Education Department stated that since a correct solution was not provided for Question 11, all students shall be awarded credit for this question.

PTS: 2 REF: 081211ge STA: G.G.5 TOP: Planes

12 ANS: 2 PTS: 2 REF: 081212ge STA: G.G.72
TOP: Equations of Circles

13 ANS: 3

$$4x + 14 + 8x + 10 = 180$$
$$12x = 156$$
$$x = 13$$

PTS: 2 REF: 081213ge STA: G.G.35 TOP: Parallel Lines and Transversals

14 ANS: 2 PTS: 2 REF: 081214ge STA: G.G.50
TOP: Tangents KEY: point of tangency

15 ANS: 2

$$V = \frac{4}{3}\pi r^3 = \frac{4}{3}\pi \cdot \left(\frac{6}{2}\right)^3 \approx 36\pi$$

PTS: 2 REF: 081215ge STA: G.G.16 TOP: Volume and Surface Area

16 ANS: 4 PTS: 2 REF: 081216ge STA: G.G.45
TOP: Similarity KEY: basic

17 ANS: 1

$$m = \frac{3}{2} \qquad y = mx + b$$
$$2 = \frac{3}{2}(1) + b$$
$$\frac{1}{2} = b$$

PTS: 2 REF: 081217ge STA: G.G.65 TOP: Parallel and Perpendicular Lines

18 ANS: 3 PTS: 2 REF: 081218ge STA: G.G.1
TOP: Planes

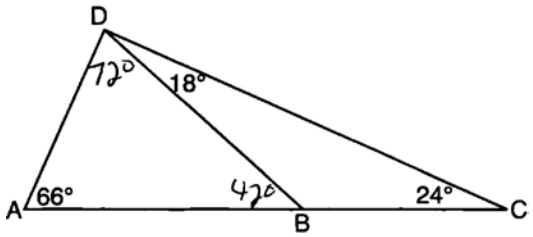

19 ANS: 1

PTS: 2 REF: 081219ge STA: G.G.34 TOP: Angle Side Relationship

20 ANS: 4
The centroid divides each median into segments whose lengths are in the ratio 2 : 1.

PTS: 2 REF: 081220ge STA: G.G.43 TOP: Centroid

21 ANS: 1
The length of the midsegment of a trapezoid is the average of the lengths of its bases. $\frac{x+3+5x-9}{2} = 2x+2.$

$$6x - 6 = 4x + 4$$
$$2x = 10$$
$$x = 5$$

PTS: 2 REF: 081221ge STA: G.G.40 TOP: Trapezoids

22 ANS: 2
$3x + x + 20 + x + 20 = 180$

$$5x = 40$$
$$x = 28$$

PTS: 2 REF: 081222ge STA: G.G.31 TOP: Isosceles Triangle Theorem

23 ANS: 3
$$180(n-2) = n\left(180 - \frac{180(n-2)}{n}\right)$$

$$180n - 360 = 180n - 180n + 360$$
$$180n = 720$$
$$n = 4$$

PTS: 2 REF: 081223ge STA: G.G.36 TOP: Interior and Exterior Angles of Polygons

24 ANS: 4 PTS: 2 REF: 081224ge STA: G.G.21
TOP: Centroid, Orthocenter, Incenter and Circumcenter

25 ANS: 3
The slope of $9x - 3y = 27$ is $m = \frac{-A}{B} = \frac{-9}{-3} = 3$, which is the opposite reciprocal of $-\frac{1}{3}$.

PTS: 2 REF: 081225ge STA: G.G.62 TOP: Parallel and Perpendicular Lines

26 ANS: 2 PTS: 2 REF: 081226ge STA: G.G.69
TOP: Triangles in the Coordinate Plane

27 ANS: 3 PTS: 2 REF: 081227ge STA: G.G.42
TOP: Midsegments

28 ANS: 3
The slope of $2y = x + 2$ is $\frac{1}{2}$, which is the opposite reciprocal of -2. $3 = -2(4) + b$

$$11 = b$$

PTS: 2 REF: 081228ge STA: G.G.64 TOP: Parallel and Perpendicular Lines

29 ANS:
2 is not a prime number, false.

PTS: 2 REF: 081229ge STA: G.G.24 TOP: Negations

30 ANS:

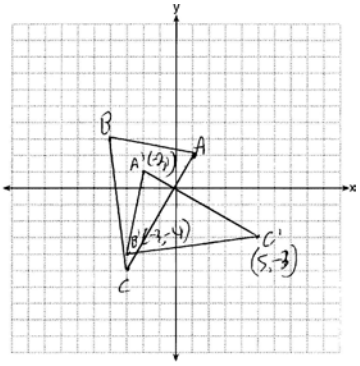

$A'(-2, 1)$, $B'(-3, -4)$, and $C'(5, -3)$

PTS: 2 REF: 081230ge STA: G.G.54 TOP: Rotations

31 ANS:
$V = \pi r^2 h = \pi(5)^2 \cdot 7 = 175\pi$

PTS: 2 REF: 081231ge STA: G.G.14 TOP: Volume and Lateral Area

32 ANS:
$\sqrt{(-4-2)^2 + (3-5)^2} = \sqrt{36+4} = \sqrt{40} = \sqrt{4}\sqrt{10} = 2\sqrt{10}$.

PTS: 2 REF: 081232ge STA: G.G.67 TOP: Distance

33 ANS:

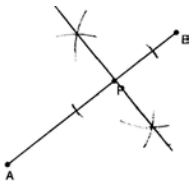

PTS: 2 REF: 081233ge STA: G.G.19 TOP: Constructions

34 ANS:

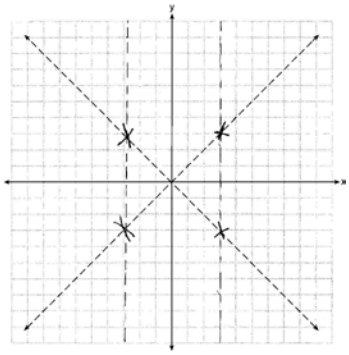

PTS: 2 REF: 081234ge STA: G.G.23 TOP: Locus

35 ANS:

11. $x^2 + 6x = x + 14.$ $6(2) - 1 = 11$

$$x^2 + 5x - 14 = 0$$
$$(x + 7)(x - 2) = 0$$
$$x = 2$$

PTS: 2 REF: 081235ge STA: G.G.38 TOP: Parallelograms

36 ANS:

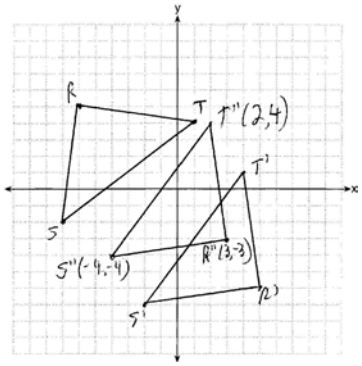

PTS: 4 REF: 081236ge STA: G.G.58 TOP: Compositions of Transformations
KEY: grids

37 ANS:

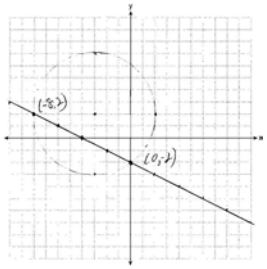

PTS: 4 REF: 081237ge STA: G.G.70 TOP: Quadratic-Linear Systems

38 ANS:

52, 40, 80. $360 - (56 + 112) = 192.$ $\frac{192 - 112}{2} = 40.$ $\frac{112 + 48}{2} = 80$

$$\frac{1}{4} \times 192 = 48$$
$$\frac{56 + 48}{2} = 52$$

PTS: 6 REF: 081238ge STA: G.G.51 TOP: Arcs Determined by Angles
KEY: mixed

0113ge
Answer Section

1 ANS: 1 PTS: 2 REF: 011301ge STA: G.G.29
TOP: Triangle Congruency

2 ANS: 2

Parallel chords intercept congruent arcs. $\frac{360-(104+168)}{2}=44$

PTS: 2 REF: 011302ge STA: G.G.52 TOP: Chords

3 ANS: 1 PTS: 2 REF: 011303ge STA: G.G.24
TOP: Statements

4 ANS: 3 PTS: 2 REF: 011304ge STA: G.G.56
TOP: Identifying Transformations

5 ANS: 3

$6=\frac{4+x}{2}.\qquad 8=\frac{2+y}{2}.$

$4+x=12\qquad 2+y=16$

$x=8\qquad y=14$

PTS: 2 REF: 011305ge STA: G.G.66 TOP: Midpoint

6 ANS: 4 PTS: 2 REF: 011306ge STA: G.G.9
TOP: Planes

7 ANS: 2

Perimeter of ΔDEF is $5+8+11=24$. $\frac{5}{24}=\frac{x}{60}$

$24x=300$

$x=12.5$

PTS: 2 REF: 011307ge STA: G.G.45 TOP: Similarity
KEY: perimeter and area

8 ANS: 1

$x^2=3\times 12$

$x=6$

PTS: 2 REF: 011308ge STA: G.G.47 TOP: Similarity
KEY: altitude

9 ANS: 3 PTS: 2 REF: 011309ge STA: G.G.20
TOP: Constructions

10 ANS: 2

The slope of $2x+4y=12$ is $m=\frac{-A}{B}=\frac{-2}{4}=-\frac{1}{2}$. $m_{\perp}=2$.

PTS: 2 REF: 011310ge STA: G.G.62 TOP: Parallel and Perpendicular Lines

11 ANS: 3 PTS: 2 REF: 011311ge STA: G.G.42
TOP: Midsegments

12 ANS: 3

$x^2 + 5^2 = 25$

$x = 0$

PTS: 2 REF: 011312ge STA: G.G.70 TOP: Quadratic-Linear Systems

13 ANS: 2

$\sqrt{(-2-4)^2 + (-3-(-1))^2} = \sqrt{40} = \sqrt{4}\sqrt{10} = 2\sqrt{10}$

PTS: 2 REF: 011313ge STA: G.G.69 TOP: Quadrilaterals in the Coordinate Plane

14 ANS: 1

$\frac{180-52}{2} = 64.\ \ 180 - (90 + 64) = 26$

PTS: 2 REF: 011314ge STA: G.G.30 TOP: Interior and Exterior Angles of Triangles

15 ANS: 4 PTS: 2 REF: 011315ge STA: G.G.1
TOP: Planes

16 ANS: 2

$2^2 + 3^2 \neq 4^2$

PTS: 2 REF: 011316ge STA: G.G.48 TOP: Pythagorean Theorem

17 ANS: 2 PTS: 2 REF: 011317ge STA: G.G.22
TOP: Locus

18 ANS: 4 PTS: 2 REF: 011318ge STA: G.G.73
TOP: Equations of Circles

19 ANS: 4

$m = \frac{2}{3}$. $2 = -\frac{3}{2}(4) + b$

$m_{\perp} = -\frac{3}{2}$ $2 = -6 + b$

$8 = b$

PTS: 2 REF: 011319ge STA: G.G.64 TOP: Parallel and Perpendicular Lines

20 ANS: 1 PTS: 2 REF: 011320ge STA: G.G.26
TOP: Conditional Statements

21 ANS: 3

$2(4x + 20) + 2(3x - 15) = 360.\ \ \angle D = 3(25) - 15 = 60$

$8x + 40 + 6x - 30 = 360$

$14x + 10 = 360$

$14x = 350$

$x = 25$

PTS: 2 REF: 011321ge STA: G.G.40 TOP: Trapezoids

22 ANS: 3 PTS: 2 REF: 011322ge STA: G.G.49
TOP: Chords

23 ANS: 4 PTS: 2 REF: 011323ge STA: G.G.72
TOP: Equations of Circles

24 ANS: 3

$m = \frac{-A}{B} = \frac{-3}{-2} = \frac{3}{2}$

PTS: 2 REF: 011324ge STA: G.G.63 TOP: Parallel and Perpendicular Lines

25 ANS: 1

$\frac{70-20}{2} = 25$

PTS: 2 REF: 011325ge STA: G.G.51 TOP: Arcs Determined by Angles
KEY: outside circle

26 ANS: 2

$\frac{(n-2)180}{n} = 120$.

$180n - 360 = 120n$

$60n = 360$

$n = 6$

PTS: 2 REF: 011326ge STA: G.G.37 TOP: Interior and Exterior Angles of Polygons

27 ANS: 4

$2x - 8 = x + 2$. $AE = 10 + 2 = 12$. $AC = 2(AE) = 2(12) = 24$

$x = 10$

PTS: 2 REF: 011327ge STA: G.G.39 TOP: Special Parallelograms

28 ANS: 3

$AB = 8 - 4 = 4$. $BC = \sqrt{(-2-(-5))^2 + (8-6)^2} = \sqrt{13}$. $AC = \sqrt{(-2-(-5))^2 + (4-6)^2} = \sqrt{13}$

PTS: 2 REF: 011328ge STA: G.G.69 TOP: Triangles in the Coordinate Plane

29 ANS:

Distance is preserved after the reflection. $2x + 13 = 9x - 8$

$21 = 7x$

$3 = x$

PTS: 2 REF: 011329ge STA: G.G.55 TOP: Properties of Transformations

30 ANS:

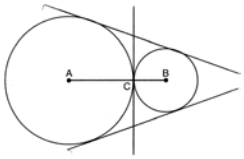

PTS: 2 REF: 011330ge STA: G.G.50 TOP: Tangents
KEY: common tangency

31 ANS:

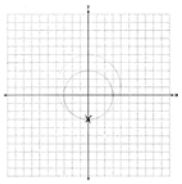

PTS: 2 REF: 011331ge STA: G.G.23 TOP: Locus

32 ANS:

If $r = 5$, then $r^2 = 25$. $(x+3)^2 + (y-2)^2 = 25$

PTS: 2 REF: 011332ge STA: G.G.71 TOP: Equations of Circles

33 ANS:

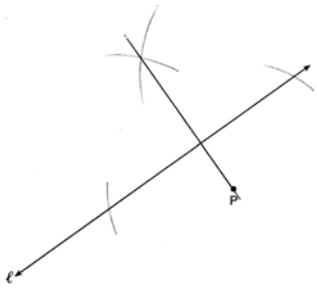

PTS: 2 REF: 011333ge STA: G.G.19 TOP: Constructions

34 ANS:

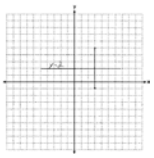

$M = \left(\frac{3+3}{2}, \frac{-1+5}{2}\right) = (3, 2)$. $y = 2$.

PTS: 2 REF: 011334ge STA: G.G.68 TOP: Perpendicular Bisector

35 ANS:

$L = 2\pi rh = 2\pi \cdot 3 \cdot 5 \approx 94.25$. $V = \pi r^2 h = \pi(3)^2(5) \approx 141.37$

PTS: 4 REF: 011335ge STA: G.G.14 TOP: Volume and Lateral Area

36 ANS:

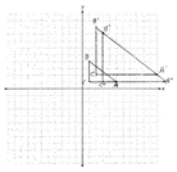

$A''(11,1),\ B''(3,7),\ C''(3,1)$

PTS: 4 REF: 011336ge STA: G.G.58 TOP: Compositions of Transformations

37 ANS:

$x^2 + 12 + 11x + 5 + 13x - 17 = 180$. $m\angle A = 6^2 + 12 = 48$. $\angle B$ is the largest angle, so $\overline{AC}$ in the longest side.

$$x^2 + 24x - 180 = 0 \qquad m\angle B = 11(6) + 5 = 71$$
$$(x + 30)(x - 6) = 0 \qquad m\angle C = 13(6) - 7 = 61$$
$$x = 6$$

PTS: 4 REF: 011337ge STA: G.G.34 TOP: Angle Side Relationship

38 ANS:

Rectangle $ABCD$ with points E and F on side $\overline{AB}$, segments CE and DF intersect at G, and $\angle ADG \cong \angle BCE$ are given. $\overline{AD} \cong \overline{BC}$ because opposite sides of a rectangle are congruent. $\angle A$ and $\angle B$ are right angles and congruent because all angles of a rectangle are right and congruent. $\Delta ADF \cong \Delta BCE$ by ASA. $\overline{AF} \cong \overline{BE}$ per CPCTC. $\overline{EF} \cong \overline{FE}$ under the Reflexive Property. $\overline{AF} - \overline{EF} \cong \overline{BE} - \overline{FE}$ using the Subtraction Property of Segments. $\overline{AE} \cong \overline{BF}$ because of the Definition of Segments.

PTS: 6 REF: 011338ge STA: G.G.27 TOP: Quadrilateral Proofs

0613ge
Answer Section

1 ANS: 2
Isosceles or not, $\triangle RSV$ and $\triangle RST$ have a common base, and since $\overline{RS}$ and $\overline{VT}$ are bases, congruent altitudes.

PTS: 2 REF: 061301ge STA: G.G.40 TOP: Trapezoids

2 ANS: 2
(1) is true because of vertical angles. (3) and (4) are true because CPCTC.

PTS: 2 REF: 061302ge STA: G.G.29 TOP: Triangle Congruency

3 ANS: 4 PTS: 2 REF: 061303ge STA: G.G.22
TOP: Locus

4 ANS: 4
$(x, y) \rightarrow (-x, -y)$

PTS: 2 REF: 061304ge STA: G.G.54 TOP: Rotations

5 ANS: 2 PTS: 2 REF: 061305ge STA: G.G.18
TOP: Constructions

6 ANS: 3 PTS: 2 REF: 061306ge STA: G.G.71
TOP: Equations of Circles

7 ANS: 1 PTS: 2 REF: 061307ge STA: G.G.55
TOP: Properties of Transformations

8 ANS: 3
$3x + 1 + 4x - 17 + 5x - 20 = 180.$ $3(18) + 1 = 55$

$12x - 36 = 180$ $4(18) - 17 = 55$

$12x = 216$ $5(18) - 20 = 70$

$x = 18$

PTS: 2 REF: 061308ge STA: G.G.30 TOP: Interior and Exterior Angles of Triangles

9 ANS: 3 PTS: 2 REF: 061309ge STA: G.G.72
TOP: Equations of Circles

10 ANS: 1 PTS: 2 REF: 061310ge STA: G.G.2
TOP: Planes

11 ANS: 3
$3x - 15 = 2(6)$

$3x = 27$

$x = 9$

PTS: 2 REF: 061311ge STA: G.G.42 TOP: Midsegments

12 ANS: 2

$M_x = \frac{8+(-3)}{2} = 2.5.\ \ M_Y = \frac{-4+2}{2} = -1.$

PTS: 2 REF: 061312ge STA: G.G.66 TOP: Midpoint

13 ANS: 2 PTS: 2 REF: 061313ge STA: G.G.70
TOP: Quadratic-Linear Systems

14 ANS: 1 PTS: 2 REF: 061314ge STA: G.G.26
TOP: Converse and Biconditional

15 ANS: 2 PTS: 2 REF: 061315ge STA: G.G.13
TOP: Solids

16 ANS: 1

$$V = \frac{4}{3}\pi r^3$$

$$44.6022 = \frac{4}{3}\pi r^3$$

$$10.648 \approx r^3$$

$$2.2 \approx r$$

PTS: 2 REF: 061317ge STA: G.G.16 TOP: Volume and Surface Area

17 ANS: 3

$2y = 3x - 4.\quad 1 = \frac{3}{2}(6) + b$

$y = \frac{3}{2}x - 2 \quad 1 = 9 + b$

$-8 = b$

PTS: 2 REF: 061316ge STA: G.G.65 TOP: Parallel and Perpendicular Lines

18 ANS: 4

$m_{\overleftrightarrow{AB}} = \frac{6-3}{7-5} = \frac{3}{2}.\ \ m_{\overleftrightarrow{CD}} = \frac{4-0}{6-9} = \frac{4}{-3}$

PTS: 2 REF: 061318ge STA: G.G.63 TOP: Parallel and Perpendicular Lines

19 ANS: 4 PTS: 2 REF: 061319ge STA: G.G.73
TOP: Equations of Circles

20 ANS: 3 PTS: 2 REF: 061320ge STA: G.G.35
TOP: Parallel Lines and Transversals

21 ANS: 2 PTS: 2 REF: 061321ge STA: G.G.34
TOP: Angle Side Relationship

22 ANS: 2 PTS: 2 REF: 061322ge STA: G.G.51
TOP: Arcs Determined by Angles KEY: inscribed

23 ANS: 3

$25 \times 9 \times 12 = 15^2 h$

$2700 = 15^2 h$

$12 = h$

PTS: 2 REF: 061323ge STA: G.G.11 TOP: Volume

24 ANS: 2 PTS: 2 REF: 061324ge STA: G.G.44
TOP: Similarity Proofs

25 ANS: 1 PTS: 2 REF: 061325ge STA: G.G.74
TOP: Graphing Circles

26 ANS: 2

$\sqrt{8^2 + 15^2} = 17$

PTS: 2 REF: 061326ge STA: G.G.39 TOP: Special Parallelograms

27 ANS: 3

$x^2 = 3 \times 12$. $\sqrt{6^2 + 3^2} = \sqrt{45} = \sqrt{9}\sqrt{5} = 3\sqrt{5}$

$x = 6$

PTS: 2 REF: 061327ge STA: G.G.47 TOP: Similarity
KEY: altitude

28 ANS: 1

$12(8) = x(6)$

$96 = 6x$

$16 = x$

PTS: 2 REF: 061328ge STA: G.G.53 TOP: Segments Intercepted by Circle
KEY: two secants

29 ANS:

$L = 2\pi rh = 2\pi \cdot 3 \cdot 7 = 42\pi$

PTS: 2 REF: 061329ge STA: G.G.14 TOP: Volume and Lateral Area

30 ANS:

$(n-2)180 = (8-2)180 = 1080$. $\frac{1080}{8} = 135$.

PTS: 2 REF: 061330ge STA: G.G.37 TOP: Interior and Exterior Angles of Polygons

31 ANS:

$\sqrt{(7-3)^2 + (-8-0)^2} = \sqrt{16+64} = \sqrt{80} = 4\sqrt{5}$

PTS: 2 REF: 061331ge STA: G.G.69 TOP: Triangles in the Coordinate Plane

32 ANS:

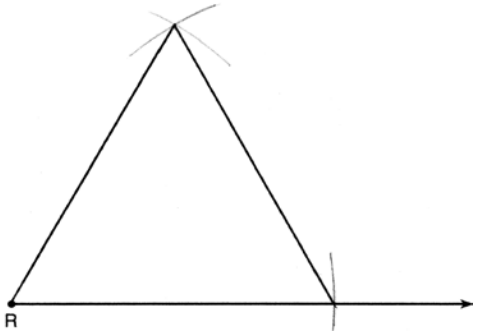

PTS: 2 REF: 061332ge STA: G.G.20 TOP: Constructions

33 ANS:

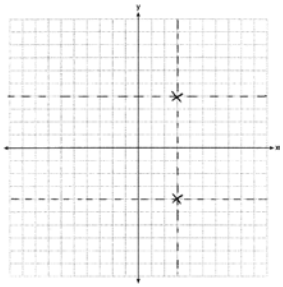

PTS: 2 REF: 061333ge STA: G.G.23 TOP: Locus

34 ANS:

$m_{\overline{AB}} = \frac{4-1}{4-2} = \frac{3}{2}$. $m_{\overline{BC}} = -\frac{2}{3}$

PTS: 4 REF: 061334ge STA: G.G.69 TOP: Quadrilaterals in the Coordinate Plane

35 ANS:

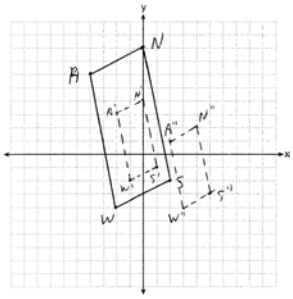

$S''(5,-3)$, $W''(3,-4)$, $A''(2,1)$, and $N''(4,2)$

PTS: 4 REF: 061335ge STA: G.G.58 TOP: Compositions of Transformations
KEY: grids

36 ANS:

$2(y+10)=4y-20$. $\overline{DF}=y+10=20+10=30$. $\overline{OA}=\overline{OD}=\sqrt{16^2+30^2}=34$

$$2y+20=4y-20$$
$$40=2y$$
$$20=y$$

PTS: 4 REF: 061336ge STA: G.G.49 TOP: Chords

37 ANS:

$x^2-8x=5x+30$. $m\angle C=4(15)-5=55$

$$x^2-13x-30=0$$
$$(x-15)(x+2)=0$$
$$x=15$$

PTS: 4 REF: 061337ge STA: G.G.45 TOP: Similarity
KEY: basic

38 ANS:

$\triangle MAH$, $\overline{MH}\cong\overline{AH}$ and medians $\overline{AB}$ and $\overline{MT}$ are given. $\overline{MA}\cong\overline{AM}$ (reflexive property). $\triangle MAH$ is an isosceles triangle (definition of isosceles triangle). $\angle AMB\cong\angle MAT$ (isosceles triangle theorem). B is the midpoint of $\overline{MH}$ and T is the midpoint of $\overline{AH}$ (definition of median). $m\overline{MB}=\frac{1}{2}m\overline{MH}$ and $m\overline{AT}=\frac{1}{2}m\overline{AH}$ (definition of midpoint). $\overline{MB}\cong\overline{AT}$ (multiplication postulate). $\triangle MBA\cong\triangle ATM$ (SAS). $\angle MBA\cong\angle ATM$ (CPCTC).

PTS: 6 REF: 061338ge STA: G.G.27 TOP: Triangle Proofs

0813ge
Answer Section

1 ANS: 2 PTS: 2 REF: 081301ge STA: G.G.24
TOP: Statements

2 ANS: 1

Parallel chords intercept congruent arcs. $m\overset{\frown}{AC} = m\overset{\frown}{BD}$. $\frac{180 - 110}{2} = 35$.

PTS: 2 REF: 081302ge STA: G.G.52 TOP: Chords

3 ANS: 1 PTS: 2 REF: 081303ge STA: G.G.24
TOP: Negations

4 ANS: 4
Distance is preserved after a rotation.

PTS: 2 REF: 081304ge STA: G.G.55 TOP: Properties of Transformations

5 ANS: 4 PTS: 2 REF: 081305ge STA: G.G.71
TOP: Equations of Circles

6 ANS: 2 PTS: 2 REF: 081306ge STA: G.G.34
TOP: Angle Side Relationship

7 ANS: 3
The centroid divides each median into segments whose lengths are in the ratio 2 : 1.

PTS: 2 REF: 081307ge STA: G.G.43 TOP: Centroid

8 ANS: 4 PTS: 2 REF: 081308ge STA: G.G.49
TOP: Chords

9 ANS: 3 PTS: 2 REF: 081309ge STA: G.G.29
TOP: Triangle Congruency

10 ANS: 4
$6x = x + 40 + 3x + 10$. $m\angle CAB = 25 + 40 = 65$

$6x = 4x + 50$

$2x = 50$

$x = 25$

PTS: 2 REF: 081310ge STA: G.G.32 TOP: Exterior Angle Theorem

11 ANS: 2 PTS: 2 REF: 081311ge STA: G.G.10
TOP: Solids

12 ANS: 3 PTS: 2 REF: 081312ge STA: G.G.72
TOP: Equations of Circles

13 ANS: 4 PTS: 2 REF: 081313ge STA: G.G.19
TOP: Constructions

14 ANS: 3
$120\pi = \pi(12)(l)$

$10 = l$

PTS: 2 REF: 081314ge STA: G.G.15 TOP: Volume and Lateral Area

15 ANS: 4

$3y + 6 = 2x \qquad 2y - 3x = 6$

$3y = 2x - 6 \qquad 2y = 3x + 6$

$y = \frac{2}{3}x - 2 \qquad y = \frac{3}{2}x + 3$

$m = \frac{2}{3} \qquad m = \frac{3}{2}$

PTS: 2 REF: 081315ge STA: G.G.63 TOP: Parallel and Perpendicular Lines

16 ANS: 2 PTS: 2 REF: 081316ge STA: G.G.23
TOP: Locus

17 ANS: 3

$\frac{15}{18} = \frac{5}{6}$

PTS: 2 REF: 081317ge STA: G.G.45 TOP: Similarity
KEY: perimeter and area

18 ANS: 4 PTS: 2 REF: 081318ge STA: G.G.26
TOP: Converse and Biconditional

19 ANS: 2

$(x-4)^2 - 2 = -2x + 6. \quad y = -2(4) + 6 = -2$

$x^2 - 8x + 16 - 2 = -2x + 6 \quad y = -2(2) + 6 = 2$

$x^2 - 6x + 8 = 0$

$(x-4)(x-2) = 0$

$x = 4, 2$

PTS: 2 REF: 081319ge STA: G.G.70 TOP: Quadratic-Linear Systems

20 ANS: 3 PTS: 2 REF: 081320ge STA: G.G.42
TOP: Midsegments

21 ANS: 1

If two prisms have equal heights and volume, the area of their bases is equal.

PTS: 2 REF: 081321ge STA: G.G.11 TOP: Volume

22 ANS: 4

$(n-2)180 - n\left(\frac{(n-2)180}{n}\right) = 180n - 360 - 180n + 180n - 360 = 180n - 720.$

$180(5) - 720 = 180$

PTS: 2 REF: 081322ge STA: G.G.37 TOP: Interior and Exterior Angles of Polygons

23 ANS: 1 PTS: 2 REF: 081323ge STA: G.G.9
TOP: Planes

24 ANS: 1 PTS: 2 REF: 081324ge STA: G.G.74
TOP: Graphing Circles

25 ANS: 2

$\sqrt{15^2 - 12^2} = 9$

PTS: 2 REF: 081325ge STA: G.G.50 TOP: Tangents
KEY: point of tangency

26 ANS: 3

$x^2 = 2(2 + 10)$

$x^2 = 24$

$x = \sqrt{24} = \sqrt{4}\sqrt{6} = 2\sqrt{6}$

PTS: 2 REF: 081326ge STA: G.G.47 TOP: Similarity
KEY: leg

27 ANS: 3

midpoint: $\left(\frac{6+8}{2}, \frac{8+4}{2}\right) = (7, 6)$. slope: $\frac{8-4}{6-8} = \frac{4}{-2} = -2$; $m_{\perp} = \frac{1}{2}$. $6 = \frac{1}{2}(7) + b$

$\frac{12}{2} = \frac{7}{2} + b$

$\frac{5}{12} = b$

PTS: 2 REF: 081327ge STA: G.G.68 TOP: Perpendicular Bisector

28 ANS: 1

$8 \times 12 = 16x$

$6 = x$

PTS: 2 REF: 081328ge STA: G.G.53 TOP: Segments Intercepted by Circle
KEY: two chords

29 ANS:

$A'(2, 2), B'(3, 0), C(1, -1)$

PTS: 2 REF: 081329ge STA: G.G.58 TOP: Dilations

30 ANS:

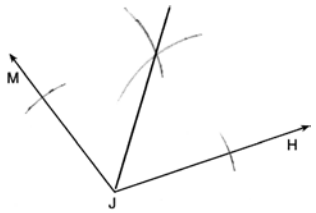

PTS: 2 REF: 081330ge STA: G.G.17 TOP: Constructions

31 ANS:

$\sqrt{(-1-3)^2 + (4-(-2))^2} = \sqrt{16+36} = \sqrt{52} = \sqrt{4}\sqrt{13} = 2\sqrt{13}$

PTS: 2 REF: 081331ge STA: G.G.67 TOP: Distance

32 ANS:

$A = 2B - 15$. $2B - 15 + B + 2B - 15 + B = 180$

$C = A + B$ $\quad 6B - 30 = 180$

$C = 2B - 15 + B$ $\quad 6B = 210$

$B = 35$

PTS: 2 REF: 081332ge STA: G.G.30 TOP: Interior and Exterior Angles of Triangles

33 ANS:

center: $(3, -4)$; radius: $\sqrt{10}$

PTS: 2 REF: 081333ge STA: G.G.73 TOP: Equations of Circles

34 ANS:

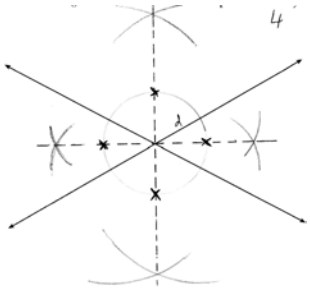

PTS: 2 REF: 081334ge STA: G.G.22 TOP: Locus

35 ANS:

ΔABC, $\overline{BD}$ bisects $\angle ABC$, $\overline{BD} \perp \overline{AC}$ (Given). $\angle CBD \cong \angle ABD$ (Definition of angle bisector). $\overline{BD} \cong \overline{BD}$ (Reflexive property). $\angle CDB$ and $\angle ADB$ are right angles (Definition of perpendicular). $\angle CDB \cong \angle ADB$ (All right angles are congruent). $\Delta CDB \cong \Delta ADB$ (SAS). $\overline{AB} \cong \overline{CB}$ (CPCTC).

PTS: 4 REF: 081335ge STA: G.G.27 TOP: Triangle Proofs

36 ANS:

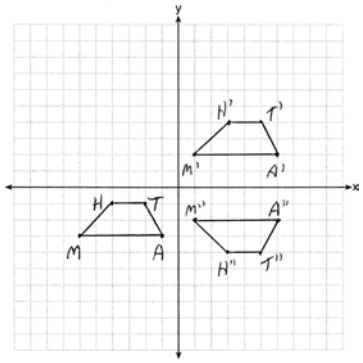

$M''(1, -2), A''(6, -2), T''(5, -4), H''(3, -4)$

PTS: 4 REF: 081336ge STA: G.G.58 TOP: Compositions of Transformations
KEY: grids

37 ANS:

$$12x - 4 + 7x + 13 = 180.$$
$$19x + 9 = 180$$
$$19x = 171$$
$$x = 9$$

$$16y + 1 = \frac{12y + 1 + 18y + 6}{2}$$
$$32y + 2 = 30y + 7$$
$$2y = 5$$
$$y = \frac{5}{2}$$

PTS: 4 REF: 081337ge STA: G.G.40 TOP: Trapezoids

38 ANS:

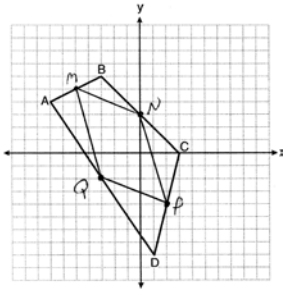

$M\left(\frac{-7+-3}{2}, \frac{4+6}{2}\right) = M(-5,5)$. $m_{\overline{MN}} = \frac{5-3}{-5-0} = \frac{2}{-5}$. Since both opposite sides have equal slopes and are

$N\left(\frac{-3+3}{2}, \frac{6+0}{2}\right) = N(0,3)$ $m_{\overline{PQ}} = \frac{-4--2}{2--3} = \frac{-2}{5}$

$P\left(\frac{3+1}{2}, \frac{0+-8}{2}\right) = P(2,-4)$ $m_{\overline{NA}} = \frac{3--4}{0-2} = \frac{7}{-2}$

$Q\left(\frac{-7+1}{2}, \frac{4+-8}{2}\right) = Q(-3,-2)$ $m_{\overline{QM}} = \frac{-2-5}{-3--5} = \frac{-7}{2}$

parallel, *MNPQ* is a parallelogram. $\overline{MN} = \sqrt{(-5-0)^2 + (5-3)^2} = \sqrt{29}$. $\overline{MN}$ is not congruent to $\overline{NP}$, so *MNPQ*

$\overline{NA} = \sqrt{(0-2)^2 + (3--4)^2} = \sqrt{53}$

is not a rhombus since not all sides are congruent.

PTS: 6 REF: 081338ge STA: G.G.69 TOP: Quadrilaterals in the Coordinate Plane

0114ge
Answer Section

1 ANS: 2

$\frac{6+x}{2} = 4.$ $\frac{-4+y}{2} = 2$

$x = 2$ $y = 8$

PTS: 2 REF: 011401ge STA: G.G.66 TOP: Midpoint

2 ANS: 3 PTS: 2 REF: 011402ge STA: G.G.17
TOP: Constructions

3 ANS: 4 PTS: 2 REF: 011403ge STA: G.G.73
TOP: Equations of Circles

4 ANS: 1 PTS: 2 REF: 011404ge STA: G.G.9
TOP: Planes

5 ANS: 1 PTS: 2 REF: 011405ge STA: G.G.59
TOP: Properties of Transformations

6 ANS: 4 PTS: 2 REF: 011406ge STA: G.G.10
TOP: Solids

7 ANS: 4 PTS: 2 REF: 011407ge STA: G.G.23
TOP: Locus

8 ANS: 1

$2x + x = 12.$ $\overline{BD} = 2(4) = 8$

$3x = 12$

$x = 4$

PTS: 2 REF: 011408ge STA: G.G.43 TOP: Centroid

9 ANS: 2

$x^2 - 2 = x$

$x^2 - x - 2 = 0$

$(x-2)(x+1) = 0$

$x = 2, -1$

PTS: 2 REF: 011409ge STA: G.G.70 TOP: Quadratic-Linear Systems

10 ANS: 2

$m = \frac{-A}{B} = \frac{-5}{1} = -5$ $y = mx + b$

$3 = -5(5) + b$

$28 = b$

PTS: 2 REF: 011410ge STA: G.G.65 TOP: Parallel and Perpendicular Lines

11 ANS: 2 PTS: 2 REF: 011411ge STA: G.G.27
TOP: Quadrilateral Proofs

12 ANS: 1 PTS: 2 REF: 011412ge STA: G.G.28
TOP: Triangle Congruency

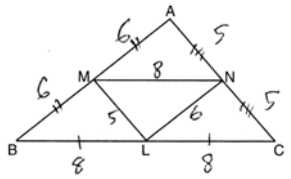

13 ANS: 1

PTS: 2 REF: 011413ge STA: G.G.42 TOP: Midsegments

14 ANS: 2
m$\angle ABC$ = 55, so m$\angle ACR$ = 60 + 55 = 115

PTS: 2 REF: 011414ge STA: G.G.32 TOP: Exterior Angle Theorem

15 ANS: 4 PTS: 2 REF: 011415ge STA: G.G.72
TOP: Equations of Circles

16 ANS: 1 PTS: 2 REF: 011416ge STA: G.G.34
TOP: Angle Side Relationship

17 ANS: 3
The regular polygon with the smallest interior angle is an equilateral triangle, with 60º. 180° – 60° = 120°

PTS: 2 REF: 011417ge STA: G.G.37 TOP: Interior and Exterior Angles of Polygons

18 ANS: 2
$18\pi \cdot 42 \approx 2375$

PTS: 2 REF: 011418ge STA: G.G.14 TOP: Volume and Lateral Area

19 ANS: 3
180 – 38 = 142

PTS: 2 REF: 011419ge STA: G.G.50 TOP: Tangents
KEY: two tangents

20 ANS: 2

$$s^2 + s^2 = (3\sqrt{2})^2$$
$$2s^2 = 18$$
$$s^2 = 9$$
$$s = 3$$

PTS: 2 REF: 011420ge STA: G.G.39 TOP: Special Parallelograms

21 ANS: 4 PTS: 2 REF: 011421ge STA: G.G.54
TOP: Rotations

22 ANS: 1

$$7x - 36 + 5x + 12 = 180$$
$$12x - 24 = 180$$
$$12x = 204$$
$$x = 17$$

PTS: 2 REF: 011422ge STA: G.G.35 TOP: Parallel Lines and Transversals

23 ANS: 1 PTS: 2 REF: 011423ge STA: G.G.71
TOP: Equations of Circles

24 ANS: 2

$$\sqrt{17^2 - 15^2} = \sqrt{289 - 225} = \sqrt{64} = 8$$

PTS: 2 REF: 011424ge STA: G.G.49 TOP: Chords

25 ANS: 3 PTS: 2 REF: 011425ge STA: G.G.39
TOP: Special Parallelograms

26 ANS: 4 PTS: 2 REF: 011426ge STA: G.G.73
TOP: Equations of Circles

27 ANS: 3 PTS: 2 REF: 011427ge STA: G.G.56
TOP: Identifying Transformations

28 ANS: 4 PTS: 2 REF: 011428ge STA: G.G.50
TOP: Tangents KEY: common tangency

29 ANS:

$$SA = 4\pi r^2 = 4\pi \cdot 2.5^2 = 25\pi \approx 78.54$$

PTS: 2 REF: 011429ge STA: G.G.16 TOP: Volume and Surface Area

30 ANS:

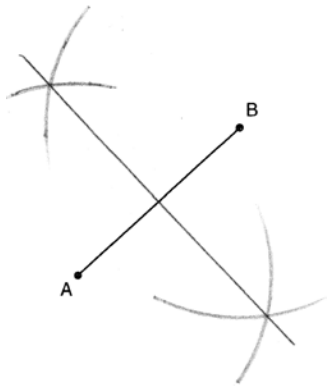

PTS: 2 REF: 011430ge STA: G.G.18 TOP: Constructions

31 ANS:

$$\sqrt{(3-7)^2 + (-4-2)^2} = \sqrt{16+36} = \sqrt{52} = \sqrt{4}\sqrt{13} = 2\sqrt{13}.$$

PTS: 2 REF: 011431ge STA: G.G.67 TOP: Distance

32 ANS:

$Bh = V$

$12h = 84$

$h = 7$

PTS: 2 REF: 011432ge STA: G.G.12 TOP: Volume

33 ANS:

Neither. The slope of $y = \frac{1}{2}x - 1$ is $\frac{1}{2}$. The slope of $y + 4 = -\frac{1}{2}(x - 2)$ is $-\frac{1}{2}$. The slopes are neither the same nor opposite reciprocals.

PTS: 2 REF: 011433ge STA: G.G.63 TOP: Parallel and Perpendicular Lines

34 ANS:

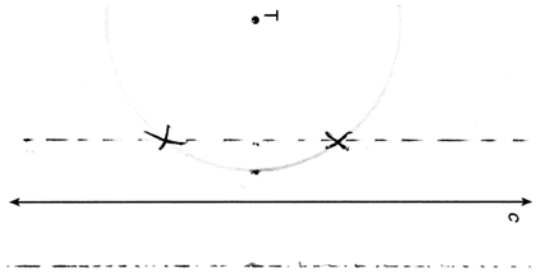

PTS: 2 REF: 011434ge STA: G.G.22 TOP: Locus

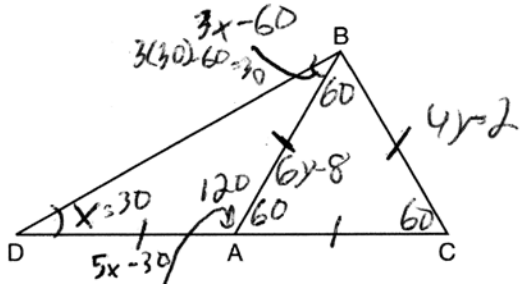

35 ANS:

$x + 3x - 60 + 5x - 30 = 180$

$9x - 90 = 180$

$9x = 270$

$x = 30 = m\angle D$

$5(30) - 30 = 120$

$m\angle BAC = 180 - 120 = 60$

$6y - 8 = 4y - 2$

$2y = 6$

$y = 3$

$4(3) - 2 = 10 = \overline{BC}$

$\overline{DC} = 10 + 10 = 20$

PTS: 3 REF: 011435ge STA: G.G.31 TOP: Isosceles Triangle Theorem

36 ANS:

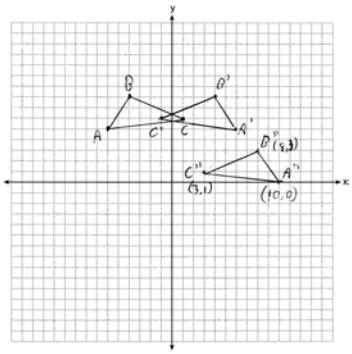

PTS: 3 REF: 011436ge STA: G.G.58 TOP: Compositions of Transformations
KEY: grids

37 ANS:

$4x \cdot x = 6^2$

$4x^2 = 36$

$x^2 = 9$

$x = 3$

$\overline{BD} = 4(3) = 12$

PTS: 4 REF: 011437ge STA: G.G.47 TOP: Similarity
KEY: leg

38 ANS:

2. The diameter of a circle is $\perp$ to a tangent at the point of tangency. 4. An angle inscribed in a semicircle is a right angle. 5. All right angles are congruent. 7. AA. 8. Corresponding sides of congruent triangles are in proportion. 9. The product of the means equals the product of the extremes.

PTS: 6 REF: 011438ge STA: G.G.27 TOP: Circle Proofs

0614ge
Answer Section

1 ANS: 3 PTS: 2 REF: 061401ge STA: G.G.9
TOP: Planes

2 ANS: 1

$M_x = \frac{-5+3}{2} = \frac{-2}{2} = -1.\ M_y = \frac{1+5}{2} = \frac{6}{2} = 3.$

PTS: 2 REF: 061402ge STA: G.G.66 TOP: Midpoint

3 ANS: 2

$5x - 22 = 3x + 10$

$2x = 32$

$x = 16$

PTS: 2 REF: 061403ge STA: G.G.35 TOP: Parallel Lines and Transversals

4 ANS: 3

$\frac{4}{2+3+4} \times 180 = 80$

PTS: 2 REF: 061404ge STA: G.G.30 TOP: Interior and Exterior Angles of Triangles

5 ANS: 3

$L = 2\pi rh = 2\pi \cdot \frac{6}{2} \cdot 15 = 90\pi$

PTS: 2 REF: 061405ge STA: G.G.14 TOP: Volume and Lateral Area

6 ANS: 2

$x + 2x = x^2 \qquad (0,0),(3,3)$

$0 = x^2 - 3x$

$0 = x(x-3)$

$x = 0, 3$

PTS: 2 REF: 061406ge STA: G.G.70 TOP: Quadratic-Linear Systems

7 ANS: 2

$x + x + x + 15 = 180$

$3x + 15 = 180$

$3x = 165$

$x = 15$

PTS: 2 REF: 061407ge STA: G.G.31 TOP: Isosceles Triangle Theorem

8 ANS: 1 PTS: 2 REF: 061408ge STA: G.G.72
TOP: Equations of Circles

9 ANS: 3
Parallel lines intercept congruent arcs.

PTS: 2 REF: 061409ge STA: G.G.52 TOP: Chords

10 ANS: 4 PTS: 2 REF: 061410ge STA: G.G.29
TOP: Triangle Congruency

11 ANS: 3
$d = \sqrt{(-2-4)^2 + (3-5)^2} = \sqrt{36+4} = \sqrt{40} = 2\sqrt{10}$

PTS: 2 REF: 061411ge STA: G.G.67 TOP: Distance
KEY: general

12 ANS: 4 PTS: 2 REF: 061412ge STA: G.G.24
TOP: Negations

13 ANS: 2

$$180 - \frac{(n-2)180}{n} = 45 \ .$$

$$180n - 180n + 360 = 45n$$
$$360 = 45n$$
$$n = 8$$

PTS: 2 REF: 061413ge STA: G.G.37 TOP: Interior and Exterior Angles of Polygons

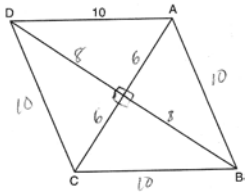

14 ANS: 2

PTS: 2 REF: 061414ge STA: G.G.39 TOP: Special Parallelograms

15 ANS: 3

$$144\pi = 4\pi r^2$$
$$36 = r^2$$
$$6 = r$$

PTS: 2 REF: 061415ge STA: G.G.16 TOP: Volume and Surface Area

16 ANS: 4
$3 + 6 > 8$

PTS: 2 REF: 061416ge STA: G.G.33 TOP: Triangle Inequality Theorem

17 ANS: 2
$m = \frac{-A}{B} = \frac{-2}{3} \quad m_{\perp} = \frac{3}{2}$

PTS: 2 REF: 061417ge STA: G.G.62 TOP: Parallel and Perpendicular Lines

18 ANS: 1 PTS: 2 REF: 061418ge STA: G.G.3
TOP: Planes

19 ANS: 1
$180 - 123 = 57$

PTS: 2 REF: 061419ge STA: G.G.40 TOP: Trapezoids

20 ANS: 1
$m = \frac{-A}{B} = \frac{1}{2}$ $-1 = \frac{1}{2}(4) + b$
$-1 = 2 + b$
$-3 = b$

PTS: 2 REF: 061420ge STA: G.G.65 TOP: Parallel and Perpendicular Lines

21 ANS: 3 PTS: 2 REF: 061421ge STA: G.G.55
TOP: Properties of Transformations

22 ANS: 4 PTS: 2 REF: 061422ge STA: G.G.73
TOP: Equations of Circles

23 ANS: 4 PTS: 2 REF: 061423ge STA: G.G.25
TOP: Compound Statements KEY: conditional

24 ANS: 3 PTS: 2 REF: 061424ge STA: G.G.43
TOP: Centroid

25 ANS: 2
$x^2 + 5x = 4x + 110$ $m\angle Q = 4(10) = 40$
$x^2 + x - 110 = 0$
$(x + 11)(x - 10) = 0$
$10 = x$

PTS: 2 REF: 061425ge STA: G.G.32 TOP: Exterior Angle Theorem

26 ANS: 3
$\frac{12}{8} = \frac{21}{x}$ $21 + 14 = 35$
$12x = 168$
$x = 14$

PTS: 2 REF: 061426ge STA: G.G.46 TOP: Side Splitter Theorem

27 ANS: 2 PTS: 2 REF: 061427ge STA: G.G.27
TOP: Line Proofs

28 ANS: 1
$\left(\frac{2+2}{2}, \frac{0+(-8)}{2}\right) = (2, -4)$ $\sqrt{(2-2)^2 + (-8-0)^2} = 8 = d$
$4 = r$
$16 = r^2$

PTS: 2 REF: 061428ge STA: G.G.71 TOP: Equations of Circles

29 ANS:

$(x, y) \to (-y, x)$

$B(5, 1) \to B'(-1, 5)$

$C(-3, -2) \to C'(2, -3)$

PTS: 2 REF: 061429ge STA: G.G.54 TOP: Rotations

30 ANS:

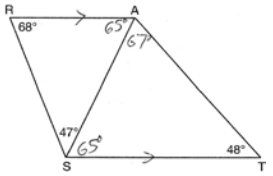

$\overline{ST}$

PTS: 2 REF: 061430ge STA: G.G.34 TOP: Angle Side Relationship

31 ANS:

$x^2 = 8(10 + 8)$

$x^2 = 144$

$x = 12$

PTS: 2 REF: 061431ge STA: G.G.47 TOP: Similarity
KEY: leg

32 ANS:

$5 \cdot 5 = 10w$

$25 = 10w$

$2.5 = w$

PTS: 2 REF: 061432ge STA: G.G.11 TOP: Volume

33 ANS:

$x^2 + 7^2 = 25^2$

$x^2 + 49 = 625$

$x^2 = 576$

$x = 24$

PTS: 2 REF: 061433ge STA: G.G.50 TOP: Tangents
KEY: point of tangency

34 ANS:

$$\left(\frac{3}{2}\right)^2 = \frac{27}{A}$$

$$\frac{9}{4} = \frac{27}{A}$$

$$9A = 108$$

$$A = 12$$

PTS: 2 REF: 061434ge STA: G.G.45 TOP: Similarity
KEY: perimeter and area

35 ANS:

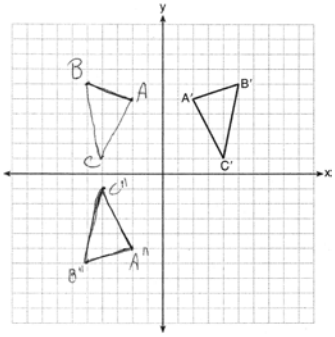

$r_{x\text{-axis}}$

PTS: 4 REF: 061435ge STA: G.G.58 TOP: Compositions of Transformations
KEY: grids

36 ANS:

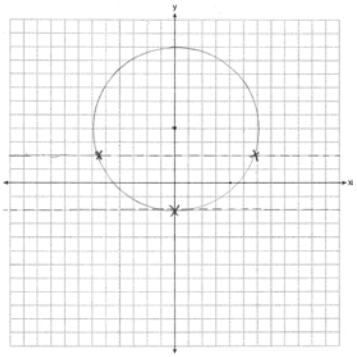

PTS: 4 REF: 061436ge STA: G.G.23 TOP: Locus

37 ANS:

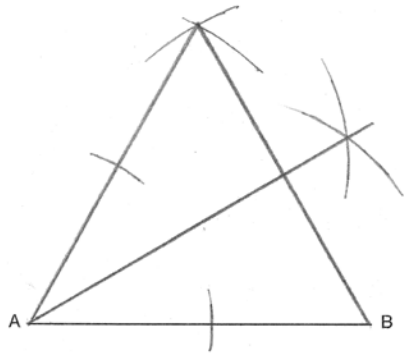

PTS: 4 REF: 061437ge STA: G.G.17 TOP: Constructions

38 ANS:

$m_{\overline{JM}} = \frac{1-4}{-3-3} = \frac{-3}{-6} = \frac{1}{2}$ Since both opposite sides have equal slopes and are parallel, *JKLM* is a

$m_{=\overline{ML}} = \frac{4--2}{3-7} = \frac{6}{-4} = -\frac{3}{2}$

$m_{\overline{LK}} = \frac{-2--5}{7-1} = \frac{3}{6} = \frac{1}{2}$

$m_{\overline{KJ}} = \frac{-5-1}{1--3} = \frac{-6}{4} = -\frac{3}{2}$

parallelogram. $\overline{JM} = \sqrt{(-3-3)^2 + (1-4)^2} = \sqrt{45}$. $\overline{JM}$ is not congruent to $\overline{ML}$, so *JKLM* is not a rhombus since

$\overline{ML} = \sqrt{(7-3)^2 + (-2-4)^2} = \sqrt{52}$

not all sides are congruent.

PTS: 6 REF: 061438ge STA: G.G.69 TOP: Quadrilaterals in the Coordinate Plane

0814ge
Answer Section

1 ANS: 4 PTS: 2 REF: 081401ge STA: G.G.10
TOP: Solids

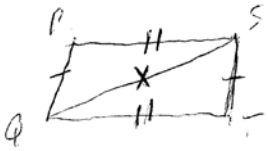

2 ANS: 3

PTS: 2 REF: 081402ge STA: G.G.38 TOP: Parallelograms

3 ANS: 4 PTS: 2 REF: 081403ge STA: G.G.49
TOP: Chords

4 ANS: 2

$m = \frac{1}{3}$ $\quad 12 = -3(-9) + b$

$m_{\perp} = -3$ $\quad 12 = 27 + b$

$-15 = b$

PTS: 2 REF: 081404ge STA: G.G.64 TOP: Parallel and Perpendicular Lines

5 ANS: 3 PTS: 2 REF: 081405ge STA: G.G.56
TOP: Identifying Transformations

6 ANS: 1

$x^2 + 5 = x + 5$ $\quad y = (0) + 5 = 5$

$x^2 - x = 0$ $\quad y = (1) + 5 = 6$

$x(x - 1) = 0$

$x = 0, 1$

PTS: 2 REF: 081406ge STA: G.G.70 TOP: Quadratic-Linear Systems

7 ANS: 3

$M_x = \frac{1+10}{2} = \frac{11}{2} = 5.5$ $\quad M_y = \frac{3+7}{2} = \frac{10}{2} = 5.$

PTS: 2 REF: 081407ge STA: G.G.66 TOP: Midpoint
KEY: graph

8 ANS: 4 PTS: 2 REF: 081408ge STA: G.G.55
TOP: Properties of Transformations

9 ANS: 4 PTS: 2 REF: 081409ge STA: G.G.72
TOP: Equations of Circles

10 ANS: 3 PTS: 2 REF: 081410ge STA: G.G.47
TOP: Similarity KEY: altitude

11 ANS: 3
Both pairs of opposite sides are parallel, so not a trapezoid. None of the angles are right angles, so not a rectangle or square. All sides are congruent, so a rhombus.

PTS: 2 REF: 081411ge STA: G.G.69 TOP: Quadrilaterals in the Coordinate Plane

12 ANS: 1
$r^2 = 48$
$r = \sqrt{48} = \sqrt{16} \cdot \sqrt{3} = 4\sqrt{3}$

PTS: 2 REF: 081412ge STA: G.G.73 TOP: Equations of Circles

13 ANS: 1
Parallel lines intercept congruent arcs.

PTS: 2 REF: 081413ge STA: G.G.52 TOP: Chords

14 ANS: 2
$m = \frac{-A}{B} = \frac{-3}{-7} = \frac{3}{7}$ $m_{\perp} = -\frac{7}{3}$

PTS: 2 REF: 081414ge STA: G.G.62 TOP: Parallel and Perpendicular Lines

15 ANS: 2 PTS: 2 REF: 081415ge STA: G.G.67
TOP: Distance KEY: general

16 ANS: 3
$x + 40 = 2x + 20$ $GH = 2(20) + 20 = 60$
$20 = x$

PTS: 2 REF: 081416ge STA: G.G.31 TOP: Isosceles Triangle Theorem

17 ANS: 4 PTS: 2 REF: 081417ge STA: G.G.24
TOP: Statements

18 ANS: 4
$8^2 + 15^2 = 17^2$

PTS: 2 REF: 081418ge STA: G.G.48 TOP: Pythagorean Theorem

19 ANS: 3 PTS: 2 REF: 081419ge STA: G.G.39
TOP: Special Parallelograms

20 ANS: 2 PTS: 2 REF: 081421ge STA: G.G.65
TOP: Parallel and Perpendicular Lines

21 ANS: 1 PTS: 2 REF: 081421ge STA: G.G.25
TOP: Compound Statements KEY: general

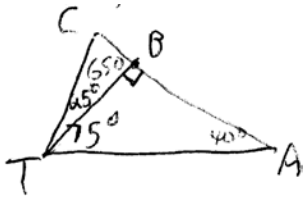

22 ANS: 2

PTS: 2 REF: 081422ge STA: G.G.34 TOP: Angle Side Relationship

23 ANS: 2

$\frac{3}{6} = \frac{5}{x}$

$3x = 30$

$x = 10$

PTS: 2 REF: 081423ge STA: G.G.46 TOP: Side Splitter Theorem

24 ANS: 1

$m\angle A + m\angle B = 50$

$30.1 + m\angle B = 50$

$m\angle B = 19.9$

PTS: 2 REF: 081424ge STA: G.G.32 TOP: Exterior Angle Theorem

25 ANS: 2 PTS: 2 REF: 081425ge STA: G.G.74
TOP: Graphing Circles

26 ANS: 1

k: $\frac{-A}{B} = \frac{-1}{2}$ p: $\frac{-A}{B} = \frac{-6}{3} = -2$ m: $\frac{-A}{B} = \frac{-(-1)}{2} = \frac{1}{2}$

PTS: 2 REF: 081426ge STA: G.G.63 TOP: Parallel and Perpendicular Lines

27 ANS: 4

$2x + 36 + 7x - 9 = 180$ $m\angle 1 = 2(17) + 36 = 70$

$9x + 27 = 180$

$9x = 153$

$x = 17$

PTS: 2 REF: 081427ge STA: G.G.35 TOP: Parallel Lines and Transversals

28 ANS: 1

$256 = \frac{1}{3}B \cdot 12$

$64 = B$

$8 = s$

PTS: 2 REF: 081428ge STA: G.G.35 TOP: Volume

29 ANS:

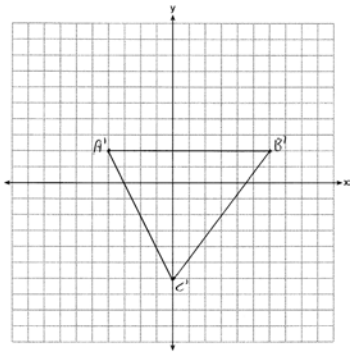

PTS: 2 REF: 081429ge STA: G.G.58 TOP: Dilations

30 ANS:

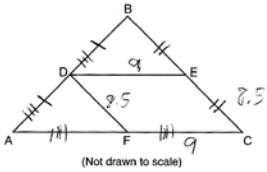

$8.5 + 9 + 8.5 + 9 = 35$

PTS: 2 REF: 081430ge STA: G.G.42 TOP: Midsegments

31 ANS:

$T_{-2,\,1}$ $A(0, 1)$

PTS: 2 REF: 081431ge STA: G.G.54 TOP: Translations

32 ANS:

$86° \cdot 2 = 172°$ $180° - 86° = 94°$

PTS: 2 REF: 081432ge STA: G.G.51 TOP: Arcs Determined by Angles
KEY: inscribed

33 ANS:

$5x = 2(x + 12)$ $QM = 5(8) + (8) + 12 = 60$

$5x = 2x + 24$

$3x = 24$

$x = 8$

PTS: 2 REF: 081433ge STA: G.G.43 TOP: Centroid

34 ANS:

$(n - 2)180 = 540.$ $\frac{540}{5} = 108$

$n - 2 = 3$

$n = 5$

PTS: 2 REF: 081434ge STA: G.G.37 TOP: Interior and Exterior Angles of Polygons

35 ANS:

$\overline{MT}$ and $\overline{HA}$ intersect at B, $\overline{MA} \parallel \overline{HT}$, and $\overline{MT}$ bisects $\overline{HA}$ (Given). $\angle MBA \cong \angle TBH$ (Vertical Angles). $\angle A \cong \angle H$ (Alternate Interior Angles). $\overline{BH} \cong \overline{BA}$ (The bisection of a line segment creates two congruent segments). $\Delta MAB \cong \Delta THB$ (ASA). $\overline{MA} \cong \overline{HT}$ (CPCTC).

PTS: 4 REF: 081435ge STA: G.G.27 TOP: Triangle Proofs

36 ANS:

$l = \sqrt{10^2 + 3^2} = \sqrt{109}$ $L = \pi r l = \pi(3)(\sqrt{109}) \approx 98.4$

PTS: 4 REF: 081436ge STA: G.G.15 TOP: Volume and Lateral Area

37 ANS:

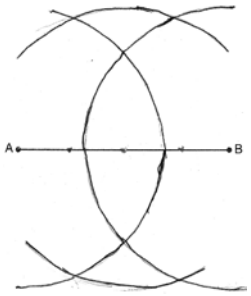

PTS: 4 REF: 081437ge STA: G.G.18 TOP: Constructions

38 ANS:

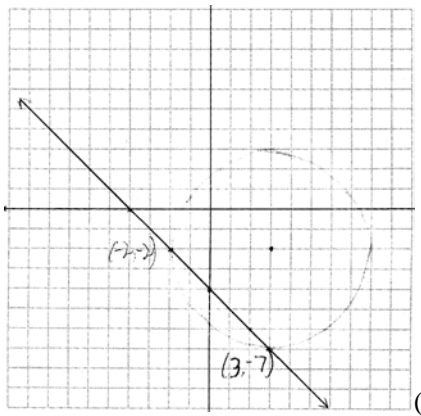

$(x-3)^2 + (y+2)^2 = 25$ $m = \frac{-6 - -4}{0 - 2} = \frac{-2}{-2} = 1$

$m_{\perp} = -1$

$M\left(\frac{0+2}{2}, \frac{-6+-4}{2}\right) = M(1,-5)$ $-5 = (-1)(1) + b$

$-4 = b$

$y = -x - 4$

PTS: 6 REF: 081438ge STA: G.G.23 TOP: Locus

0115ge
Answer Section

1 ANS: 4 PTS: 2 REF: 011501ge STA: G.G.70
TOP: Quadratic-Linear Systems

2 ANS: 4

$M_x = \frac{2+8}{2} = 5.\ \ M_Y = \frac{-5+3}{2} = -1.$

PTS: 2 REF: 011502ge STA: G.G.66 TOP: Midpoint
KEY: general

3 ANS: 3 PTS: 2 REF: 011503ge STA: G.G.55
TOP: Properties of Transformations

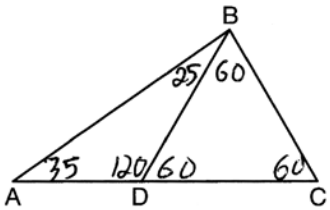

4 ANS: 1

PTS: 2 REF: 011504ge STA: G.G.30 TOP: Interior and Exterior Angles of Triangles

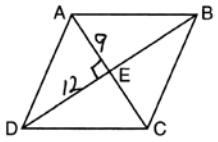

5 ANS: 1

$\sqrt{9^2 + 12^2} = 15$

PTS: 2 REF: 011505ge STA: G.G.39 TOP: Special Parallelograms

6 ANS: 3 PTS: 2 REF: 011506ge STA: G.G.24
TOP: Negations

7 ANS: 1

$d = \sqrt{(5-1)^2 + (3-6)^2} = \sqrt{16+9} = \sqrt{25} = 5$

PTS: 2 REF: 011507ge STA: G.G.67 TOP: Distance
KEY: general

8 ANS: 4

$180 - \frac{180-80}{2} = 130$

PTS: 2 REF: 011508ge STA: G.G.31 TOP: Isosceles Triangle Theorem

9 ANS: 2 PTS: 2 REF: 011509ge STA: G.G.17
TOP: Constructions

10 ANS: 2 PTS: 2 REF: 011510ge STA: G.G.34
TOP: Angle Side Relationship

11 ANS: 2 PTS: 2 REF: 011511ge STA: G.G.71
TOP: Equations of Circles

12 ANS: 1 PTS: 2 REF: 011512ge STA: G.G.3
TOP: Planes

13 ANS: 4

$3x + 17 + 5x - 21 = 180$ $m\angle 1 = 3(23) + 17 = 86$

$8x - 4 = 180$

$8x = 184$

$x = 23$

PTS: 2 REF: 011513ge STA: G.G.35 TOP: Parallel Lines and Transversals

14 ANS: 3 PTS: 2 REF: 011514ge STA: G.G.72
TOP: Equations of Circles

15 ANS: 2

$5x + 3 = 7x - 15$ $5(9) + 3 = 48$

$18 = 2x$

$9 = x$

PTS: 2 REF: 011515ge STA: G.G.40 TOP: Trapezoids

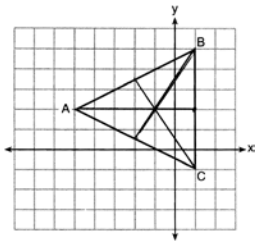

16 ANS: 1

PTS: 2 REF: 011516ge STA: G.G.21
TOP: Centroid, Orthocenter, Incenter and Circumcenter

17 ANS: 2 PTS: 2 REF: 011517ge STA: G.G.26
TOP: Contrapositive

18 ANS: 3 PTS: 2 REF: 011518ge STA: G.G.74
TOP: Graphing Circles

19 ANS: 1

$10 - 4 < s < 10 + 4$

$6 < s < 14$

PTS: 2 REF: 011519ge STA: G.G.33 TOP: Triangle Inequality Theorem

20 ANS: 4

$m = \frac{-A}{B} = \frac{-4}{6} = -\frac{2}{3}$

PTS: 2 REF: 011520ge STA: G.G.63 TOP: Parallel and Perpendicular Lines

21 ANS: 3

$$\frac{4}{6} = \frac{x+2}{4x-7}$$

$$16x - 28 = 6x + 12$$

$$10x = 40$$

$$x = 4$$

PTS: 2 REF: 011521ge STA: G.G.46 TOP: Side Splitter Theorem

22 ANS: 2 PTS: 2 REF: 011522ge STA: G.G.38
TOP: Parallelograms

23 ANS: 3 PTS: 2 REF: 011523ge STA: G.G.51
TOP: Arcs Determined by Angles KEY: inscribed

24 ANS: 3 PTS: 2 REF: 011524ge STA: G.G.58
TOP: Dilations

25 ANS: 4

$9x - 10 = 5x + 30$ $5(10) + 30 = 80$

$$4x = 40$$

$$x = 10$$

PTS: 2 REF: 011525ge STA: G.G.52 TOP: Chords

26 ANS: 1 PTS: 2 REF: 011526ge STA: G.G.10
TOP: Solids

27 ANS: 4
(2) rotation is also a correct response

PTS: 2 REF: 011527ge STA: G.G.56 TOP: Identifying Transformations

28 ANS: 4 PTS: 2 REF: 011528ge STA: G.G.44
TOP: Similarity Proofs

29 ANS:
$\overline{BE}$ and $\overline{AD}$ intersect at point C, $\overline{BC} \cong \overline{EC}$, $\overline{AC} \cong \overline{DC}$, $\overline{AB}$ and $\overline{DE}$ are drawn (Given). $\angle BCA \cong \angle ECD$ (Vertical Angles). $\Delta ABC \cong \Delta DEC$ (SAS).

PTS: 2 REF: 011529ge STA: G.G.27 TOP: Triangle Proofs

30 ANS:

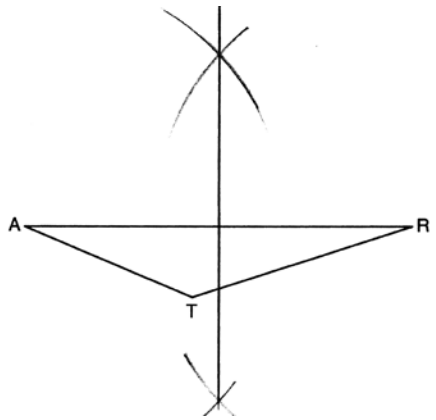

PTS: 2 REF: 011530ge STA: G.G.18 TOP: Constructions

31 ANS:

$$\frac{(n-2)180}{n} = \frac{(10-2)180}{10} = 144$$

PTS: 2 REF: 011531ge STA: G.G.37 TOP: Interior and Exterior Angles of Polygons

32 ANS:

$m = \frac{1}{3}$ $\quad 4 = \frac{1}{3}(-3) + b$ $\quad y = \frac{1}{3}x + 5$

$$4 = -1 + b$$

$$5 = b$$

PTS: 2 REF: 011532ge STA: G.G.65 TOP: Parallel and Perpendicular Lines

33 ANS:

$$24 \cdot 6 = w \cdot 8$$

$$144 = 8w$$

$$18 = w$$

PTS: 2 REF: 011533ge STA: G.G.53 TOP: Segments Intercepted by Circle
KEY: two secants

34 ANS:

$$\frac{x-1}{4} = \frac{-3}{8}$$

$$8x - 8 = -12$$

$$8x = -4$$

$$x = -\frac{1}{2}$$

PTS: 2 REF: 011534ge STA: G.G.62 TOP: Parallel and Perpendicular Lines

35 ANS:

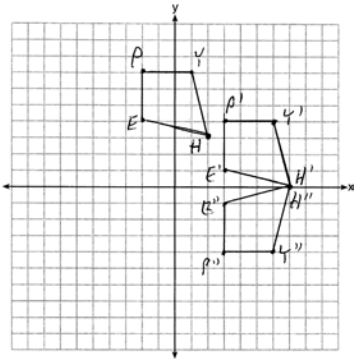

$H'(7,0), Y'(6,4), P'(3,4), E'(3,1)$

$H''(7,0), Y''(6,-4), P''(3,-4), E''(3,-1)$

PTS: 4 REF: 011535ge STA: G.G.58 TOP: Compositions of Transformations
KEY: grids

36 ANS:

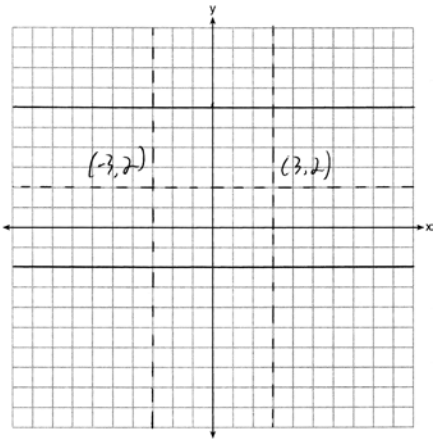

PTS: 4 REF: 011536ge STA: G.G.23 TOP: Locus

37 ANS:

$h = \sqrt{5^2 - 3^2} = 4 \quad V = \frac{1}{3}\pi \cdot 3^2 \cdot 4 = 12\pi \quad V = \pi \cdot 4^2 \cdot 6 = 96\pi \quad \frac{96\pi}{12\pi} = 8$

PTS: 4 REF: 011537ge STA: G.G.15 TOP: Volume and Lateral Area

38 ANS:

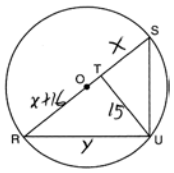

$$x(x+16) = 15^2 \qquad 25 \cdot 34 = y^2$$
$$x^2 + 16x - 225 = 0 \qquad 5\sqrt{34} = y$$
$$(x+25)(x-9) = 0$$
$$x = 9$$

PTS: 6 REF: 011538ge STA: G.G.47 TOP: Similarity
KEY: leg

0615ge
Answer Section

1 ANS: 3 PTS: 2 REF: 061501ge STA: G.G.61
TOP: Analytical Representations of Transformations

2 ANS: 3

$$V = \frac{2}{3}\pi\left(\frac{12}{2}\right)^3 \approx 905$$

PTS: 2 REF: 061502ge STA: G.G.16 TOP: Volume and Surface Area

3 ANS: 4 PTS: 2 REF: 061503ge STA: G.G.10
TOP: Solids

4 ANS: 1

$(2,-7) \rightarrow (2-3,-7+5) = (-1,-2)$

PTS: 2 REF: 061504ge STA: G.G.61
TOP: Analytical Representations of Transformations

5 ANS: 2

$2 = \frac{10+x}{2}. \quad 8 = \frac{12+y}{2}$

$4 = 10 + x \quad 16 = 12 + y$

$-6 = x \quad 4 = y$

PTS: 2 REF: 061505ge STA: G.G.66 TOP: Midpoint

6 ANS: 3

$x^2 = 8 \times 18$

$x^2 = 144$

$x = 12$

PTS: 2 REF: 061506ge STA: G.G.47 TOP: Similarity
KEY: altitude

7 ANS: 1

$m = \frac{6}{3} = 2 \quad m_{\perp} = -\frac{1}{2} \quad 4 = -\frac{1}{2}(2) + b$

$4 = -1 + b$

$5 = b$

PTS: 2 REF: 061507ge STA: G.G.64 TOP: Parallel and Perpendicular Lines

8 ANS: 3 PTS: 2 REF: 061508ge STA: G.G.32
TOP: Exterior Angle Theorem

9 ANS: 2 PTS: 2 REF: 061509ge STA: G.G.55
TOP: Properties of Transformations

10 ANS: 1 PTS: 2 REF: 061510ge STA: G.G.72
TOP: Equations of Circles

11 ANS: 3

Diagonals of rectangles and trapezoids do not bisect opposite angles. m$\angle DAB$ = 90 if $ABCD$ is a square.

PTS: 2 REF: 061511ge STA: G.G.39 TOP: Special Parallelograms

12 ANS: 2 PTS: 2 REF: 061512ge STA: G.G.19
TOP: Constructions

13 ANS: 2
$180 - 2(66) = 48$

PTS: 2 REF: 061513ge STA: G.G.50 TOP: Tangents
KEY: two tangents

14 ANS: 1 PTS: 2 REF: 061514ge STA: G.G.3
TOP: Planes

15 ANS: 3
$r^2 = 50$
$r = \sqrt{50} = \sqrt{25}\sqrt{2} = 5\sqrt{2}$

PTS: 2 REF: 061515ge STA: G.G.73 TOP: Equations of Circles

16 ANS: 2 PTS: 2 REF: 061516ge STA: G.G.52
TOP: Chords

17 ANS: 1 PTS: 2 REF: 061517ge STA: G.G.45
TOP: Similarity KEY: perimeter and area

18 ANS: 4
$k{:}\,m = \frac{2}{3}$ $m{:}\,m = \frac{-A}{B} = \frac{-2}{3}$ $n{:}\,m = \frac{3}{2}$

PTS: 2 REF: 061518ge STA: G.G.63 TOP: Parallel and Perpendicular Lines

19 ANS: 3

$$180 - \frac{(n-2)180}{n} = 40$$
$$180n - 180n + 360 = 40n$$
$$360 = 40n$$
$$n = 9$$

PTS: 2 REF: 061519ge STA: G.G.37 TOP: Interior and Exterior Angles of Polygons

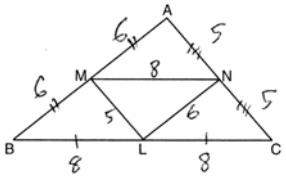

20 ANS: 4

PTS: 2 REF: 061520ge STA: G.G.42 TOP: Midsegments

21 ANS: 2

$180(n-2) = 720$

$n - 2 = 4$

$n = 6$

PTS: 2 REF: 061521ge STA: G.G.37 TOP: Interior and Exterior Angles of Polygons

22 ANS: 3 PTS: 2 REF: 061522ge STA: G.G.1
TOP: Planes

23 ANS: 1 PTS: 2 REF: 061523ge STA: G.G.34
TOP: Angle Side Relationship

24 ANS: 2 PTS: 2 REF: 061524ge STA: G.G.71
TOP: Equations of Circles

25 ANS: 4

$11 - 7 = 4, 11 + 7 = 18$

PTS: 2 REF: 061525ge STA: G.G.33 TOP: Triangle Inequality Theorem

26 ANS: 3 PTS: 2 REF: 061526ge STA: G.G.26
TOP: Inverse

27 ANS: 1 PTS: 2 REF: 061527ge STA: G.G.43
TOP: Centroid

28 ANS: 4

$\frac{2}{3}(x-4) = y - 5$

$2x - 8 = 3y - 15$

$7 = 3y - 2x$

PTS: 2 REF: 061528ge STA: G.G.65 TOP: Parallel and Perpendicular Lines

29 ANS:

$\frac{5}{5+6+7} \cdot 180 = 50$

PTS: 2 REF: 061529ge STA: G.G.30 TOP: Interior and Exterior Angles of Triangles

30 ANS:

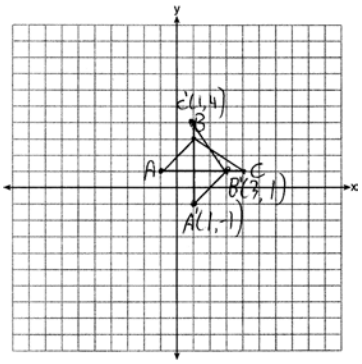

PTS: 2 REF: 061530ge STA: G.G.54 TOP: Reflections
KEY: grids

31 ANS:

$l = \sqrt{12^2 + 5^2} = \sqrt{169} = 13 \quad L = \pi r l = \pi(5)(13) = 65\pi$

PTS: 2 REF: 061531ge STA: G.G.15 TOP: Volume and Lateral Area

32 ANS:

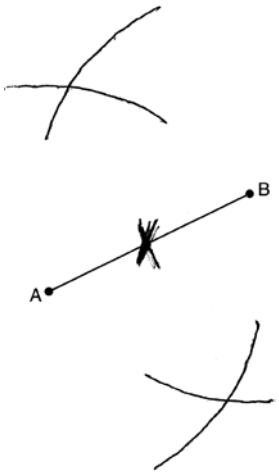

PTS: 2 REF: 061532ge STA: G.G.18 TOP: Constructions

33 ANS:

$\sqrt{(6-3)^2 + (-1-8)^2} = \sqrt{9+81} = \sqrt{90} = \sqrt{9}\sqrt{10} = 3\sqrt{10}$.

PTS: 2 REF: 061533ge STA: G.G.67 TOP: Distance

34 ANS:

$180 - \left(\frac{84}{2} + 28\right) = 180 - 70 = 110$

PTS: 2 REF: 061534ge STA: G.G.21
TOP: Centroid, Orthocenter, Incenter and Circumcenter

35 ANS:

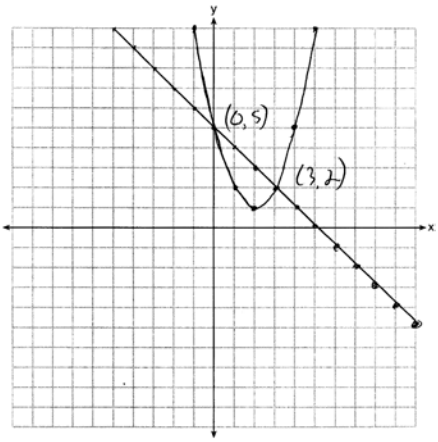

PTS: 4 REF: 061535ge STA: G.G.70 TOP: Quadratic-Linear Systems

36 ANS:

$6x - 6 = 4x + 2$ $\quad m\angle BCA = 4(4) + 2 = 18$ $\quad 7y - 15 = 5y - 1$ $\quad m\angle BAC = 5(7) - 1 = 34$ $\quad m\angle B = 180 - (18 + 34) = 128$

$2x = 8$ $\qquad\qquad$ $2y = 14$

$x = 4$ $\qquad\qquad$ $y = 7$

PTS: 4 REF: 061536ge STA: G.G.38 TOP: Parallelograms

37 ANS:

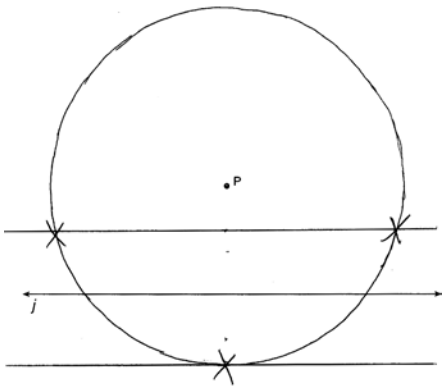

PTS: 4 REF: 061537ge STA: G.G.22 TOP: Locus

38 ANS:

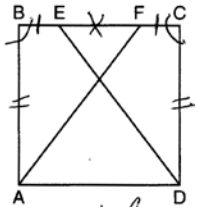

Square $ABCD$; E and F are points on $\overline{BC}$ such that $\overline{BE} \cong \overline{FC}$; $\overline{AF}$ and $\overline{DE}$ drawn (Given). $\overline{AB} \cong \overline{CD}$ (All sides of a square are congruent). $\angle ABF \cong \angle DCE$ (All angles of a square are equiangular). $\overline{EF} \cong \overline{FE}$ (Reflexive property). $\overline{BE} + \overline{EF} \cong \overline{FC} + \overline{FE}$ (Additive property of line segments). $\overline{BF} \cong \overline{CE}$ (Angle addition). $\Delta ABF \cong \Delta DCE$ (SAS). $\overline{AF} \cong \overline{DE}$ (CPCTC).

PTS: 6 REF: 061538ge STA: G.G.27 TOP: Quadrilateral Proofs

0815ge
Answer Section

1 ANS: 4 PTS: 2 REF: 081501ge STA: G.G.29
TOP: Triangle Congruency
2 ANS: 3 PTS: 2 REF: 081502ge STA: G.G.73
TOP: Equations of Circles
3 ANS: 2
Parallel secants intercept congruent arcs. $\frac{360-(106+24)}{2}=\frac{230}{2}=115$

PTS: 2 REF: 081503ge STA: G.G.52 TOP: Chords and Secants
4 ANS: 2 PTS: 2 REF: 081504ge STA: G.G.61
TOP: Analytical Representations of Transformations
5 ANS: 4 PTS: 2 REF: 081505ge STA: G.G.25
TOP: Compound Statements KEY: disjunction
6 ANS: 4 PTS: 2 REF: 081506ge STA: G.G.59
TOP: Properties of Transformations
7 ANS: 3 PTS: 2 REF: 081507ge STA: G.G.46
TOP: Side Splitter Theorem
8 ANS: 1 PTS: 2 REF: 081508ge STA: G.G.10
TOP: Solids
9 ANS: 3
$m=\frac{-A}{B}=\frac{-4}{-2}=2$ $y=mx+b$
$1=2(-2)+b$
$1=-4+b$
$5=b$

PTS: 2 REF: 081509ge STA: G.G.65 TOP: Parallel and Perpendicular Lines
10 ANS: 2
$180-2(58)=64$

PTS: 2 REF: 081510ge STA: G.G.31 TOP: Isosceles Triangle Theorem
11 ANS: 2
$45\cdot\frac{8}{20}=18$

PTS: 2 REF: 081511ge STA: G.G.45 TOP: Similarity
KEY: perimeter and area
12 ANS: 3 PTS: 2 REF: 081512ge STA: G.G.19
TOP: Constructions
13 ANS: 1 PTS: 2 REF: 081513ge STA: G.G.26
TOP: Contrapositive
14 ANS: 1 PTS: 2 REF: 081514ge STA: G.G.2
TOP: Planes

15 ANS: 2 PTS: 2 REF: 081515ge STA: G.G.55
TOP: Properties of Transformations

16 ANS: 4

$$2x+3=-x^2-x+1 \quad y=2(-2)+3=-1$$

$$x^2+3x+2=0$$

$$(x+2)(x+1)=0$$

$$x=-2,-1$$

PTS: 2 REF: 081516ge STA: G.G.70 TOP: Quadratic-Linear Systems

17 ANS: 1 PTS: 2 REF: 081517ge STA: G.G.41
TOP: Special Quadrilaterals

18 ANS: 1 PTS: 2 REF: 081518ge STA: G.G.51
TOP: Arcs Determined by Angles KEY: inscribed

19 ANS: 2

$$L+L-30=180$$

$$2L=210$$

$$L=105$$

PTS: 2 REF: 081519ge STA: G.G.38 TOP: Parallelograms

20 ANS: 2 PTS: 2 REF: 081520ge STA: G.G.72
TOP: Equations of Circles

21 ANS: 2

$$(n-2)180=(8-2)180=1080. \quad \frac{1080}{8}=135.$$

PTS: 2 REF: 081521ge STA: G.G.37 TOP: Interior and Exterior Angles of Polygons

22 ANS: 1 PTS: 2 REF: 081522ge STA: G.G.22
TOP: Locus

23 ANS: 3

$$720=5B$$

$$144=B$$

PTS: 2 REF: 081523ge STA: G.G.11 TOP: Volume

24 ANS: 1 PTS: 2 REF: 081524ge STA: G.G.34
TOP: Angle Side Relationship

25 ANS: 3

$$\sqrt{20^2+7^2}\approx 21$$

PTS: 2 REF: 081525ge STA: G.G.50 TOP: Tangents
KEY: point of tangency

26 ANS: 3

$$2.4+2(2.4)=7.2$$

PTS: 2 REF: 081526ge STA: G.G.43 TOP: Centroid

27 ANS: 2 PTS: 2 REF: 081527ge STA: G.G.33
TOP: Triangle Inequality Theorem

28 ANS: 3

$x^2 = 4 \cdot 7$

$x = \sqrt{4} \cdot \sqrt{7}$

$x = 2\sqrt{7}$

PTS: 2 REF: 081528ge STA: G.G.47 TOP: Similarity
KEY: leg

29 ANS:

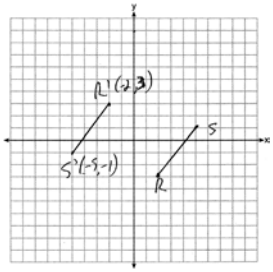

PTS: 2 REF: 081529ge STA: G.G.54 TOP: Reflections
KEY: grids

30 ANS:

$V = \frac{1}{3}\pi(3^2)(8) = 24\pi$

PTS: 2 REF: 081530ge STA: G.G.15 TOP: Volume and Lateral Area

31 ANS:

$2x + 7 = 25 \quad NT = 4.5$

$2x = 18$

$x = 9$

PTS: 2 REF: 081531ge STA: G.G.42 TOP: Midsegments

32 ANS:

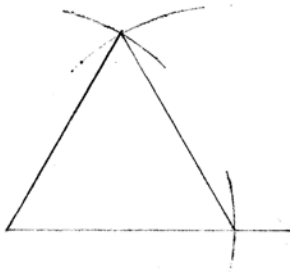

PTS: 2 REF: 081532ge STA: G.G.20 TOP: Constructions

33 ANS:

$m = \frac{3}{2}; m_{\perp} = -\frac{2}{3} \quad y = -\frac{2}{3}x$

PTS: 2 REF: 081533ge STA: G.G.64 TOP: Parallel and Perpendicular Lines

34 ANS:

$\left(\frac{0+1}{2}, \frac{4+-4}{2}\right)$

$\left(\frac{1}{2}, 0\right)$

PTS: 2 REF: 081534ge STA: G.G.69 TOP: Quadrilaterals in the Coordinate Plane

35 ANS:

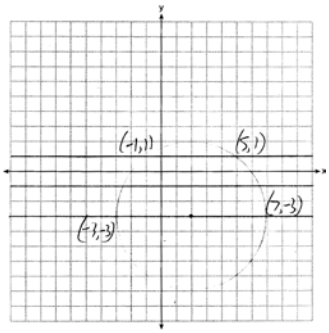

PTS: 4 REF: 081535ge STA: G.G.23 TOP: Locus

36 ANS:

$M = \left(\frac{4+8}{2}, \frac{2+6}{2}\right) = (6,4) \quad m = \frac{6-2}{8-4} = \frac{4}{4} = 1 \quad m_{\perp} = -1 \quad y - 4 = -(x-6)$

PTS: 4 REF: 081536ge STA: G.G.68 TOP: Perpendicular Bisector

37 ANS:

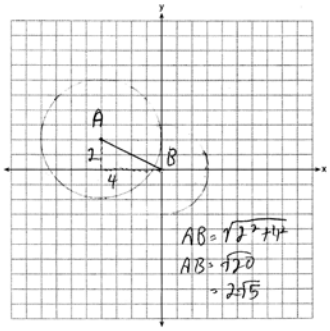

PTS: 4 REF: 081537ge STA: G.G.74 TOP: Graphing Circles

38 ANS:

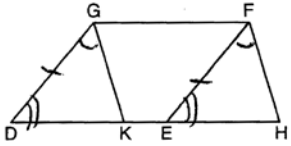

Parallelogram $DEFG$, K and H are points on $\overrightarrow{DE}$ such that $\angle DGK \cong \angle EFH$ and $\overline{GK}$ and $\overline{FH}$ are drawn (given). $\overline{DG} \cong \overline{EF}$ (opposite sides of a parallelogram are congruent). $\overline{DG} \parallel \overline{EF}$ (opposite sides of a parallelogram are parallel). $\angle D \cong \angle FEH$ (corresponding angles formed by parallel lines and a transversal are congruent).

$\triangle DGK \cong \triangle EFH$ (ASA). $\overline{DK} \cong \overline{EH}$ (CPCTC).

PTS: 6 REF: 081538ge STA: G.G.27 TOP: Quadrilateral Proofs