F.IF.C.7: Graphing Quadratic Functions 1

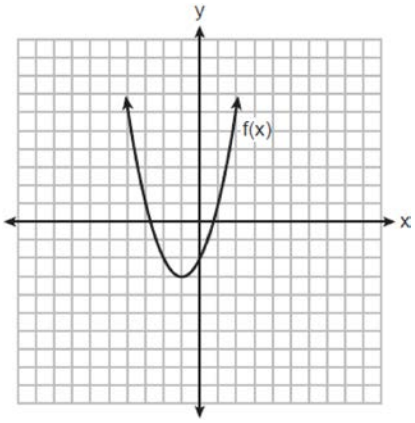

1 The function $f(x)$ is graphed on the set of axes below.

What is the equation of the axis of symmetry for $f(x)$?

1) $x = -1$
2) $x = -3$
3) $y = -1$
4) $y = -3$

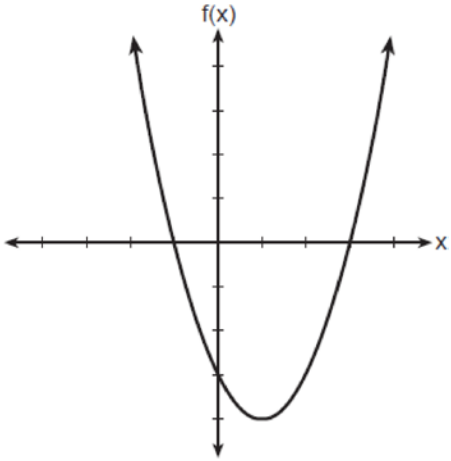

2 The function f is graphed on the set of axes below.

What is a possible factorization of this function?

1) $f(x) = (x - 1)(x + 3)$
2) $f(x) = (x + 1)(x - 3)$
3) $f(x) = (x + 1)(x - 4)$
4) $f(x) = (x - 1)(x + 4)$

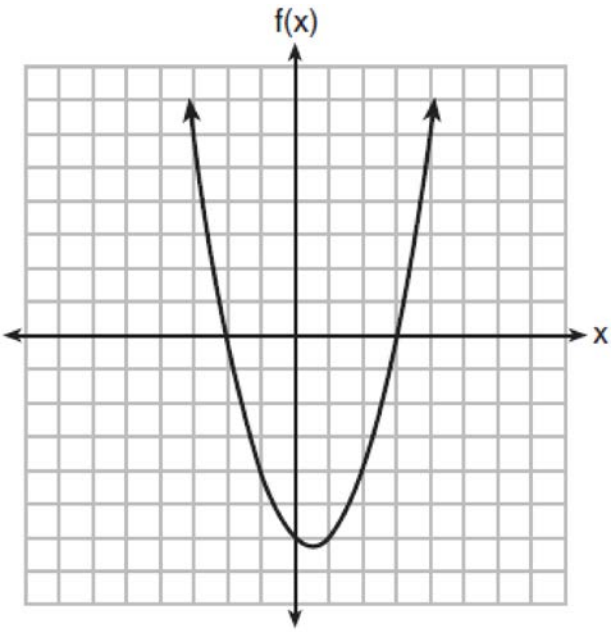

3 The graph of the function $f(x) = ax^2 + bx + c$ is given below.

Could the factors of $f(x)$ be $(x + 2)$ and $(x - 3)$? Based on the graph, explain why or why *not*.

4 If the zeros of a quadratic function, F, are -3 and 5, what is the equation of the axis of symmetry of F? Justify your answer.

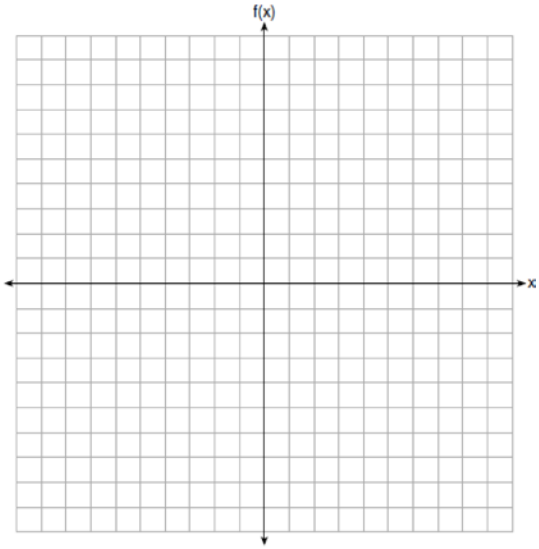

5 Graph the function $f(x) = -x^2 - 6x$ on the set of axes below.

State the coordinates of the vertex of the graph.

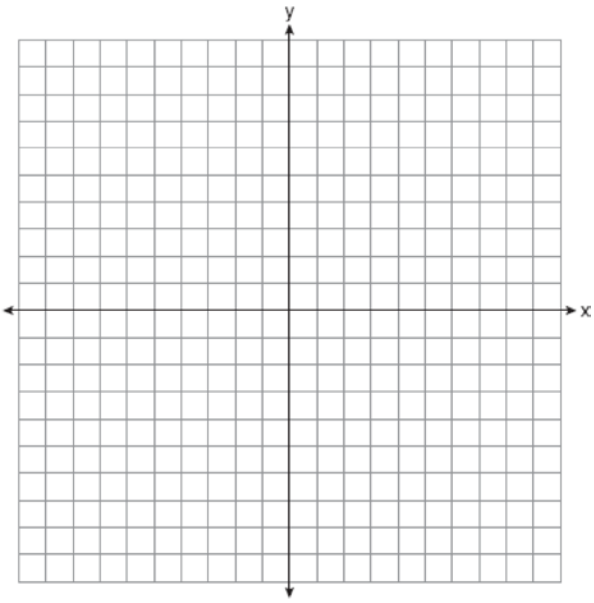

6 On the set of axes below, draw the graph of $y = x^2 - 4x - 1$.

State the equation of the axis of symmetry.

F.IF.C.7: Graphing Quadratic Functions 1
Answer Section

1 ANS: 1 REF: 012413ai
2 ANS: 2 REF: 082315ai
3 ANS:
Yes, because from the graph the zeroes of $f(x)$ are –2 and 3.

REF: 011832ai
4 ANS:
$x = 1 \quad \frac{-3+5}{2} = 1$

REF: 011829ai
5 ANS:
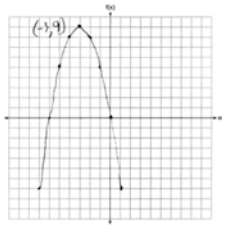

REF: 061726ai
6 ANS:
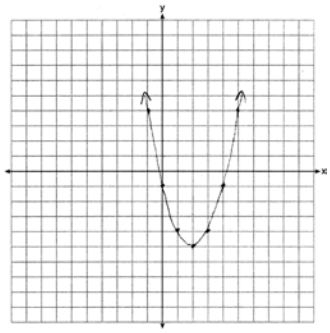

$x = \frac{-b}{2a} = \frac{-(-4)}{2(1)} = \frac{4}{2} = 2$

REF: 061627ai