Algebra I Practice A.CED.A.2: Graphing Linear Functions 2
www.jmap.org

NAME:_____

1.

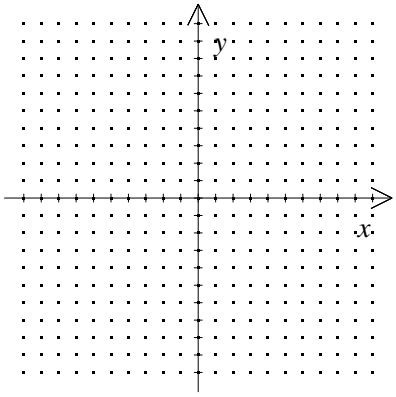

Draw the graph of a line with y-intercept 5 and slope of $\frac{5}{6}$.

[1] _____

2.

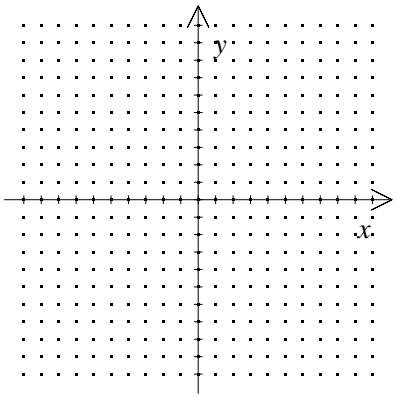

Draw the graph of a line with y-intercept -3 and slope of $\frac{2}{3}$.

[2] _____

3.

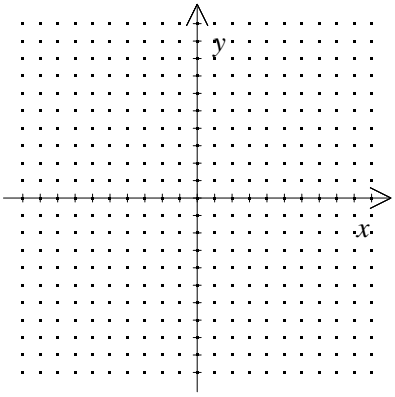

Draw the graph of a line with y-intercept 4 and slope of $\frac{7}{4}$.

[3] _____

4.

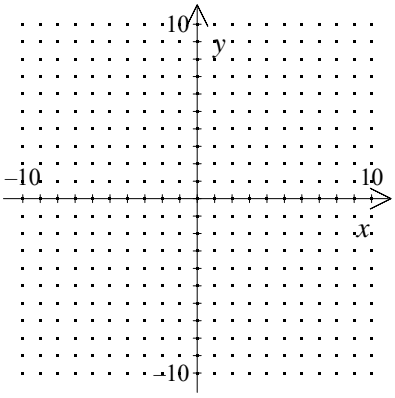

A line goes through the point (2, 2) and has slope -4. Graph this line.

[4] _____

5.

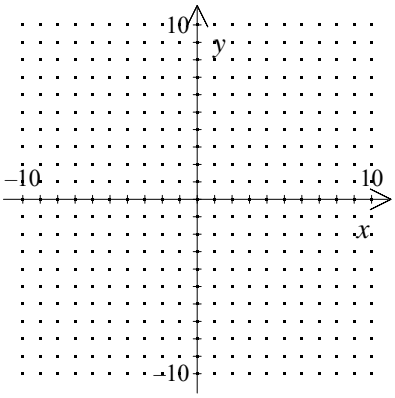

A line goes through the point (3, 5) and has slope $-\frac{5}{2}$. Graph this line.

[5] _____

NAME:_____

6.

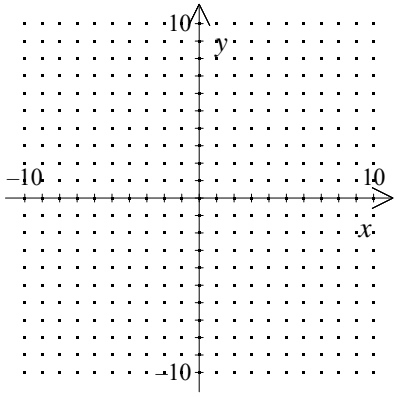

A line goes through the point (1, 1) and has slope $\frac{3}{4}$. Graph this line.

[6] _____

7.

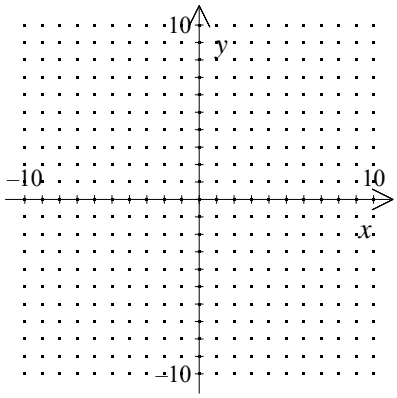

Graph the line that contains the pairs of numbers in the table below.

x	0	3	6	9
y	1	4	7	10

[7] _____

8.

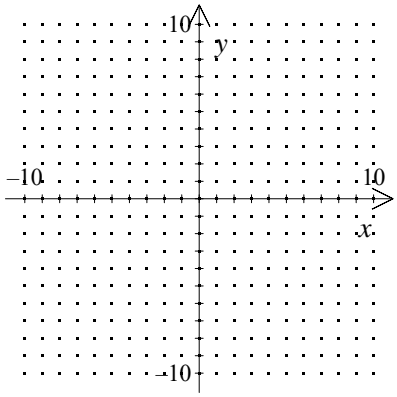

Graph the line that contains the pairs of numbers in the table below.

x	0	3	6	9
y	3	6	9	12

[8] _____

9.

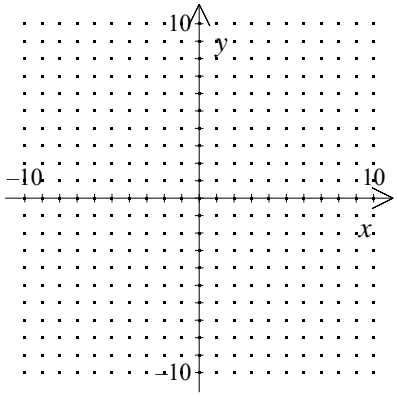

Graph the line that contains the pairs of numbers in the table below.

x	0	3	6	9
y	-2	1	4	7

[9] _____

Algebra I Practice A.CED.A.2: Graphing Linear Functions 2
www.jmap.org

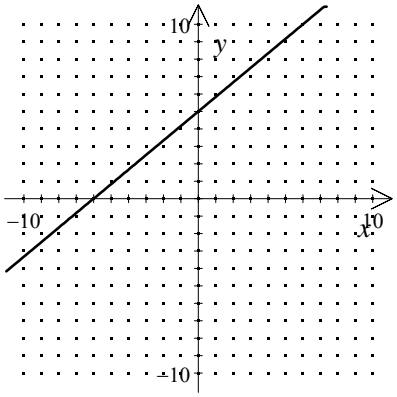

[1]

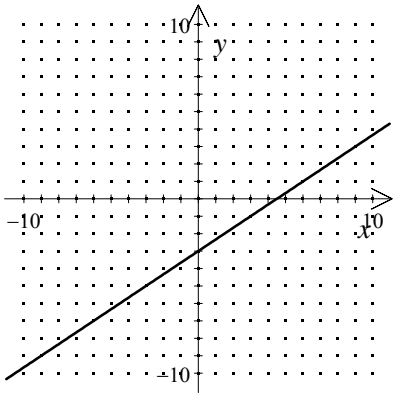

[2]

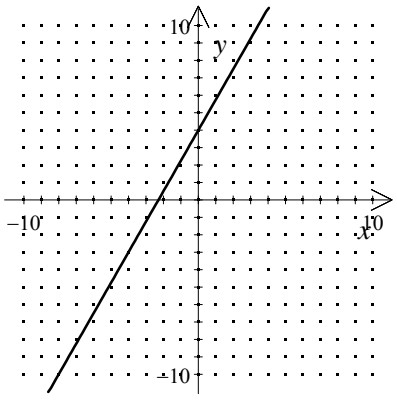

[3]

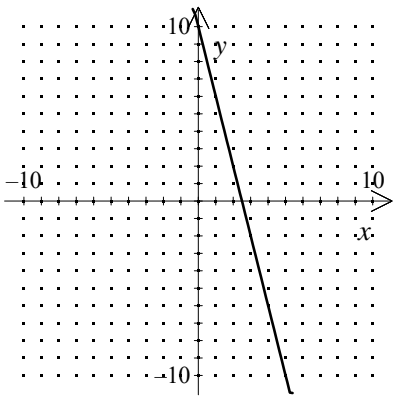

[4]

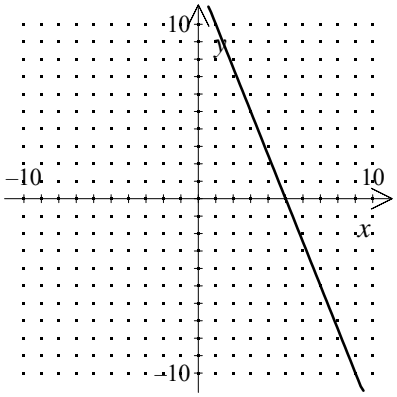

[5]

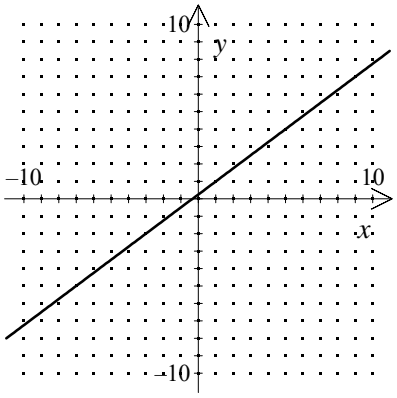

[6]

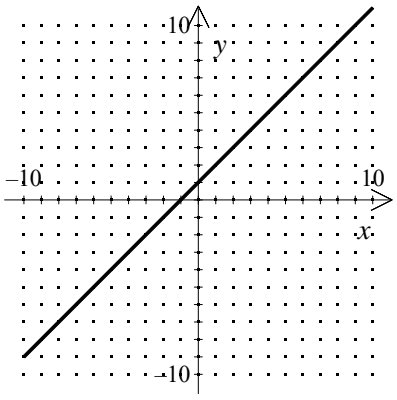

[7]

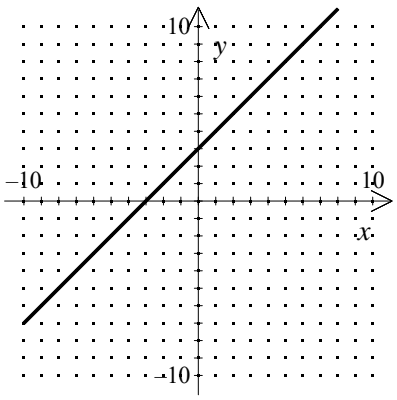

[8]

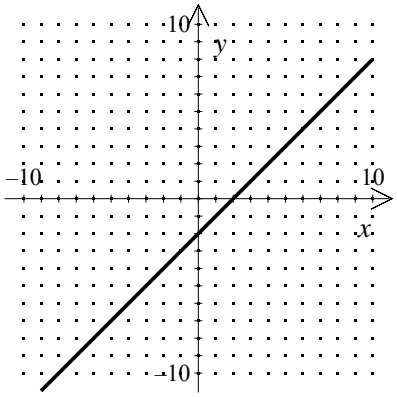

[9] _____