G.GPE.B.6: Directed Line Segments 1

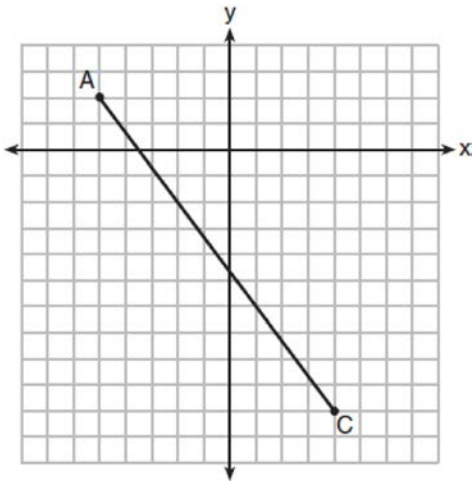

1 In the diagram below, $\overline{AC}$ has endpoints with coordinates $A(-5,2)$ and $C(4,-10)$.

If B is a point on $\overline{AC}$ and $AB:BC = 1:2$, what are the coordinates of B?
1) $(-2,-2)$
2) $\left(-\frac{1}{2},-4\right)$
3) $\left(0,-\frac{14}{3}\right)$
4) $(1,-6)$

2 What are the coordinates of point C on the directed segment from $A(-8,4)$ to $B(10,-2)$ that partitions the segment such that AC:CB is 2:1?
1) $(1,1)$
2) $(-2,2)$
3) $(2,-2)$
4) $(4,0)$

3 The coordinates of the endpoints of $\overline{QS}$ are $Q(-9,8)$ and $S(9,-4)$. Point R is on $\overline{QS}$ such that QR:RS is in the ratio of 1:2. What are the coordinates of point R?
1) $(0,2)$
2) $(3,0)$
3) $(-3,4)$
4) $(-6,6)$

4 The coordinates of the endpoints of $\overline{SC}$ are $S(-7,3)$ and $C(2,-6)$. If point M is on $\overline{SC}$, what are the coordinates of M such that SM:MC is 1:2?
1) $(-4,0)$
2) $(0,-4)$
3) $(-1,-3)$
4) $\left(-\frac{5}{2},-\frac{3}{2}\right)$

5 Point M divides $\overline{AB}$ so that $AM:MB = 1:2$. If A has coordinates $(-1,-3)$ and B has coordinates $(8,9)$, the coordinates of M are
1) $(2,1)$
2) $\left(\frac{5}{3},0\right)$
3) $(5,5)$
4) $\left(\frac{23}{3},8\right)$

6 The endpoints of directed line segment PQ have coordinates of $P(-7,-5)$ and $Q(5,3)$. What are the coordinates of point A, on $\overline{PQ}$, that divide $\overline{PQ}$ into a ratio of 1:3?
1) $A(-1,-1)$
2) $A(2,1)$
3) $A(3,2)$
4) $A(-4,-3)$

7 Line segment APB has endpoints $A(-5,4)$ and $B(7,-4)$. What are the coordinates of P if $AP:PB$ is in the ratio $1:3$?
1) (-2,2)
2) $(-1,1.3)$
3) $(1,0)$
4) $(4,-2)$

8 The endpoints of $\overline{AB}$ are $A(-5,3)$ and $B(7,-5)$. Point P is on $\overline{AB}$ such that $AP:PB = 3:1$. What are the coordinates of point P?
1) $(-2,-3)$
2) $(1,-1)$
3) $(-2,1)$
4) $(4,-3)$

9 Point Q is on $\overline{MN}$ such that $MQ:QN = 2:3$. If M has coordinates $(3,5)$ and N has coordinates $(8,-5)$, the coordinates of Q are
1) $(5,1)$
2) $(5,0)$
3) $(6,-1)$
4) $(6,0)$

10 Line segment PAQ has endpoints whose coordinates are $P(-2,6)$ and $Q(3,-4)$. What are the coordinates of point A, such that $PA:AQ = 2:3$?
1) $(1,0)$
2) $(2,-2)$
3) $(-1,4)$
4) $(0,2)$

11 Directed line segment AJ has endpoints whose coordinates are $A(5,7)$ and $J(-10,-8)$. Point E is on $\overline{AJ}$ such that $AE:EJ$ is $2:3$. What are the coordinates of point E?
1) $(1,-1)$
2) $(-5,-3)$
3) $(-4,-2)$
4) $(-1,1)$

12 Line segment RW has endpoints $R(-4,5)$ and $W(6,20)$. Point P is on $\overline{RW}$ such that $RP:PW$ is $2:3$. What are the coordinates of point P?
1) $(2,9)$
2) $(0,11)$
3) $(2,14)$
4) $(10,2)$

13 Directed line segment DE has endpoints $D(-4,-2)$ and $E(1,8)$. Point F divides $\overline{DE}$ such that $DF:FE$ is $2:3$. What are the coordinates of F?
1) (-3.0)
2) $(-2,2)$
3) $(-1,4)$
4) $(2,4)$

14 Point P divides the directed line segment from point $A(-4,-1)$ to point $B(6,4)$ in the ratio $2:3$. The coordinates of point P are
1) $(-1,1)$
2) $(0,1)$
3) $(1,0)$
4) $(2,2)$

15 The coordinates of the endpoints of directed line segment ABC are $A(-8,7)$ and $C(7,-13)$. If $AB:BC = 3:2$, the coordinates of B are
1) $(1,-5)$
2) $(-2,-1)$
3) $(-3,0)$
4) $(3,-6)$

16 Directed line segment KC has endpoints $K(-4,-2)$ and $C(1,8)$. Point E divides $\overline{KC}$ such that $KE:EC$ is $3:2$. What are the coordinates of point E?
1) $(-1,4)$
2) $(-2,2)$
3) $(-3,0)$
4) $(0,6)$

17 What are the coordinates of the point on the directed line segment from $K(-5,-4)$ to $L(5,1)$ that partitions the segment into a ratio of 3 to 2?
1) $(-3,-3)$
2) $(-1,-2)$
3) $\left(0,-\frac{3}{2}\right)$
4) $(1,-1)$

18 Point P is on the directed line segment from point $X(-6,-2)$ to point $Y(6,7)$ and divides the segment in the ratio $1:5$. What are the coordinates of point P?

1) $\left(4,5\frac{1}{2}\right)$
2) $\left(-\frac{1}{2},-4\right)$
3) $\left(-4\frac{1}{2},0\right)$
4) $\left(-4,-\frac{1}{2}\right)$

19 The coordinates of the endpoints of $\overline{AB}$ are $A(-8,-2)$ and $B(16,6)$. Point P is on $\overline{AB}$. What are the coordinates of point P, such that AP:PB is 3:5?

1) $(1,1)$
2) $(7,3)$
3) $(9.6,3.6)$
4) $(6.4,2.8)$

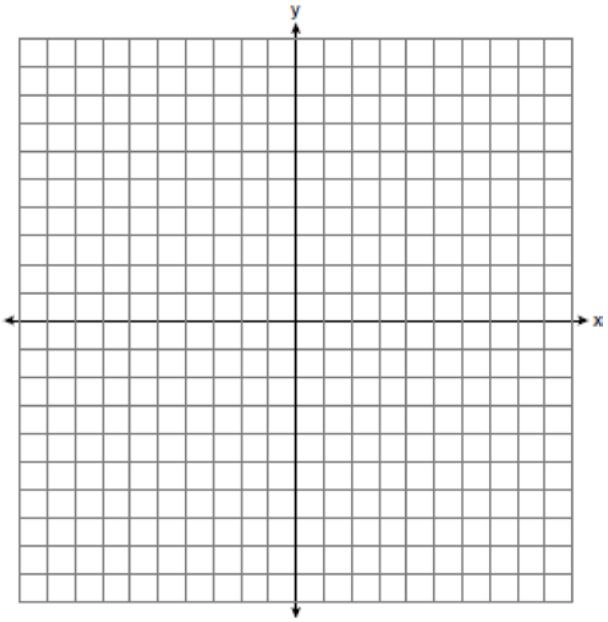

20 The coordinates of the endpoints of $\overline{AB}$ are $A(-6,-5)$ and $B(4,0)$. Point P is on $\overline{AB}$. Determine and state the coordinates of point P, such that $AP:PB$ is $2:3$. [The use of the set of axes below is optional.]

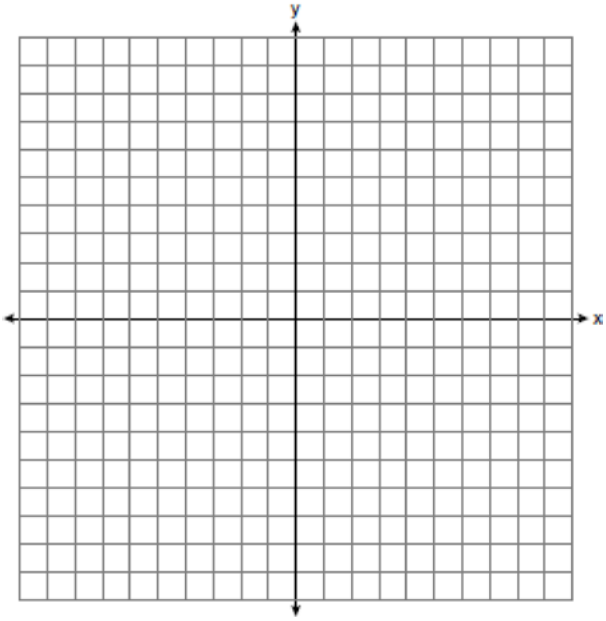

21 Line segment PQ has endpoints $P(-5,1)$ and $Q(5,6)$, and point R is on $\overline{PQ}$. Determine and state the coordinates of R, such that $PR:RQ = 2:3$. [The use of the set of axes below is optional.]

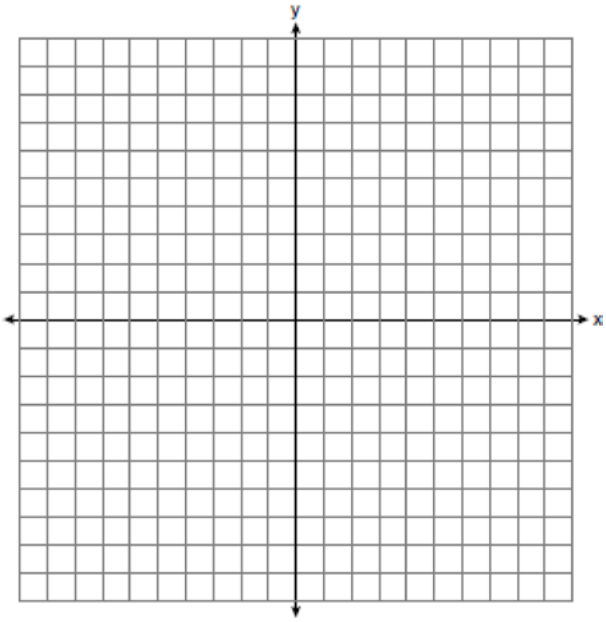

22 Directed line segment PT has endpoints whose coordinates are $P(-2,1)$ and $T(4,7)$. Determine the coordinates of point J that divides the segment in the ratio 2 to 1. [The use of the set of axes below is optional.]

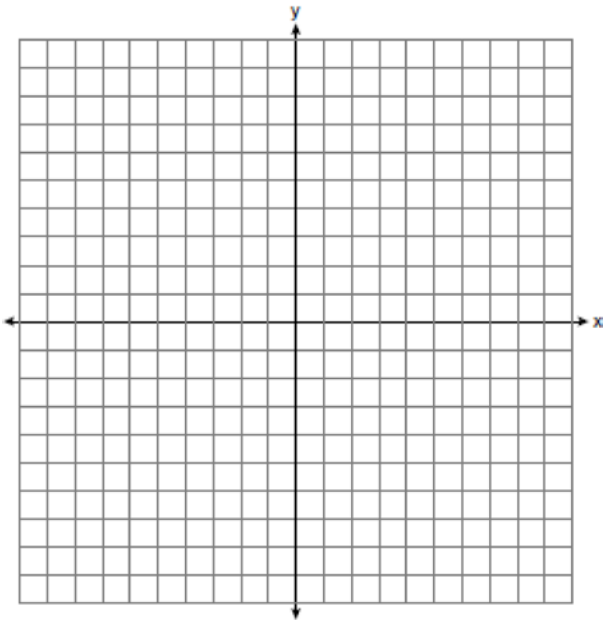

23 Directed line segment AB has endpoints whose coordinates are $A(-2,5)$ and $B(8,-1)$. Determine and state the coordinates of P, the point which divides the segment in the ratio 3:2. [The use of the set of axes below is optional.]

24 The endpoints of $\overline{DEF}$ are $D(1,4)$ and $F(16,14)$. Determine and state the coordinates of point E, if $DE:EF = 2:3$.

25 Point P is on segment AB such that $AP:PB$ is $4:5$. If A has coordinates $(4,2)$, and B has coordinates $(22,2)$, determine and state the coordinates of P.

G.GPE.B.6: Directed Line Segments 1
Answer Section

1 ANS: 1

$x = -5 + \frac{1}{3}(4 - -5) = -5 + 3 = -2 \quad y = 2 + \frac{1}{3}(-10 - 2) = 2 - 4 = -2$

REF: 011806geo

2 ANS: 4

$-8 + \frac{2}{3}(10 - -8) = -8 + \frac{2}{3}(18) = -8 + 12 = 4 \;\; 4 + \frac{2}{3}(-2 - 4) = 4 + \frac{2}{3}(-6) = 4 - 4 = 0$

REF: 061919geo

3 ANS: 3

$-9 + \frac{1}{3}(9 - -9) = -9 + \frac{1}{3}(18) = -9 + 6 = -3 \;\; 8 + \frac{1}{3}(-4 - 8) = 8 + \frac{1}{3}(-12) = 8 - 4 = 4$

REF: 081903geo

4 ANS: 1

$-7 + \frac{1}{3}(2 - -7) = -7 + \frac{1}{3}(9) = -7 + 3 = -4 \;\; 3 + \frac{1}{3}(-6 - 3) = 3 + \frac{1}{3}(-9) = 3 - 3 = 0$

REF: 082213geo

5 ANS: 1

$-1 + \frac{1}{3}(8 - -1) = -1 + \frac{1}{3}(9) = -1 + 3 = 2 \;\; -3 + \frac{1}{3}(9 - -3) = -3 + \frac{1}{3}(12) = -3 + 4 = 1$

REF: 011915geo

6 ANS: 4

$-7 + \frac{1}{4}(5 - -7) = -7 + \frac{1}{4}(12) = -7 + 3 = -4 \;\; -5 + \frac{1}{4}(3 - -5) = -5 + \frac{1}{4}(8) = -5 + 2 = -3$

REF: 012005geo

7 ANS: 1

$-5 + \frac{1}{4}(7 - -5) = -5 + \frac{1}{4}(12) = -5 + 3 = -2 \;\; 4 + \frac{1}{4}(-4 - 4) = 4 + \frac{1}{4}(-8) = 4 - 2 = 2$

REF: 062418geo

8 ANS: 4

$-5 + \frac{3}{4}(7 - -5) = -5 + \frac{3}{4}(12) = -5 + 9 = 4 \;\; 3 + \frac{3}{4}(-5 - 3) = 3 + \frac{3}{4}(-8) = 3 - 6 = -3$

REF: 082302geo

9 ANS: 1

$3+\frac{2}{5}(8-3)=3+\frac{2}{5}(5)=3+2=5 \quad 5+\frac{2}{5}(-5-5)=5+\frac{2}{5}(-10)=5-4=1$

REF: 011720geo

10 ANS: 4

$-2+\frac{2}{5}(3--2)=-2+2=0 \quad 6+\frac{2}{5}(-4-6)=6-4=2$

REF: 012502geo

11 ANS: 4

$5+\frac{2}{5}(-10-5)=5+\frac{2}{5}(-15)=5-6=-1 \quad 7+\frac{2}{5}(-8-7)=7+\frac{2}{5}(-15)=7-6=1$

REF: 012410geo

12 ANS: 2

$-4+\frac{2}{5}(6--4)=-4+\frac{2}{5}(10)=-4+4=0 \quad 5+\frac{2}{5}(20-5)=5+\frac{2}{5}(15)=5+6=11$

REF: 061715geo

13 ANS: 2

$-4+\frac{2}{5}(1--4)=-4+\frac{2}{5}(5)=-4+2=-2 \quad -2+\frac{2}{5}(8--2)=-2+\frac{2}{5}(10)=-2+4=2$

REF: 061814geo

14 ANS: 2

$-4+\frac{2}{5}(6--4)=-4+\frac{2}{5}(10)=-4+4=0 \quad -1+\frac{2}{5}(4--1)=-1+\frac{2}{5}(5)=-1+2=1$

REF: 062222geo

15 ANS: 1

$-8+\frac{3}{5}(7--8)=-8+9=1 \quad 7+\frac{3}{5}(-13-7)=7-12=-5$

REF: 081815geo

16 ANS: 1

$-4+\frac{3}{5}(1--4)=-4+3=-1 \quad -2+\frac{3}{5}(8--2)=-2+6=4$

REF: 082402geo

17 ANS: 4

$-5+\frac{3}{5}(5--5)$ $-4+\frac{3}{5}(1--4)$

$-5+\frac{3}{5}(10)$ $-4+\frac{3}{5}(5)$

$-5+6$ $-4+3$

1 -1

REF: spr1401geo

18 ANS: 4

$x=-6+\frac{1}{6}(6--6)=-6+2=-4$ $y=-2+\frac{1}{6}(7--2)=-2+\frac{9}{6}=-\frac{1}{2}$

REF: 081618geo

19 ANS: 1

$-8+\frac{3}{8}(16--8)=-8+\frac{3}{8}(24)=-8+9=1$ $-2+\frac{3}{8}(6--2)=-2+\frac{3}{8}(8)=-2+3=1$

REF: 081717geo

20 ANS:

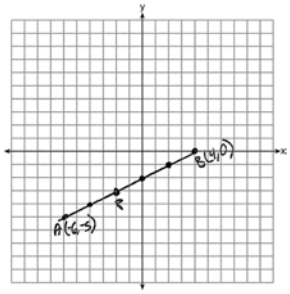

$-6+\frac{2}{5}(4--6)$ $-5+\frac{2}{5}(0--5)$ $(-2,-3)$

$-6+\frac{2}{5}(10)$ $-5+\frac{2}{5}(5)$

$-6+4$ $-5+2$

-2 -3

REF: 061527geo

21 ANS:

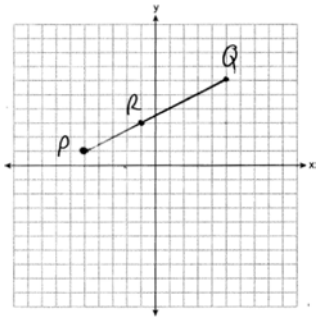

$-5+\frac{2}{5}(5--5)$ $1+\frac{2}{5}(6-1)$ $(-1,3)$

$-5+\frac{2}{5}(10)$ $1+\frac{2}{5}(5)$

$-5+4$ $1+2$

-1 3

REF: 062327geo

22 ANS:

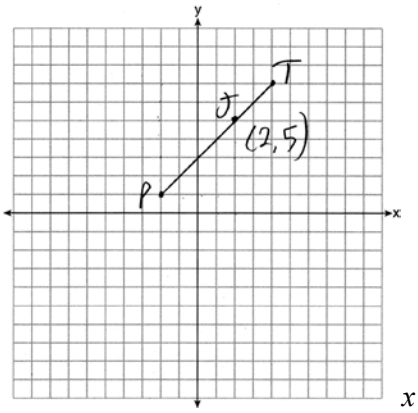

$x=\frac{2}{3}(4--2)=4$ $-2+4=2$ $J(2,5)$

$y=\frac{2}{3}(7-1)=4$ $1+4=5$

REF: 011627geo

23 ANS:

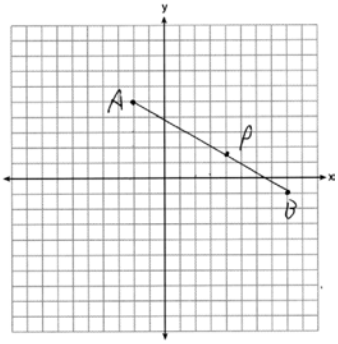

$$x = -2 + \frac{3}{5}(8+2) = -2 + 6 = 4$$

$$y = 5 + \frac{3}{5}(-1-5) = \frac{25}{5} - \frac{18}{5} = \frac{7}{5}$$

REF: 012328geo

24 ANS:

$\frac{2}{5} \cdot (16-1) = 6 \quad \frac{2}{5} \cdot (14-4) = 4 \quad (1+6, 4+4) = (7,8)$

REF: 081531geo

25 ANS:

$4 + \frac{4}{9}(22-4) \quad 2 + \frac{4}{9}(2-2) \quad (12,2)$

$4 + \frac{4}{9}(18) \qquad 2 + \frac{4}{9}(0)$

$4 + 8 \qquad 2 + 0$

$12 \qquad 2$

REF: 061626geo